1.1 Nombre y apellidos:

Fecha:

Matemáticas ABN 1.º

Ficha 1

1

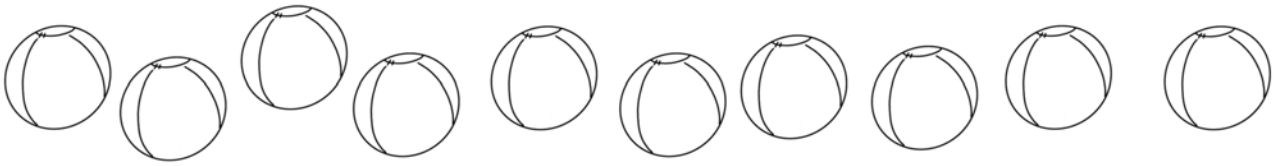

Cuenta las pelotas. Escribe dentro de cada una el número que le corresponde.

2

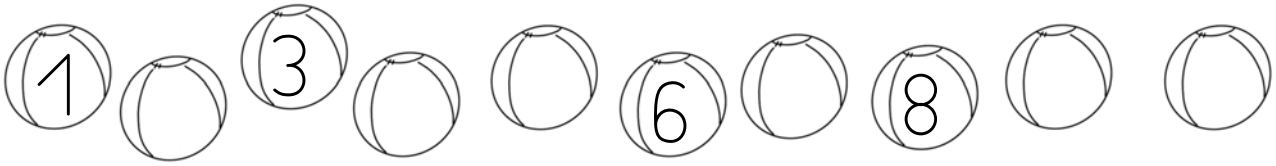

Escribe los números que faltan en las pelotas.

3

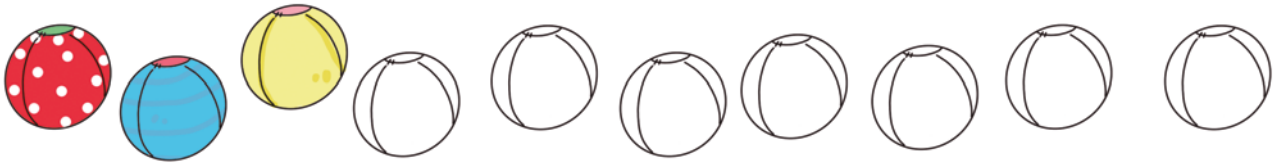

Numera las pelotas a partir de la primera que no está coloreada.

4

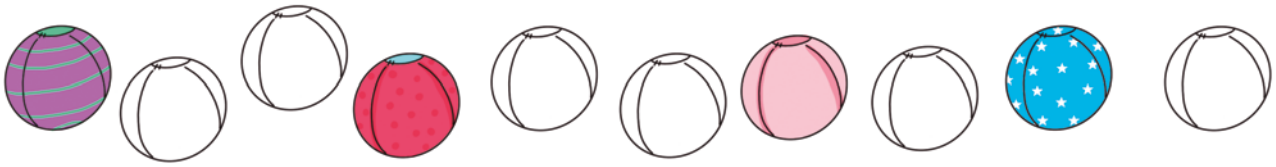

Numera las pelotas que no están coloreadas.

5

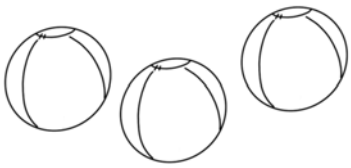

Dibuja pelotas hasta que haya 8.

Nombre y apellidos:

Ficha 1

6

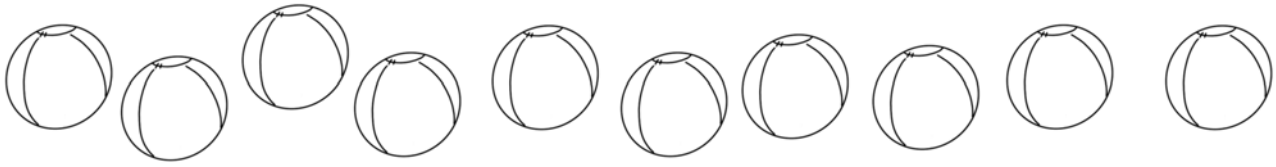

Tacha pelotas hasta que queden 6 sin tachar.

7

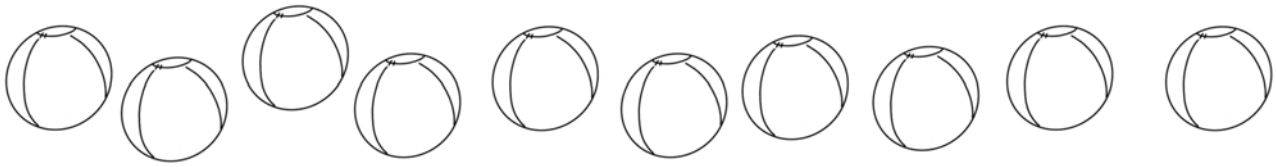

Colorea de azul 7 pelotas, y de rojo, 3 pelotas.

8

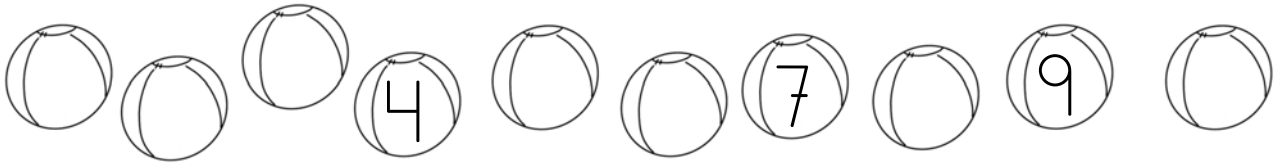

Escribe los números que van antes y después de las pelotas con número.

9

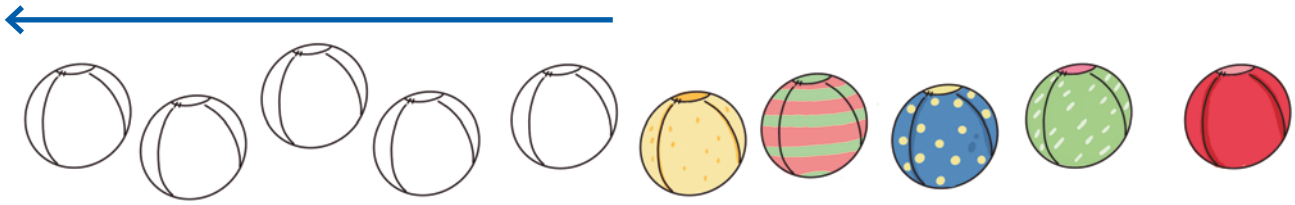

En las pelotas en blanco, escribe el número que le corresponde a cada una, siguiendo la dirección que te marca la flecha.

10

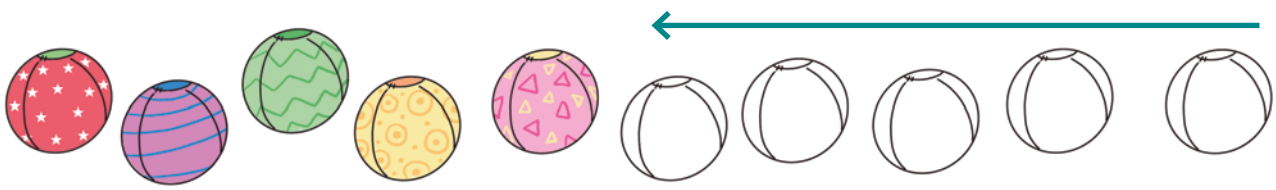

En las pelotas en blanco, escribe el número que le corresponde a cada una, siguiendo la dirección que te marca la flecha.

1 Cuenta los dedos extendidos y escribe el número al lado.

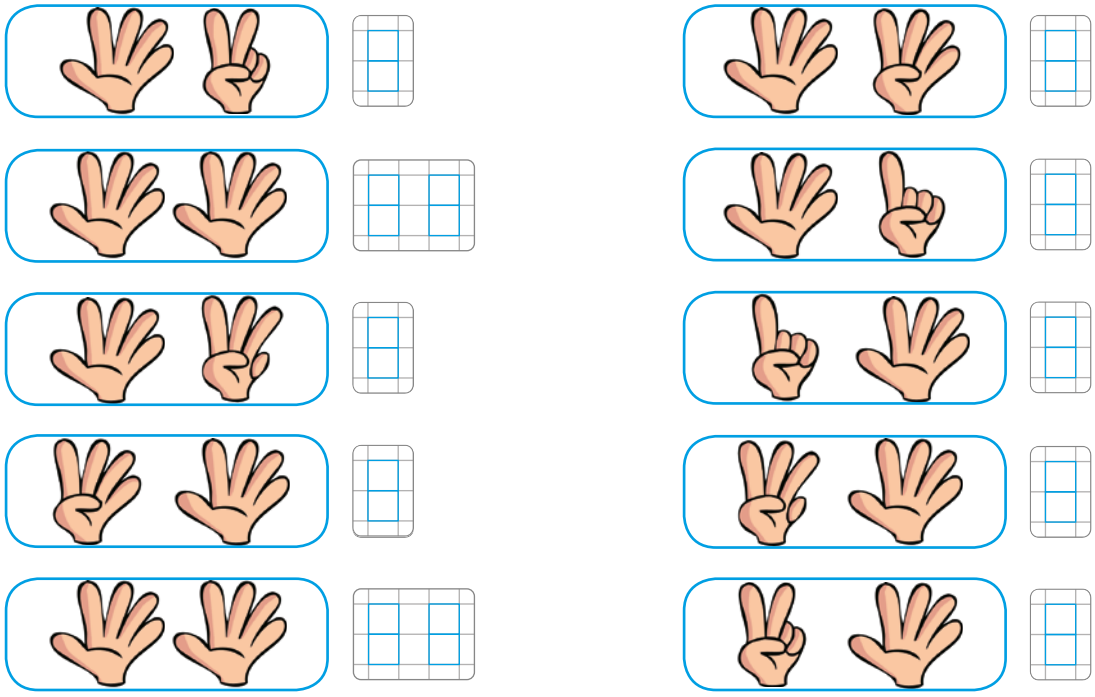

2 Cuenta los dedos que faltan para tener 10 y escríbelo.

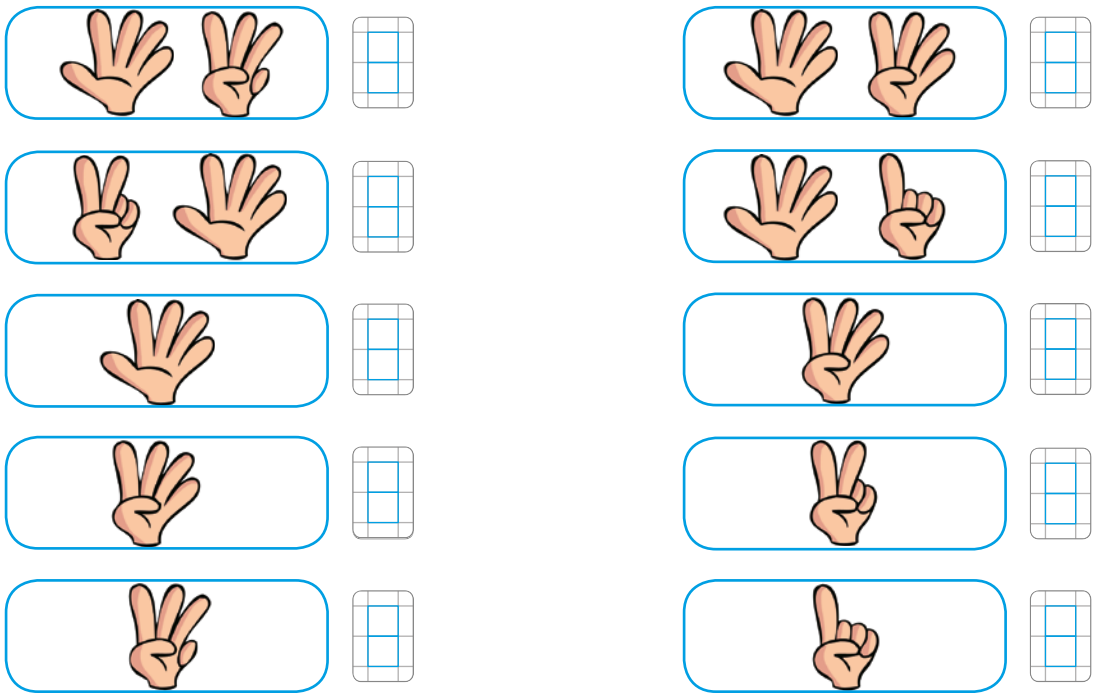

1 Cuenta los palillos y escribe los que hay.

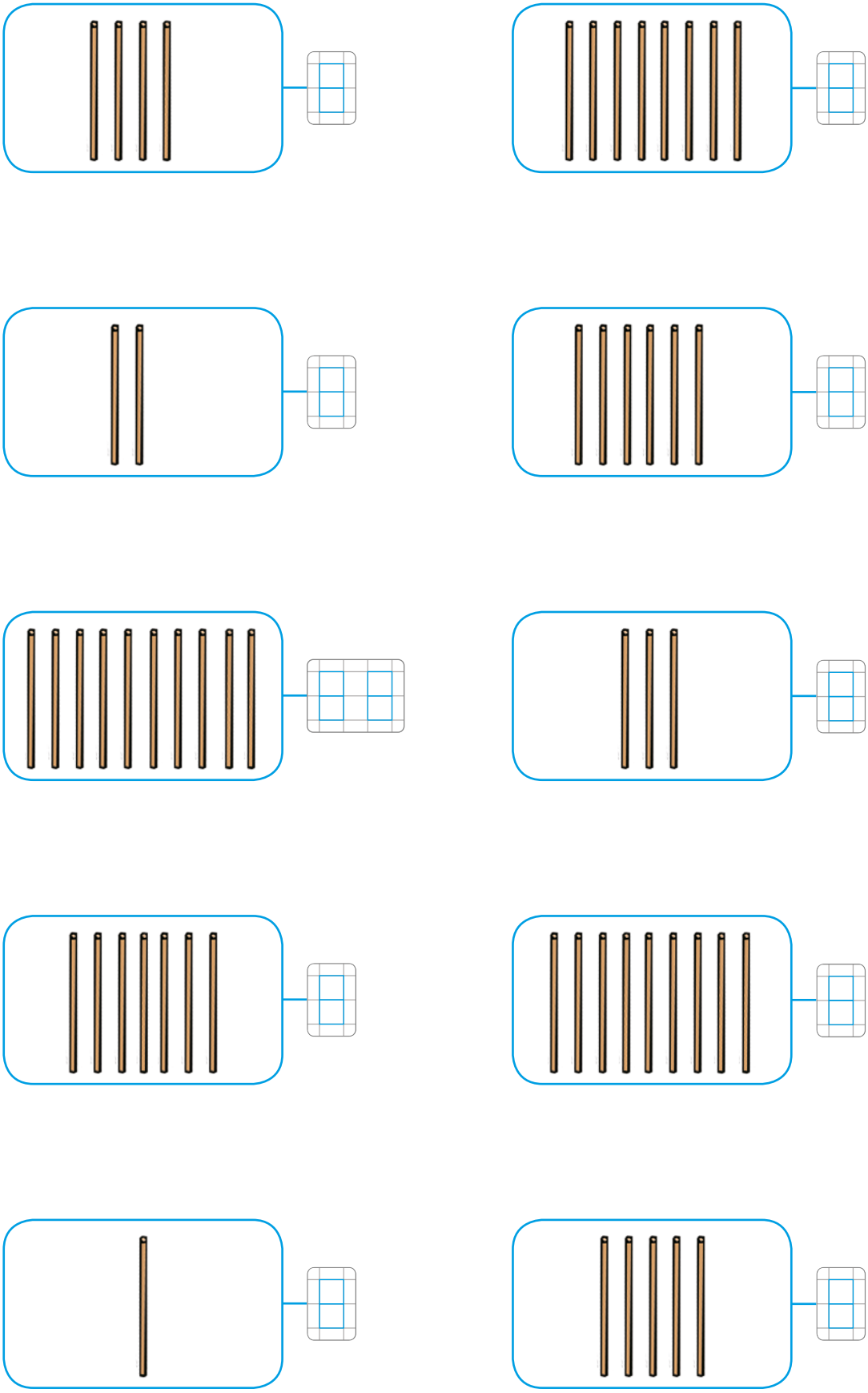

Nombre y apellidos:

Ficha 3

2

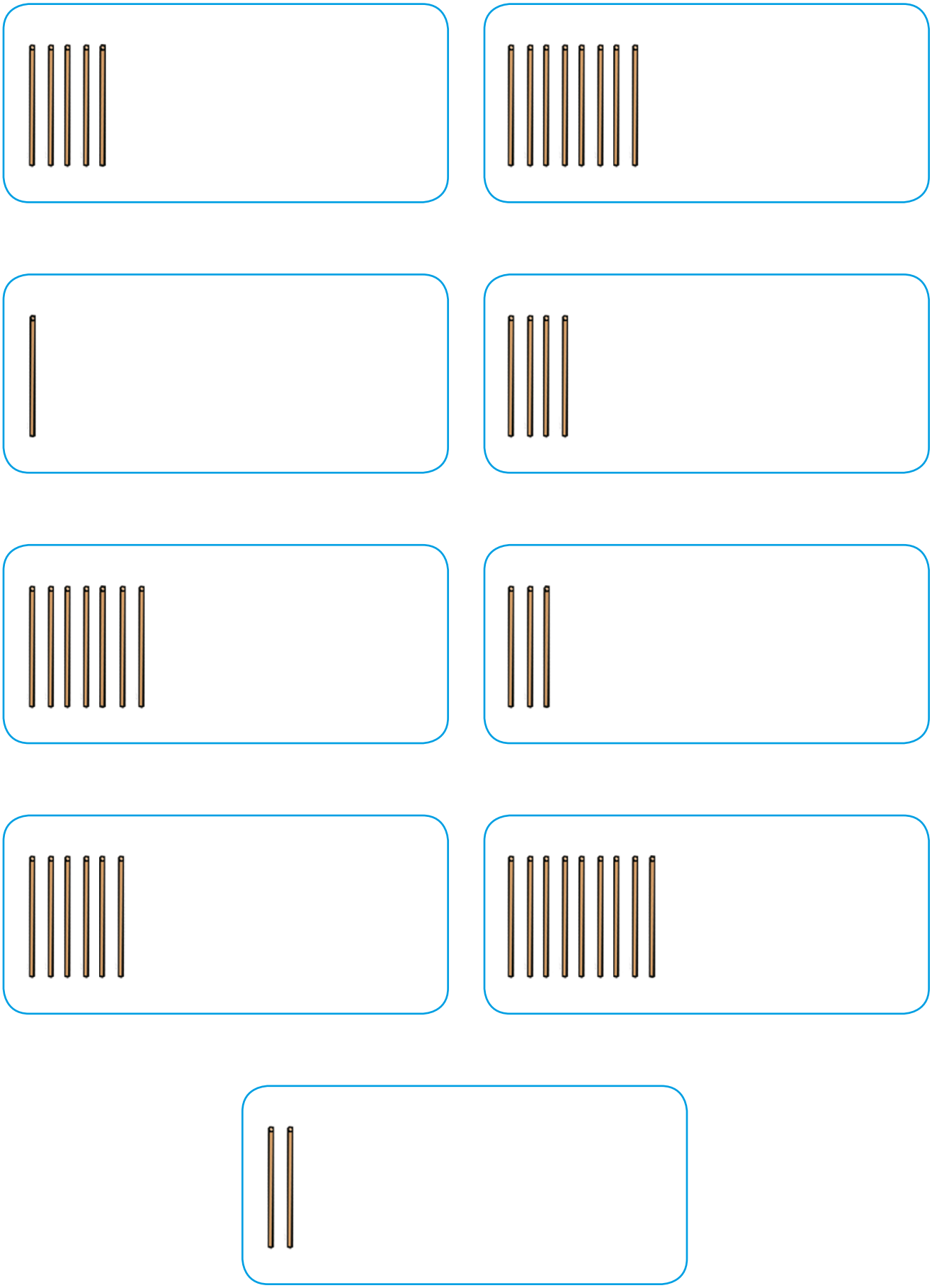

Dibuja los palillos que faltan para tener 10.

1.1 Nombre y apellidos:

Fecha:

Matemáticas ABN 1.º

Ficha 4

1 Cuenta los objetos que hay en cada grupo y escribe el número.

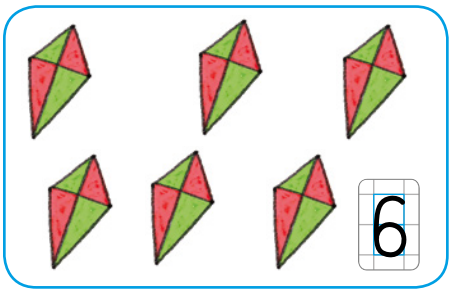

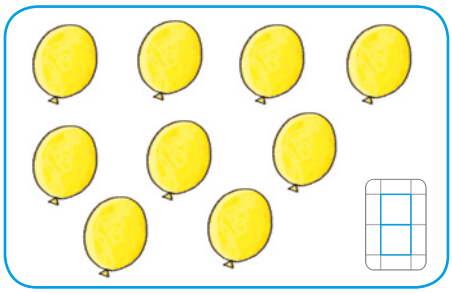

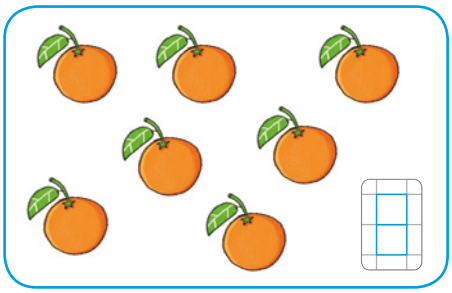

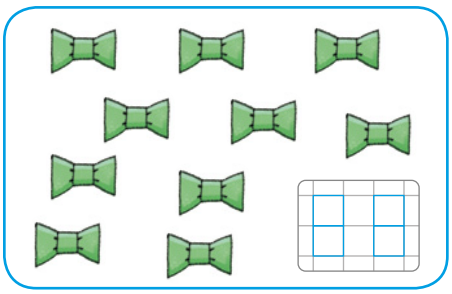

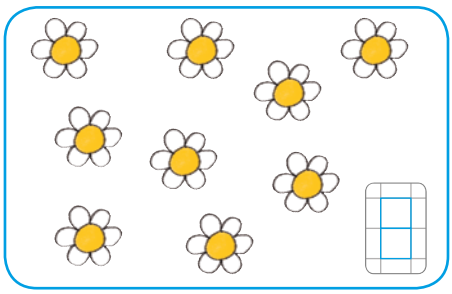

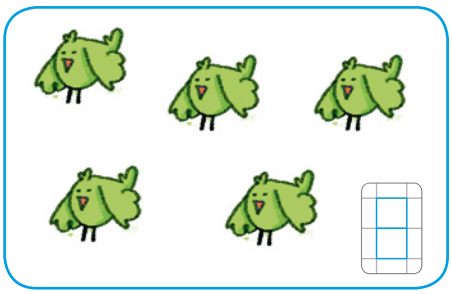

2 Tacha los objetos que sean necesarios para dejar solo los que indica la etiqueta.

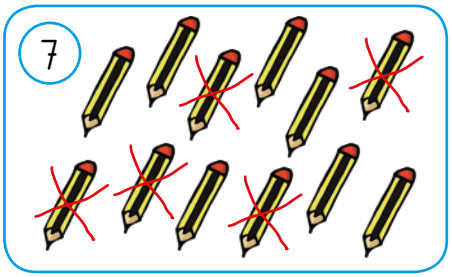

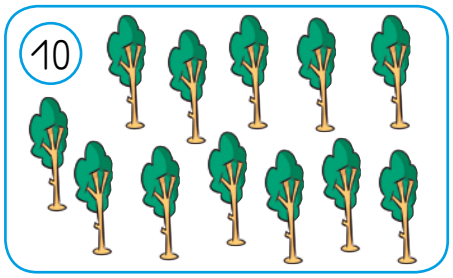

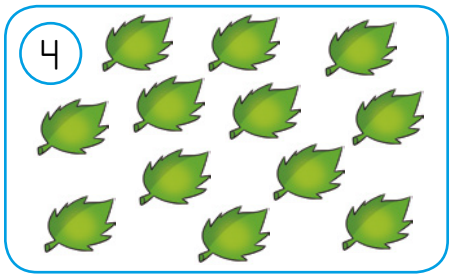

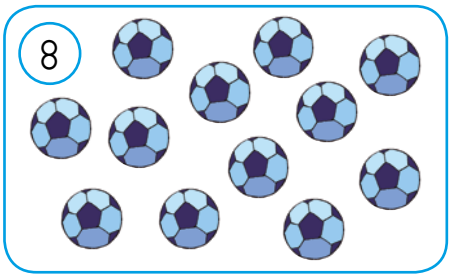

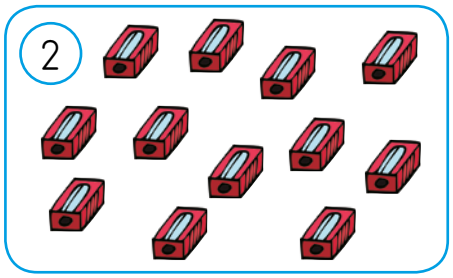

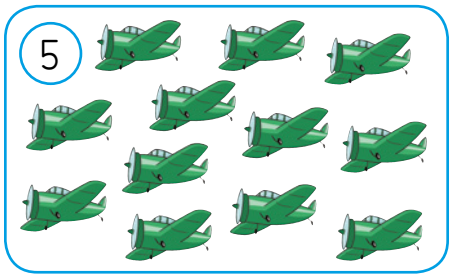

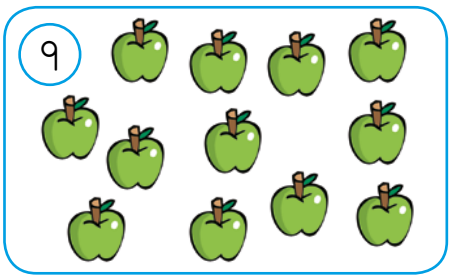

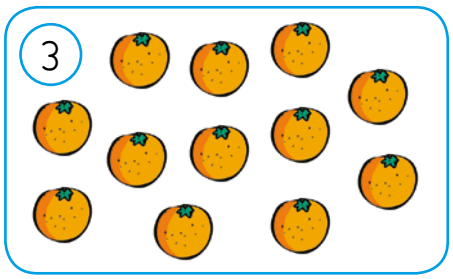

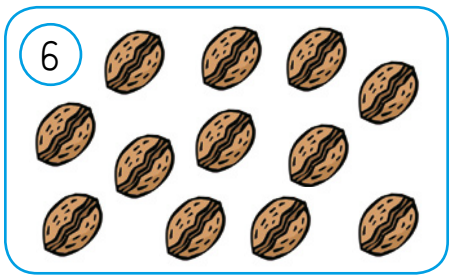

1 Cuenta los elementos que hay y escribe el número. Después, de las dos cifras de cada fila, rodea la mayor.

	10		9

Nombre y apellidos:

Ficha 5

2

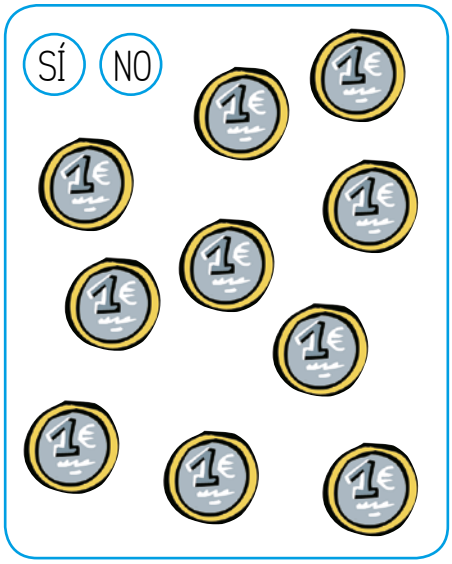

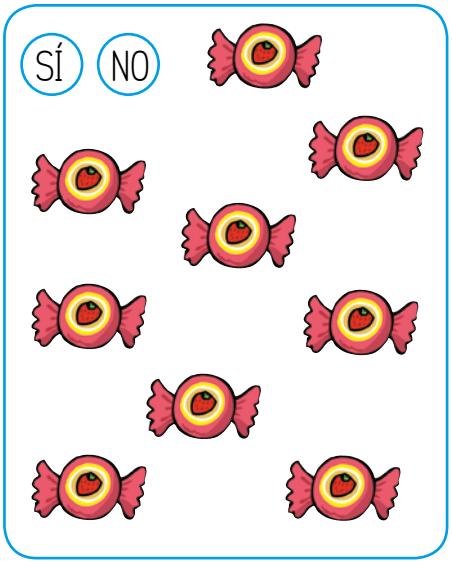

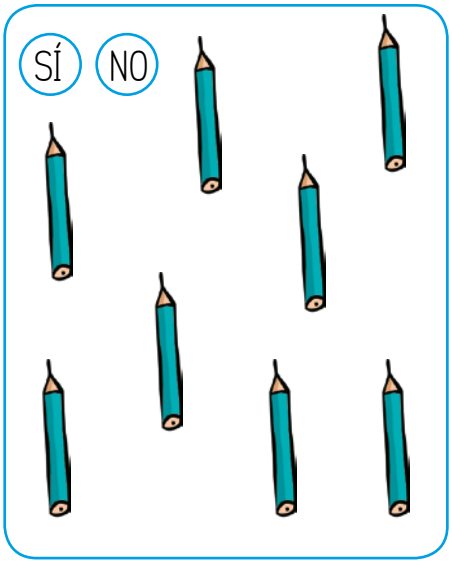

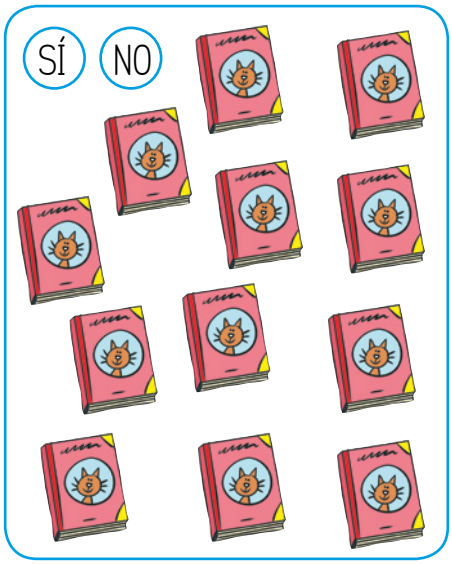

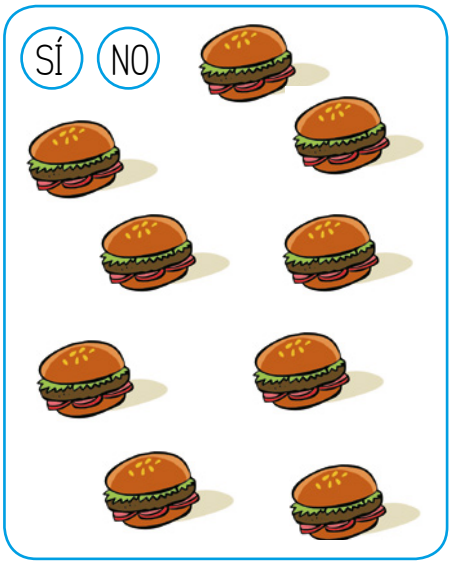

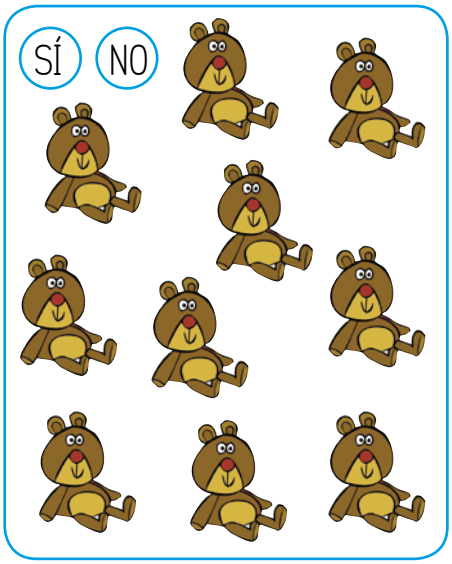

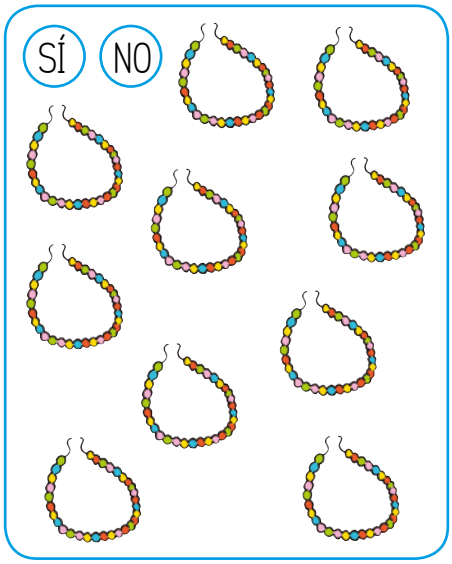

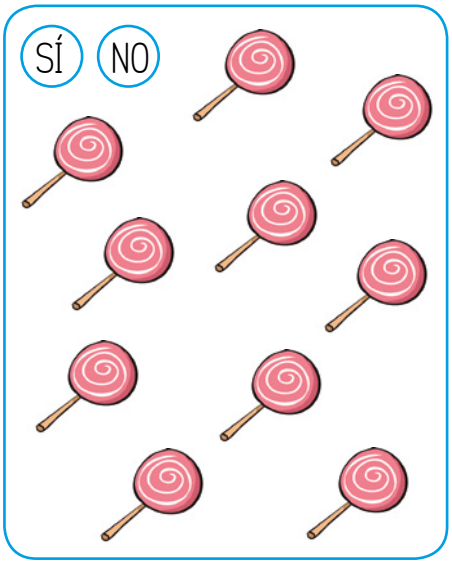

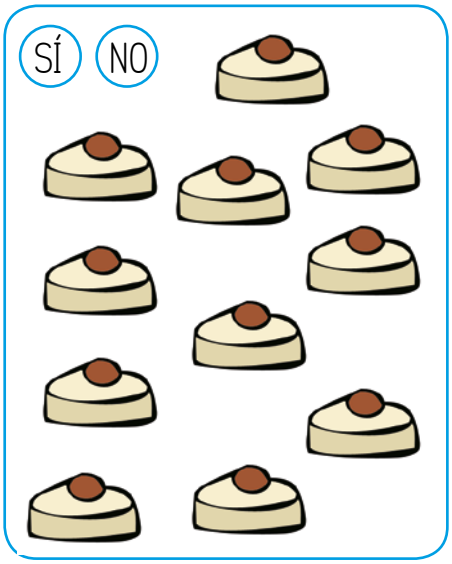

Cuenta los objetos que hay en cada recuadro y colorea el SÍ si son 10 y el NO si no son 10.

Nombre y apellidos:

Ficha 5

3

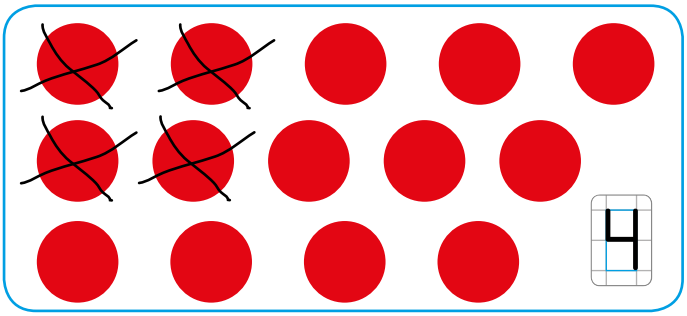

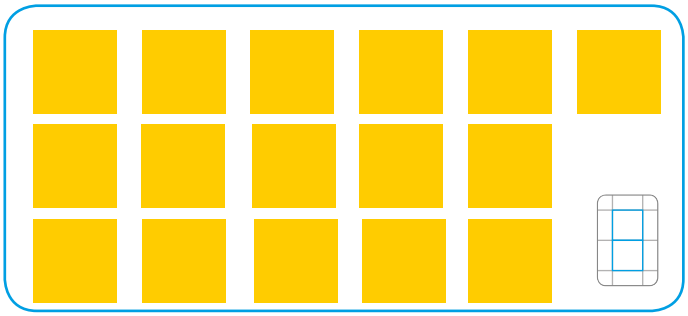

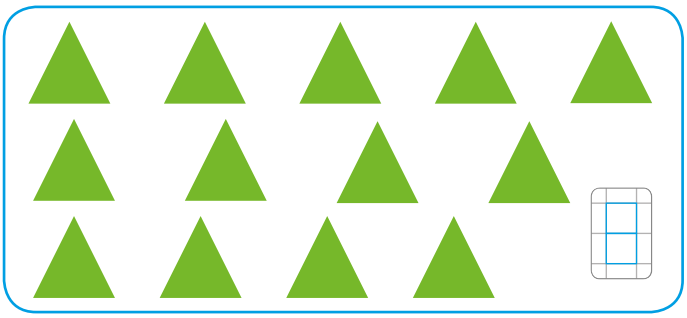

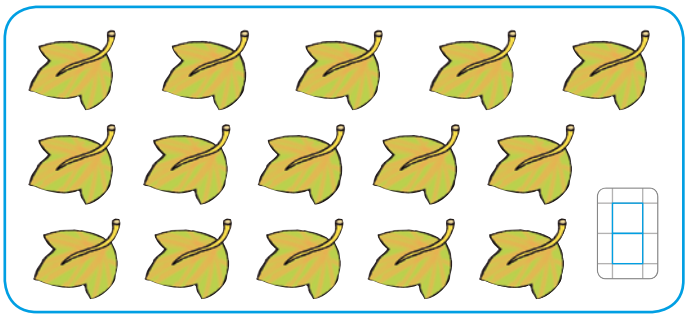

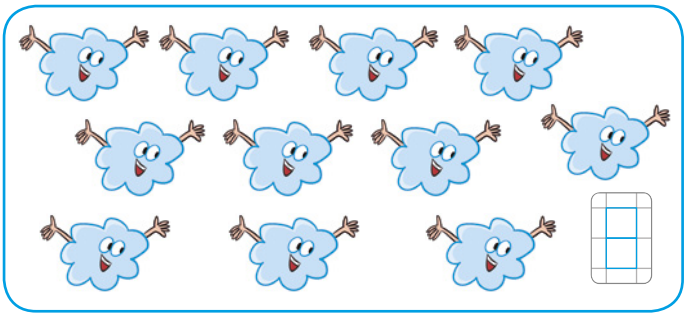

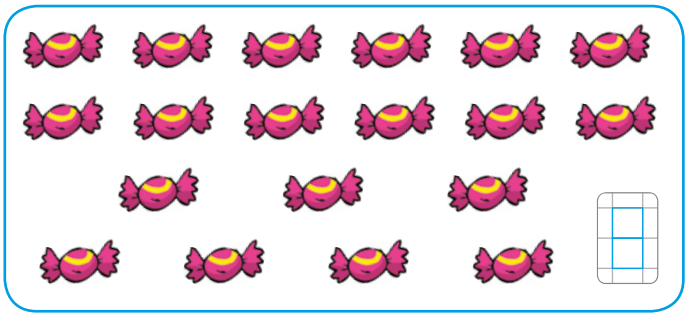

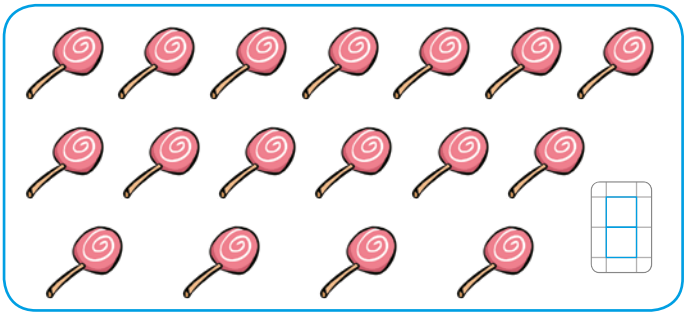

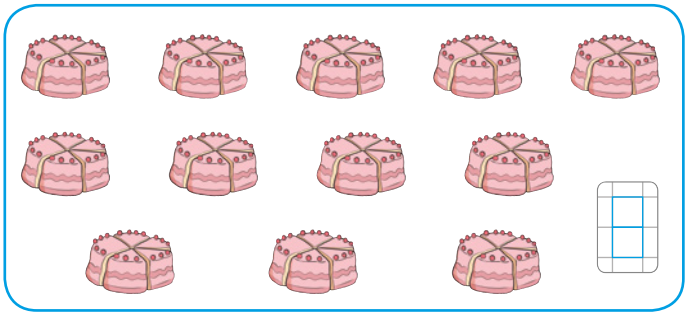

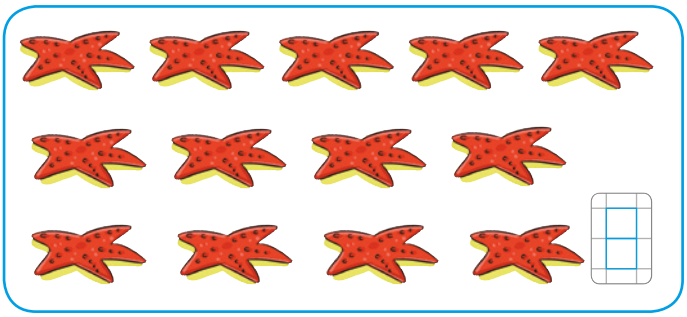

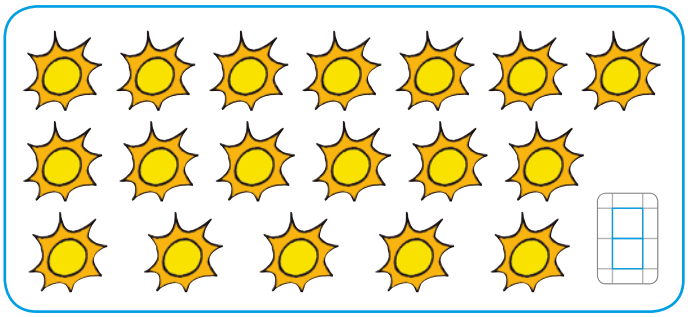

Tacha para que no haya más de 10 en cada grupo y escribe cuántos has tachado.