Matemáticas Ángulos: medida y clasificación

Nombre y apellidos: .....

Completa la siguiente tabla:

Mide con tu transportador de ángulos y clasifica los siguientes ángulos.

a

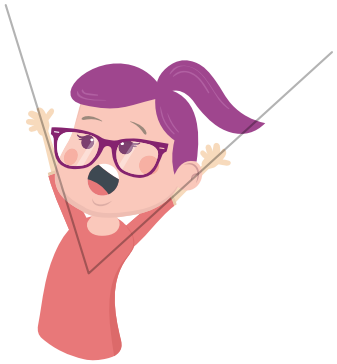

GRADOS	CLASIFICACIÓN

b

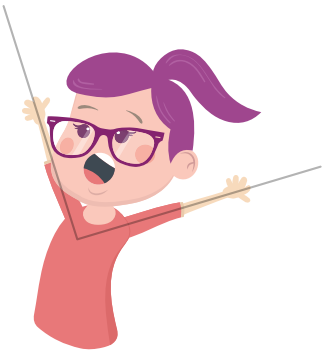

GRADOS	CLASIFICACIÓN

c

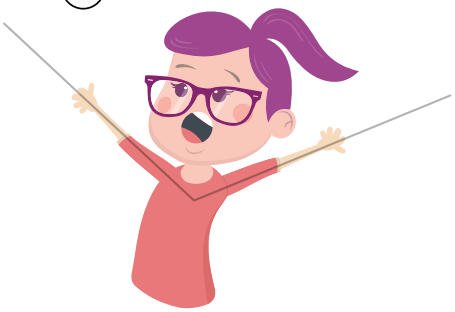

GRADOS	CLASIFICACIÓN

d

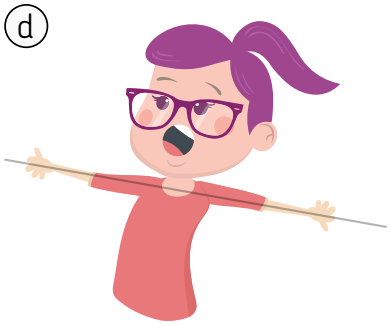

GRADOS	CLASIFICACIÓN

e

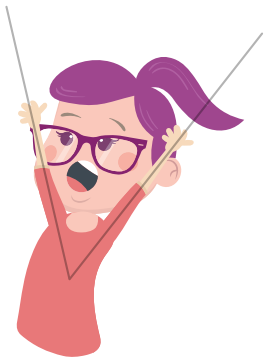

GRADOS	CLASIFICACIÓN

f

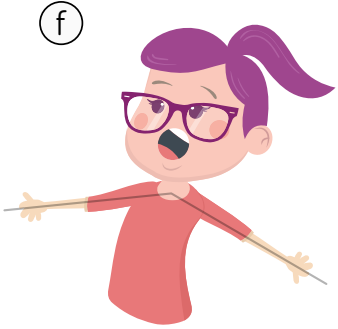

GRADOS	CLASIFICACIÓN

CC BY NC SA
Francisco J. Franco Galvín
Ilustraciones LOS MATEAMIGOS