UNIDAD 11
Matemáticas

AR

Nombre y apellidos: .....

Curso: ..... **Fecha:** .....

1

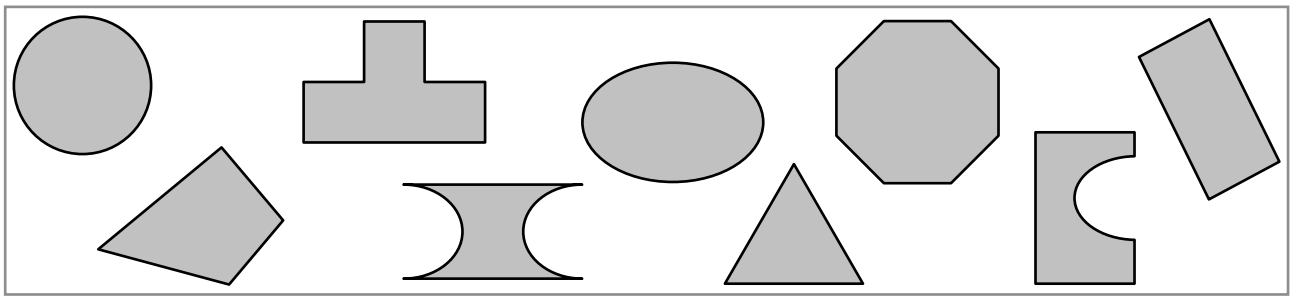

Rodea los polígonos y tacha los que no lo son.

2

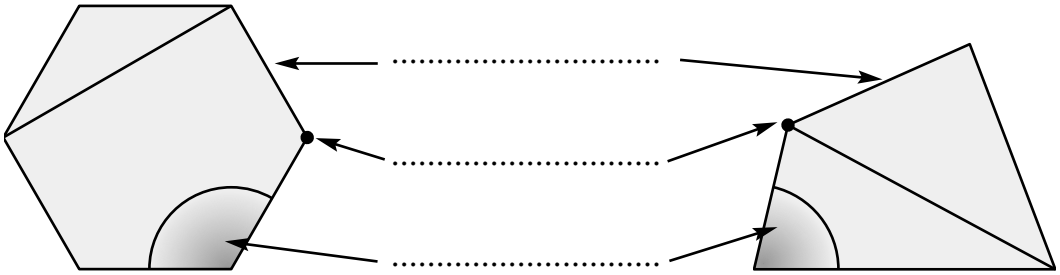

Nombra los elementos que se señalan.

3

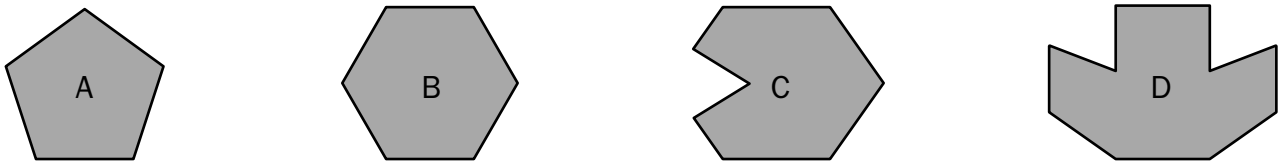

Nombra estos polígonos:

....

4

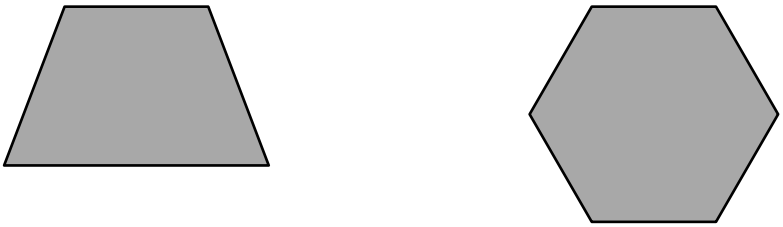

Traza todas las diagonales de estos polígonos:

© GRUPO ANAYA, S.A., Matemáticas 4.º Educación Primaria. Material fotocopiable autorizado.

UNIDAD 11
Matemáticas

AR

Nombre y apellidos: .....

Curso: ..... **Fecha:** .....

5

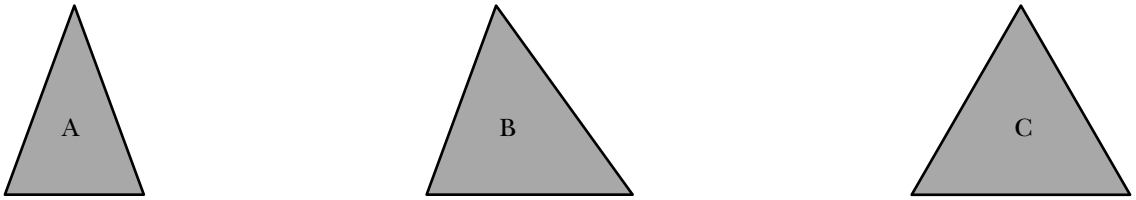

Clasifica estos triángulos según sus lados:

....

6

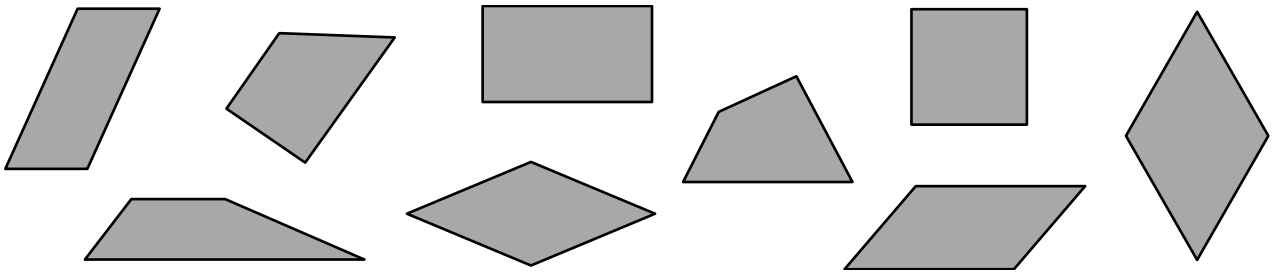

Rodea los cuadriláteros paralelogramos y tacha los que no lo son.

7

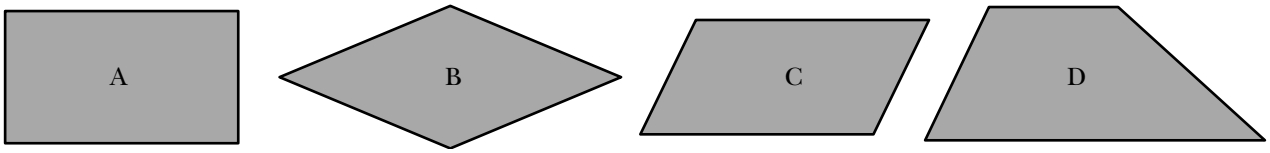

Nombra estos cuadriláteros:

....

8

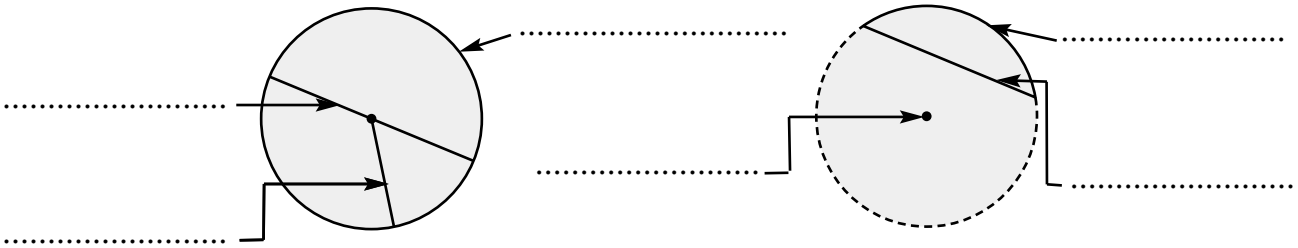

Nombra los elementos que se señalan.

© GRUPO ANAYA, S.A., Matemáticas 4.º Educación Primaria. Material fotocopiable autorizado.