MATEMÁTICAS 1

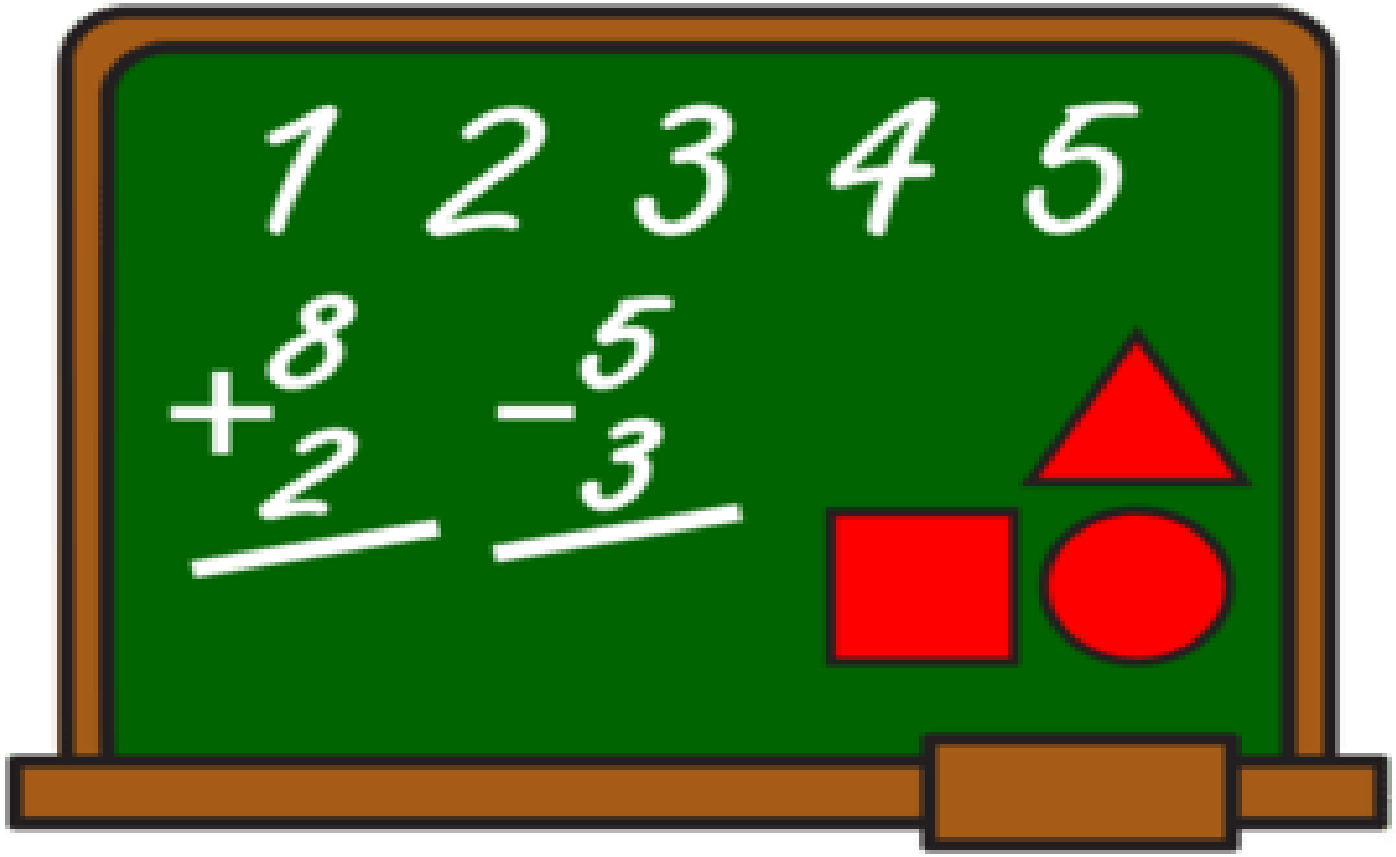

CONTENIDO

NÚMEROS HASTA EL 100

SERIACIONES

LÍNEA RECTA Y CURVA

LÍNEA ABIERTA Y CERRADA

HORIZONTAL, VERTICAL, INCLINADO

SIMÉTRICO Y ASIMÉTRICO

MAYOR, MENOR, IGUAL QUE

ENTERO, MITAD Y DOBLE

INTRODUCCIÓN A LA SUMA Y RESTA

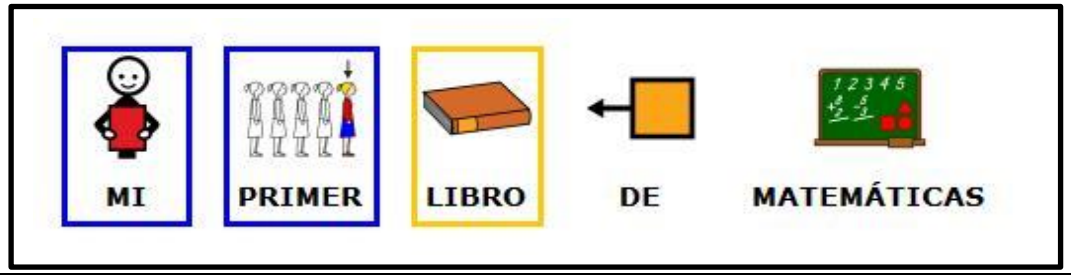

Contenido: EjerciTEA | Material de distribución GRATUÍTA. PROHIBIDO su uso con FINES LUCRATIVOS
Autor pictogramas: Sergio Palao Procedencia: ARASAAC (http://arasaac.org) Licencia: CC (BY-NC-SA).

LOS NÚMEROS

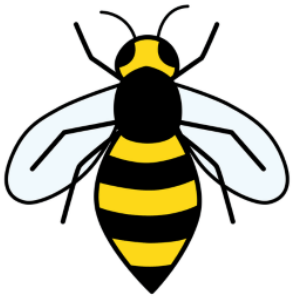	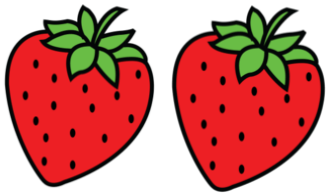	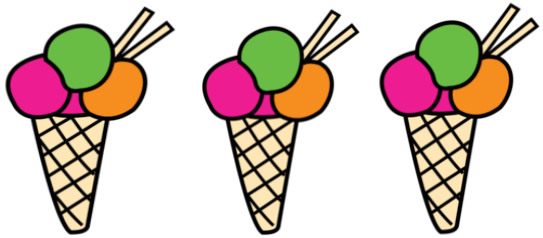	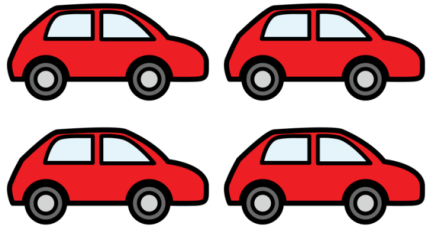
1	2	3	4

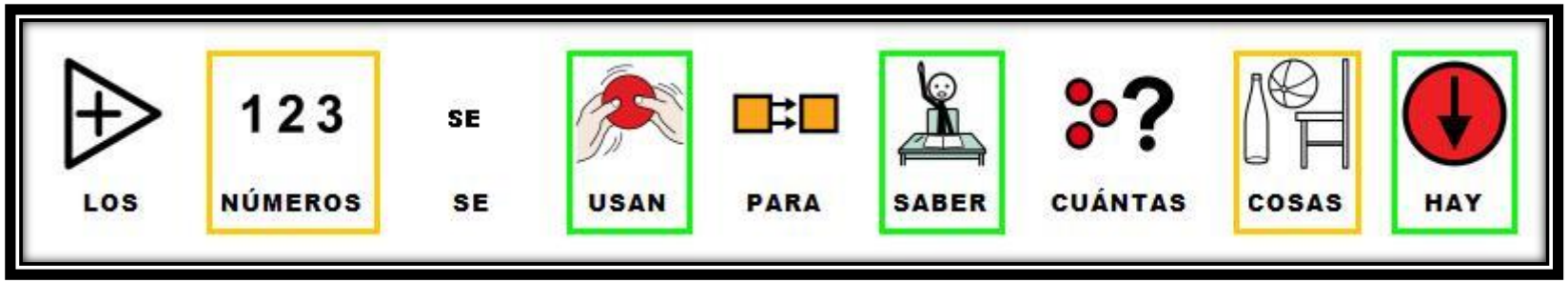

Contenido: EjerciTEA | Material de distribución GRATUÍTA. PROHIBIDO su uso con FINES LUCRATIVOS
Autor pictogramas: Sergio Palao Procedencia: ARASAAC (http://arasaac.org) Licencia: CC (BY-NC-SA).

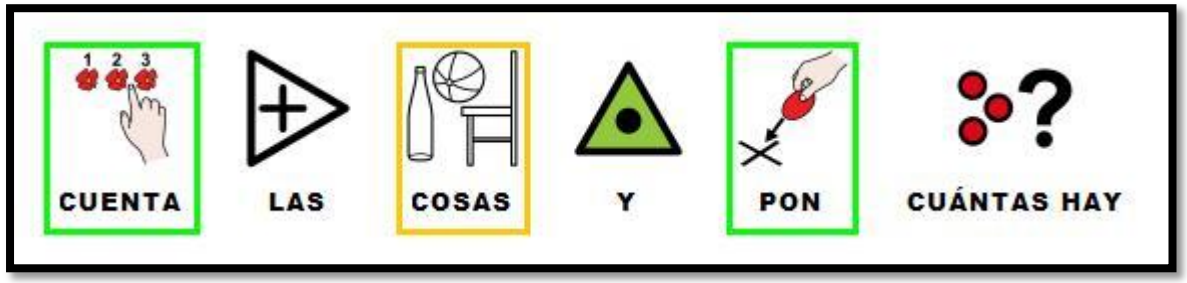
CUENTA
LAS
COSAS
Y
PON
CUÁNTAS HAY

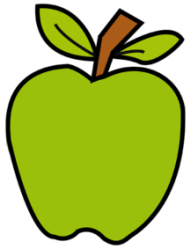	
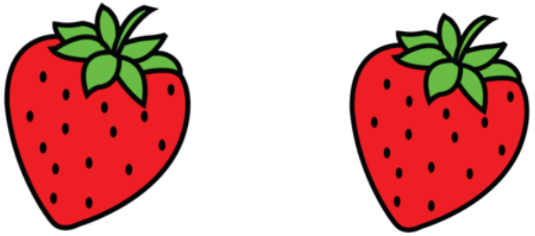	
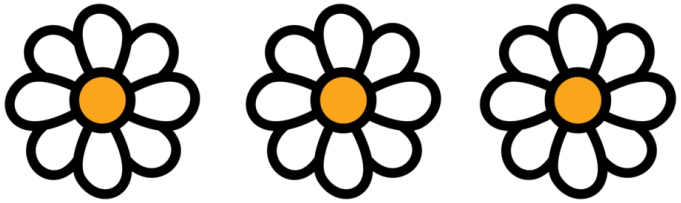	

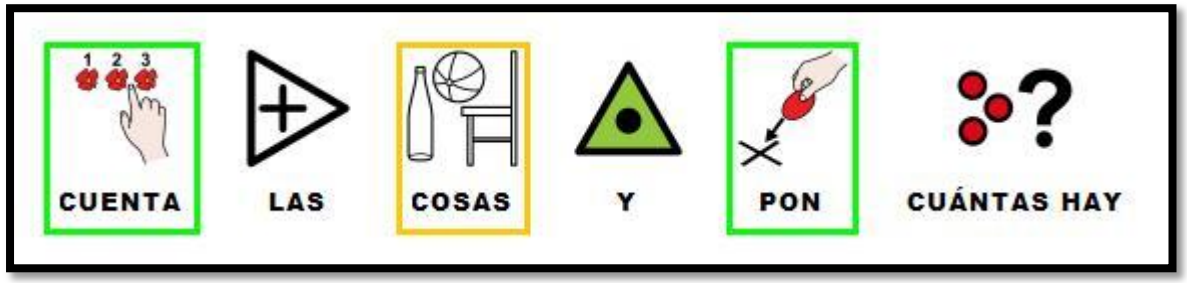

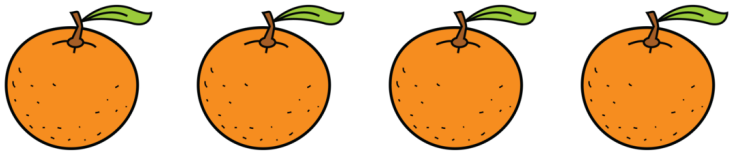	
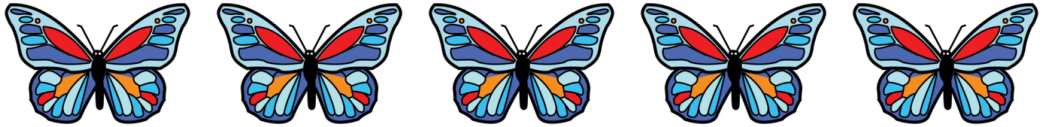	
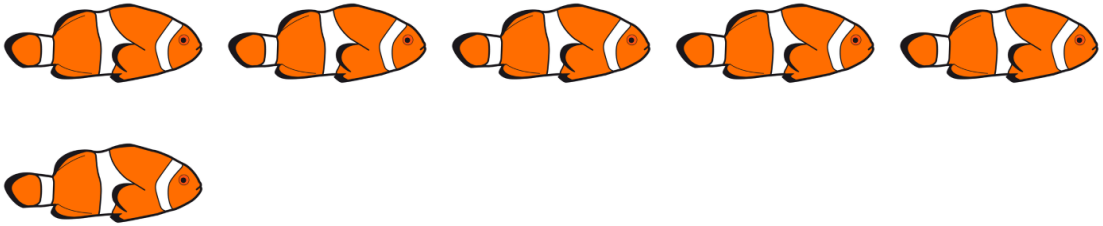	

Contenido: EjerciTEA | Material de distribución GRATUÍTA. PROHIBIDO su uso con FINES LUCRATIVOS
Autor pictogramas: Sergio Palao Procedencia: ARASAAC (http://arasaac.org) Licencia: CC (BY-NC-SA).

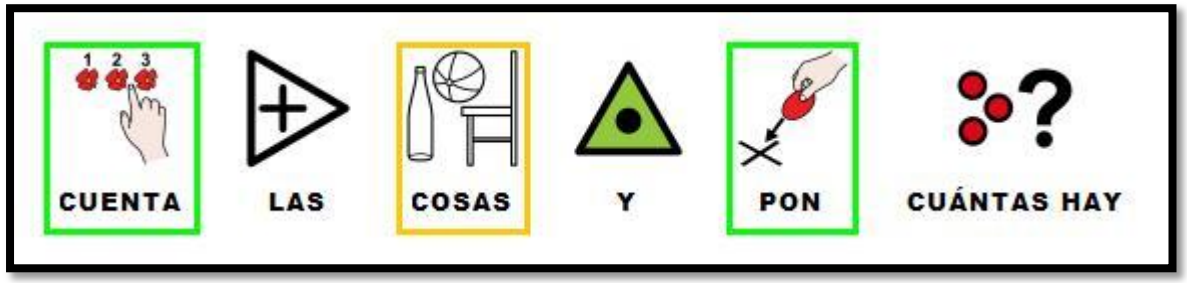
CUENTA
LAS
COSAS
Y
PON
CUÁNTAS HAY

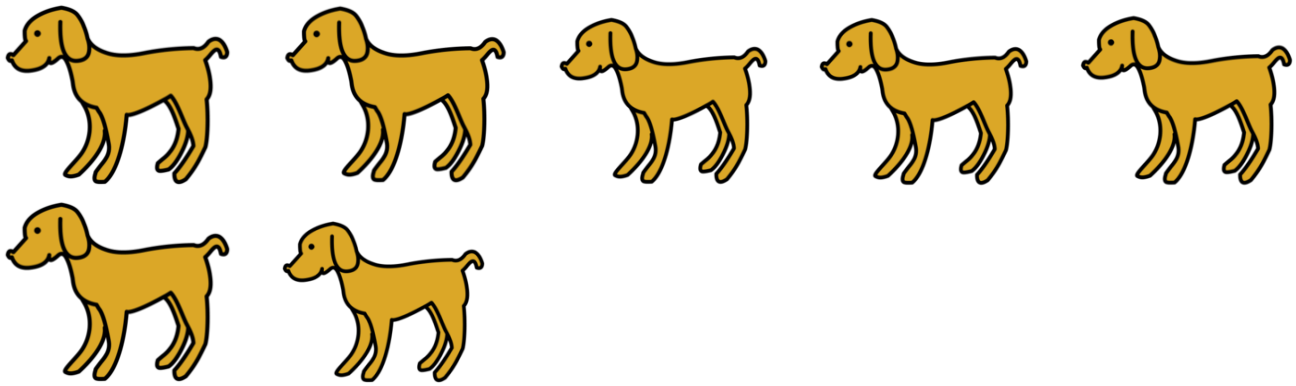	
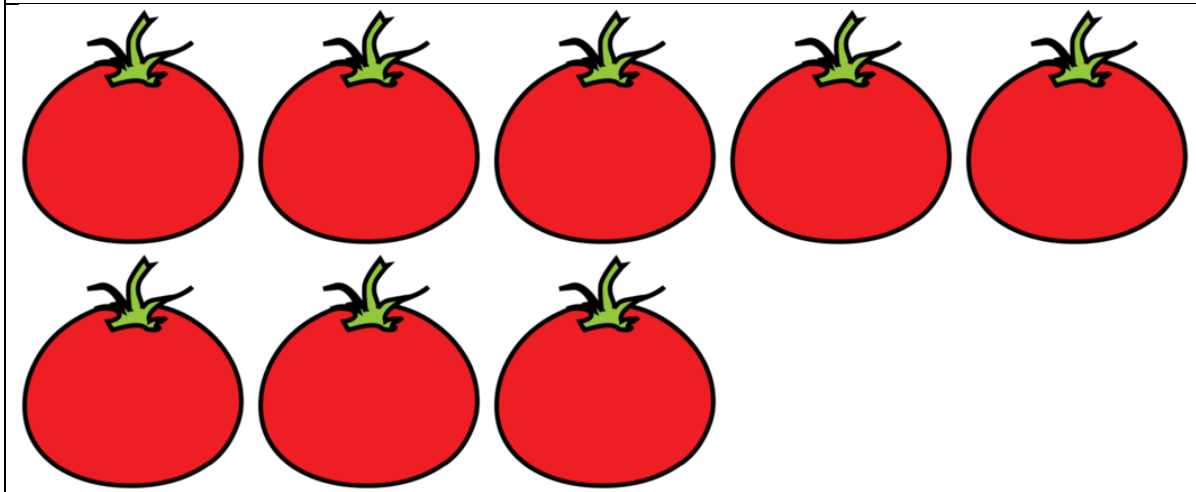	

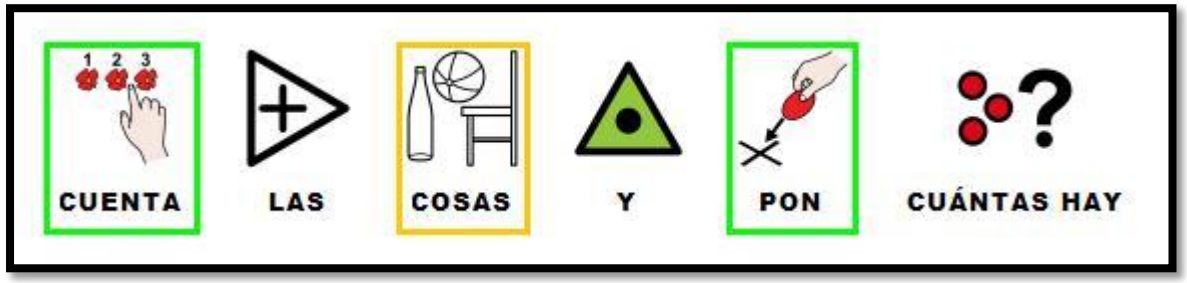
CUENTA
LAS
COSAS
Y
PON
CUÁNTAS HAY

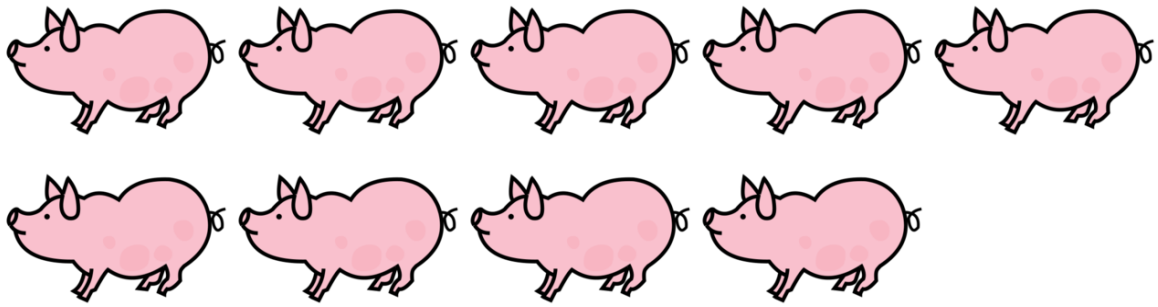	
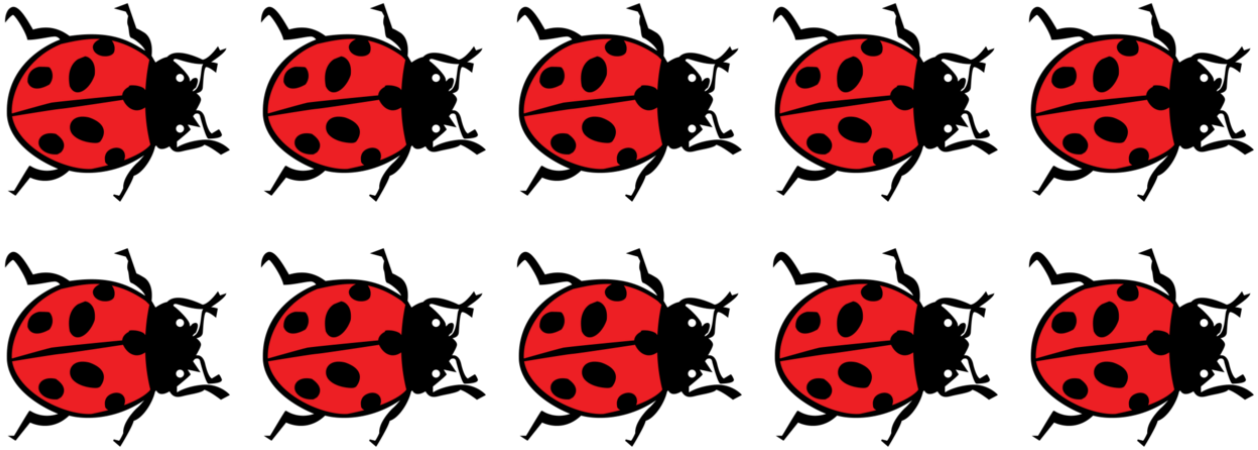	

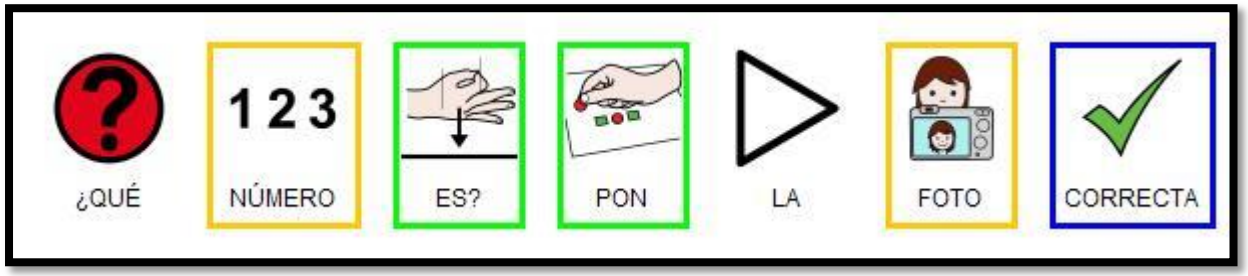

	3
	5
	2

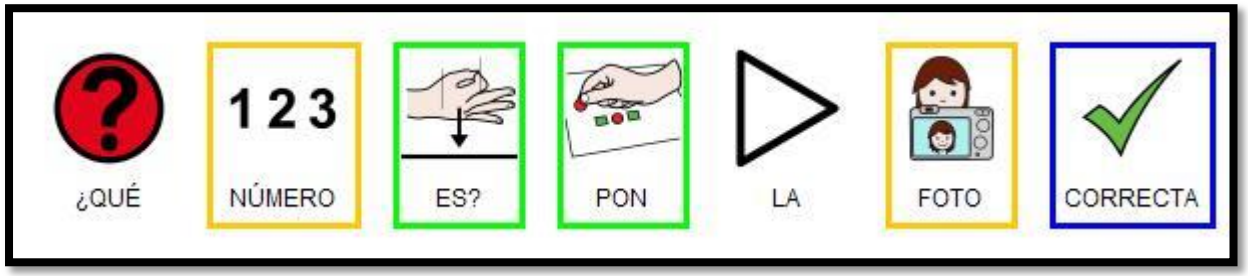

	8
	6
	1

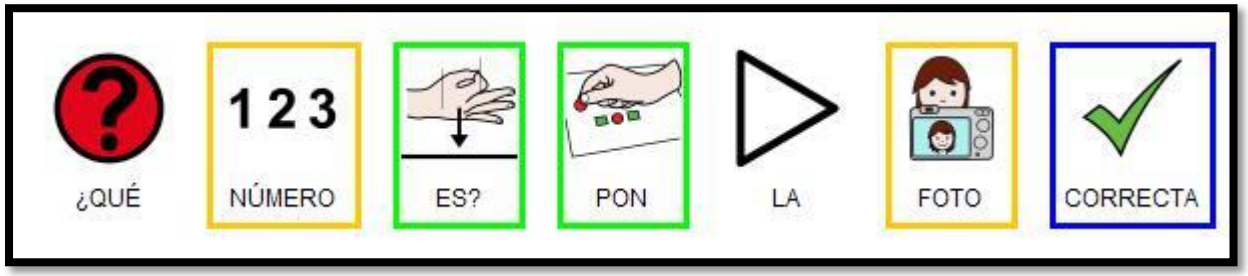

	4
	9

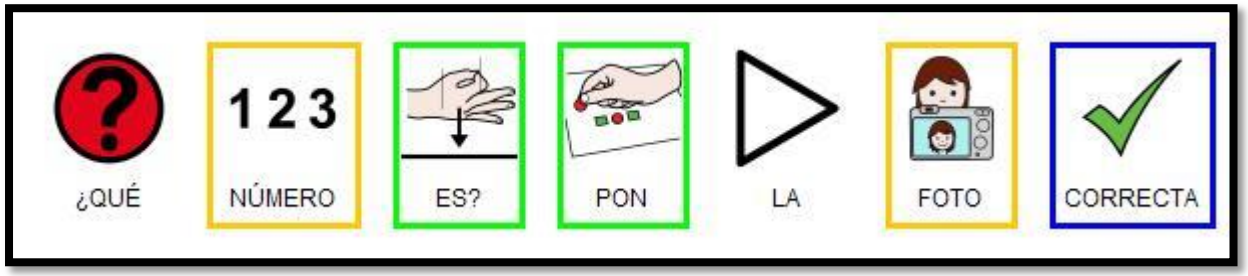

	10
	7

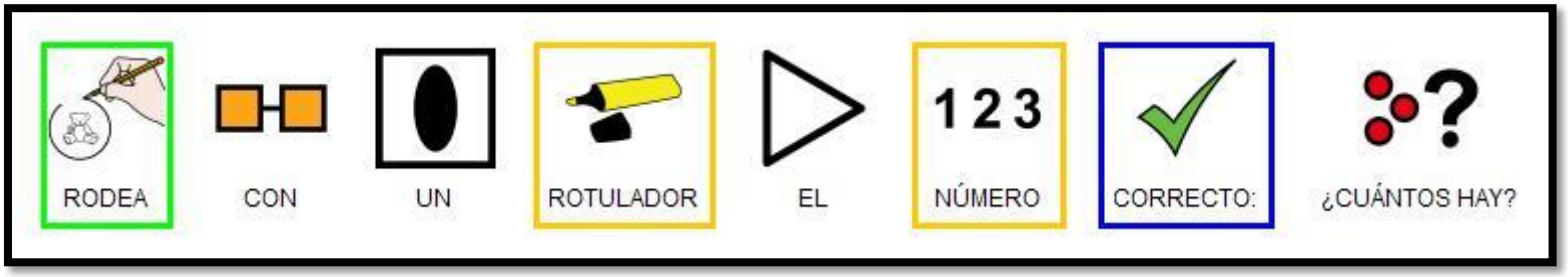

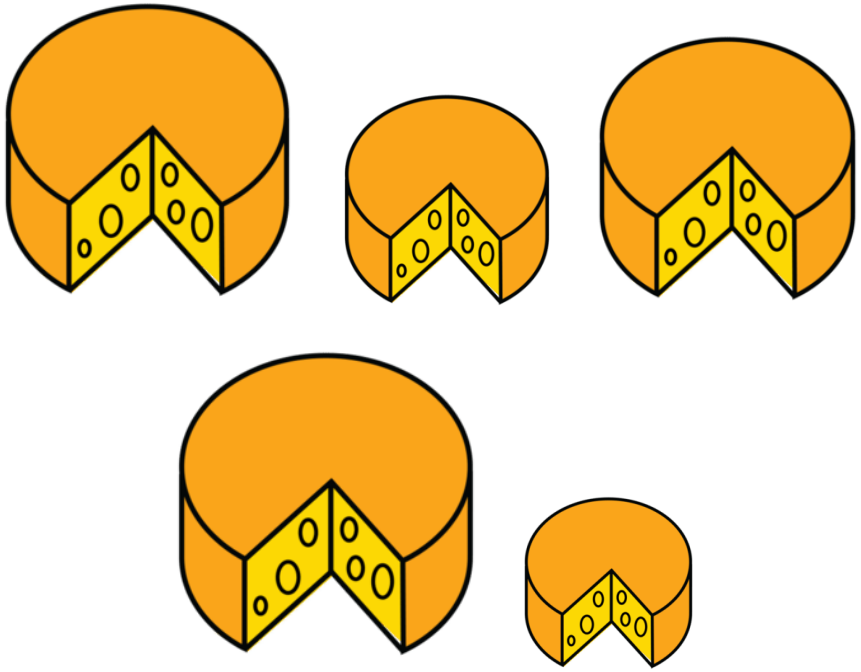

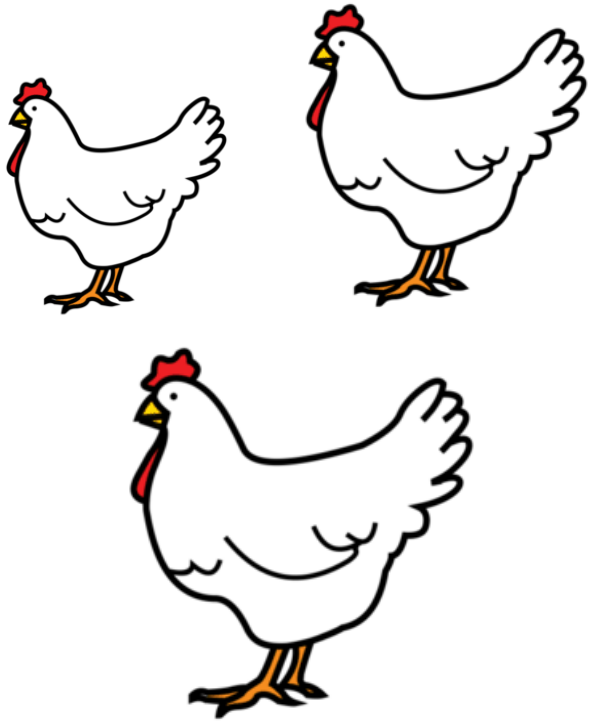

5	4	6	5	3	4

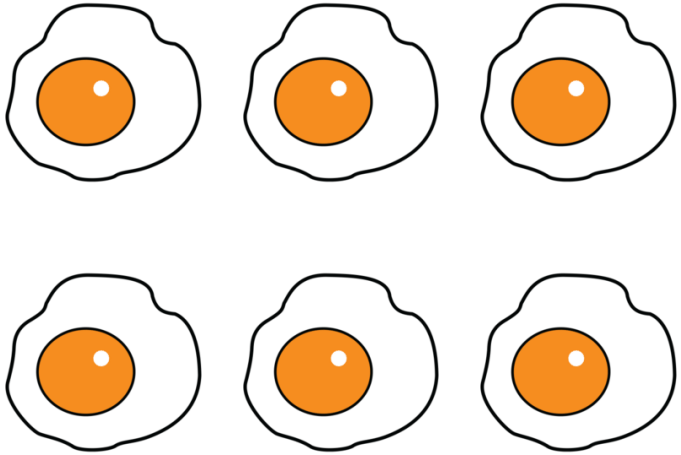

5	4	6

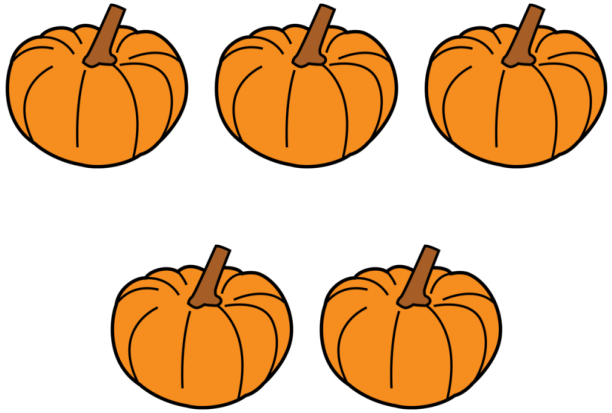

5	3	4

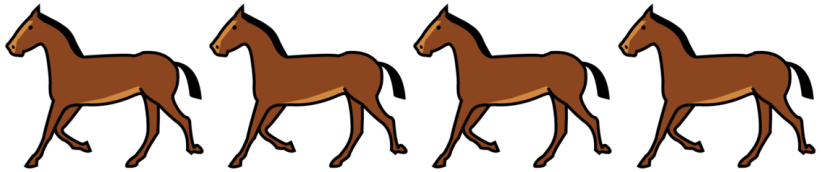

2	4	3

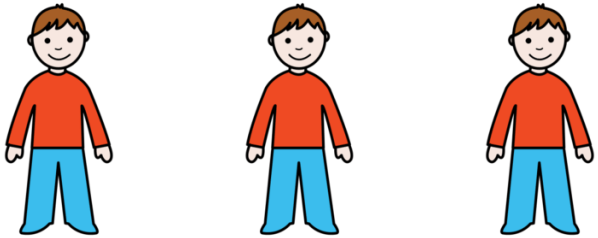

8	3	4

Contenido: EjerciTEA | Material de distribución GRATUÍTA. PROHIBIDO su uso con FINES LUCRATIVOS
Autor pictogramas: Sergio Palao Procedencia: ARASAAC (http://arasaac.org) Licencia: CC (BY-NC-SA).

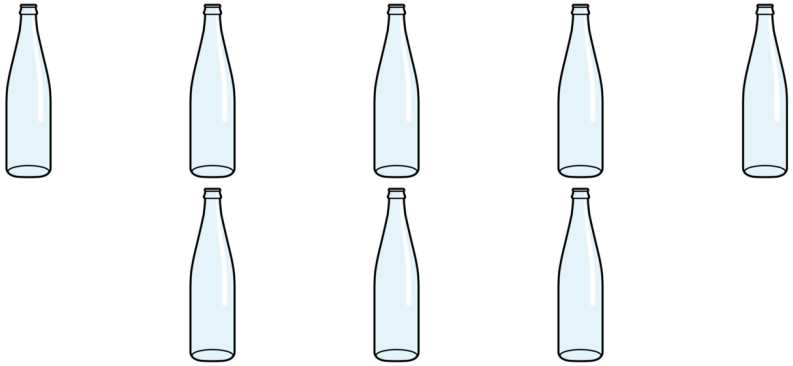

7	8	6

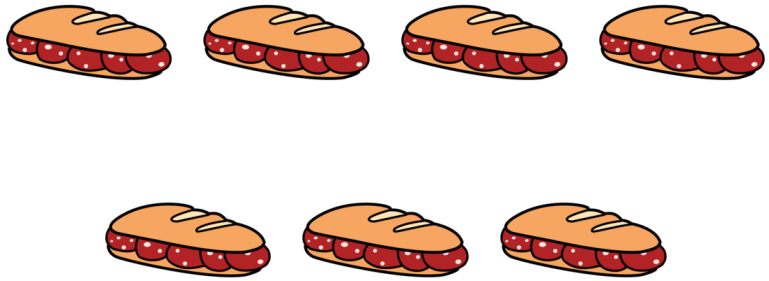

7	4	9

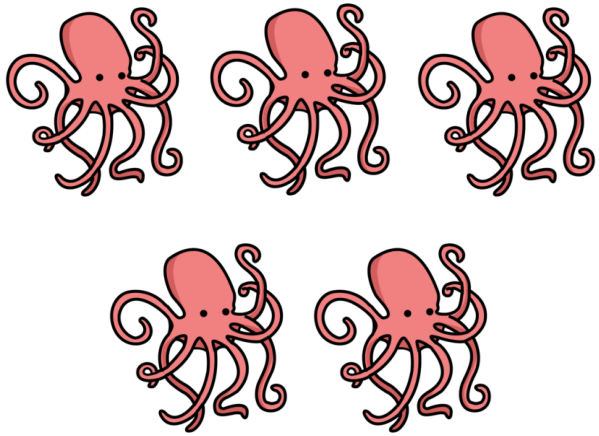

5	4	6

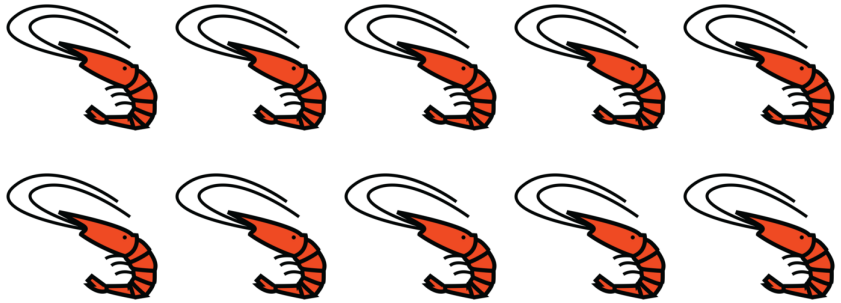

5	3	4

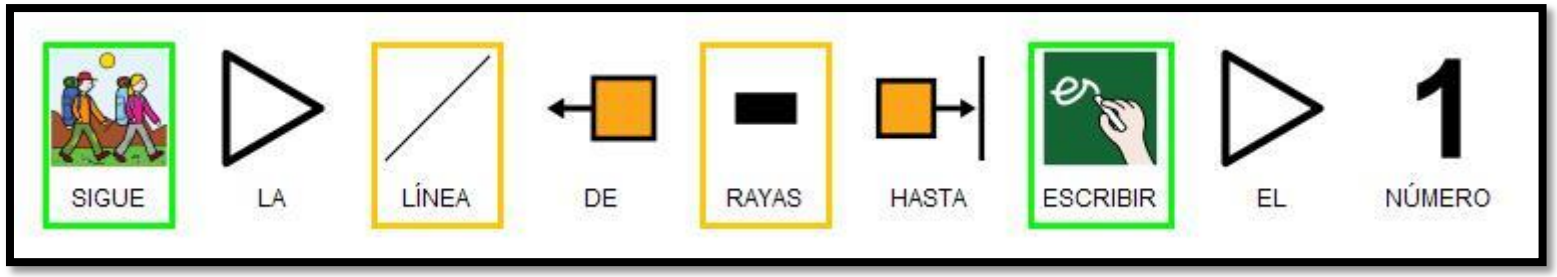

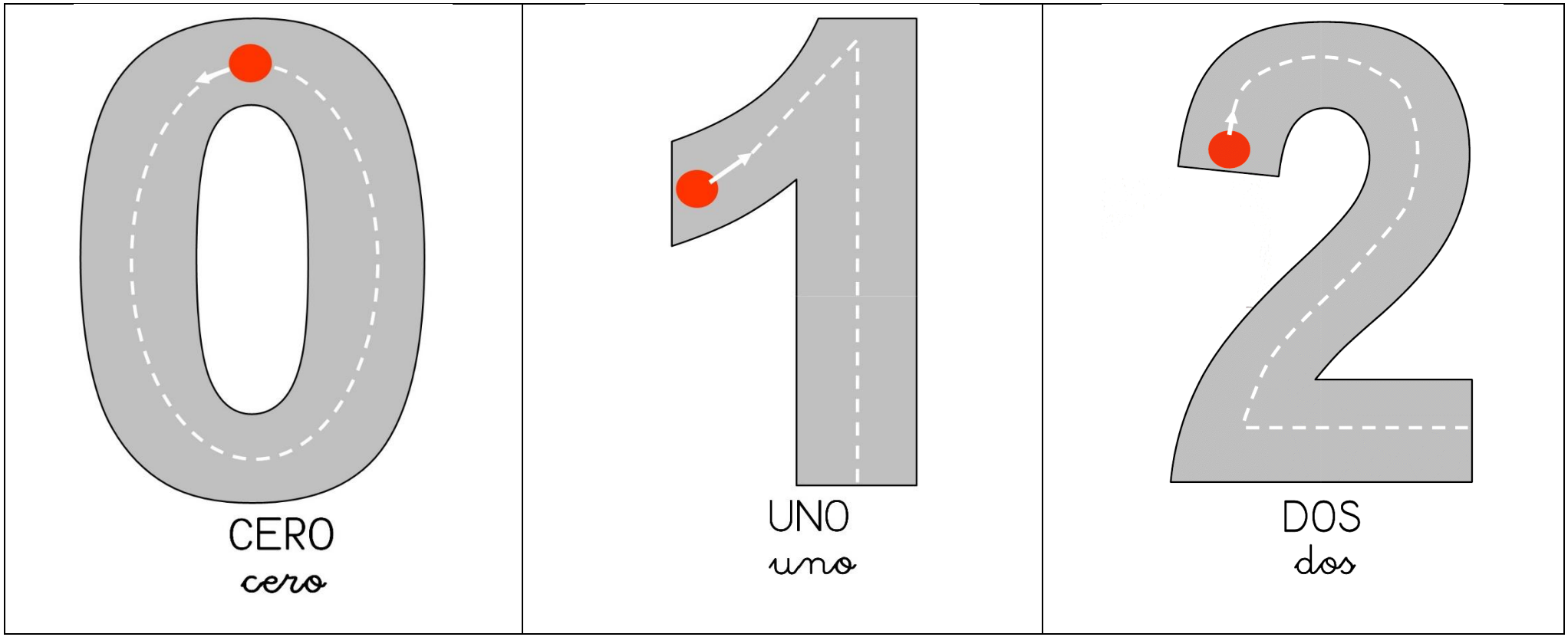

SIGUE
LA
LÍNEA
DE
RAYAS
HASTA
ESCRIBIR
EL
1
NÚMERO

0
CERO
cero
1
UNO
uno
2
DOS
dos

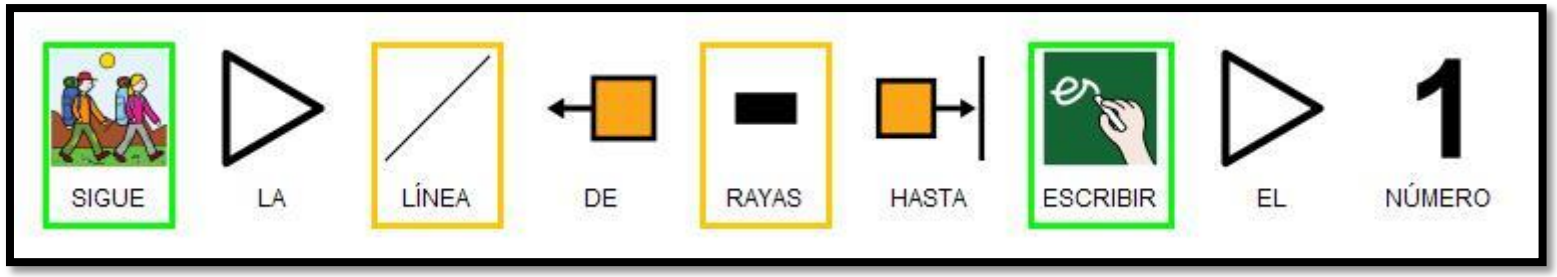

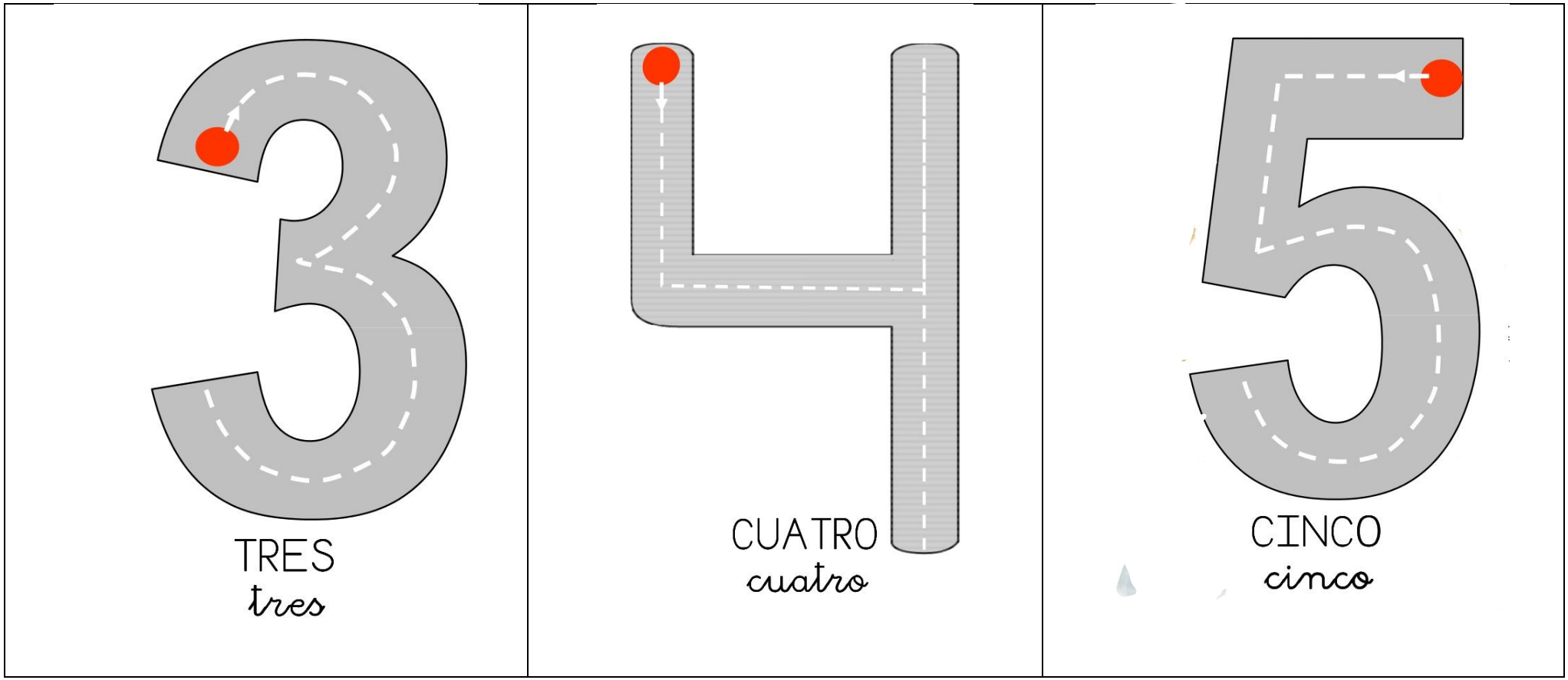

SIGUE
LA
LÍNEA
DE
RAYAS
HASTA
ESCRIBIR
EL
1
NÚMERO

3
TRES
tres
4
CUATRO
cuatro

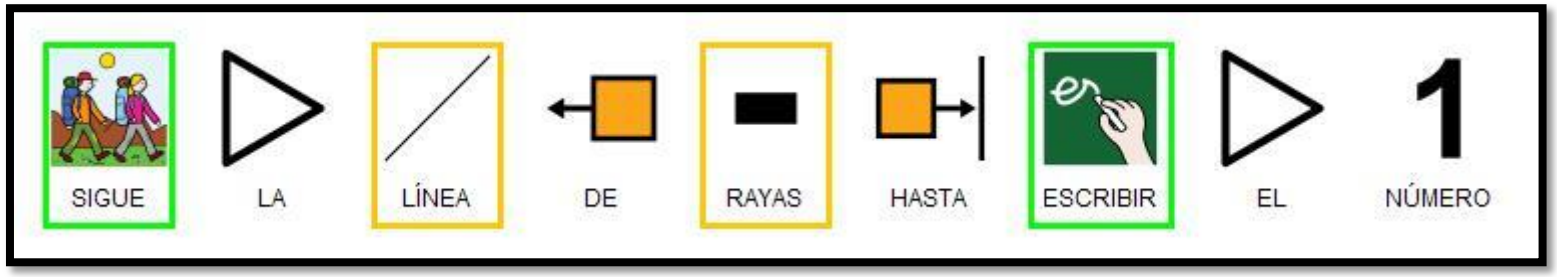

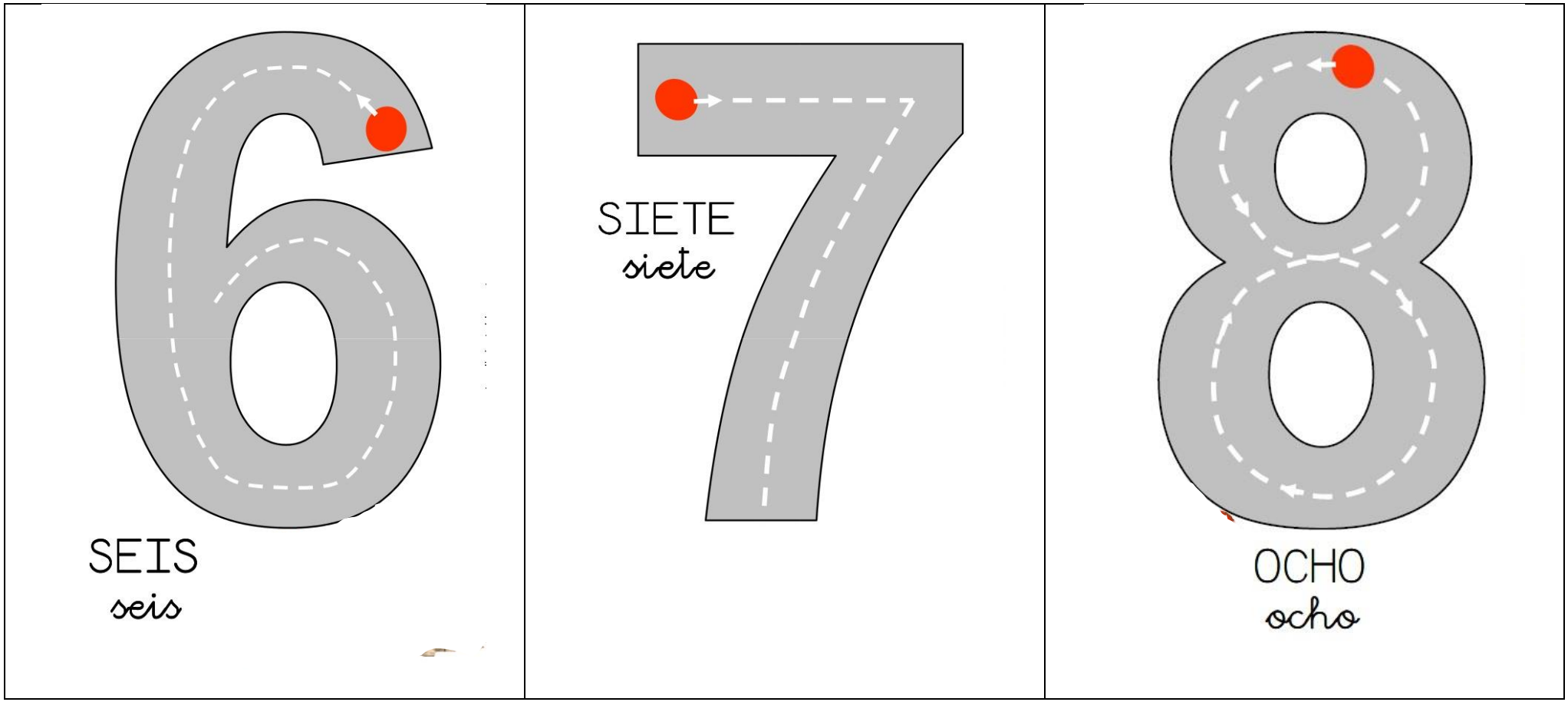

5
CINCO
cinco

Contenido: EjerciTEA | Material de distribución GRATUÍTA. PROHIBIDO su uso con FINES LUCRATIVOS
Autor pictogramas: Sergio Palao Procedencia: ARASAAC (http://arasaac.org) Licencia: CC (BY-NC-SA).

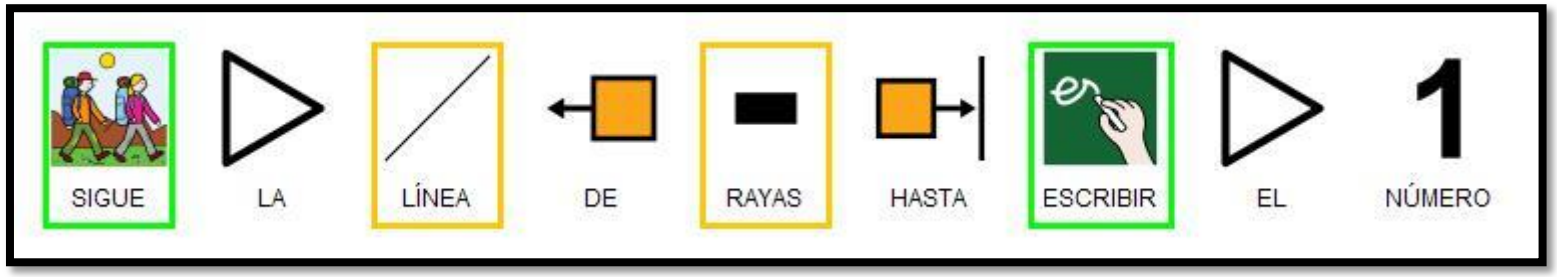

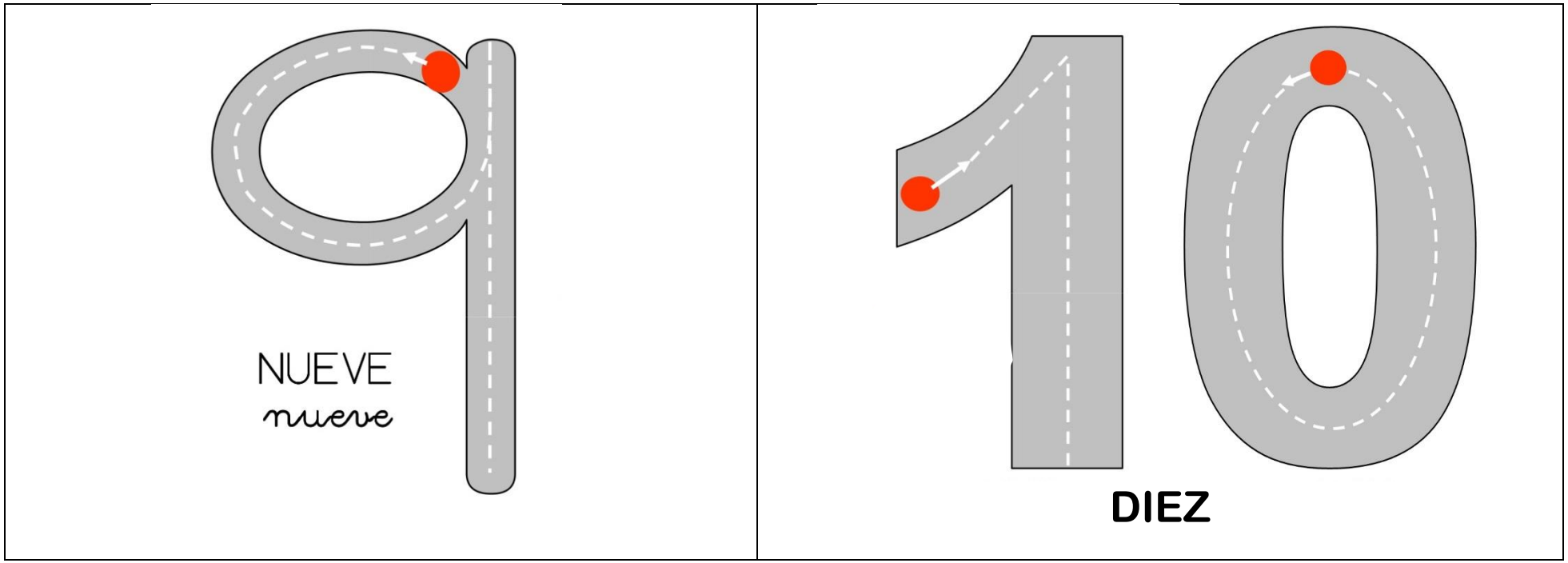

SIGUE
LA
LÍNEA
DE
RAYAS
HASTA
ESCRIBIR
EL
1
NÚMERO

NUEVE
nueve
10
DIEZ

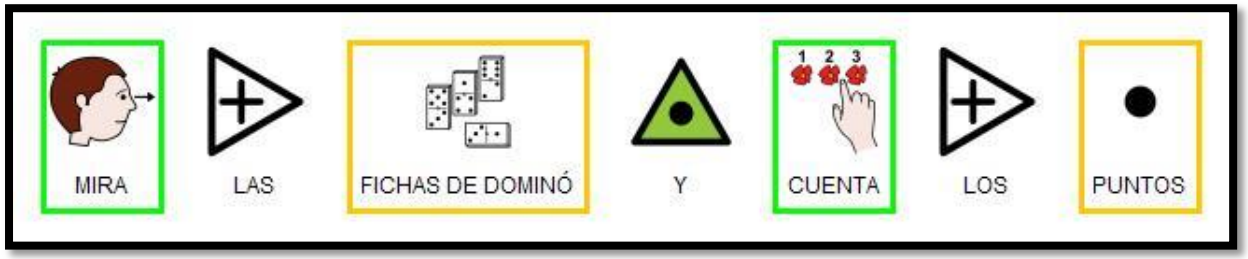

0	0
6	3
3	5
2	2

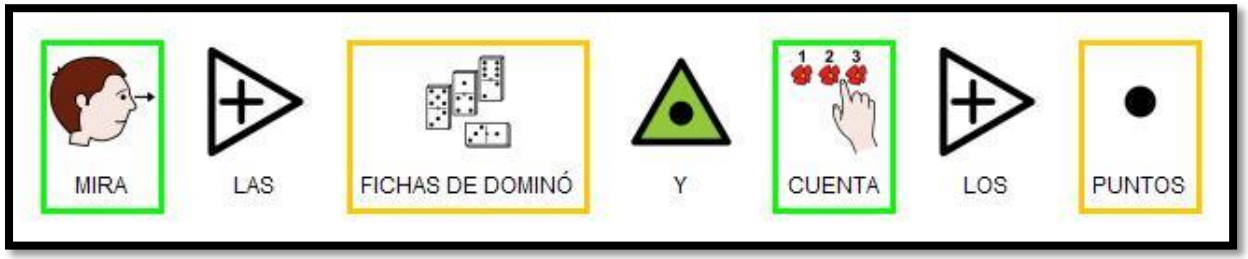

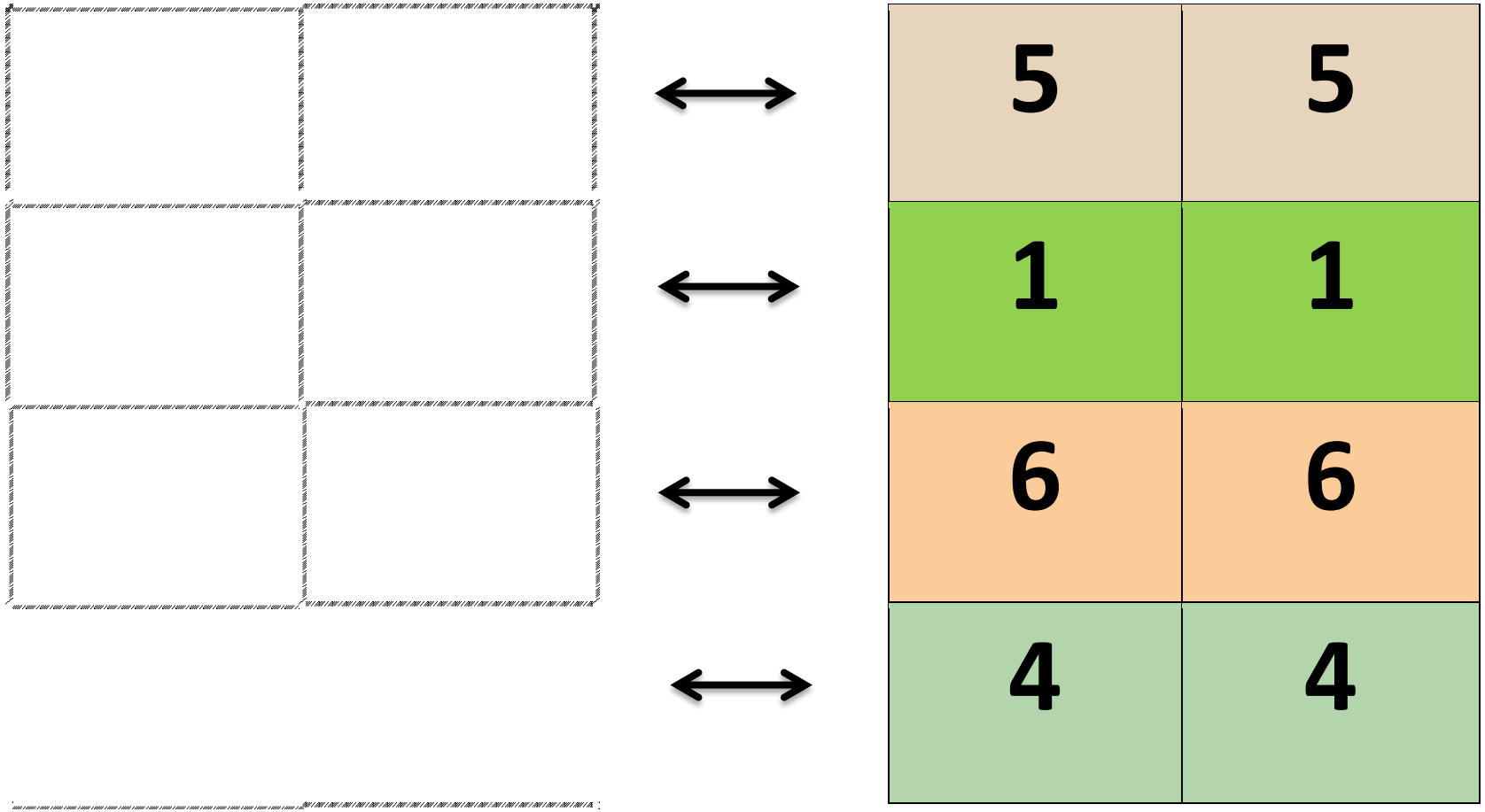

MIRA
LAS
FICHAS DE DOMINÓ
Y
CUENTA
LOS
PUNTOS

5 5
1 1
6 6
4 4

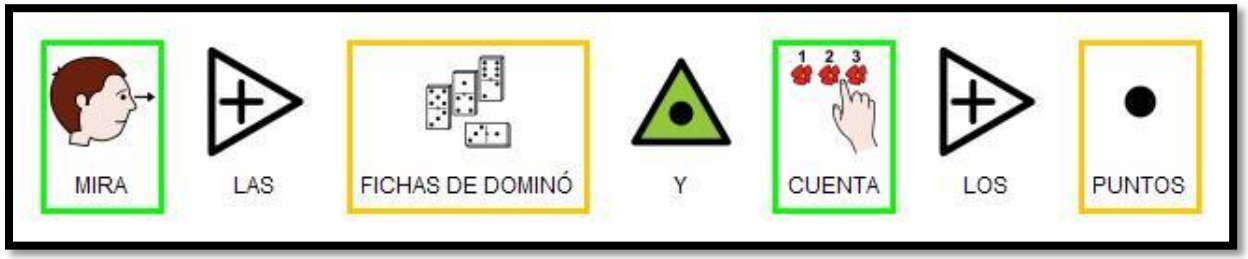

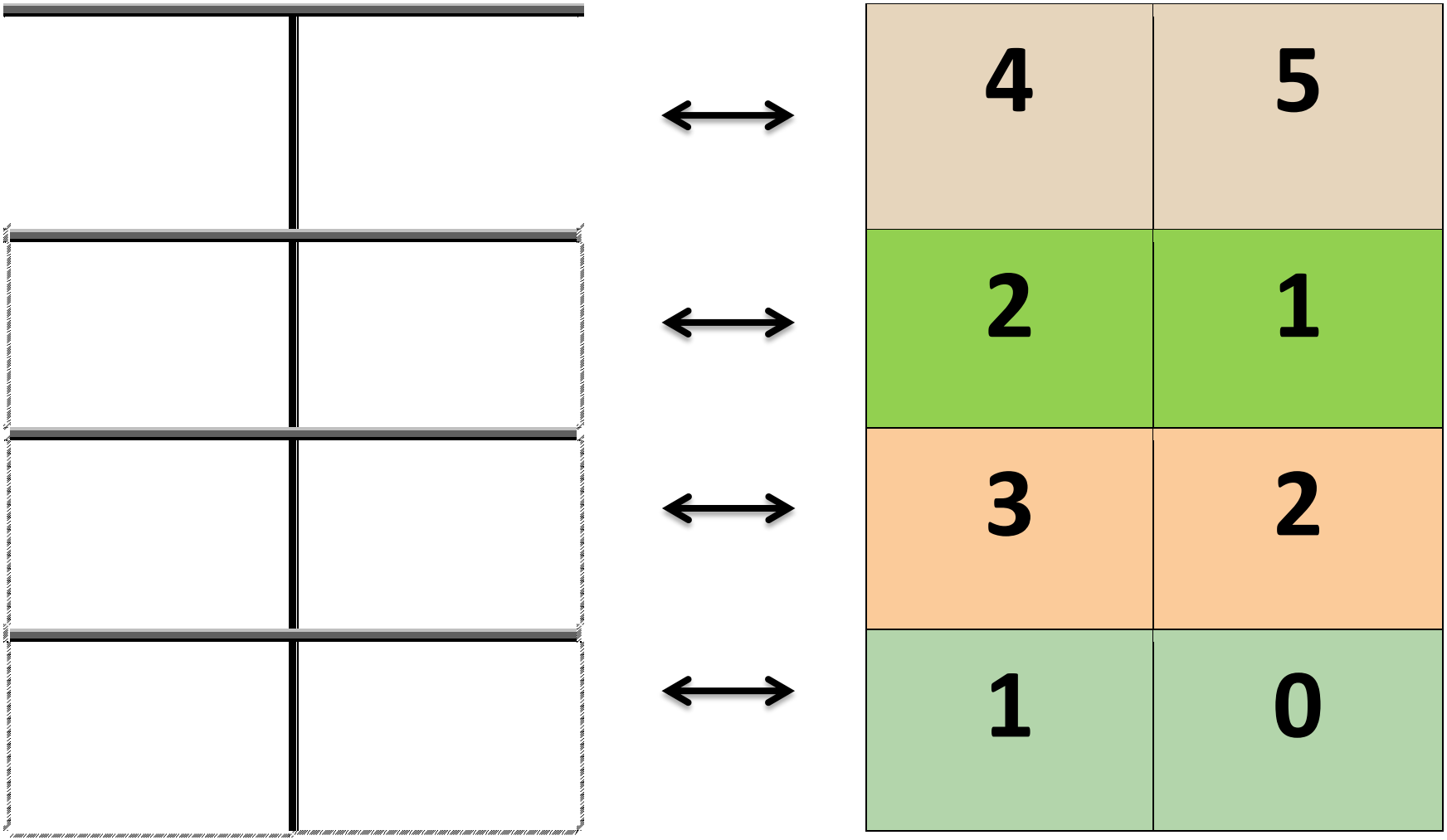

MIRA
LAS
FICHAS DE DOMINÓ
Y
CUENTA
LOS
PUNTOS

4
5
2
1
3
2
1
0

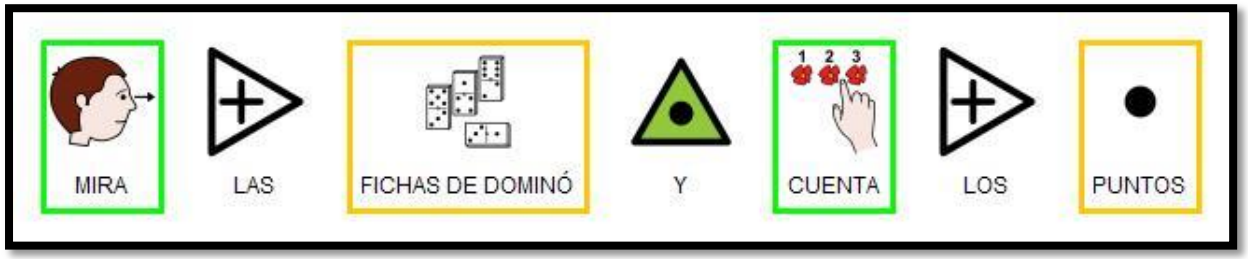

4	2
0	2
2	6
0	5

Contenido: EjerciTEA | Material de distribución GRATUÍTA. PROHIBIDO su uso con FINES LUCRATIVOS
Autor pictogramas: Sergio Palao Procedencia: ARASAAC (http://arasaac.org) Licencia: CC (BY-NC-SA).

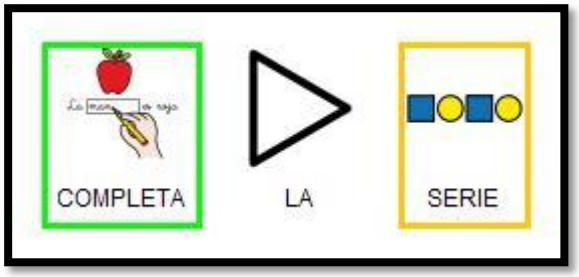
COMPLETA
LA
SERIE

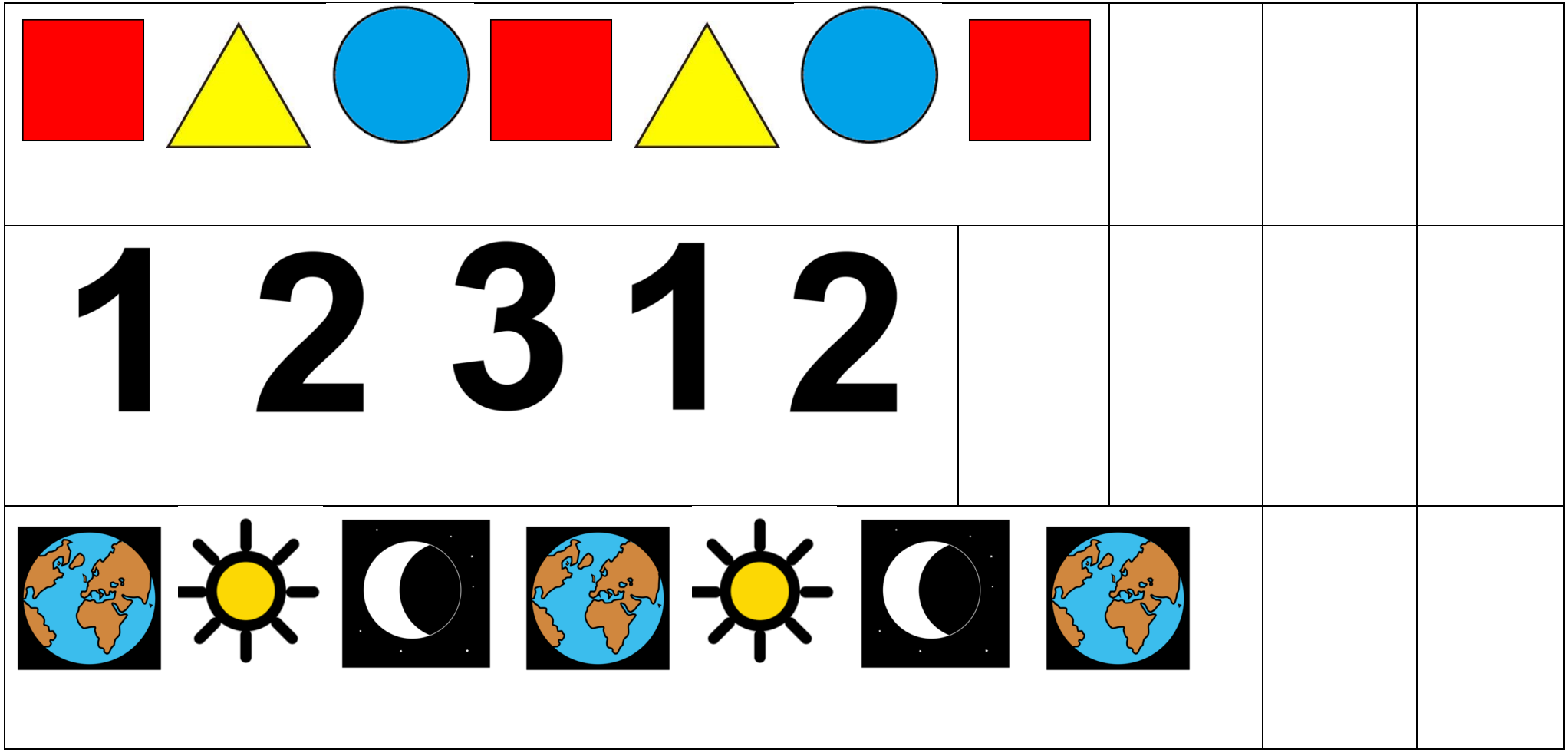
1 2 3 1 2

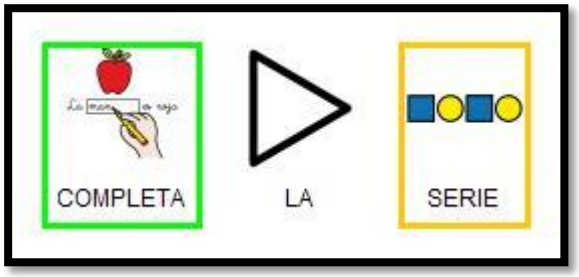

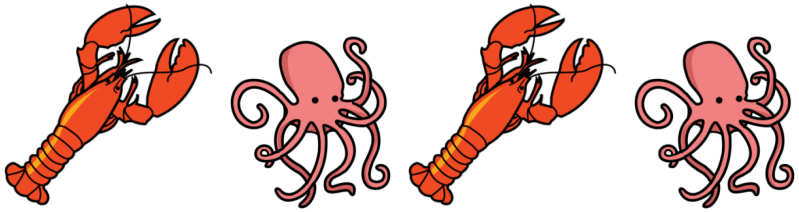

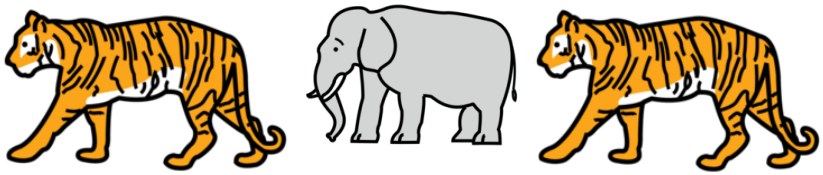

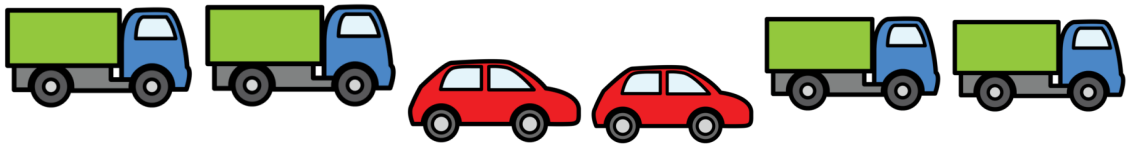

COMPLETA
LA
SERIE

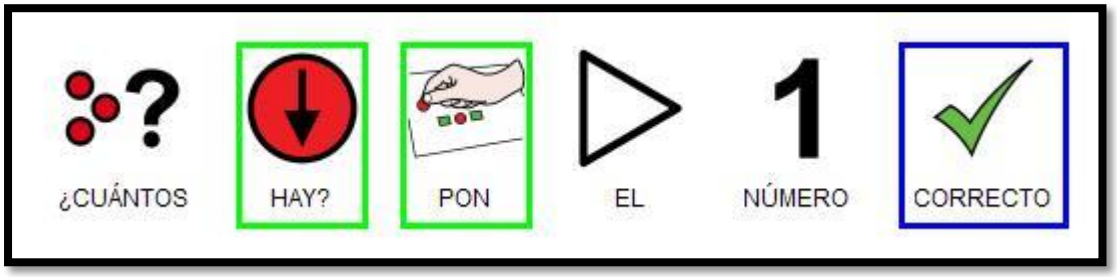

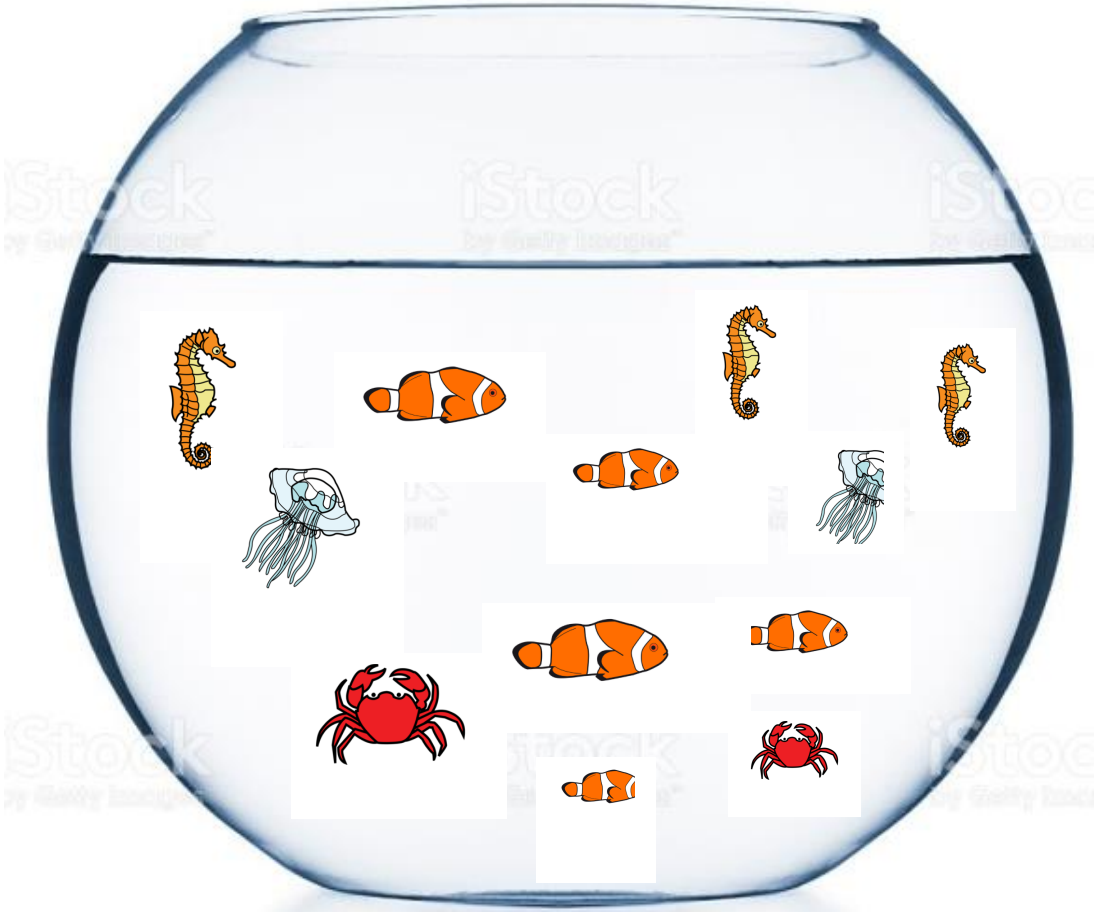

¿CUÁNTOS
HAY?
PON
EL
1
NÚMERO
CORRECTO

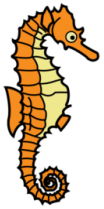	
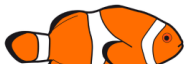	
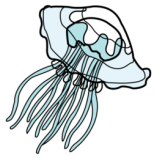	
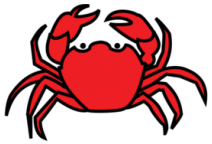	

ENTERO, MITAD y DOBLE

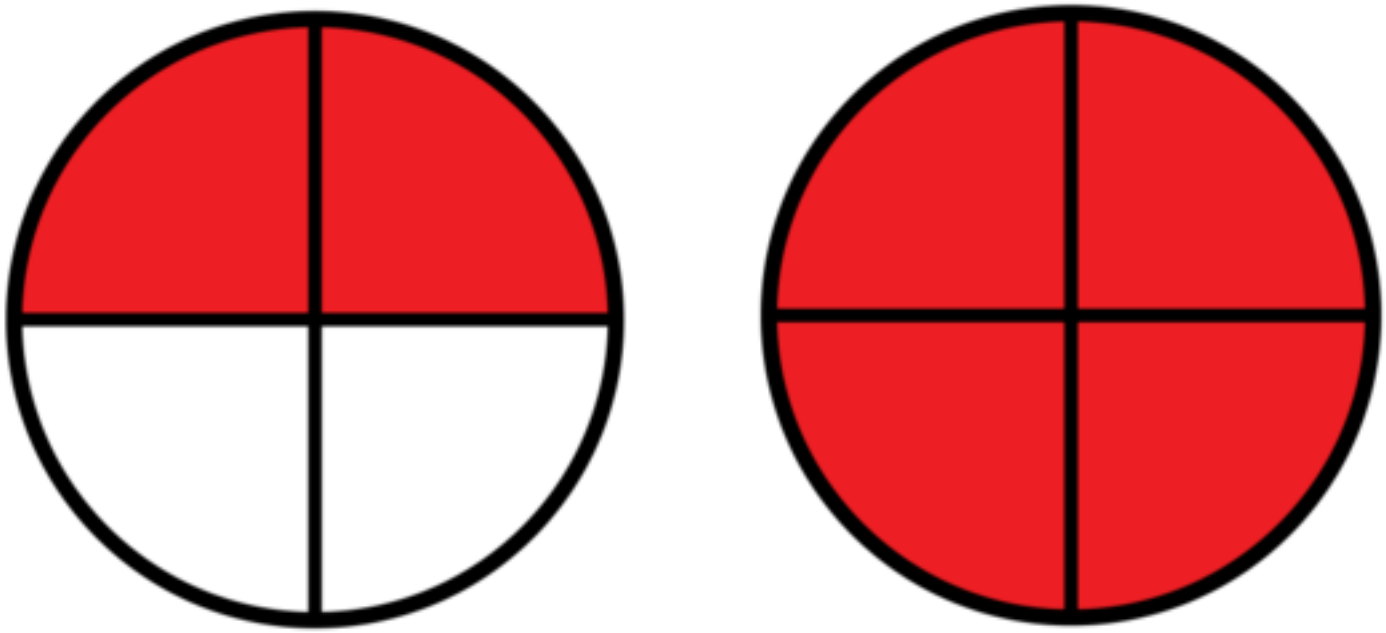

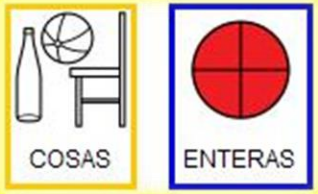	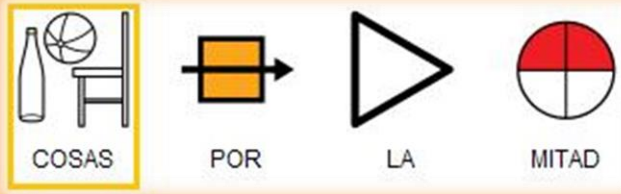	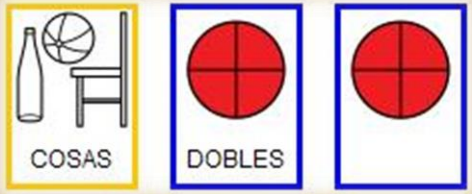
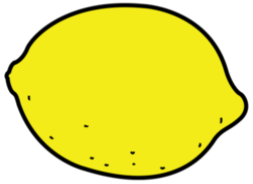	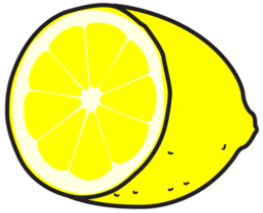	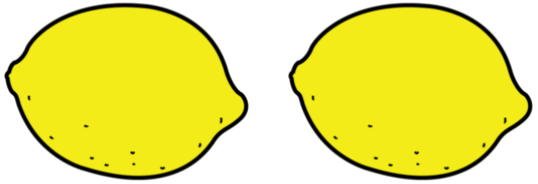 NA
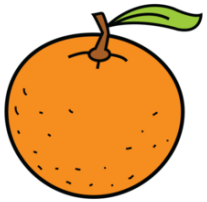	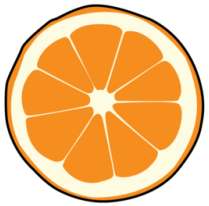	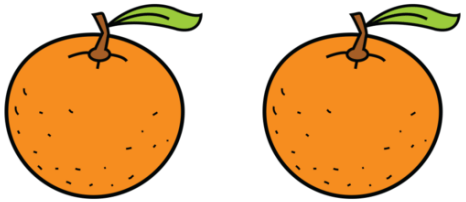
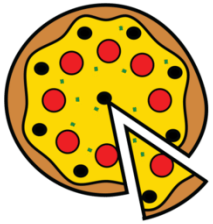	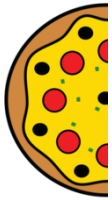	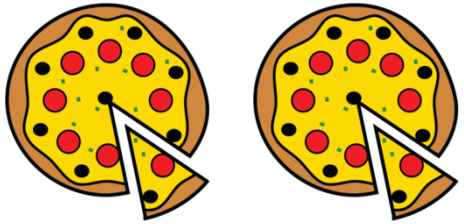
10	**5**	**20**

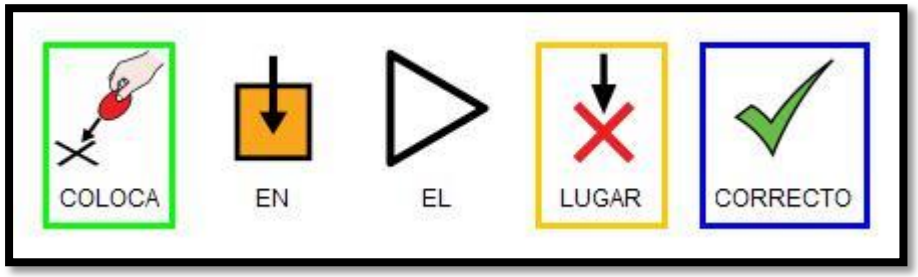

MITAD	ENTERO	DOBLE

Contenido: EjerciTEA | Material de distribución GRATUÍTA. PROHIBIDO su uso con FINES LUCRATIVOS
Autor pictogramas: Sergio Palao Procedencia: ARASAAC (http://arasaac.org) Licencia: CC (BY-NC-SA).

MITAD	ENTERO	DOBLE

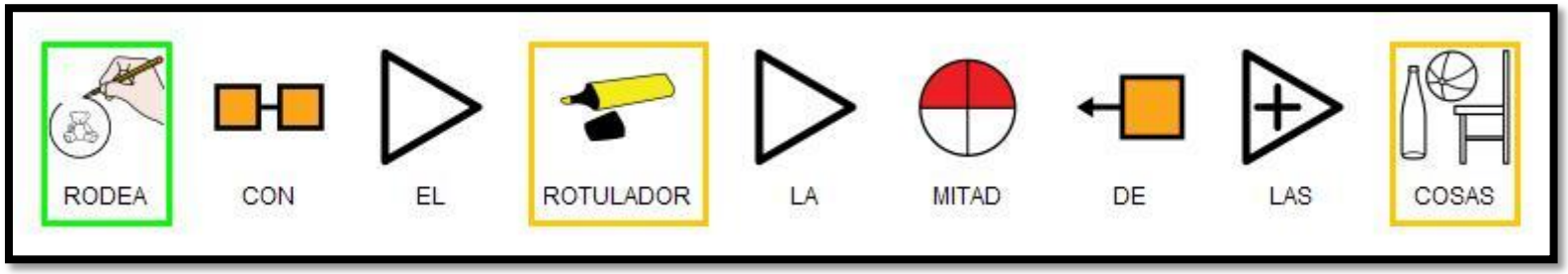

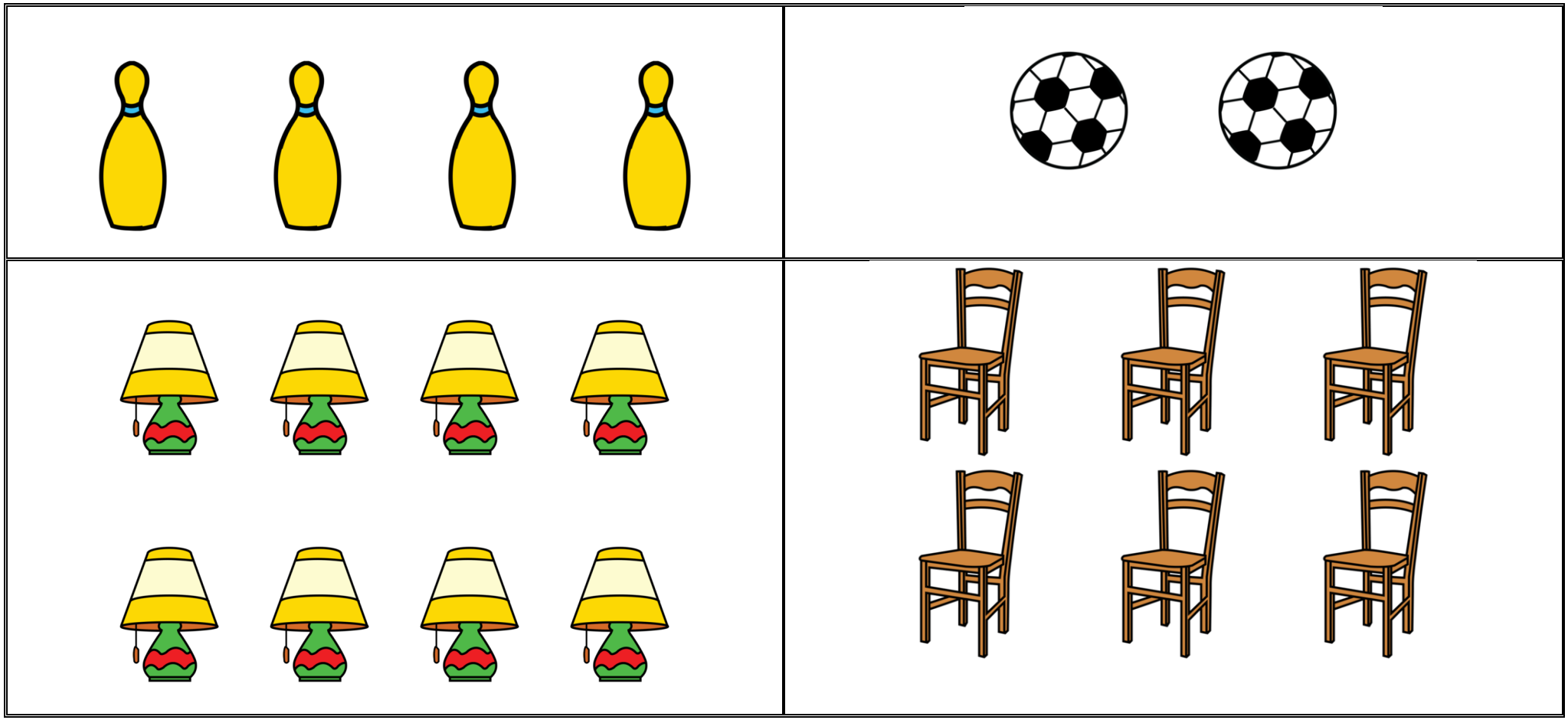

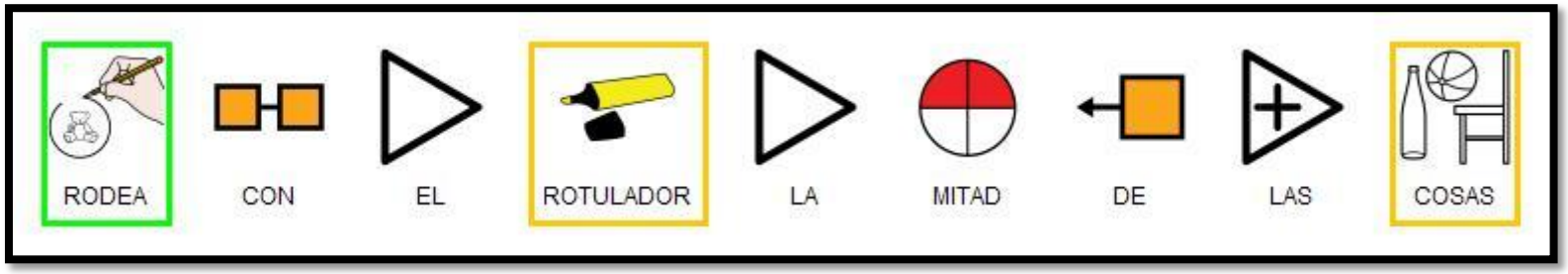

RODEA
CON
EL
ROTULADOR
LA
MITAD
DE
LAS
COSAS

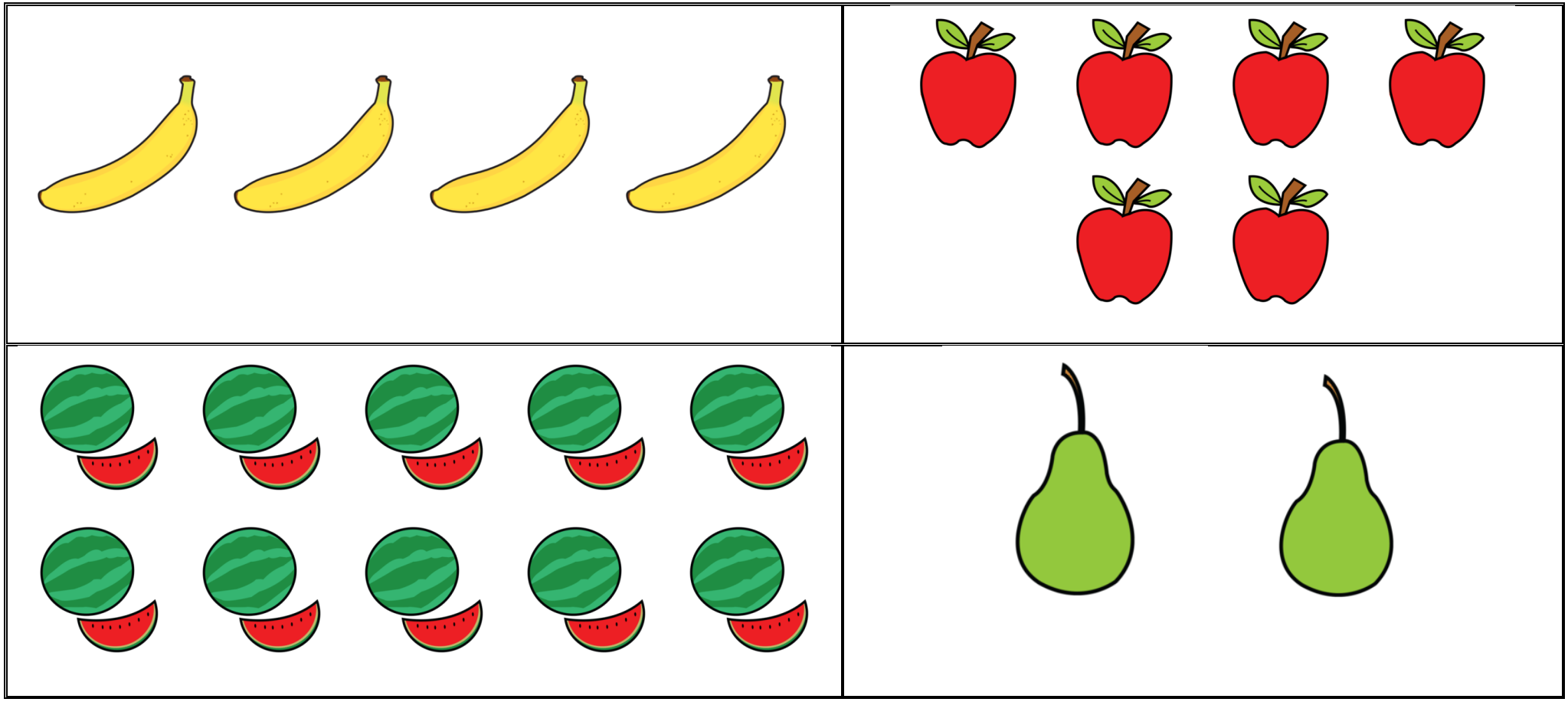

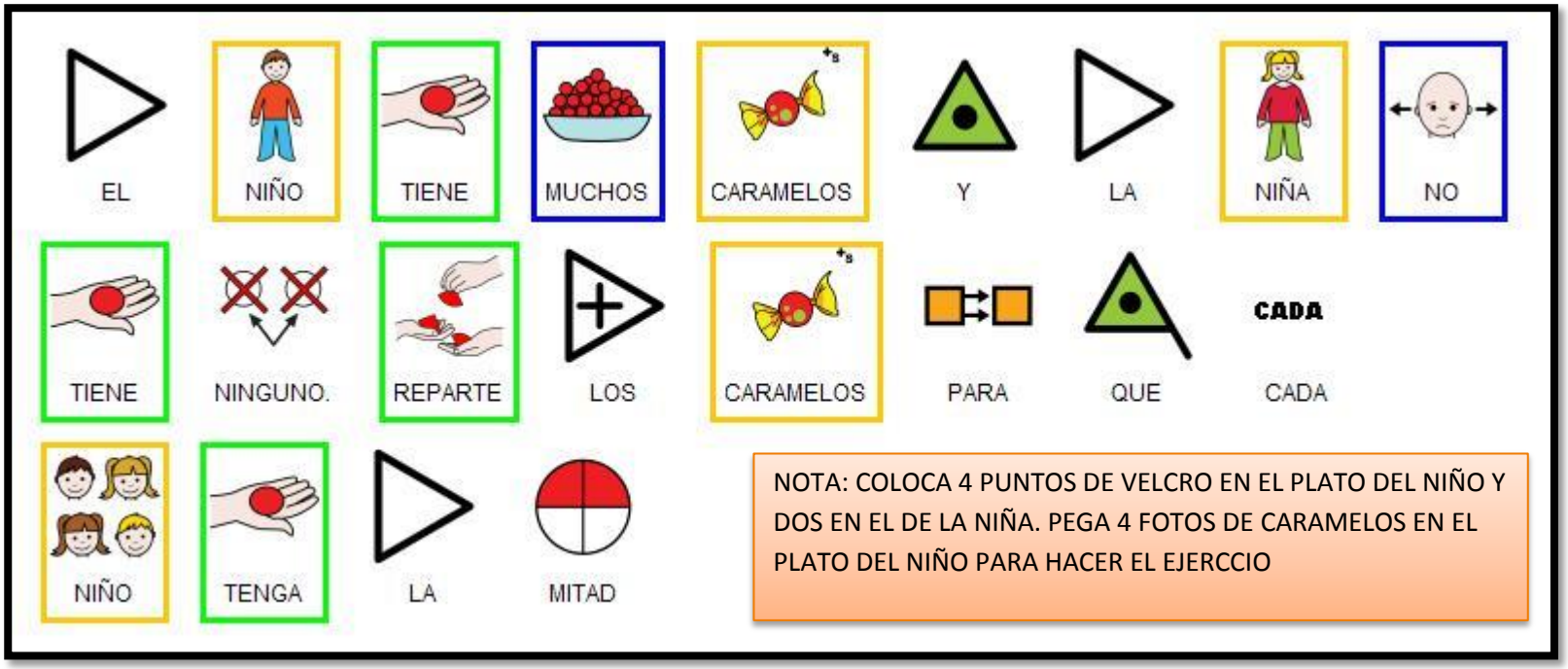

RODEA
CON
EL
ROTULADOR
LA
MITAD
DE
LAS
COSAS

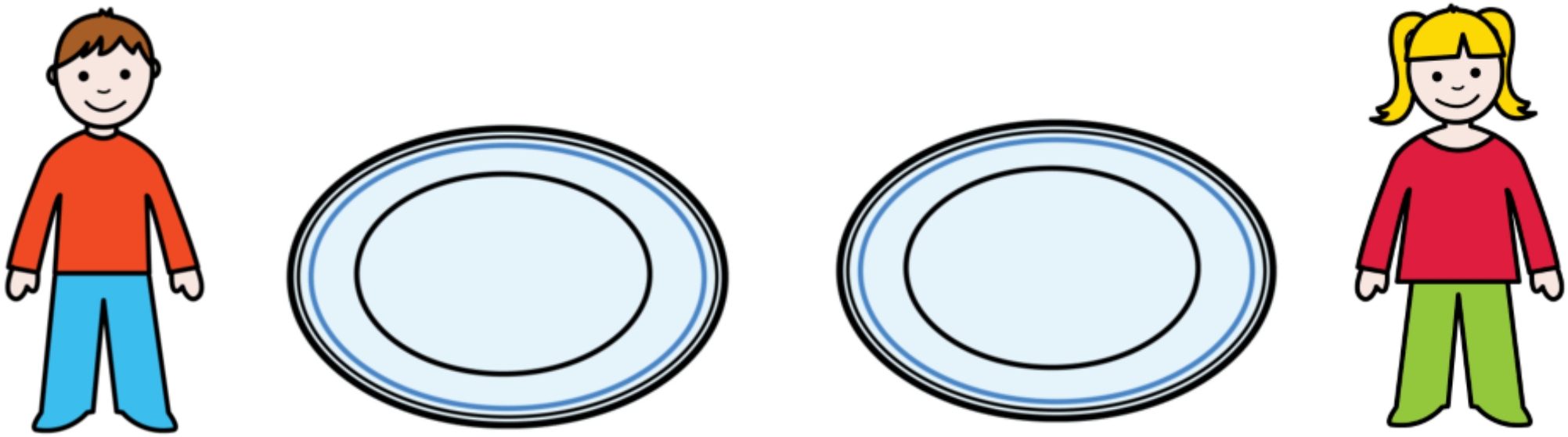

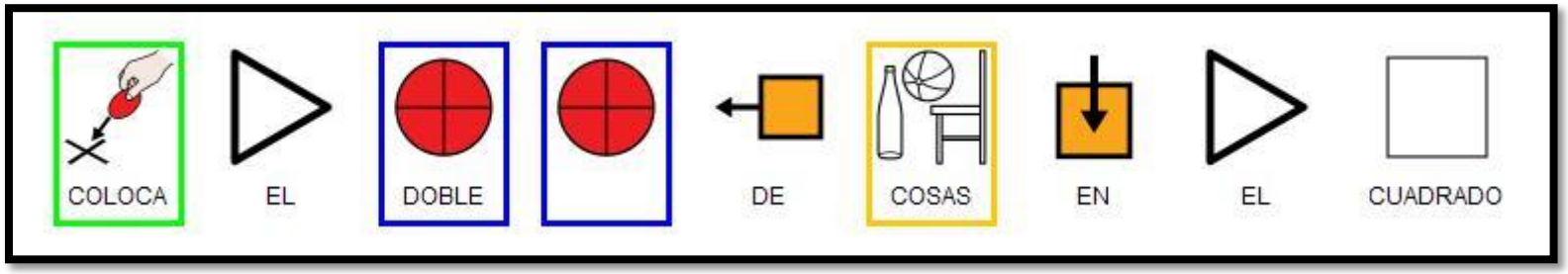

NOTA: COLOCA 4 PUNTOS DE VELCRO EN EL PLATO DEL NIÑO Y DOS EN EL DE LA NIÑA. PEGA 4 FOTOS DE CARAMELOS EN EL PLATO DEL NIÑO PARA HACER EL EJERCCIO

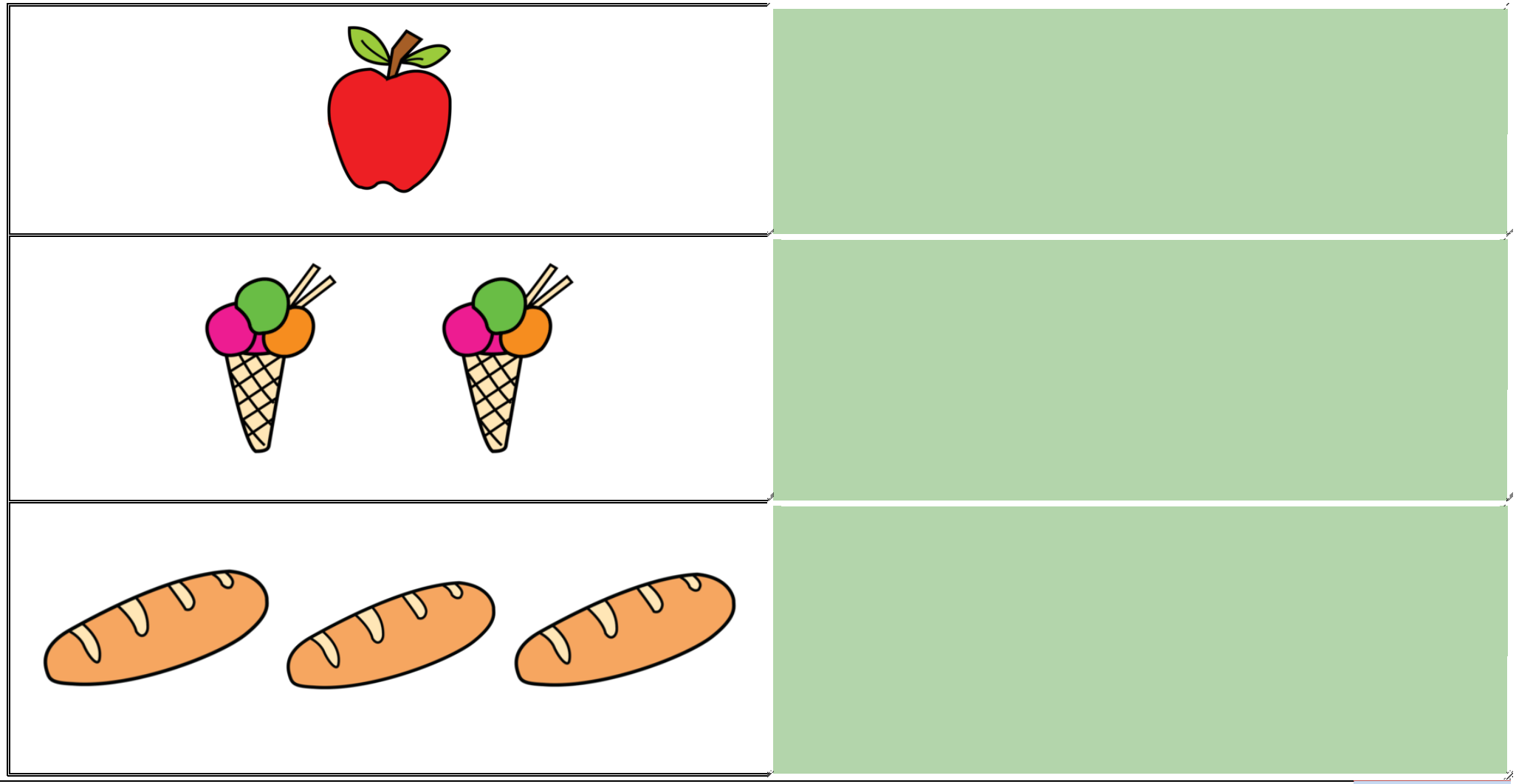

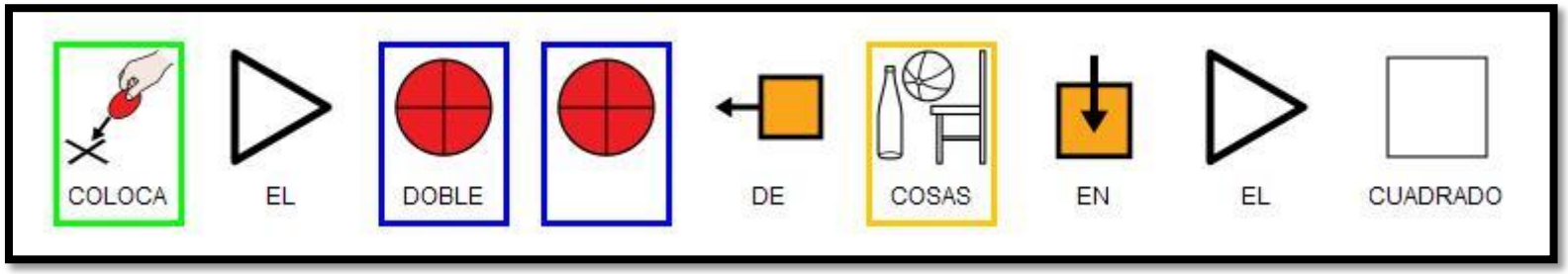

COLOCA
EL
DOBLE
DE
COSAS
EN
EL
CUADRADO

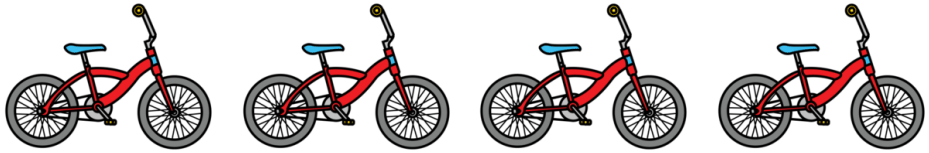

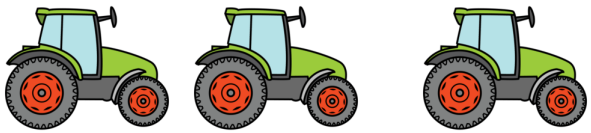

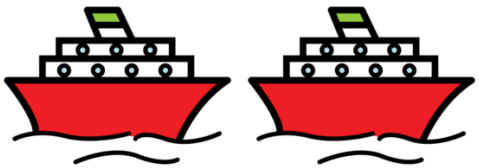

COLOCA
EL
DOBLE
DE
COSAS
EN
EL
CUADRADO

SIMÉTRICO Y ASIMÉTRICO

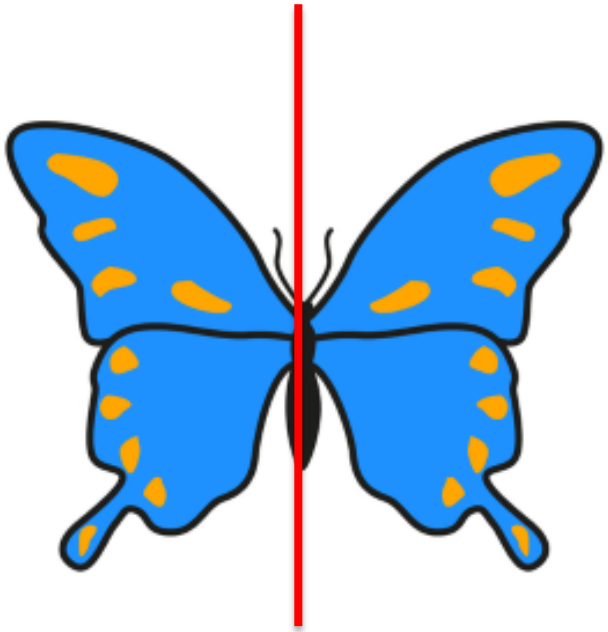

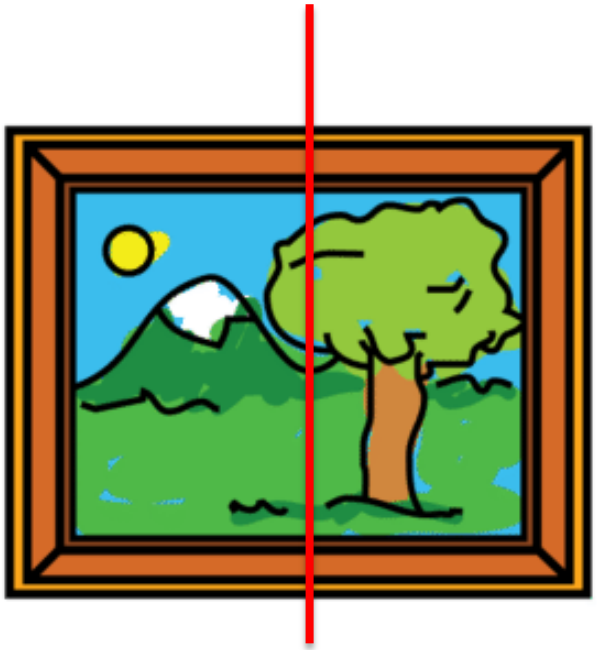

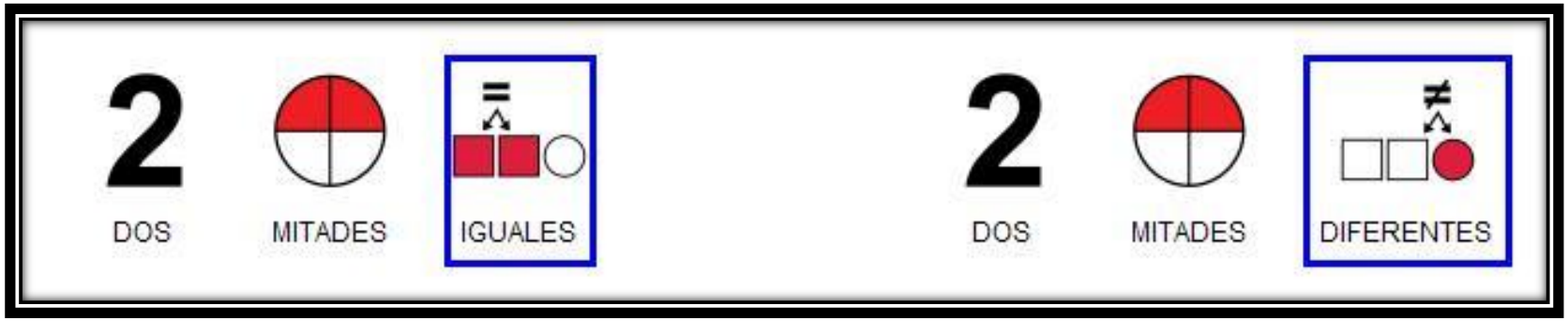

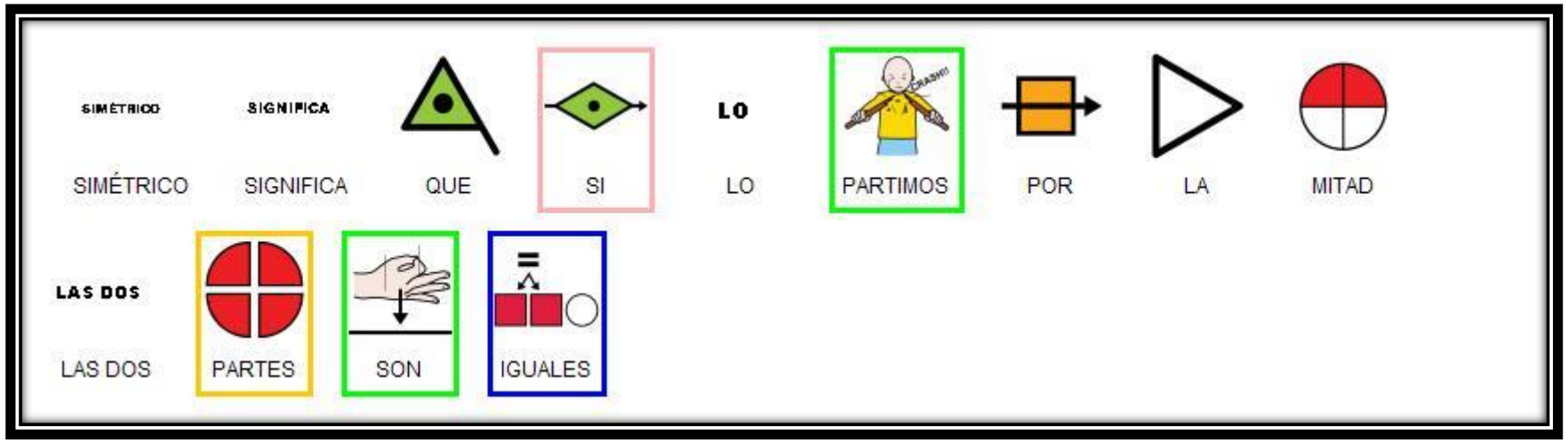
SIMÉTRICO
SIGNIFICA
LO

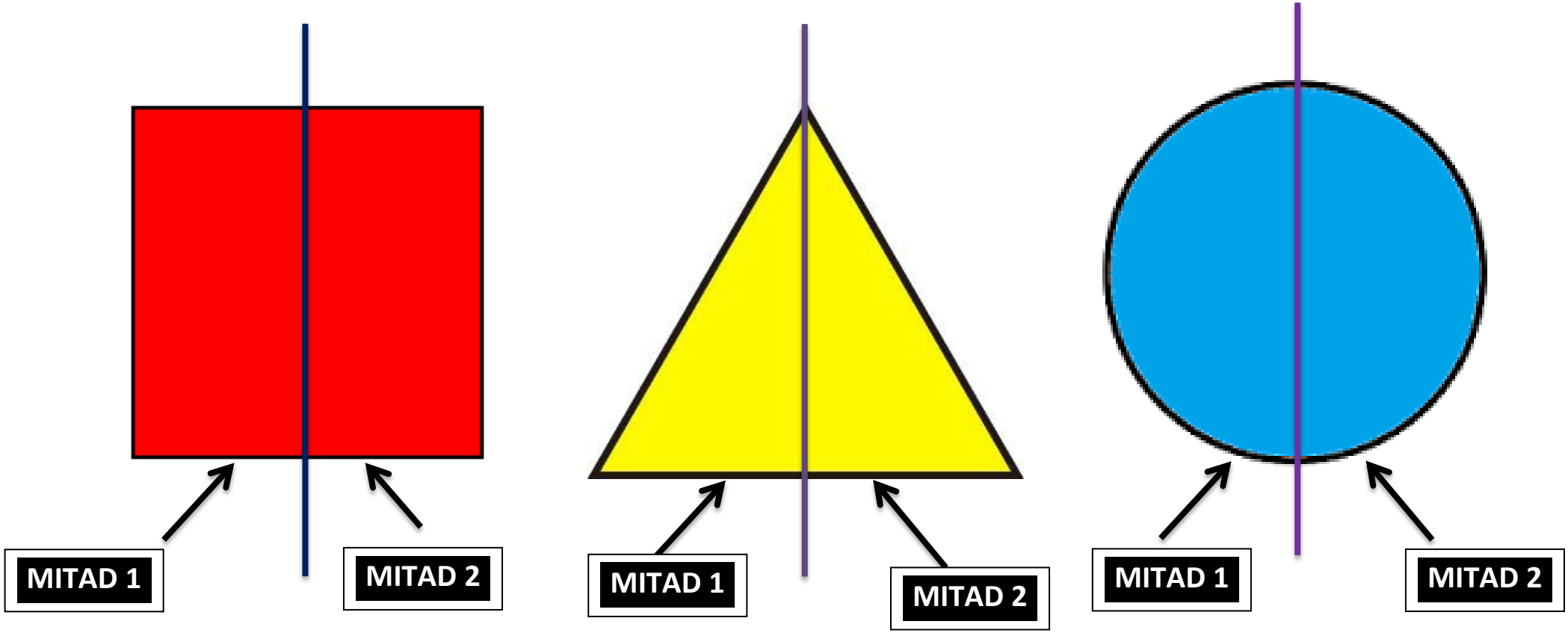

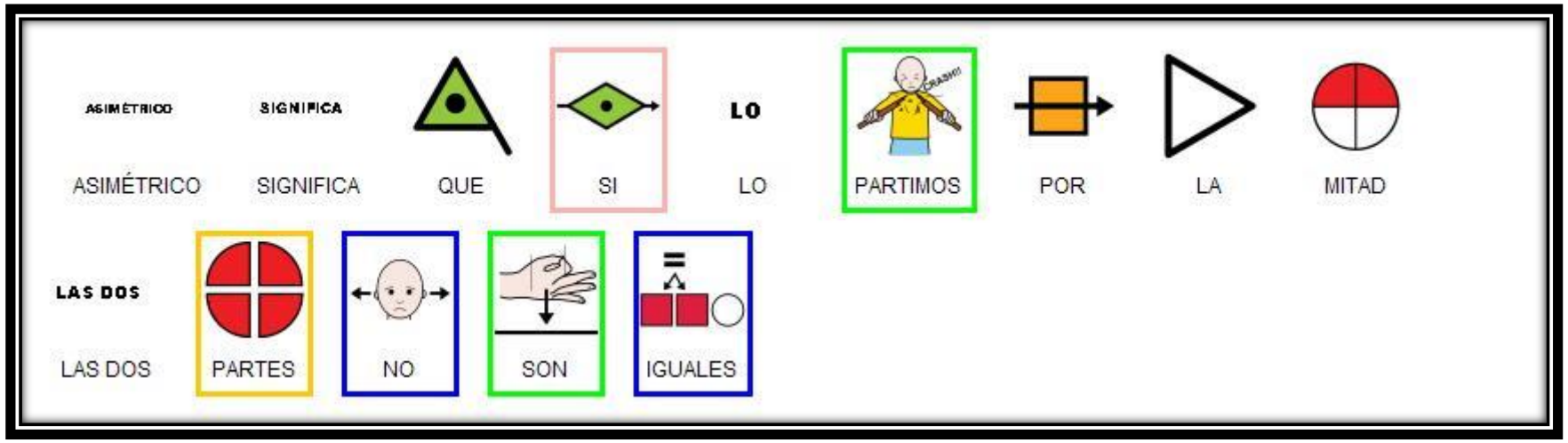

SIMÉTRICO
SIGNIFICA
QUE
SI
LO
PARTIMOS
POR
LA
MITAD
LAS DOS
LAS DOS
PARTES
SON
IGUALES

MITAD 1
MITAD 2
MITAD 1
MITAD 2
MITAD 1
MITAD 2

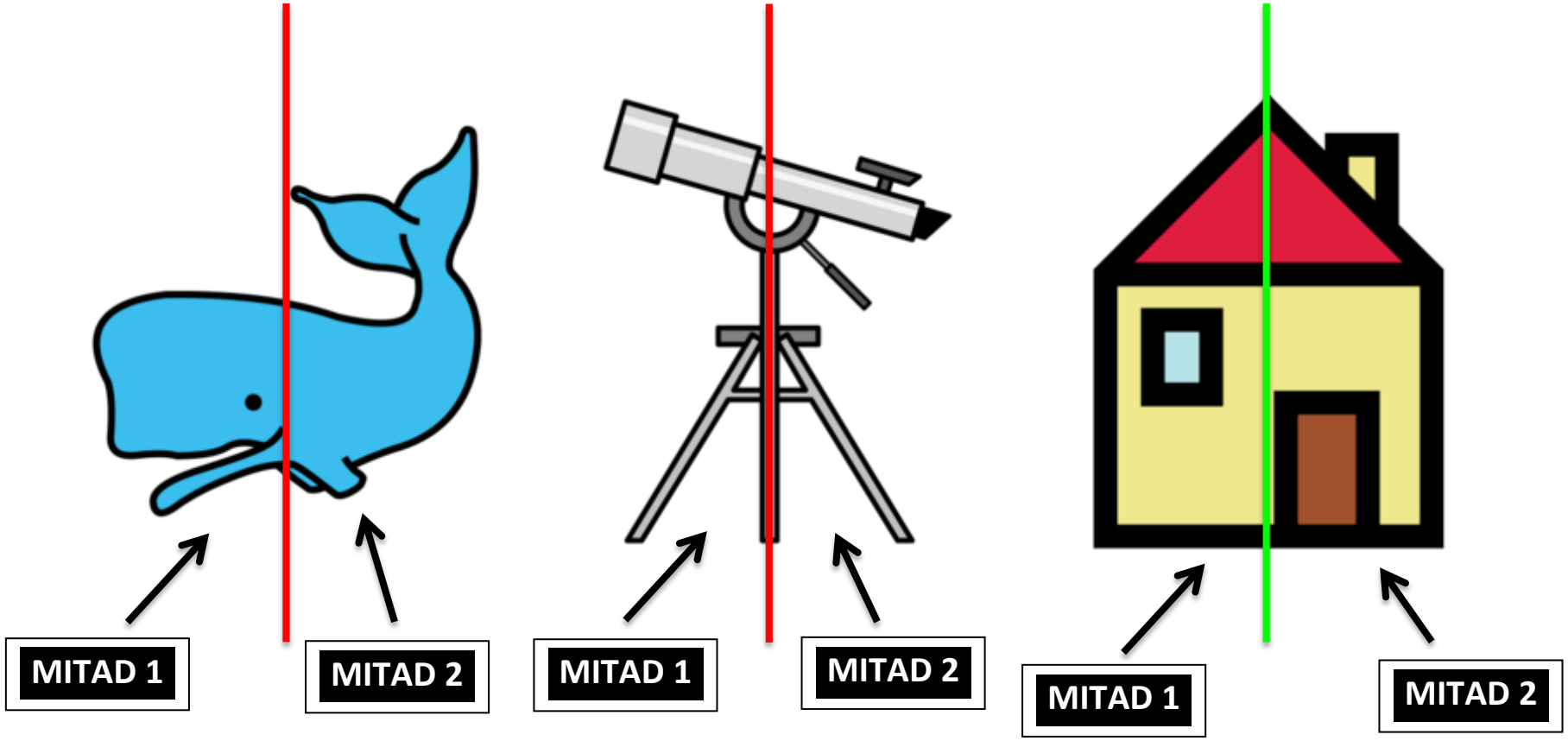

ASIMÉTRICO
SIGNIFICA
LO
ASIMÉTRICO
SIGNIFICA
QUE
SI
LO
PARTIMOS
POR
LA
MITAD
LAS DOS
LAS DOS
PARTES
NO
SON
IGUALES

MITAD 1
MITAD 2
MITAD 1
MITAD 2
MITAD 1
MITAD 2

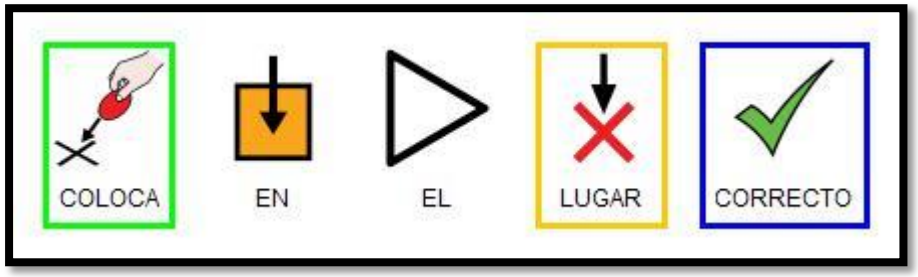

SIMÉTRICO	ASIMÉTRICO

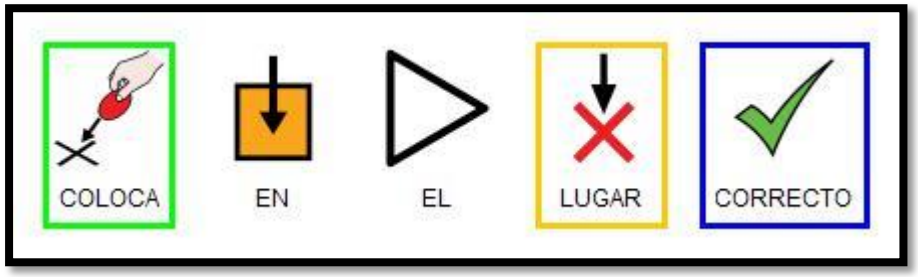

SIMÉTRICO	ASIMÉTRICO

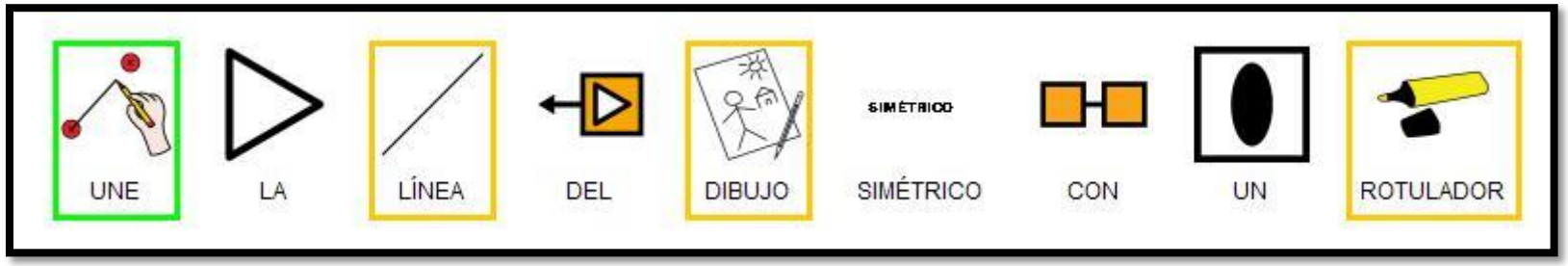
UNE
LA
LÍNEA
DEL
DIBUJO
SIMÉTRICO
SIMÉTRICO
CON
UN
ROTULADOR

BARCO

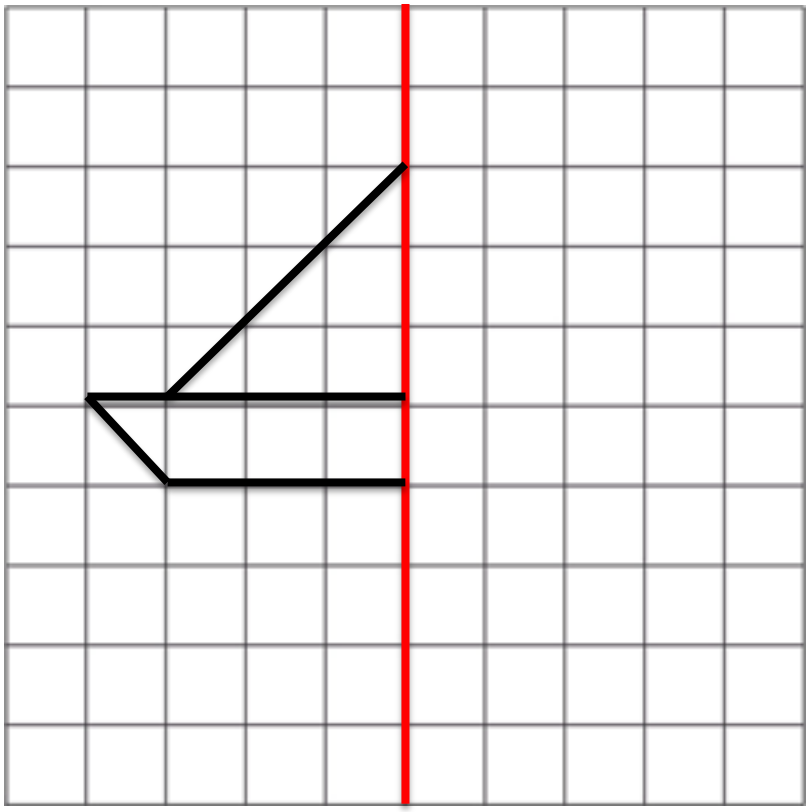

ÁRBOL

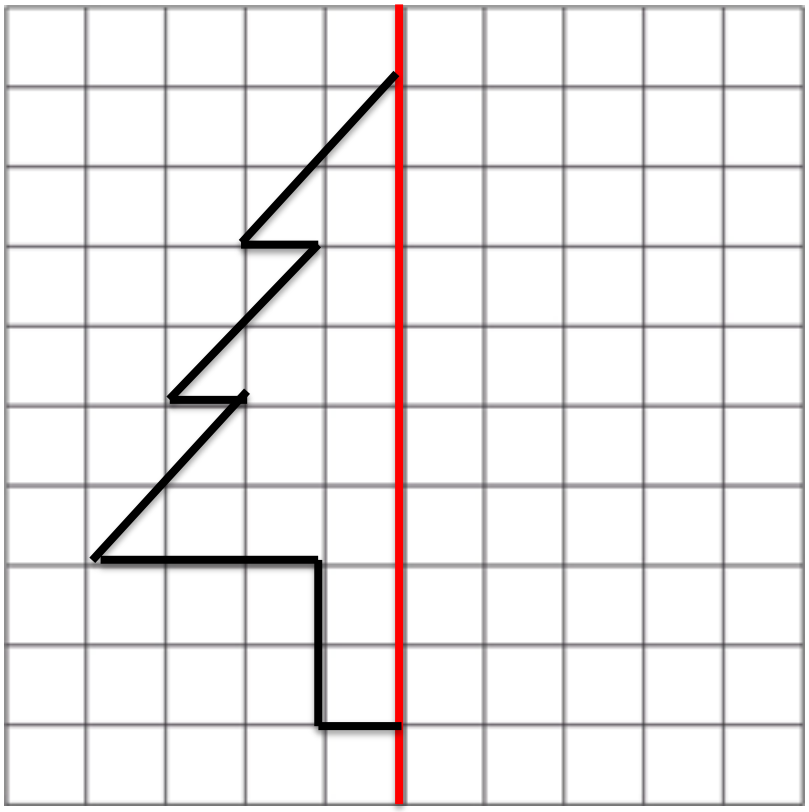

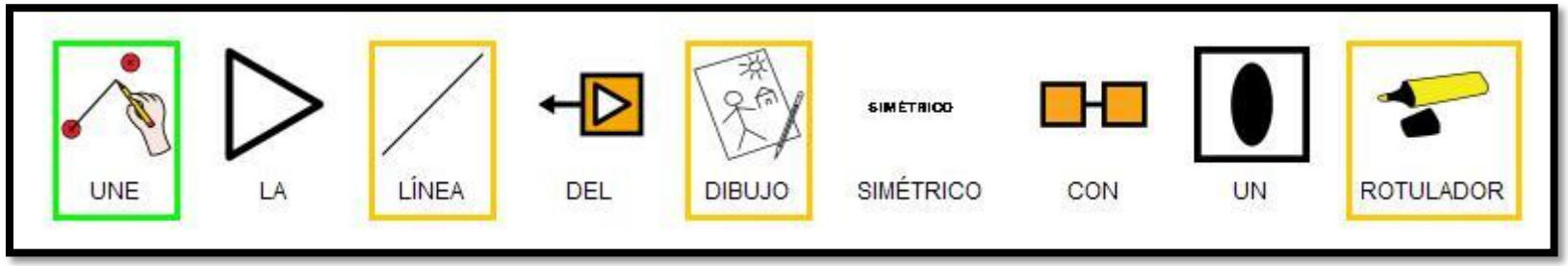

ESTRELLA

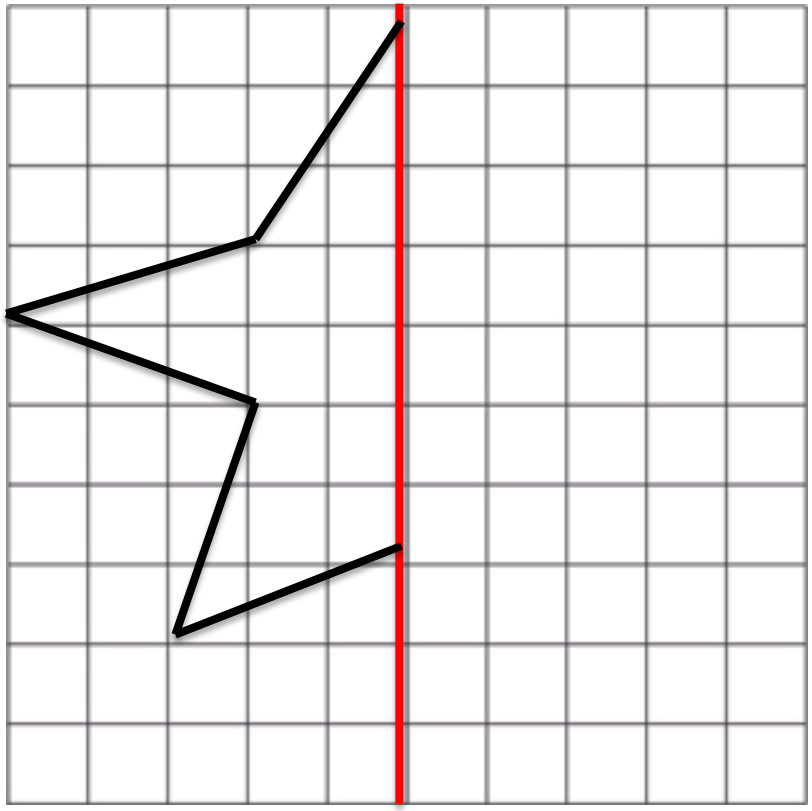

CASA

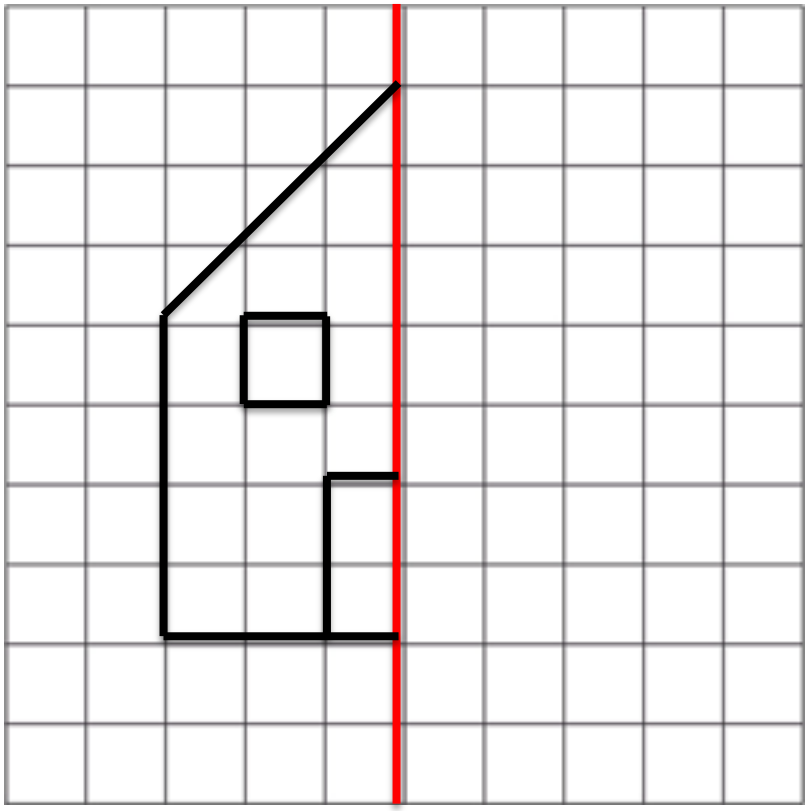

TIPOS DE LÍNEAS

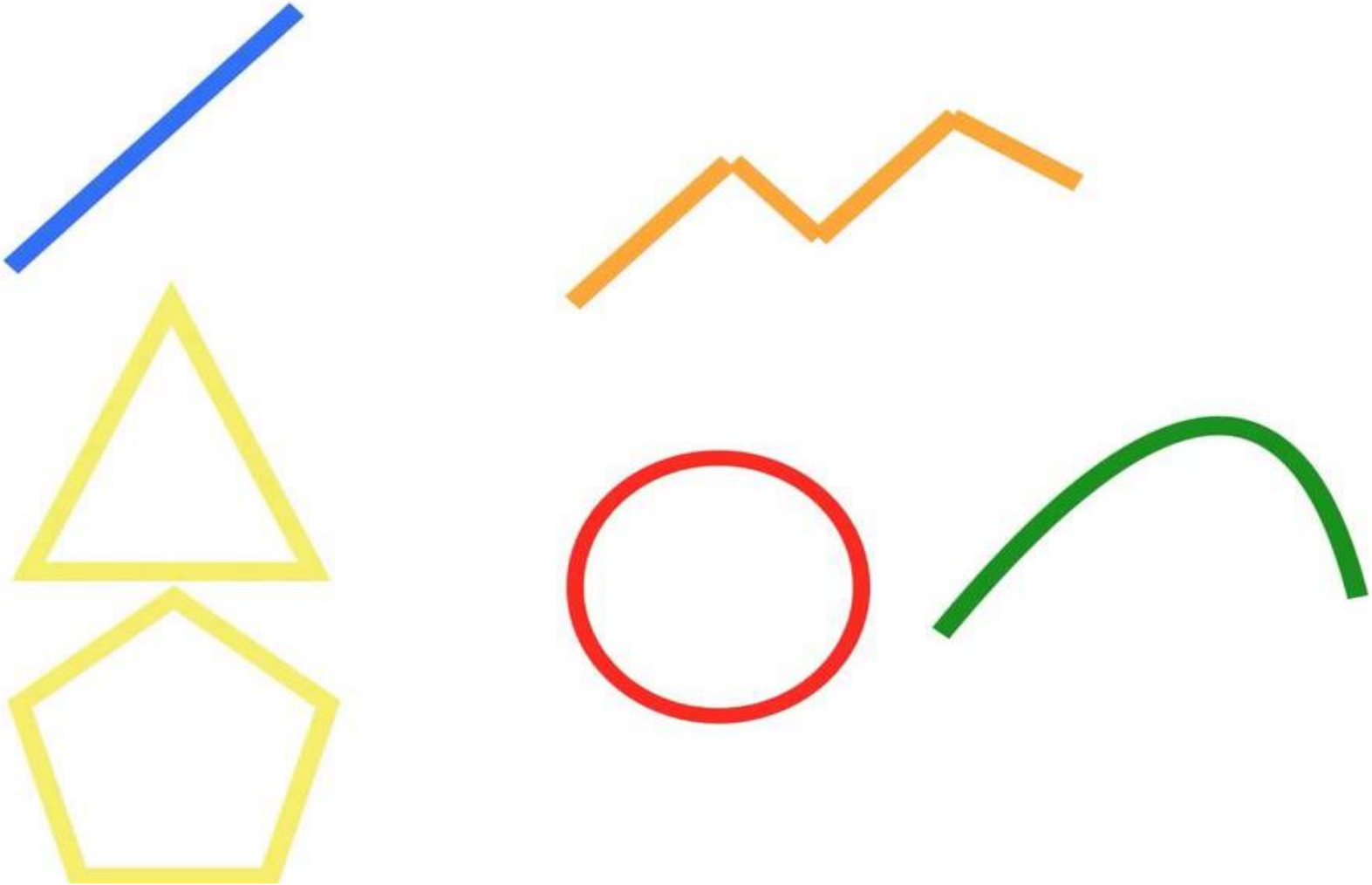

Contenido: EjerciTEA | Material de distribución GRATUÍTA. PROHIBIDO su uso con FINES LUCRATIVOS
Autor pictogramas: Sergio Palao Procedencia: ARASAAC (http://arasaac.org) Licencia: CC (BY-NC-SA).

LÍNEAS RECTAS Y CURVAS

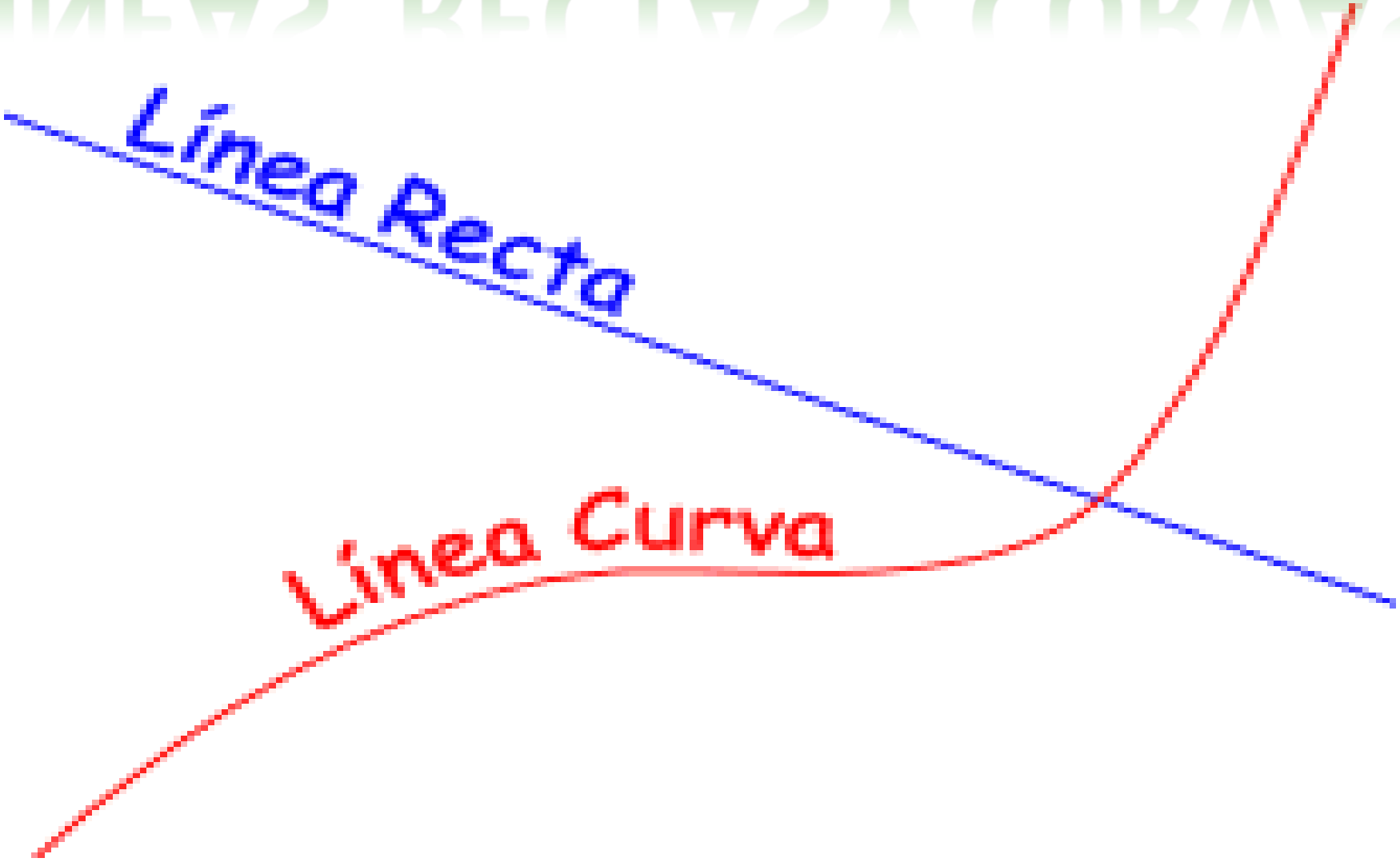

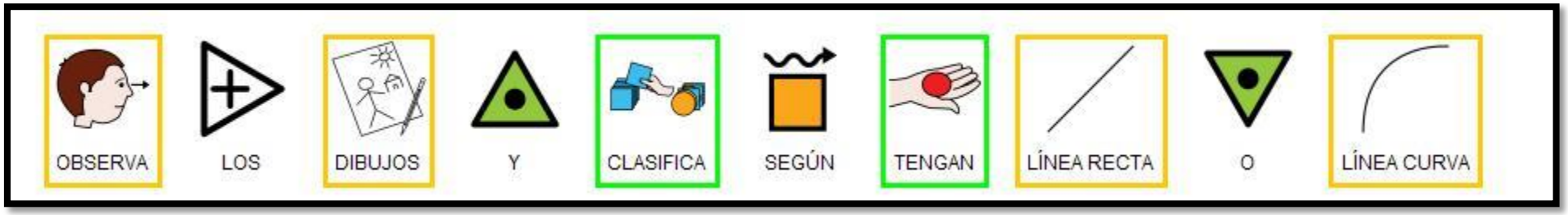

LÍNEA RECTA	LINEA CURVA

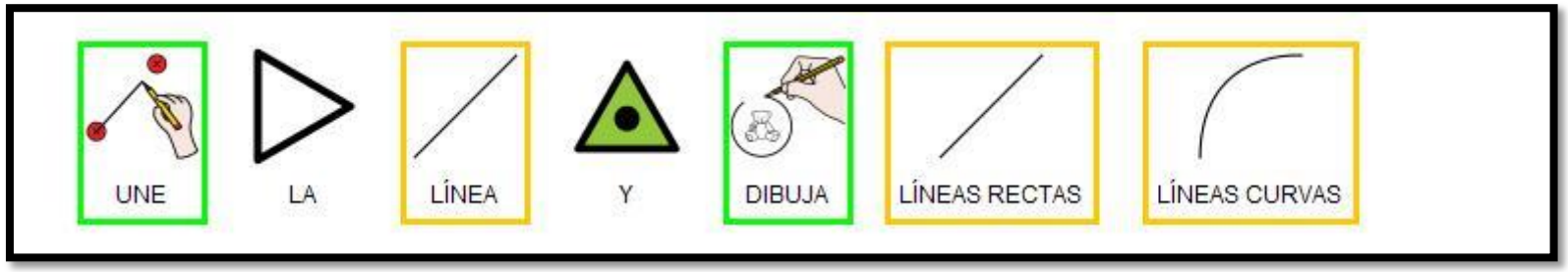

RECTAS

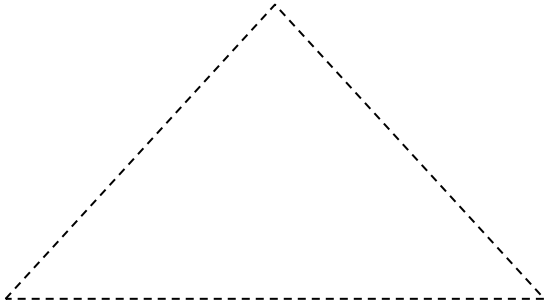

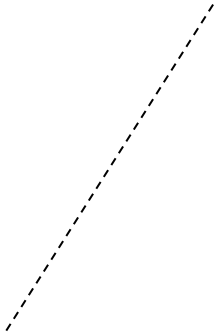

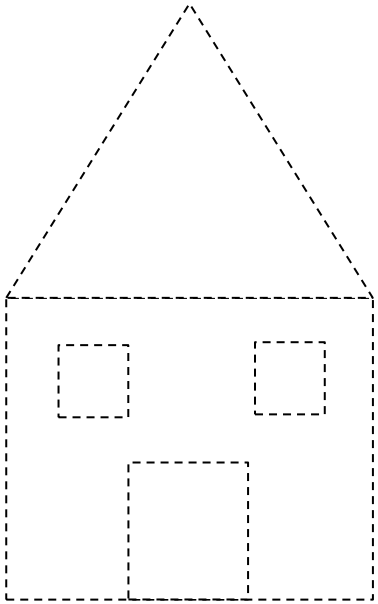

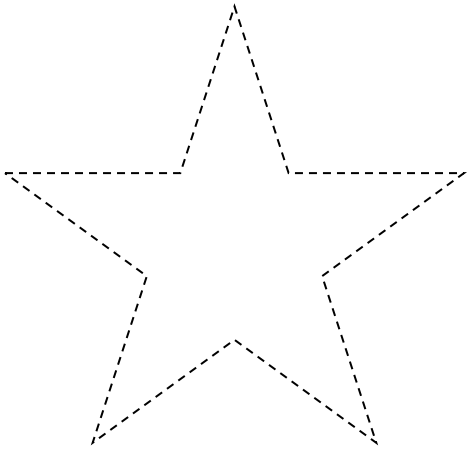

CURVAS

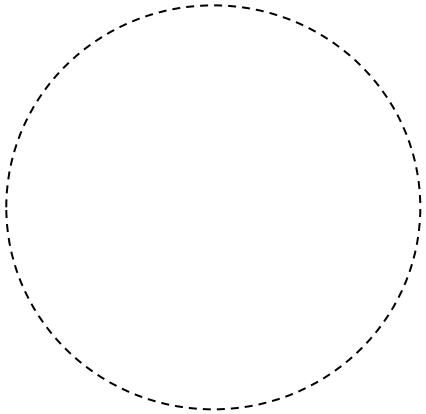

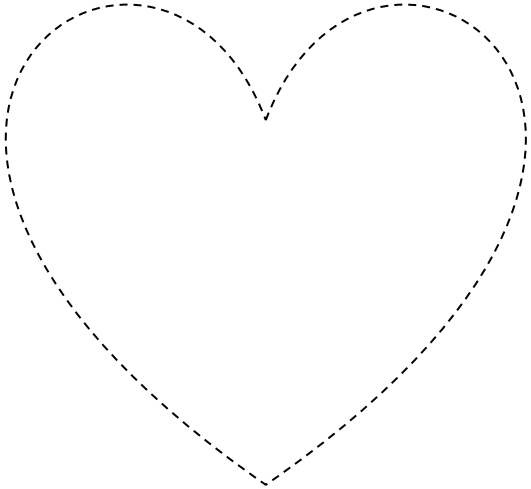

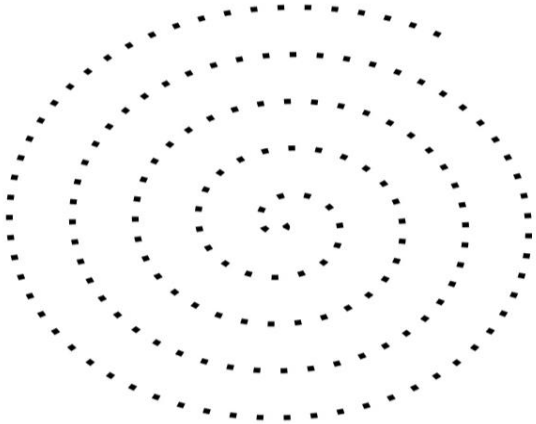

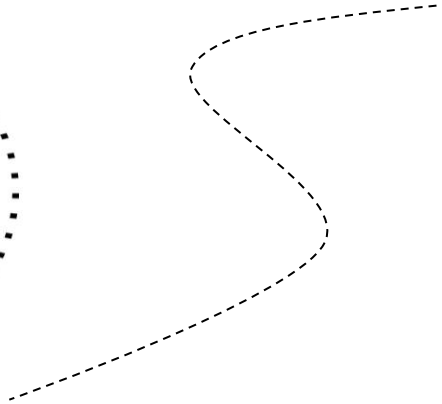

LÍNEA ABIERTA Y CERRADA

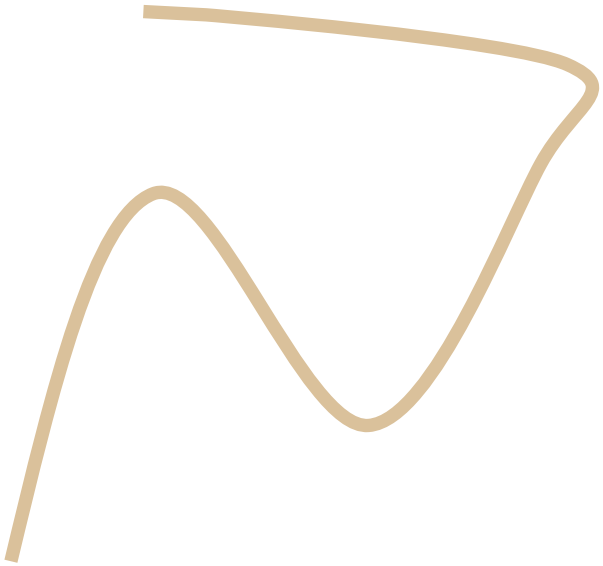

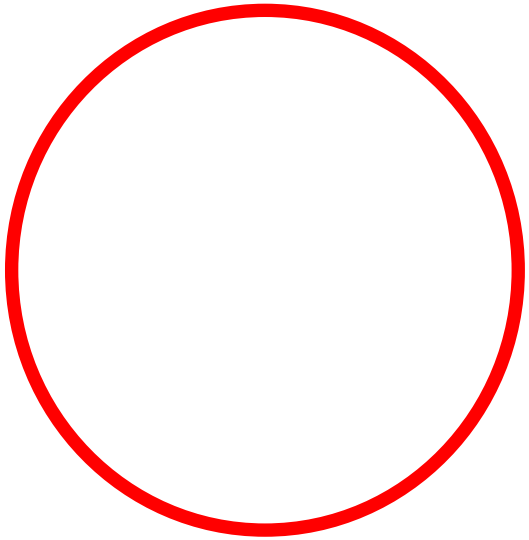

LINEA ABIERTA

LINEA CERRADA

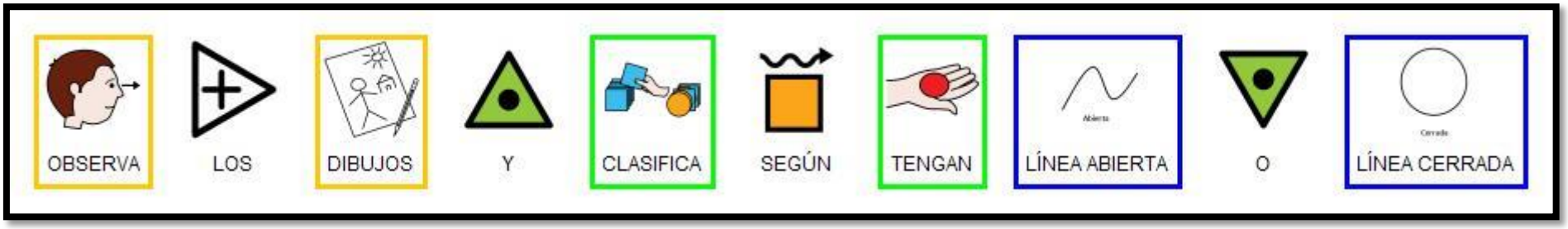

LÍNEA ABIERTA 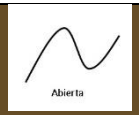	LINEA CERRADA 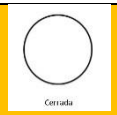

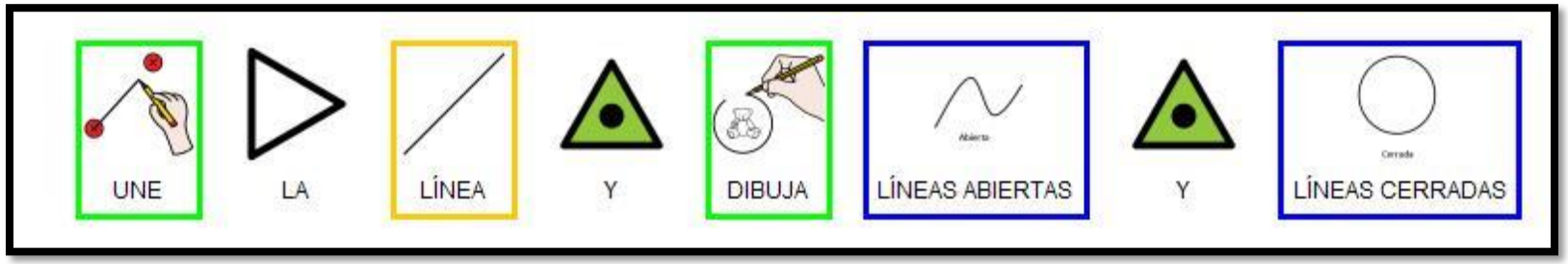

ABIERTA

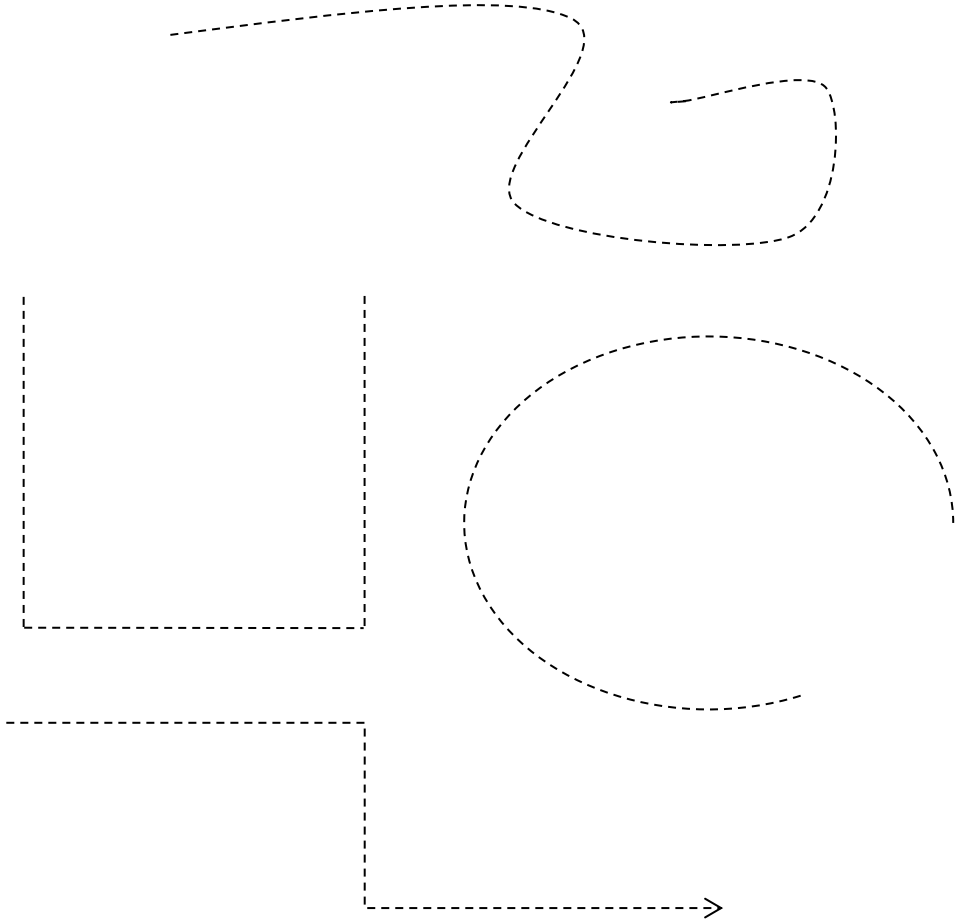

CERRADA

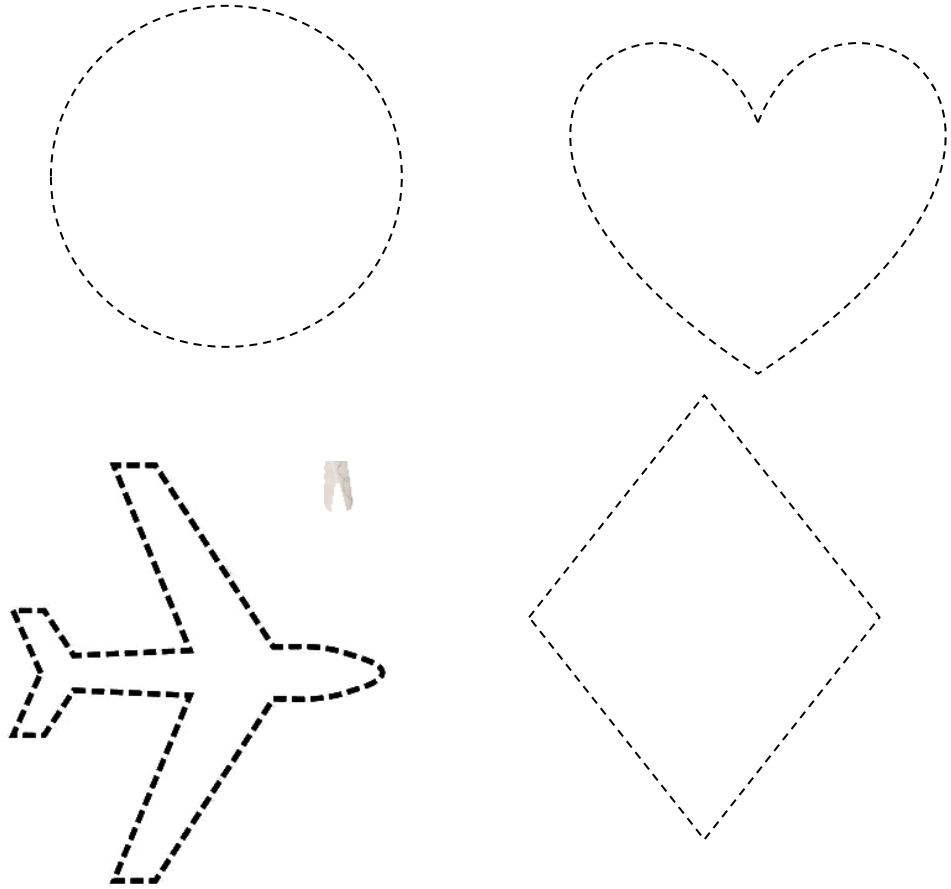

HORIZONTAL, VERTICAL, INCLINADO

HORIZONTAL	VERTICAL	INCLINADO

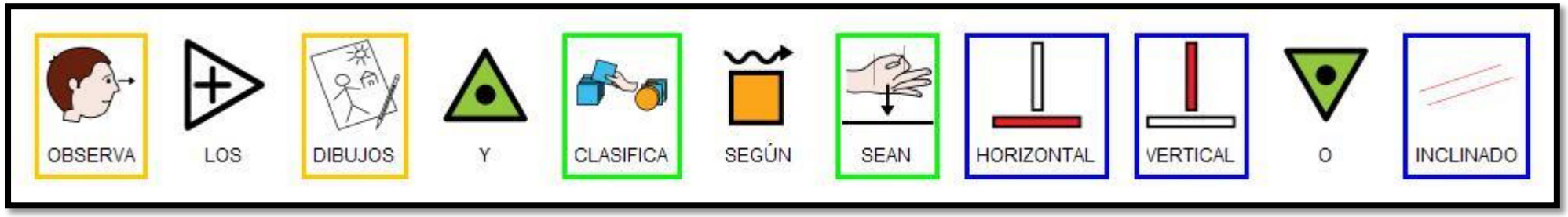

HORIZONTAL	VERTICAL	INCLINADO

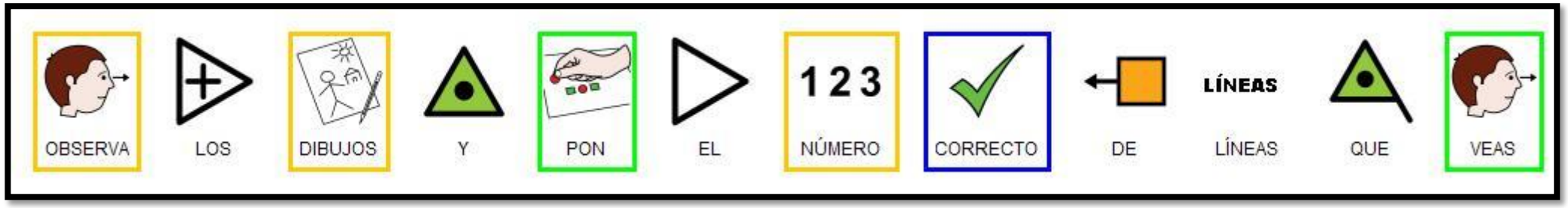

LINEAS HORIZONTALES			
LÍNEAS VERTICALES			
LÍNEAS INCLINADAS			

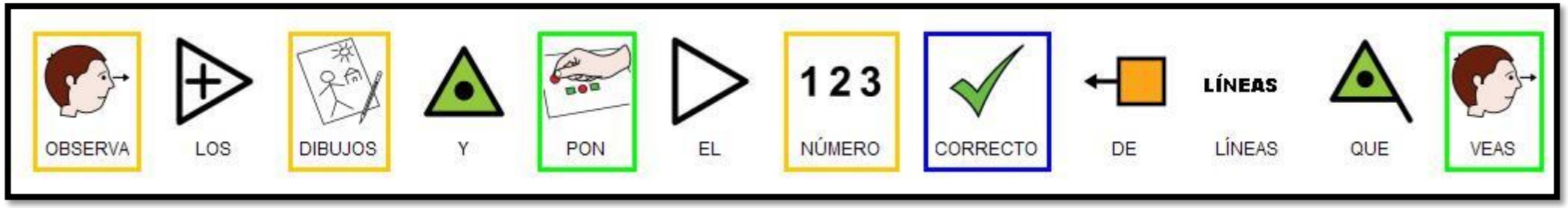

LINEAS HORIZONTALES			
LÍNEAS VERTICALES			
LÍNEAS INCLINADAS			

Contenido: EjerciTEA | Material de distribución GRATUÍTA. PROHIBIDO su uso con FINES LUCRATIVOS
Autor pictogramas: Sergio Palao Procedencia: ARASAAC (http://arasaac.org) Licencia: CC (BY-NC-SA).

LOS NÚMEROS HASTA EL

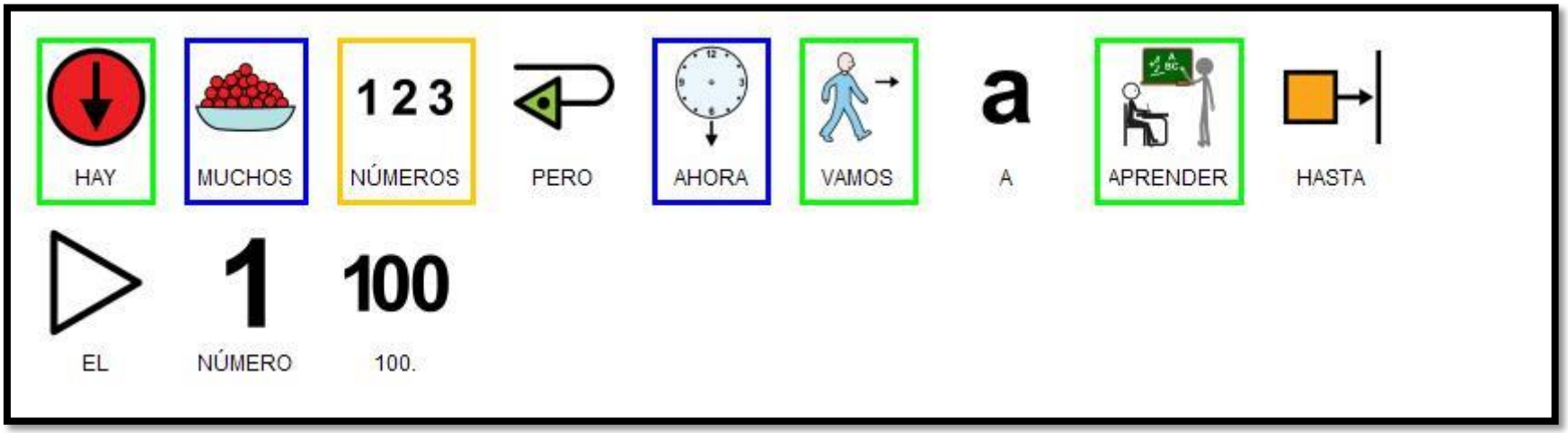

100

1	2	3	4	5	6	7	8	9	10
11	12	13	14	15	16	17	18	19	20
21	22	23	24	25	26	27	28	29	30
31	32	33	34	35	36	37	38	39	40
41	42	43	44	45	46	47	48	49	50
51	52	53	54	55	56	57	58	59	60
61	62	63	64	65	66	67	68	69	70
71	72	73	74	75	76	77	78	79	80
81	82	83	84	85	86	87	88	89	90
91	92	93	94	95	96	97	98	99	100

Contenido: EjerciTEA | Material de distribución GRATUÍTA. PROHIBIDO su uso con FINES LUCRATIVOS
Autor pictogramas: Sergio Palao Procedencia: ARASAAC (http://arasaac.org) Licencia: CC (BY-NC-SA).

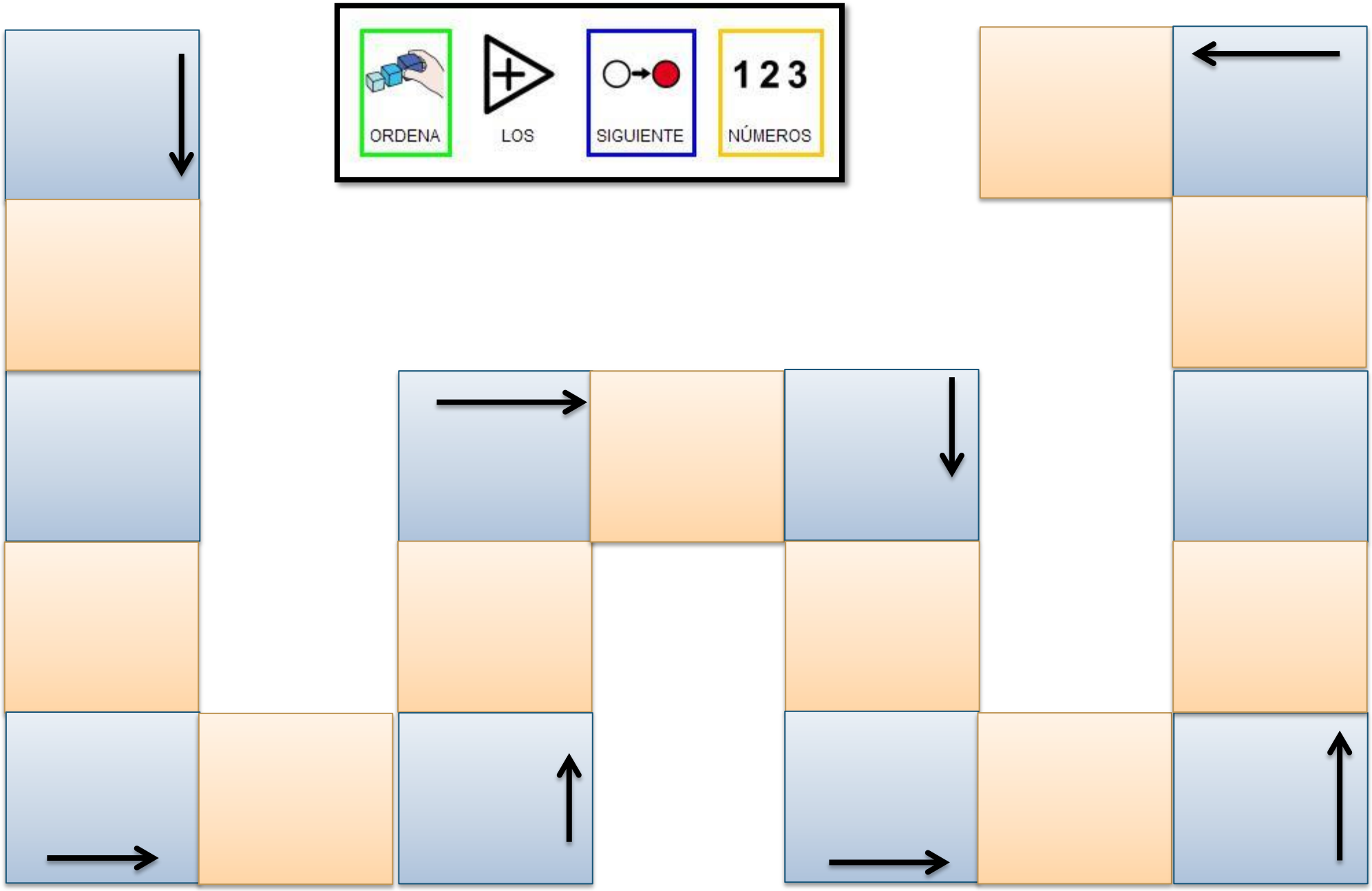

Contenido: EjerciTEA | Material de distribución GRATUÍTA. PROHIBIDO su uso con FINES LUCRATIVOS
Autor pictogramas: Sergio Palao Procedencia: ARASAAC (http://arasaac.org) Licencia: CC (BY-NC-SA).

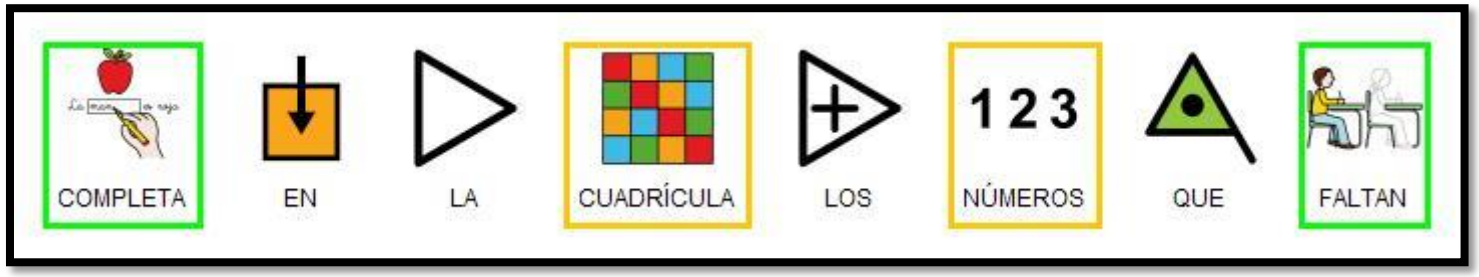

1	2		4	5	6	7		9	10
11	12	13		15	16	17	18	19	20
21		23	24		26	27	28	29	
	32	33	34	35	36			39	40
41	42		44	45		47	48		50

Contenido: EjerciTEA | Material de distribución GRATUÍTA. PROHIBIDO su uso con FINES LUCRATIVOS
Autor pictogramas: Sergio Palao Procedencia: ARASAAC (http://arasaac.org) Licencia: CC (BY-NC-SA).

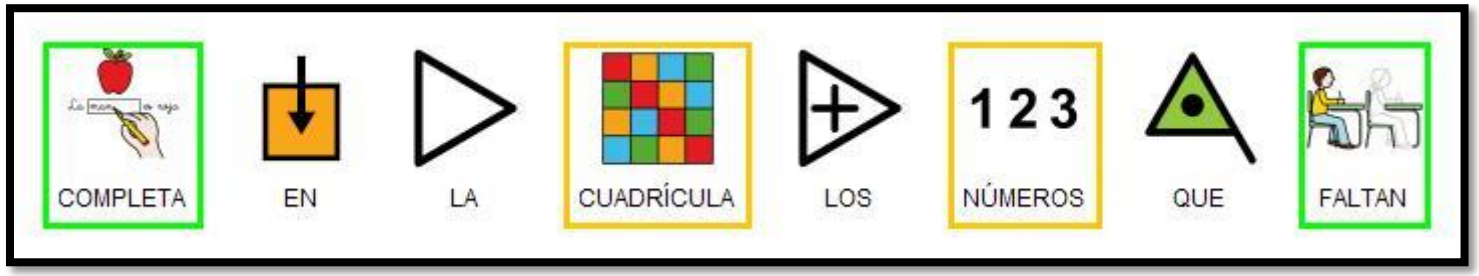

51		53	54	55		57	58	59	60
61		63	64		66	67	68	89	
71	72		74	75	76		78	79	80
81	82	83		85	86	87		89	90
	92	93	94	95		97	98	99	

Contenido: EjerciTEA | Material de distribución GRATUÍTA. PROHIBIDO su uso con FINES LUCRATIVOS
Autor pictogramas: Sergio Palao Procedencia: ARASAAC (http://arasaac.org) Licencia: CC (BY-NC-SA).

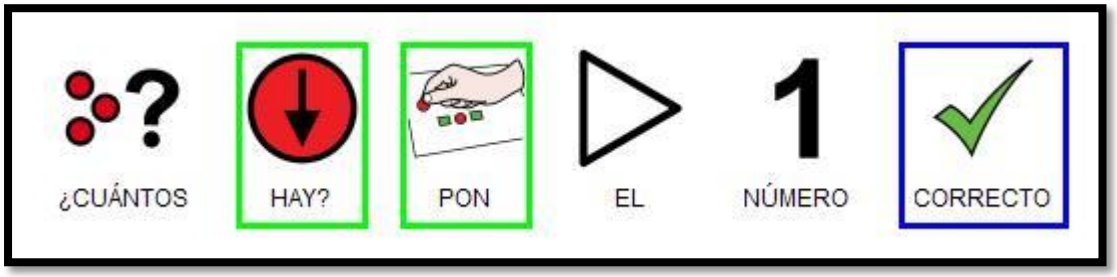

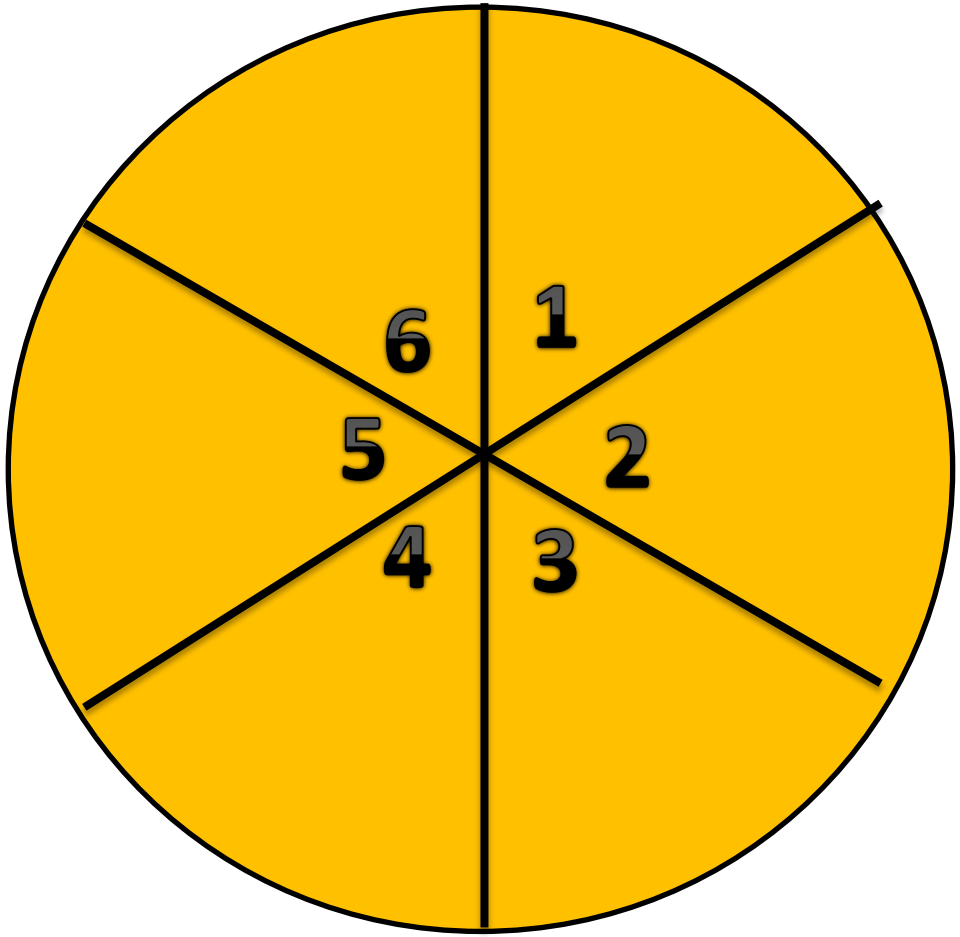

¿CUÁNTOS
HAY?
PON
EL
1
NÚMERO
CORRECTO

1
2
3
4
5
6

MAYOR, MENOR, IGUAL QUE…

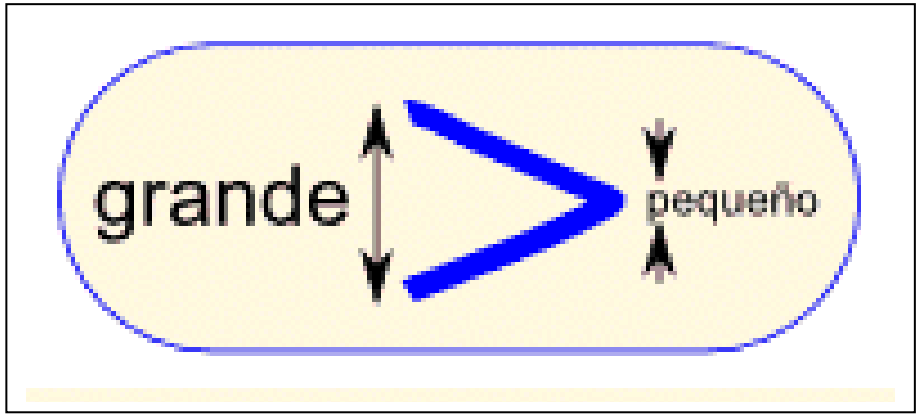

MAYOR QUE >

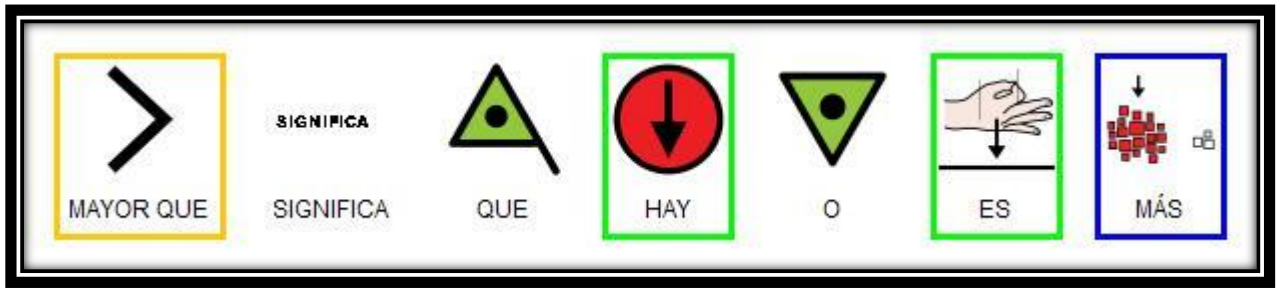

MENOR QUE <

IGUAL QUE =

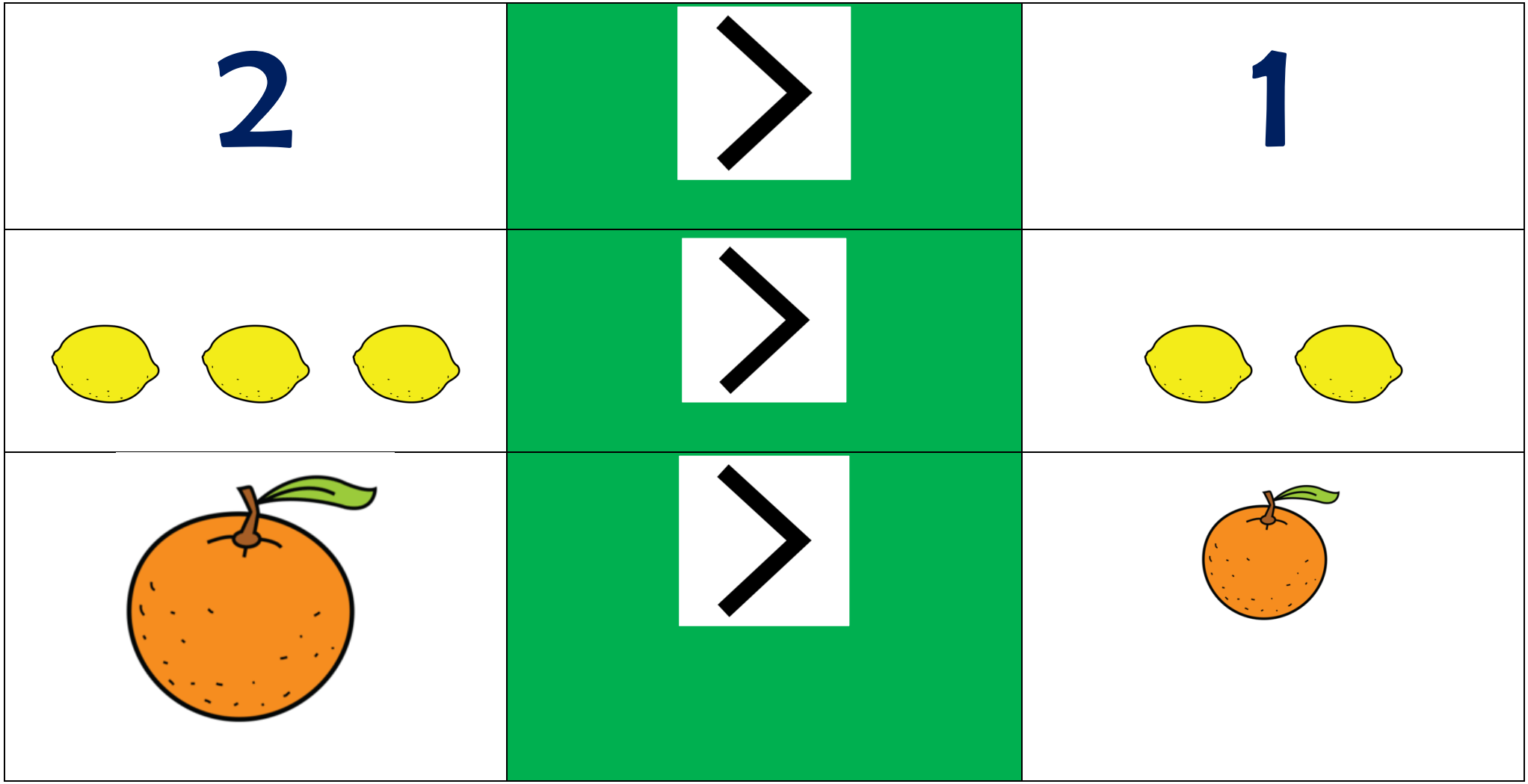

MAYOR QUE
SIGNIFICA
SIGNIFICA
QUE
HAY
O
ES
MÁS

2
1

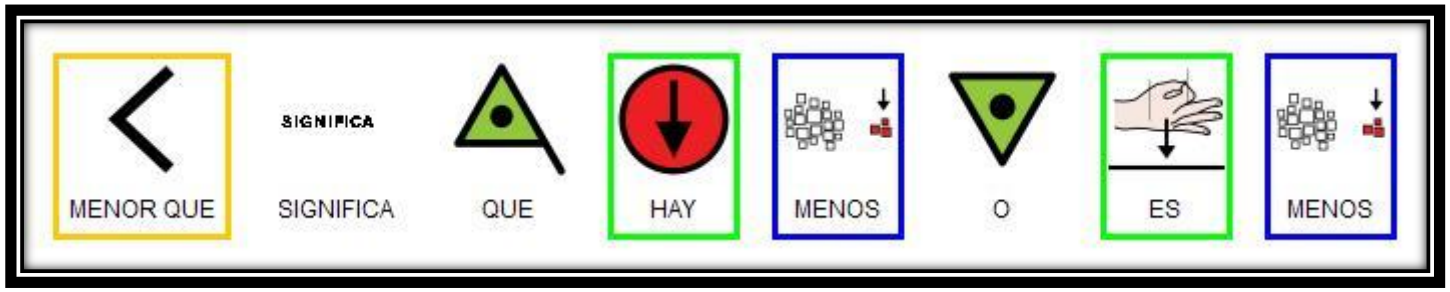

1		2

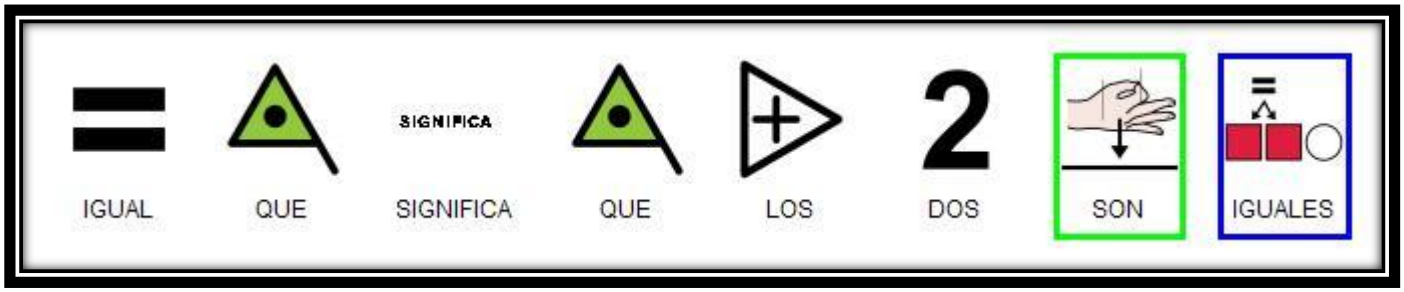

1	=	1
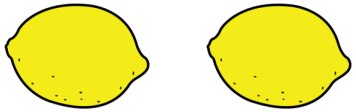	=	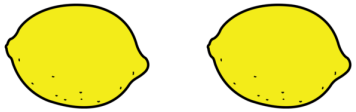
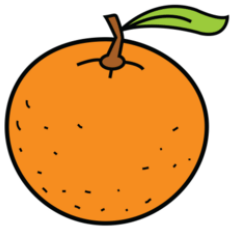	=	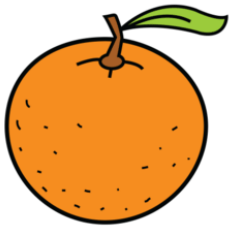

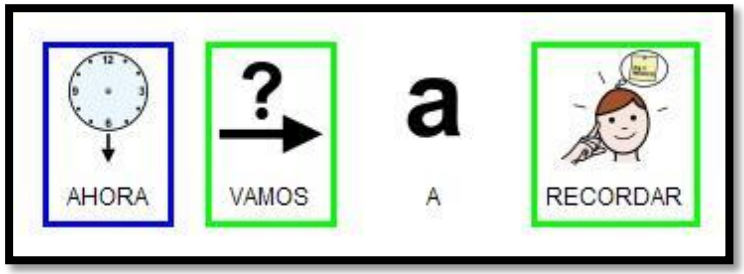

MAYOR QUE	MENOR QUE	IGUAL QUE
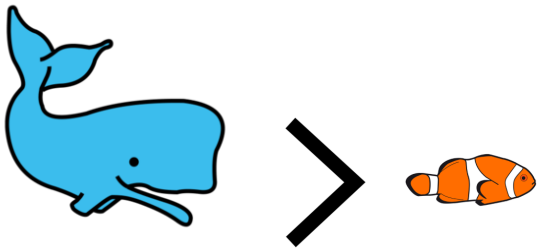	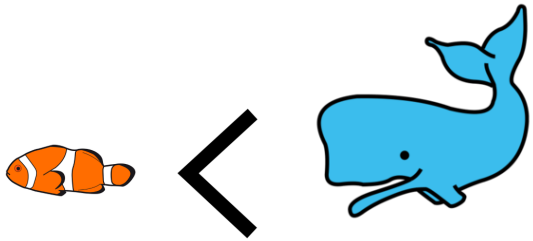	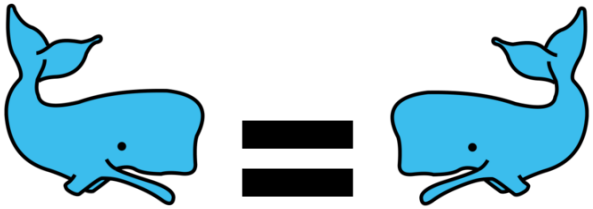
3 > 2	2 < 3	3 = 3
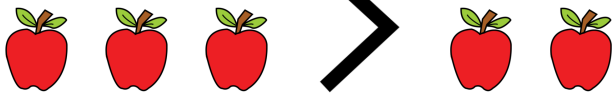	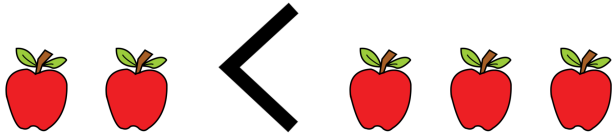	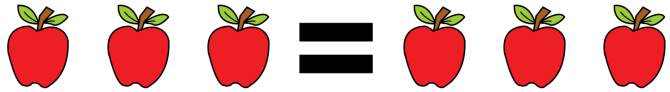

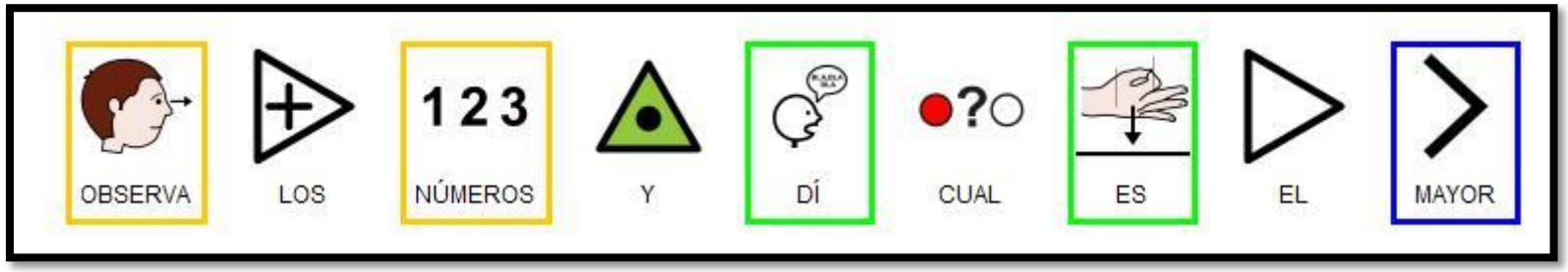
OBSERVA
LOS
123
NÚMEROS
Y
DÍ
CUAL
ES
EL
MAYOR

1 - 4

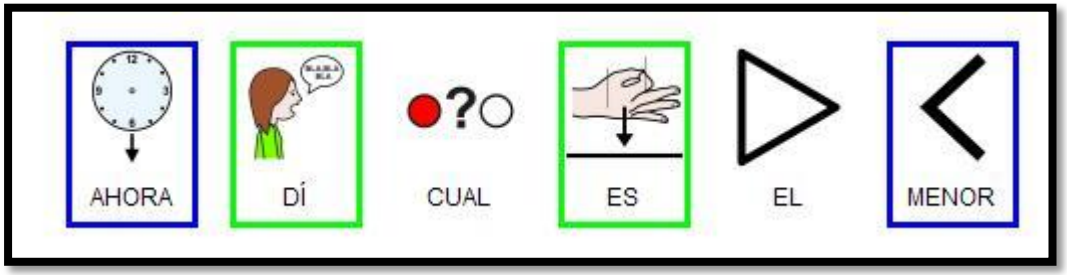

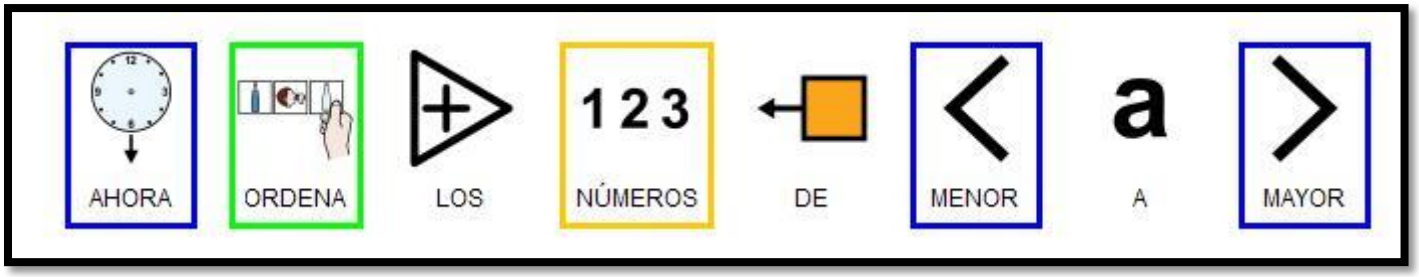

AHORA
DÍ
CUAL
ES
EL
MENOR

AHORA
ORDENA
LOS
123
NÚMEROS
DE
MENOR
a
A
MAYOR

0 - 3 - 1 - 4

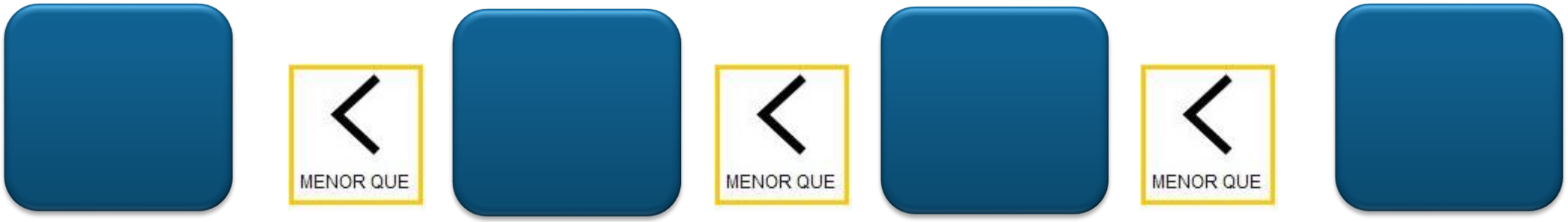

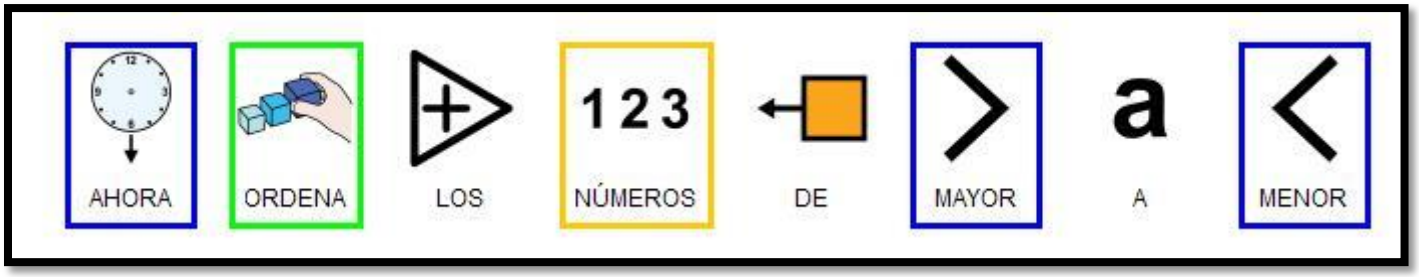

MENOR QUE
MENOR QUE
MENOR QUE

AHORA
ORDENA
LOS
123
NÚMEROS
DE
MAYOR
a
A
MENOR

2 - 5 - 1- 3

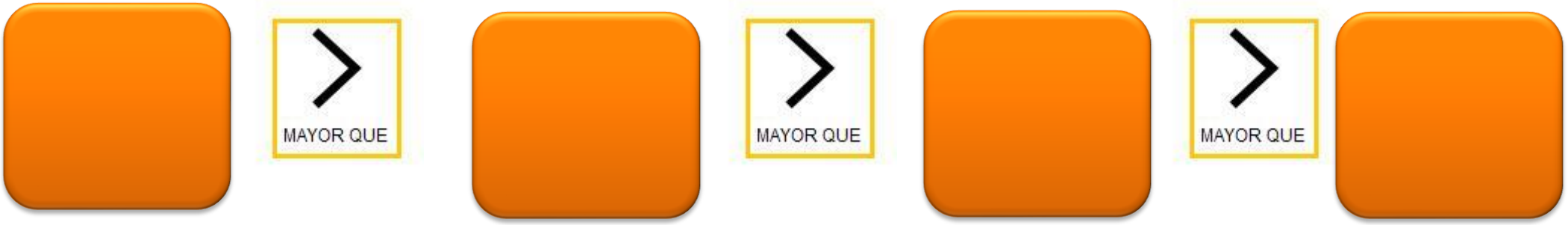

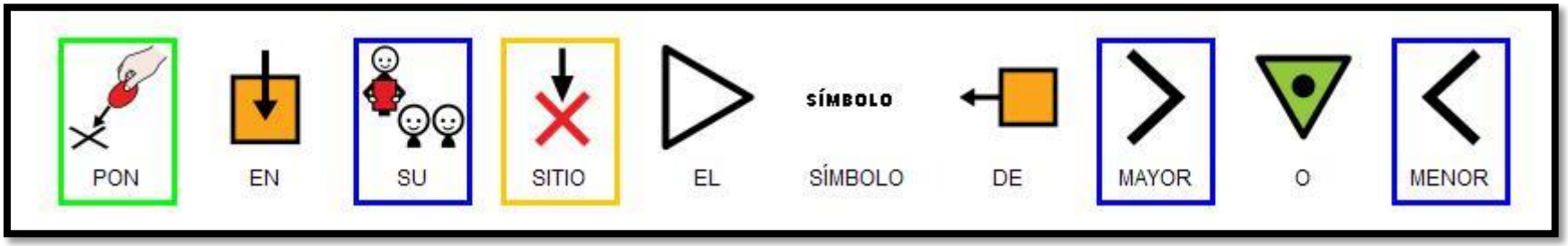

MAYOR QUE
MAYOR QUE
MAYOR QUE

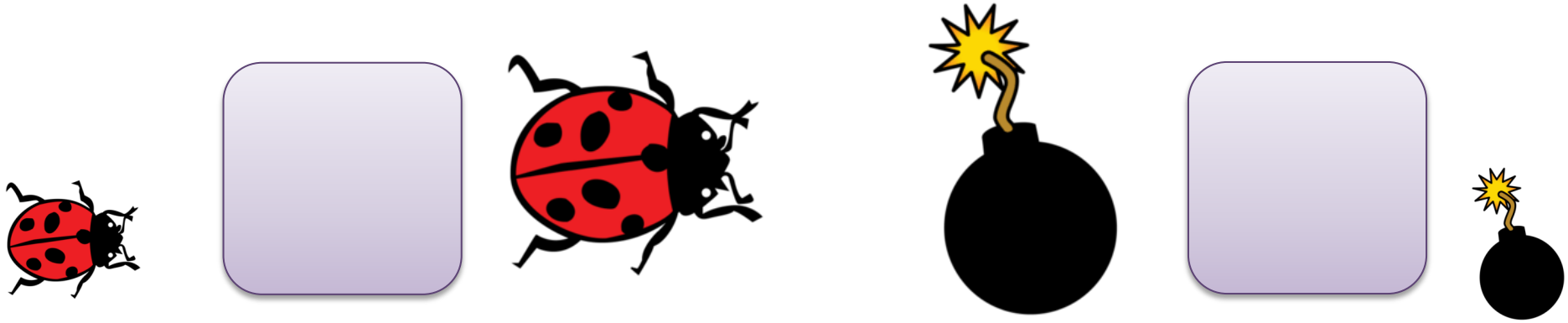

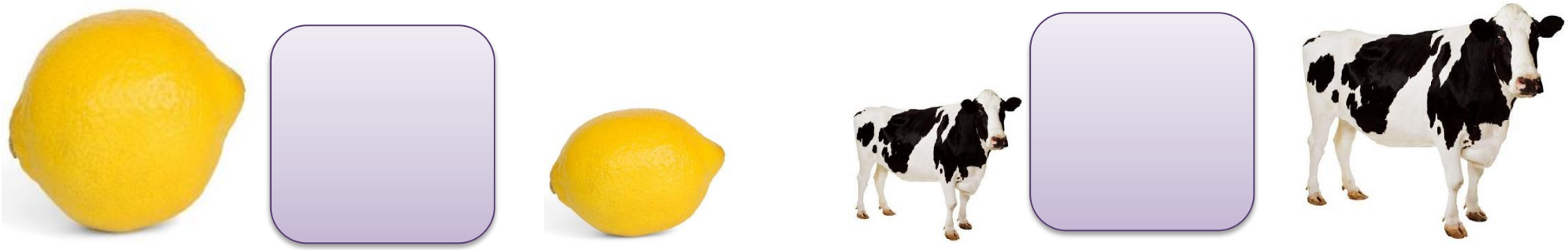

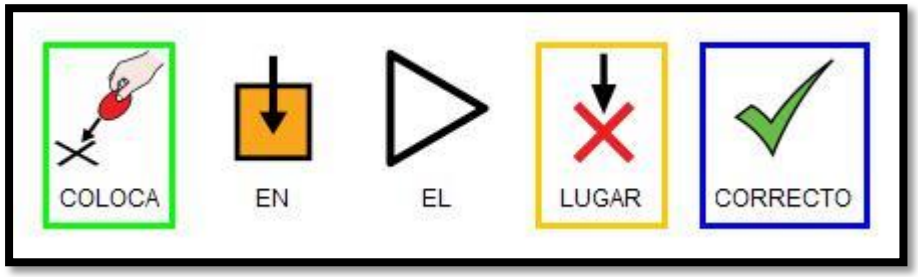

PON
EN
SU
SITIO
EL
SÍMBOLO
SÍMBOLO
DE
MAYOR
O
MENOR

2		2
10		5
5		10
0		1

Contenido: EjerciTEA | Material de distribución GRATUÍTA. PROHIBIDO su uso con FINES LUCRATIVOS
Autor pictogramas: Sergio Palao Procedencia: ARASAAC (http://arasaac.org) Licencia: CC (BY-NC-SA).

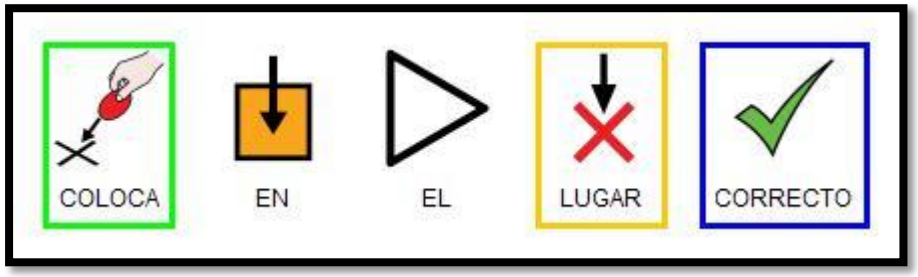

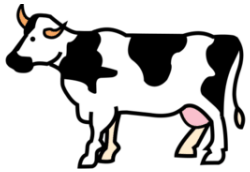		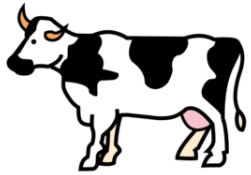
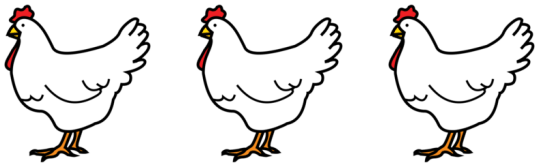		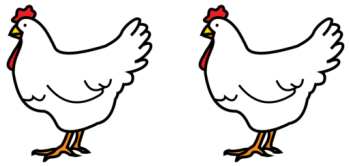
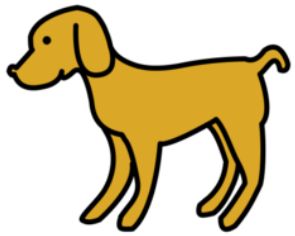		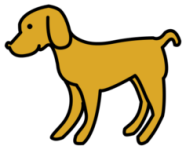

Contenido: EjerciTEA | Material de distribución GRATUÍTA. PROHIBIDO su uso con FINES LUCRATIVOS
Autor pictogramas: Sergio Palao Procedencia: ARASAAC (http://arasaac.org) Licencia: CC (BY-NC-SA).

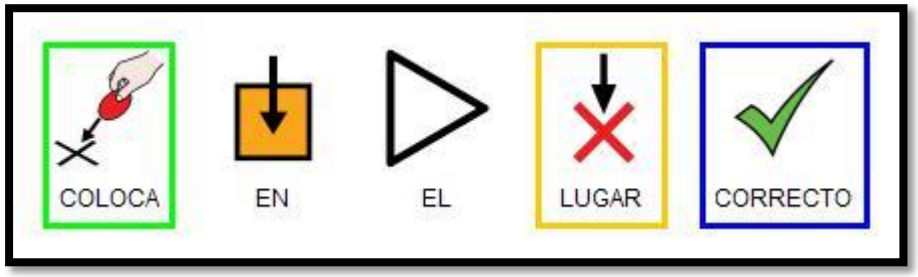
COLOCA
EN
EL
LUGAR
CORRECTO

● ●		● ●
● ●		● ● ● ●
●		●
● ● ●		● ●

INTRODUCCIÓN A LA SUMA

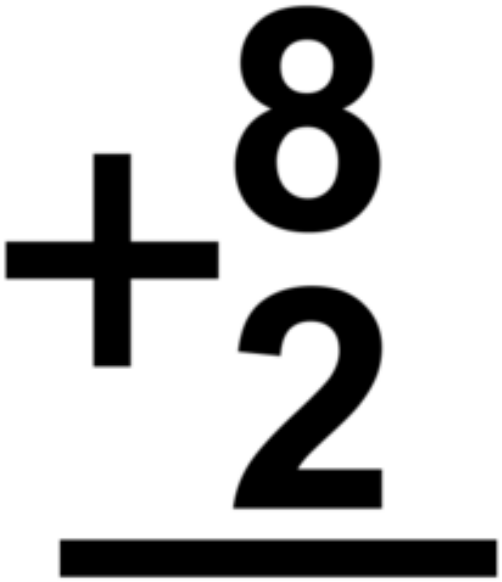

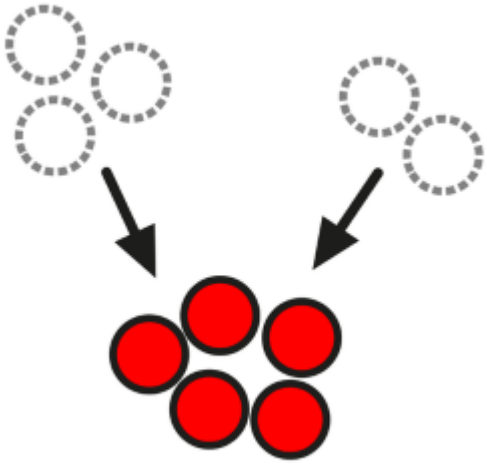

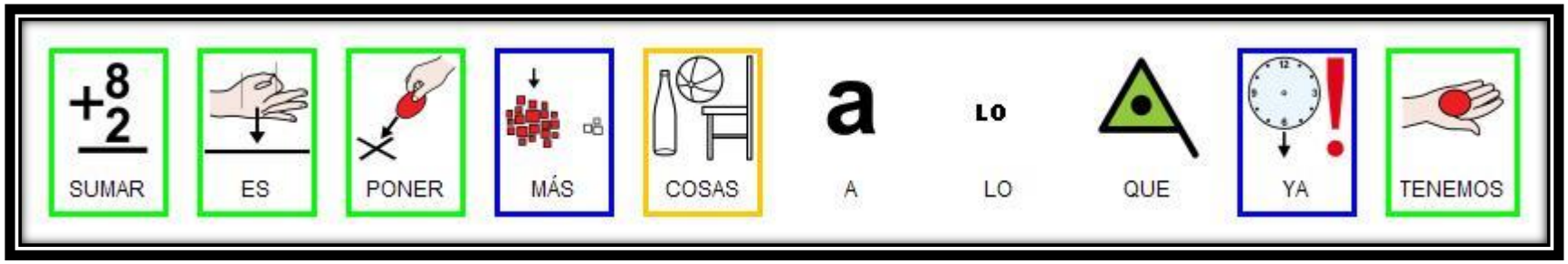

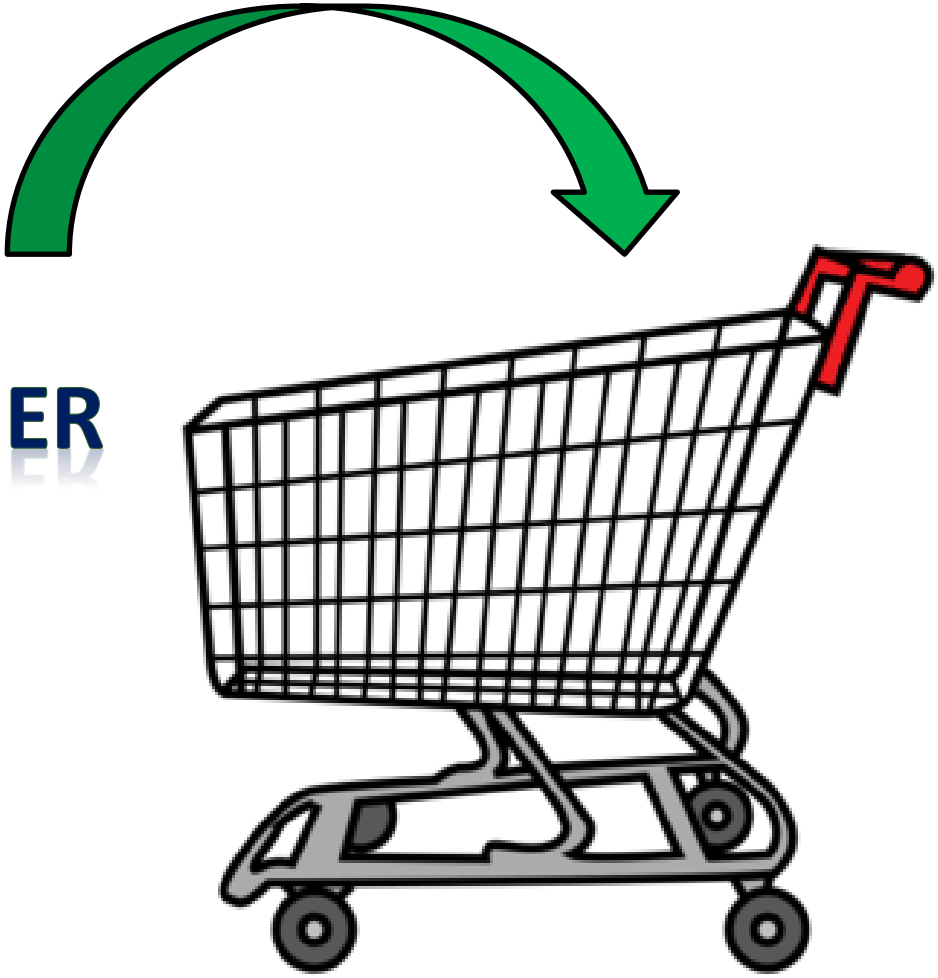

AÑADIR / PONER

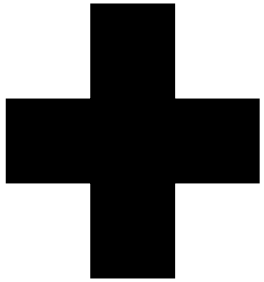

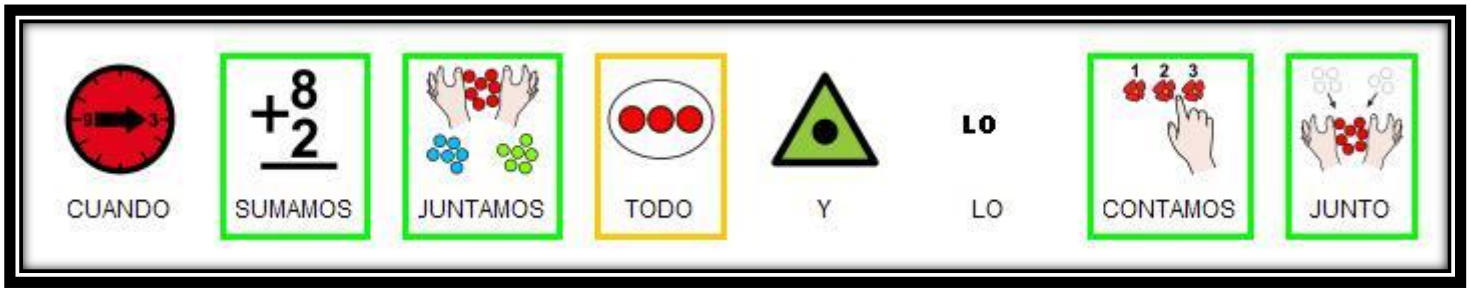

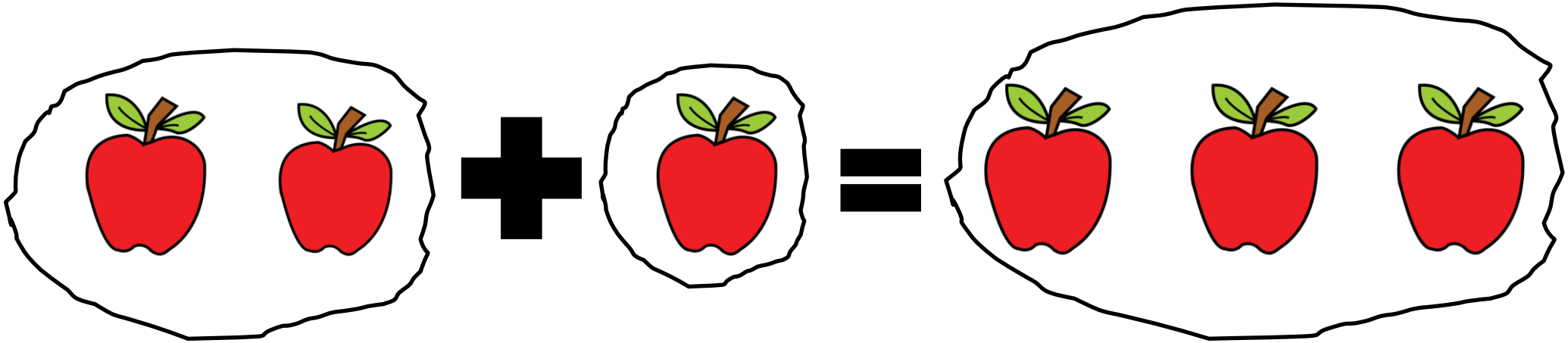

2 + 1 = 3

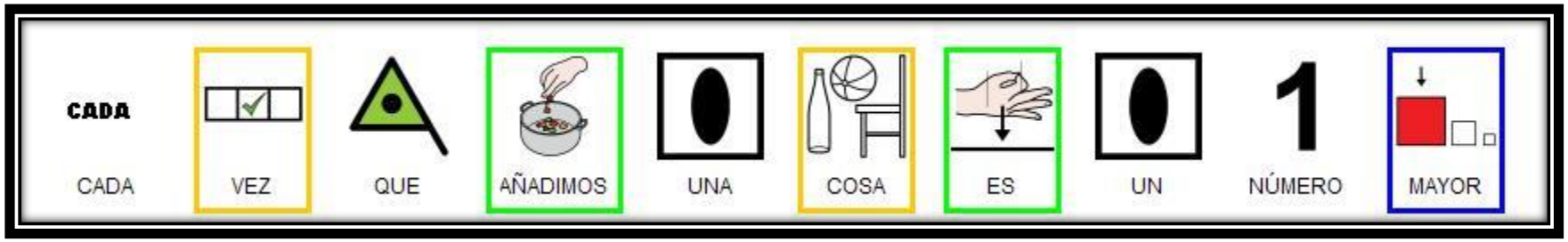
CADA
CADA
VEZ
QUE
AÑADIMOS
UNA
COSA
ES
UN
1
NÚMERO
MAYOR

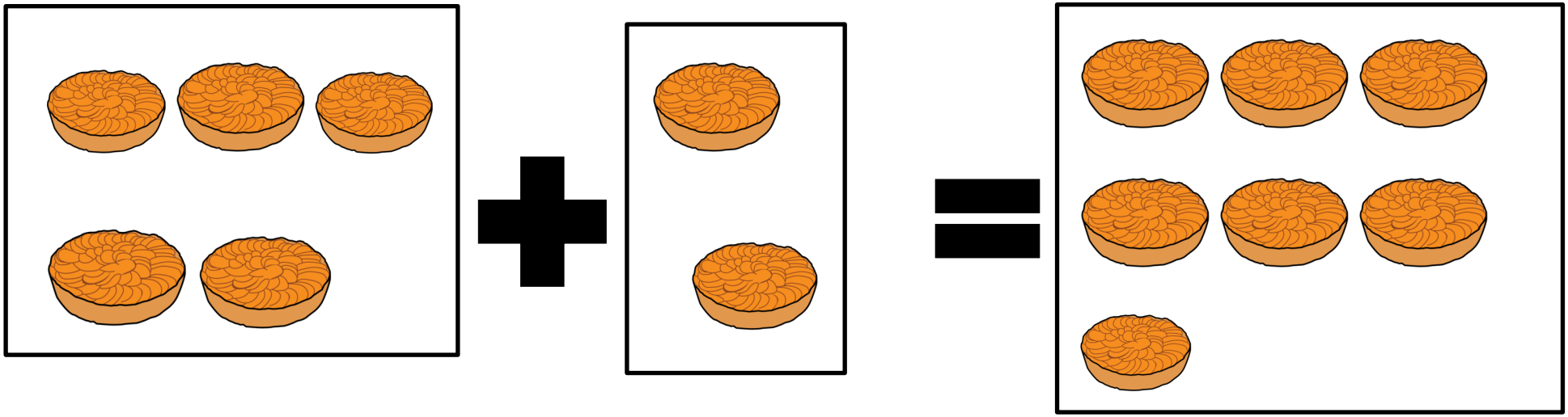

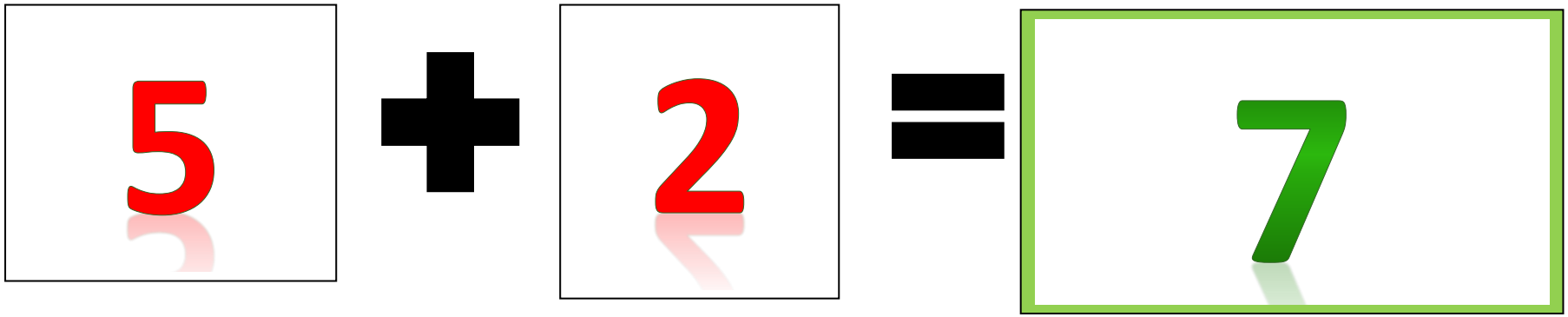
5
2
7

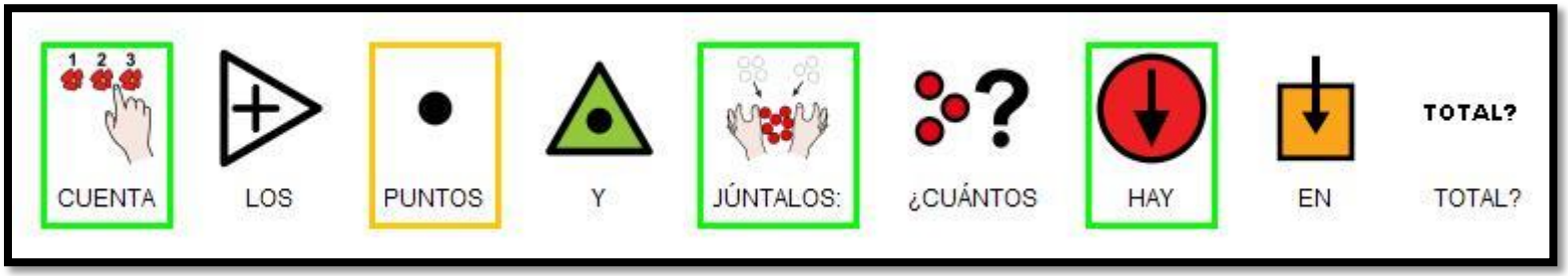

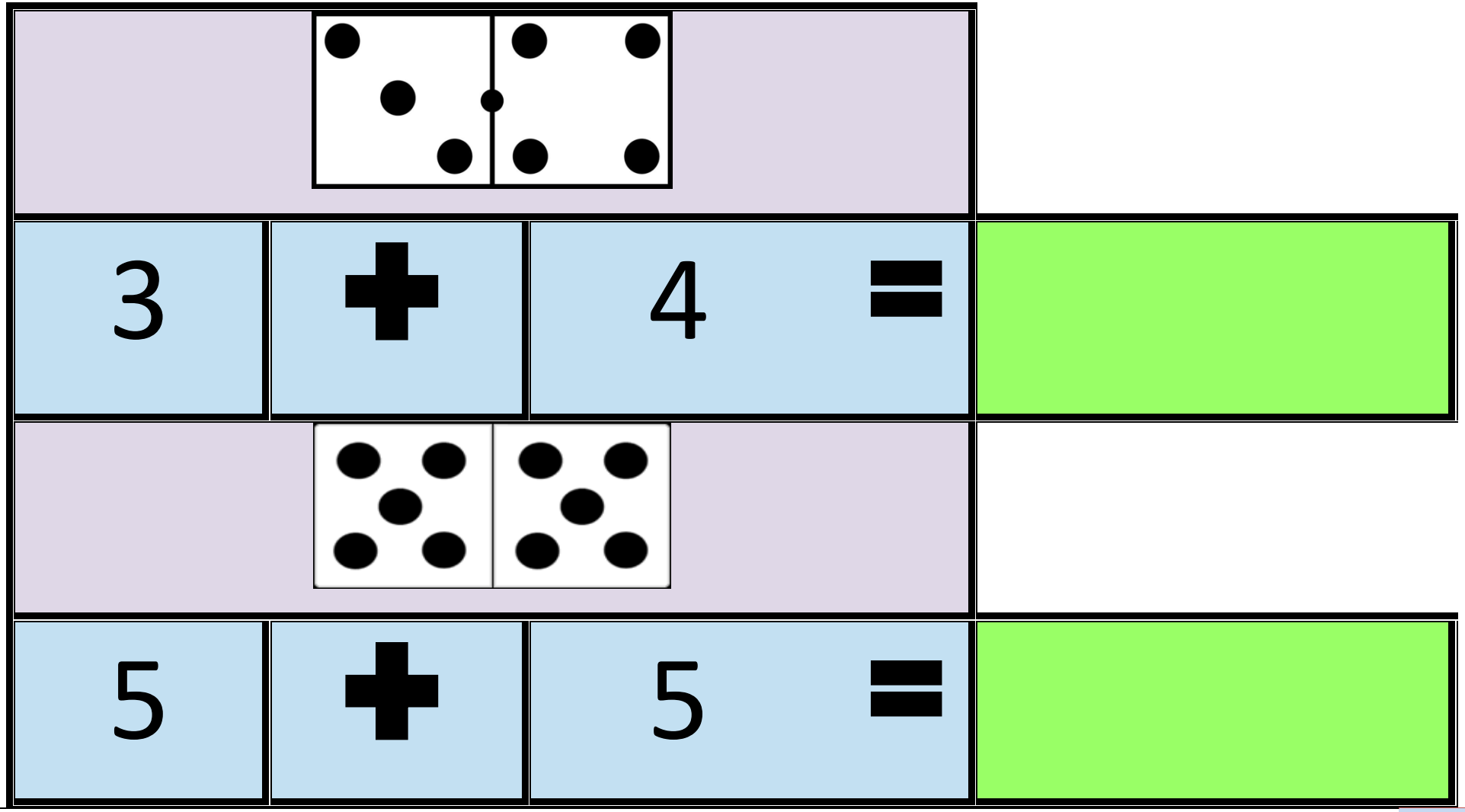

CUENTA
LOS
PUNTOS
Y
JÚNTALOS:
¿CUÁNTOS
HAY
EN
TOTAL?
TOTAL?

3
4
5
5

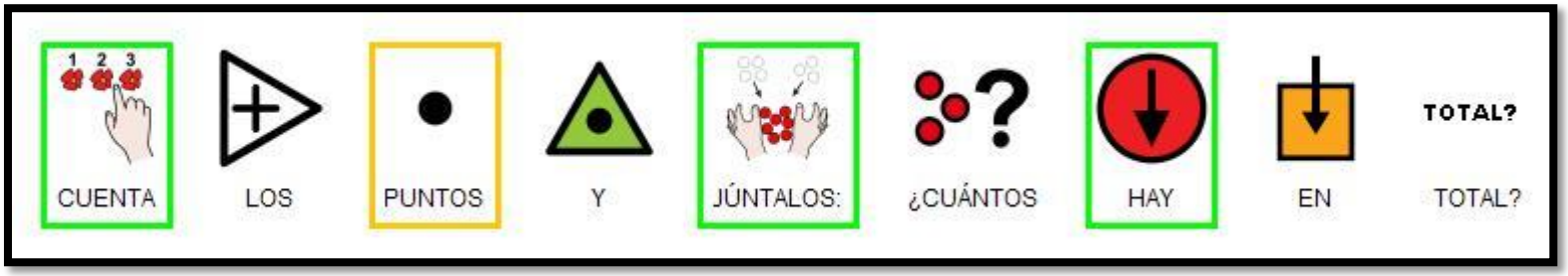

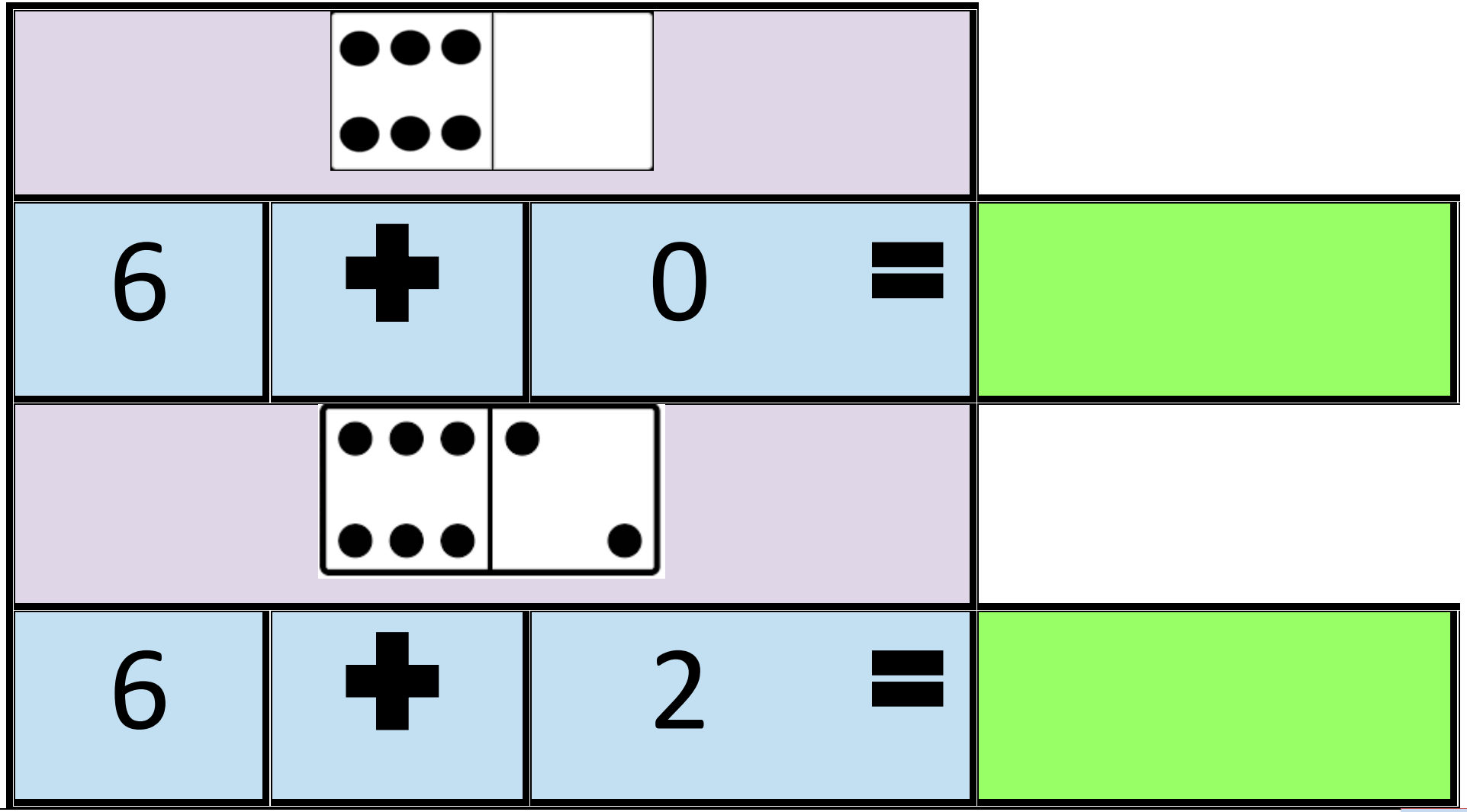

CUENTA
LOS
PUNTOS
Y
JÚNTALOS:
¿CUÁNTOS
HAY
EN
TOTAL?
TOTAL?

6
0

6
2

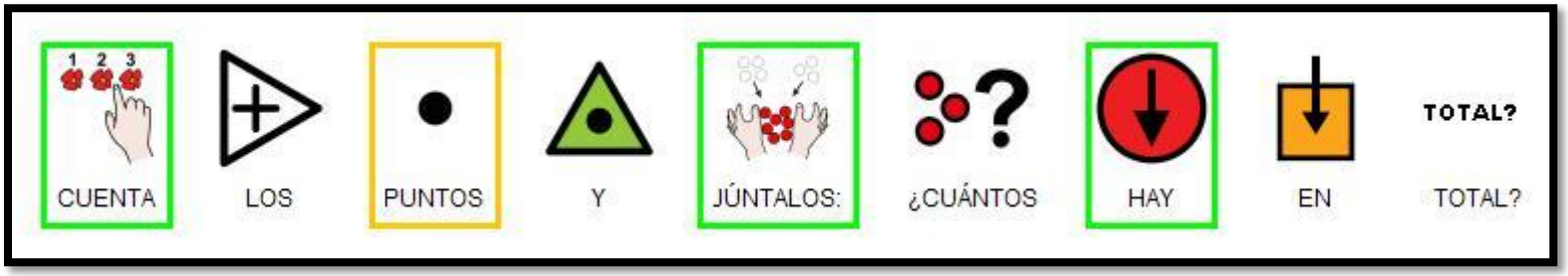

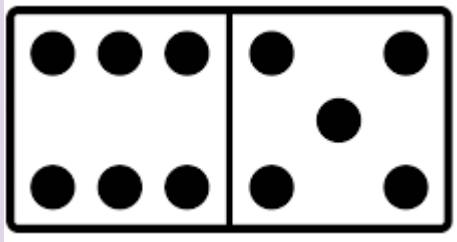

6	+	5	=

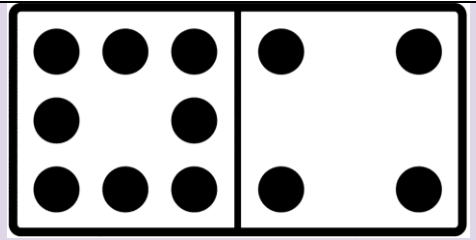

8	+	4	=

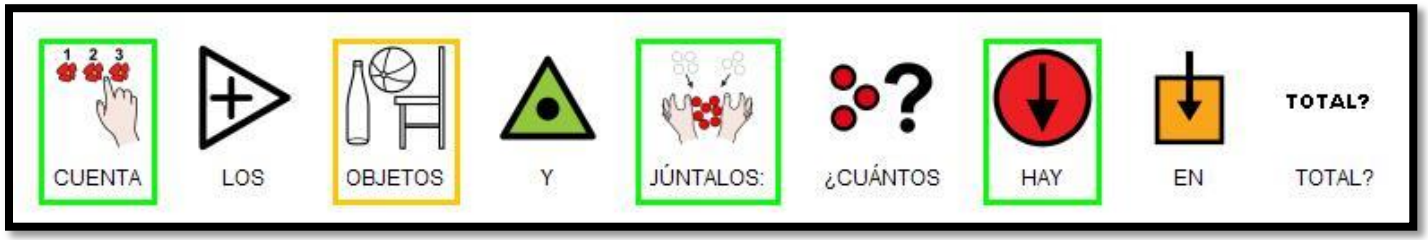

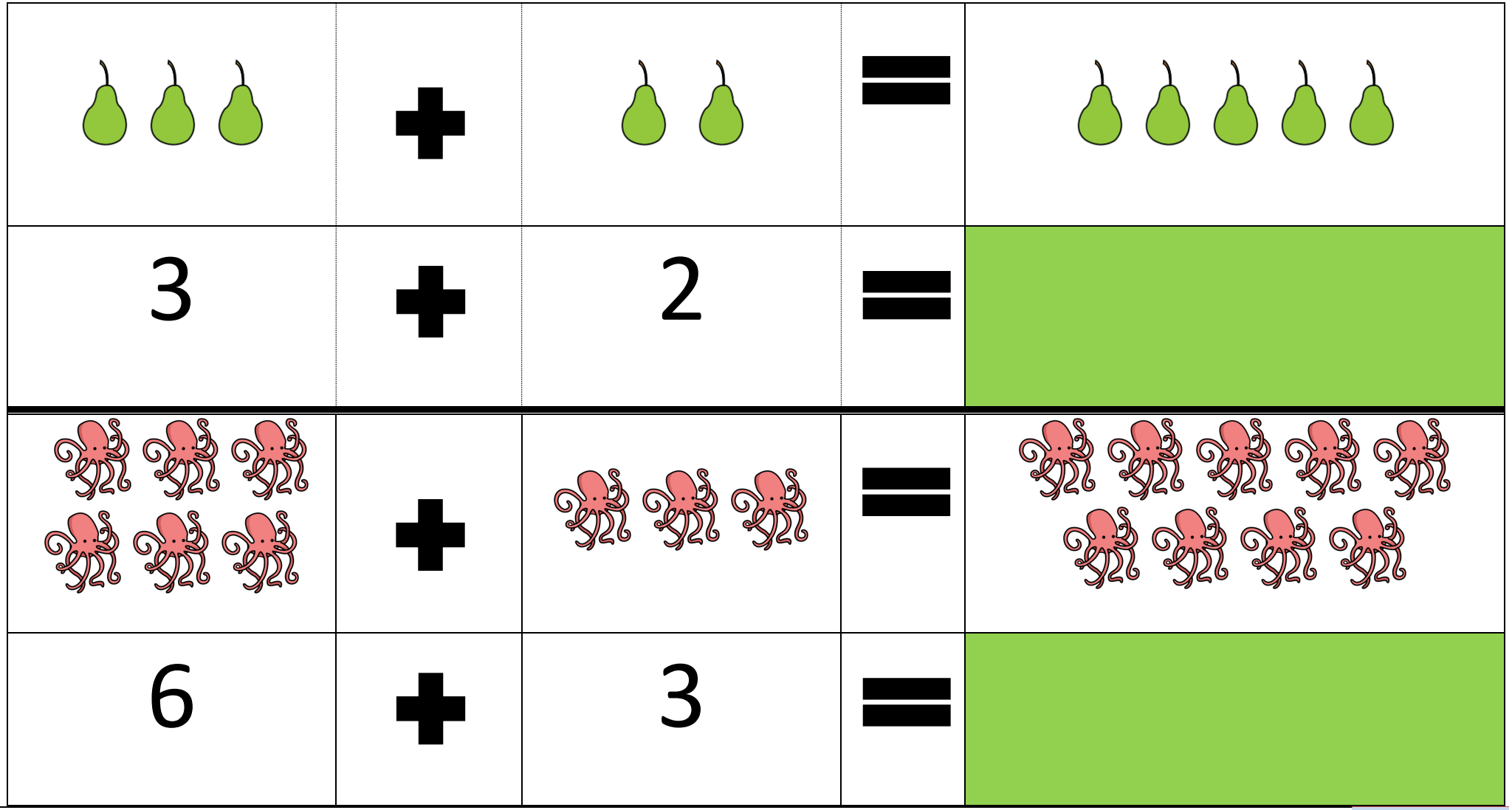

CUENTA
LOS
OBJETOS
Y
JÚNTALOS:
¿CUÁNTOS
HAY
EN
TOTAL?
TOTAL?

3
2
6
3

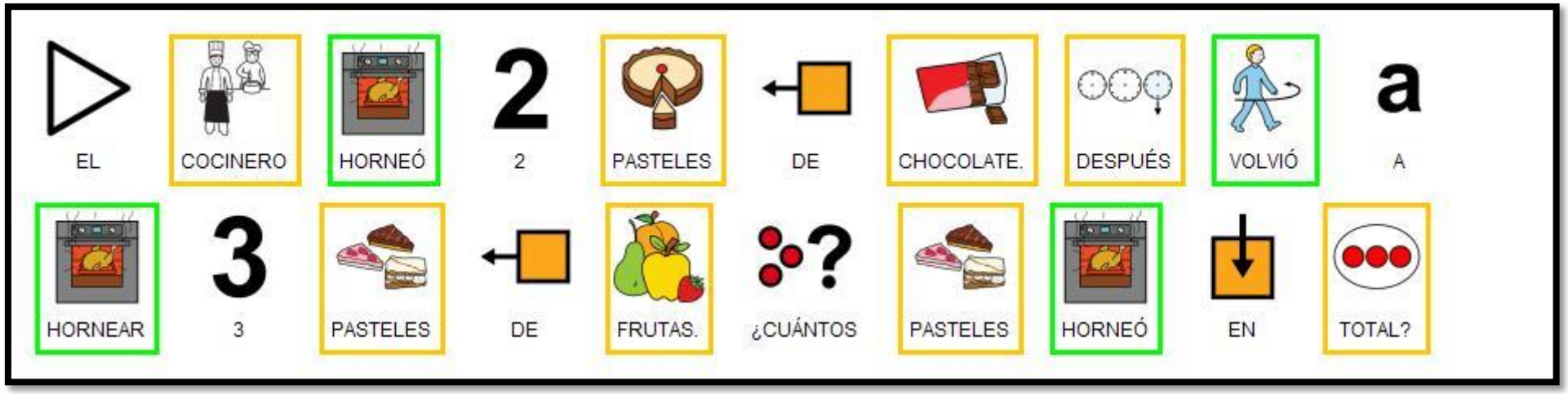

PASTELERO / COCINERO

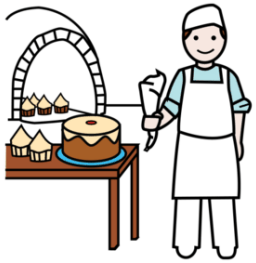

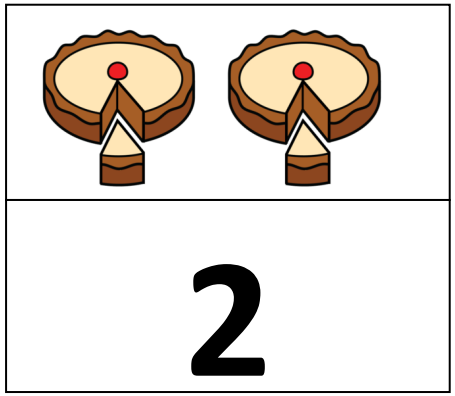

2

PASTELES DE CHOCOLATE

+

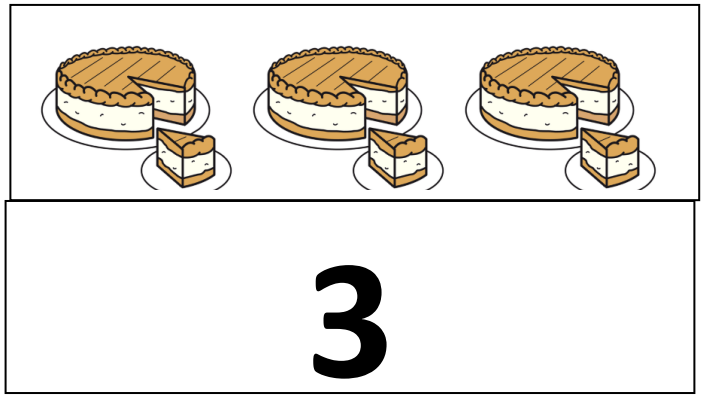

3

PASTELES DE FRUTA

=

TOTAL PASTELES

Contenido: EjerciTEA | Material de distribución GRATUÍTA. PROHIBIDO su uso con FINES LUCRATIVOS
Autor pictogramas: Sergio Palao Procedencia: ARASAAC (http://arasaac.org) Licencia: CC (BY-NC-SA).

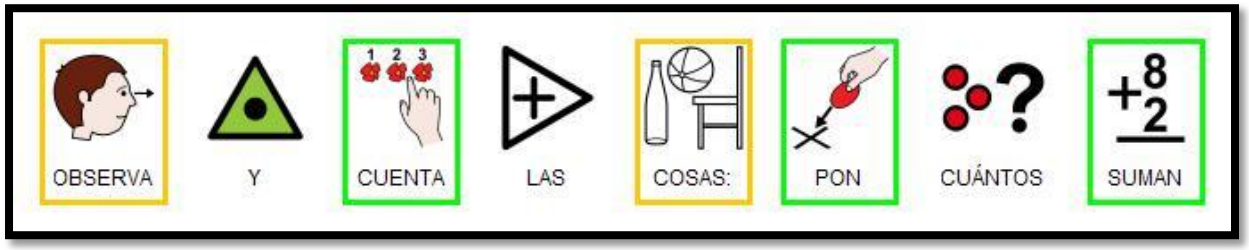

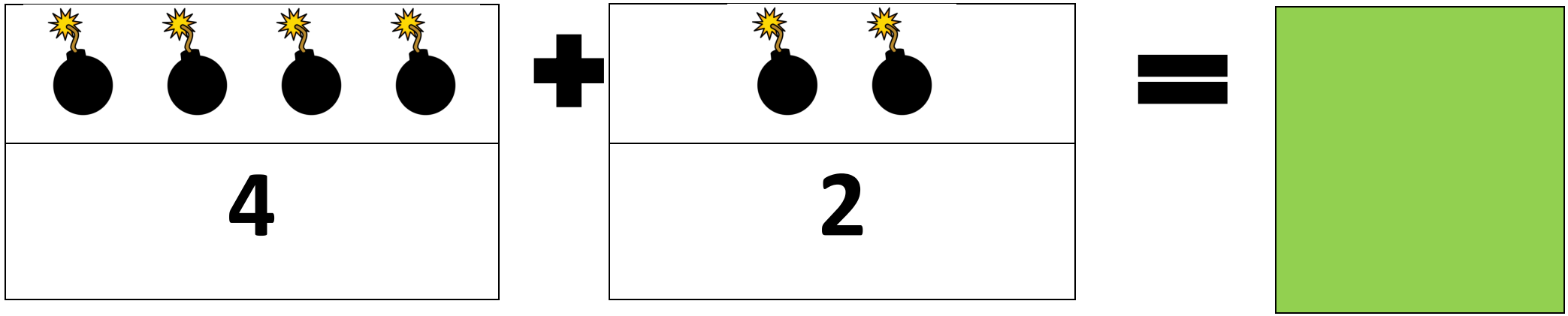

OBSERVA
Y
CUENTA
LAS
COSAS:
PON
CUÁNTOS
SUMAN

4
2

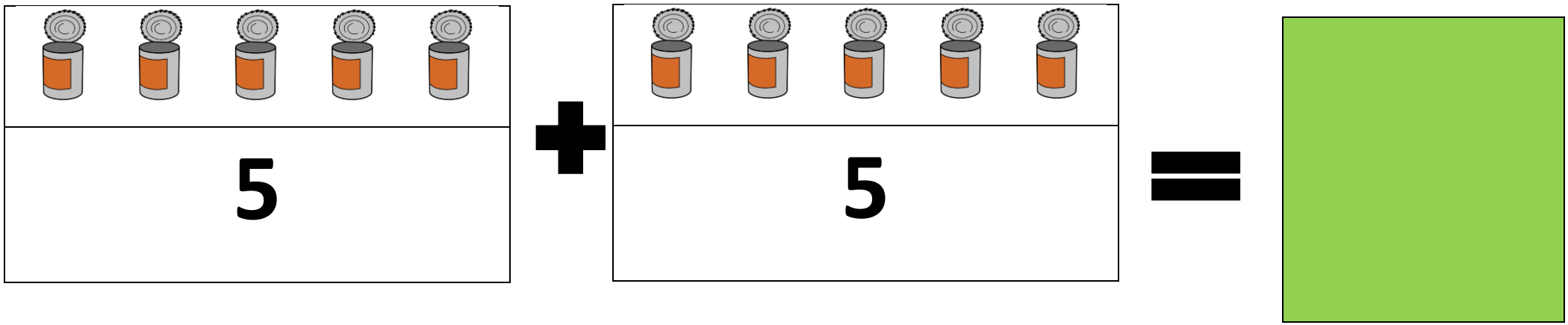
5
5

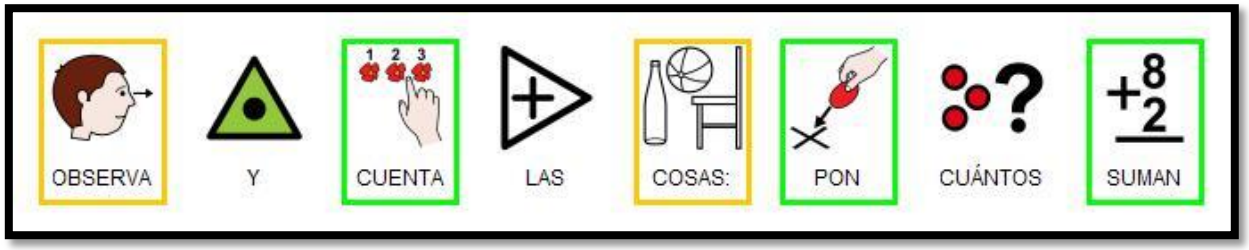

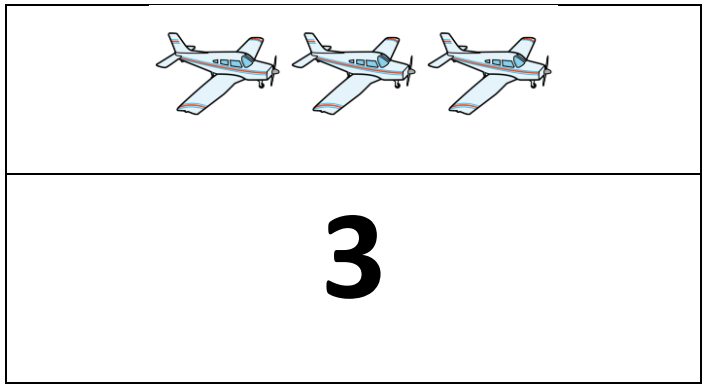

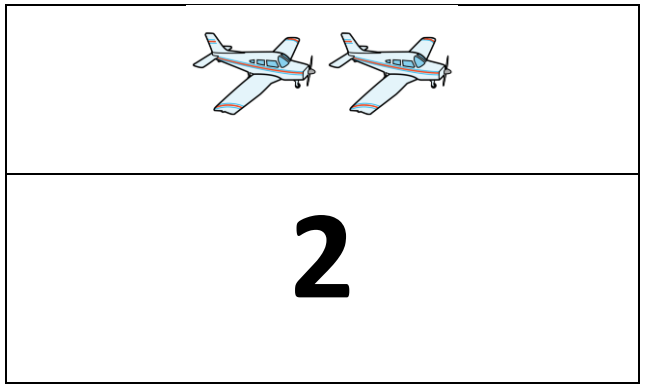

3

+

2

=

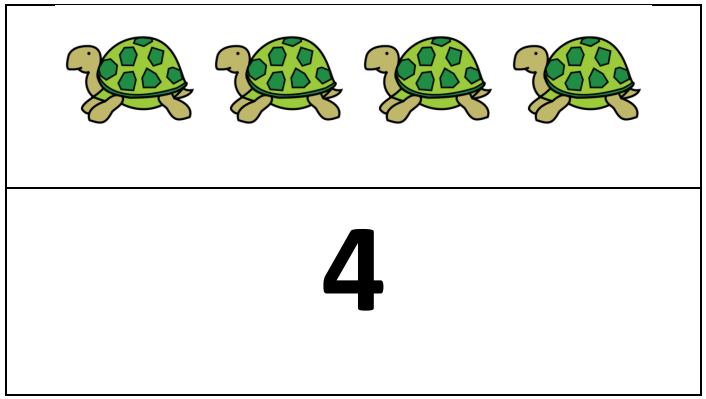

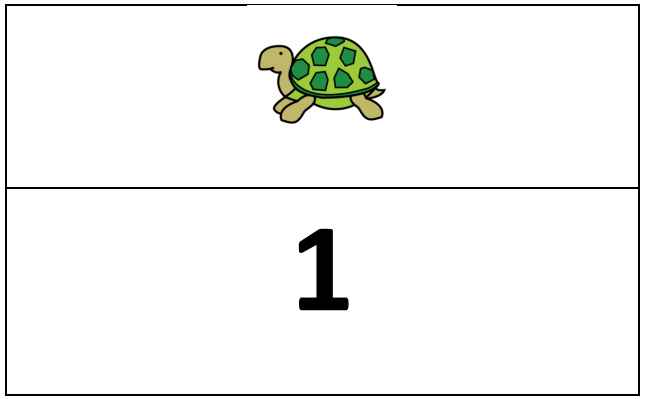

4

+

1

=

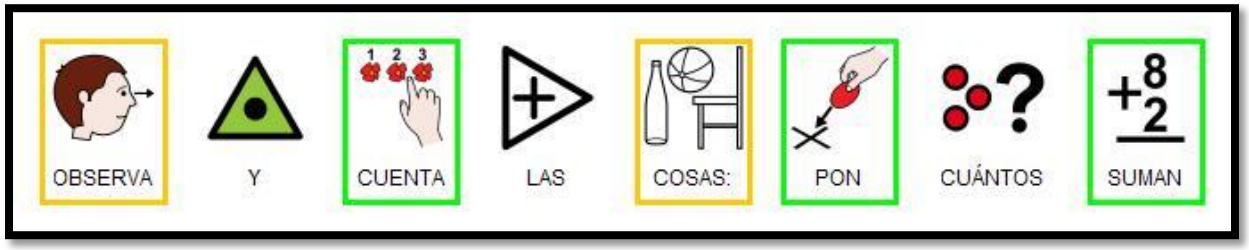

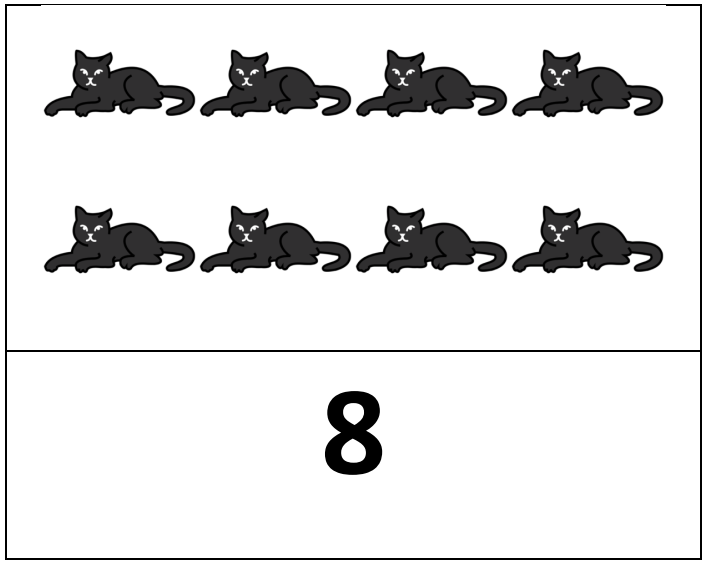

8

+

0

=

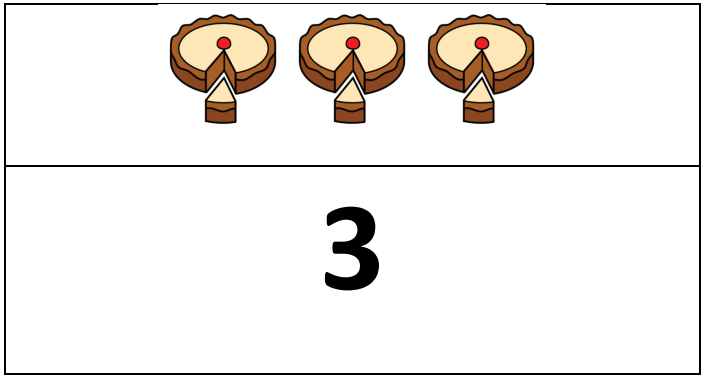

3

+

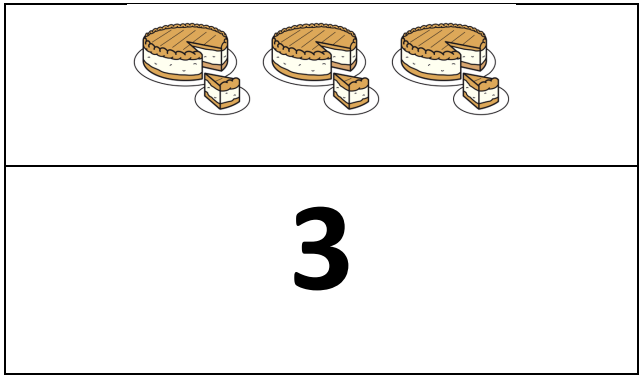

3

=

INTRODUCCIÓN A

LA RESTA

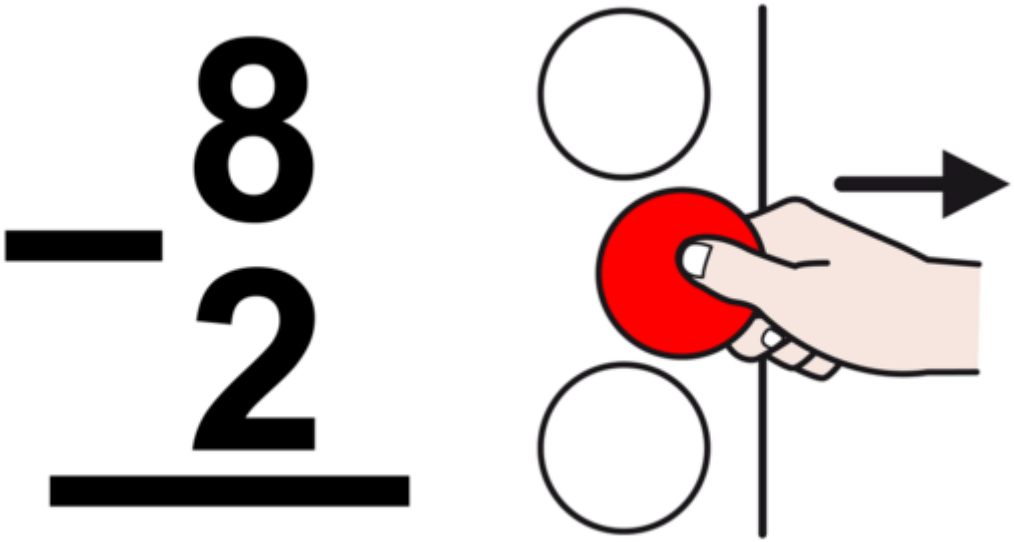

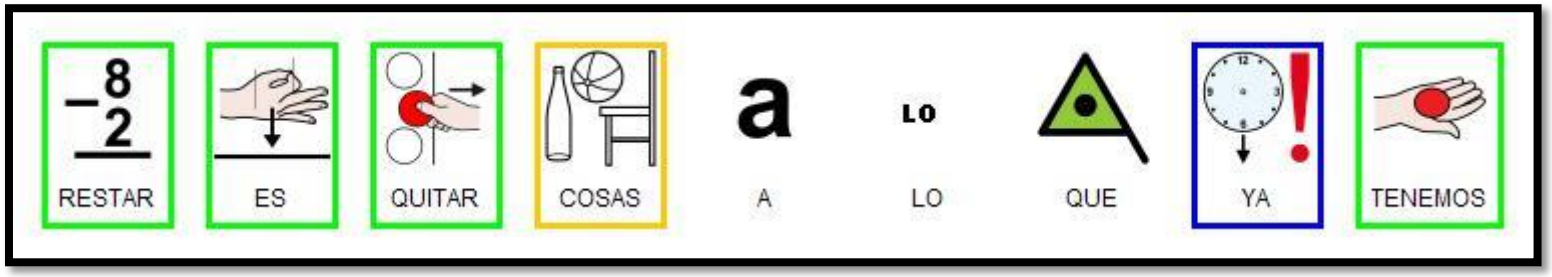

QUITAR

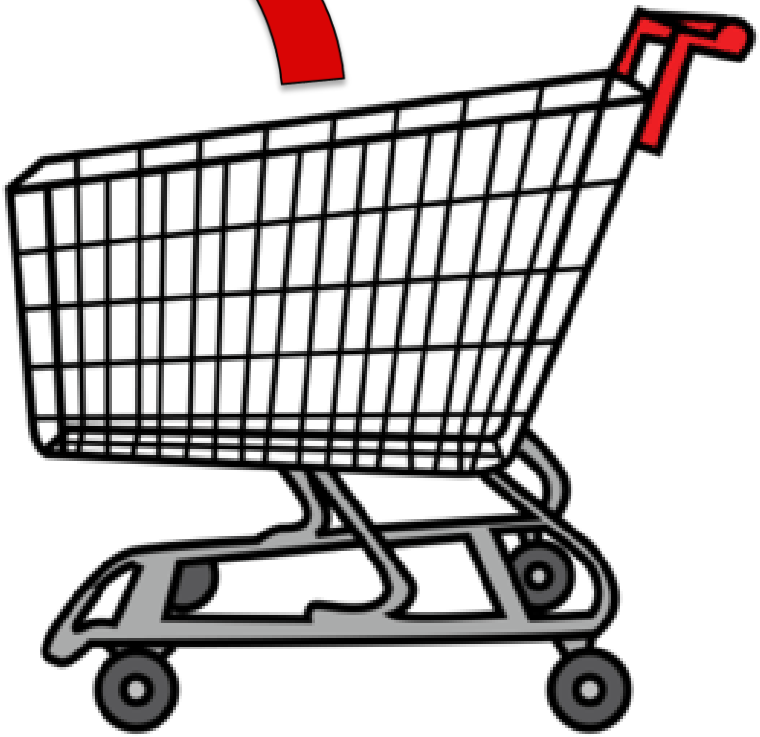

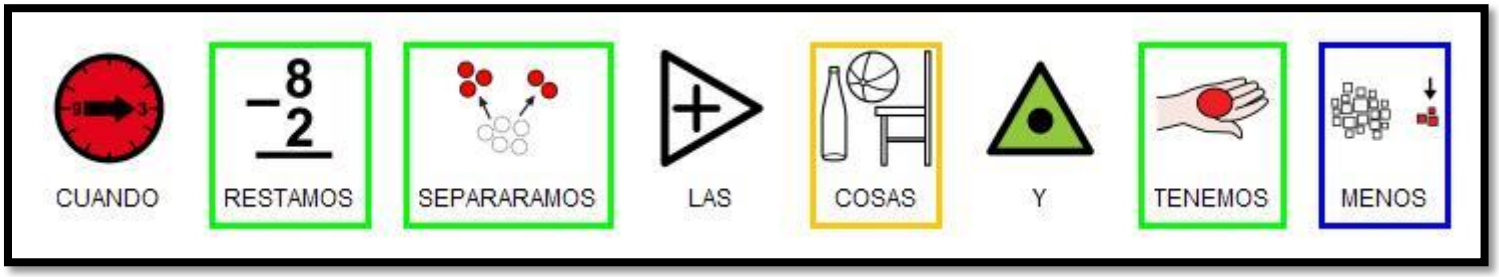

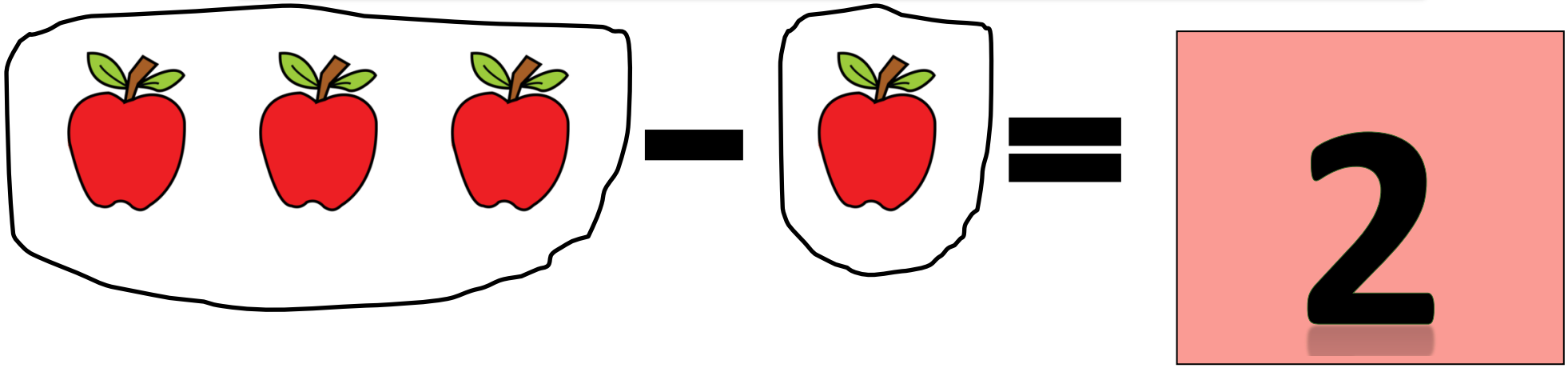

3 - 1 = 2

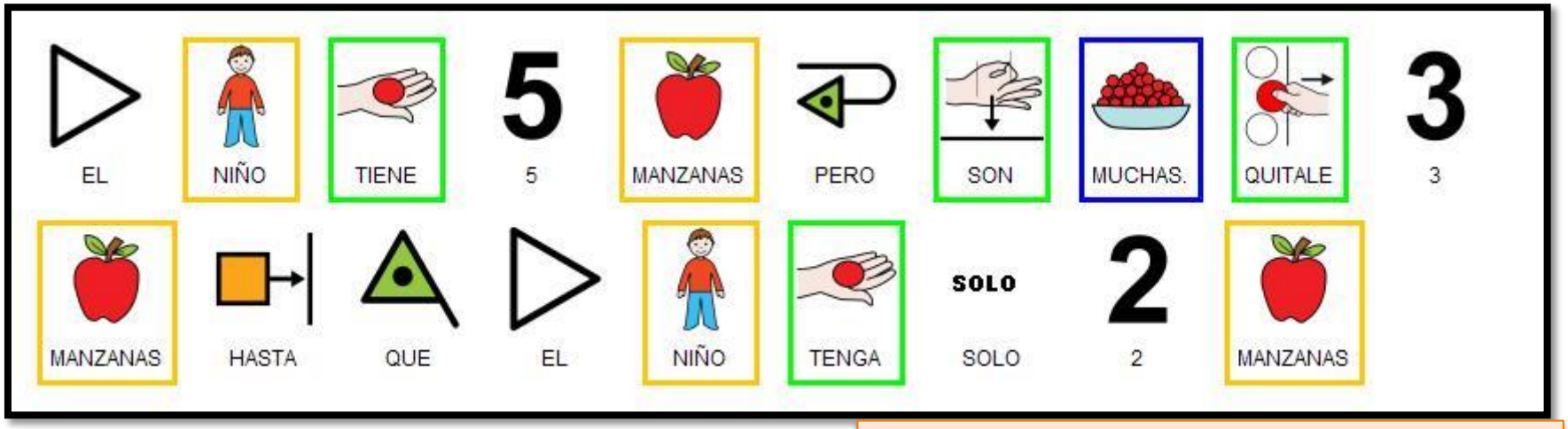

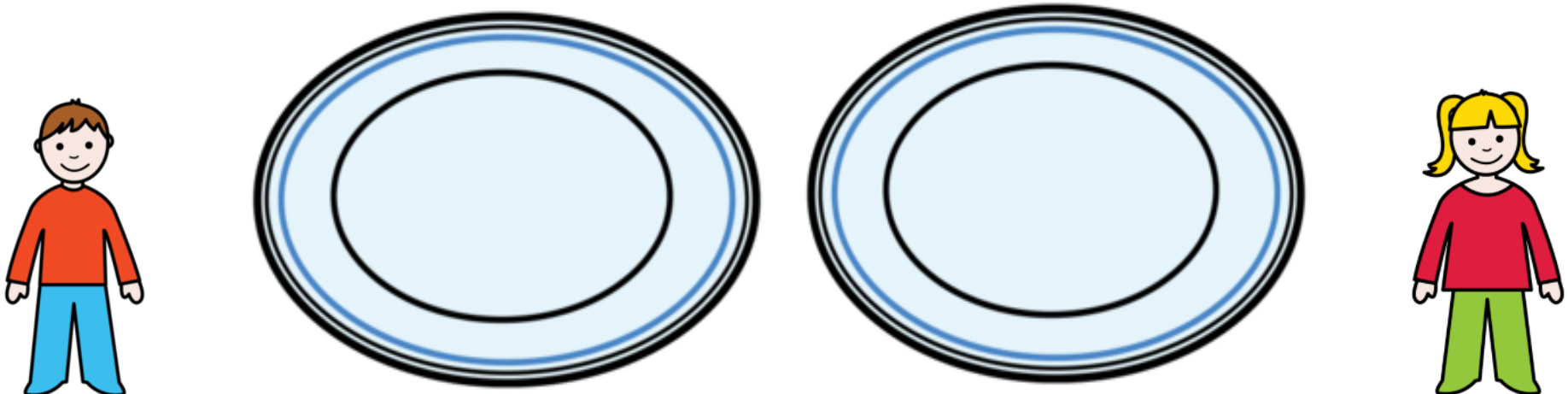

NOTA: COLOCA 5 PUNTOS DE VELCRO EN EL PLATO DEL NIÑO Y TRES EN EL DE LA NIÑA. PEGA 5 FOTOS DE manzanas EN EL PLATO DEL NIÑO PARA HACER EL EJERCCIO

5 – 3 = 2

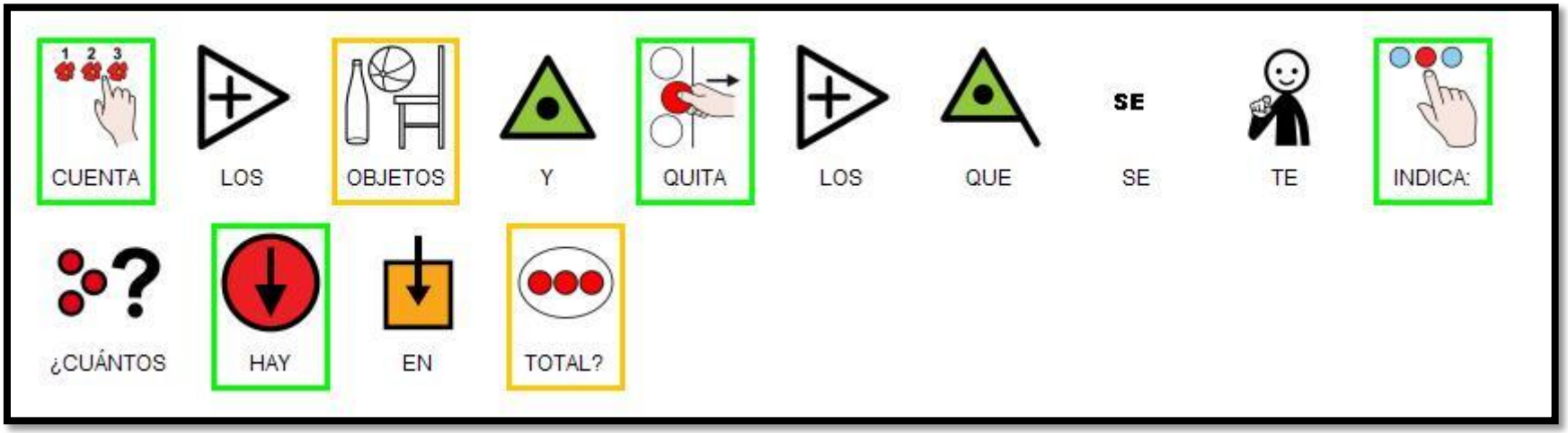
CUENTA

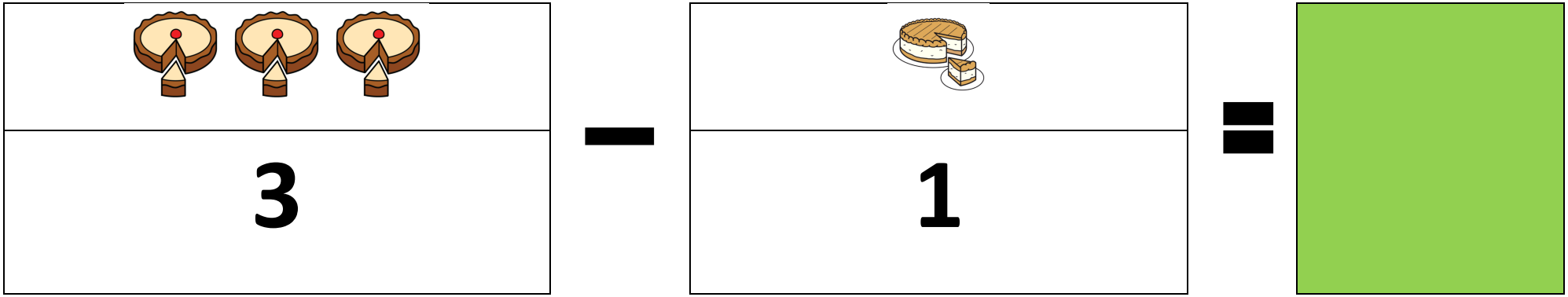

LOS
OBJETOS
Y
QUITA
LOS
QUE
SE
SE
TE
INDICA:
¿CUÁNTOS
HAY
EN
TOTAL?

3
1

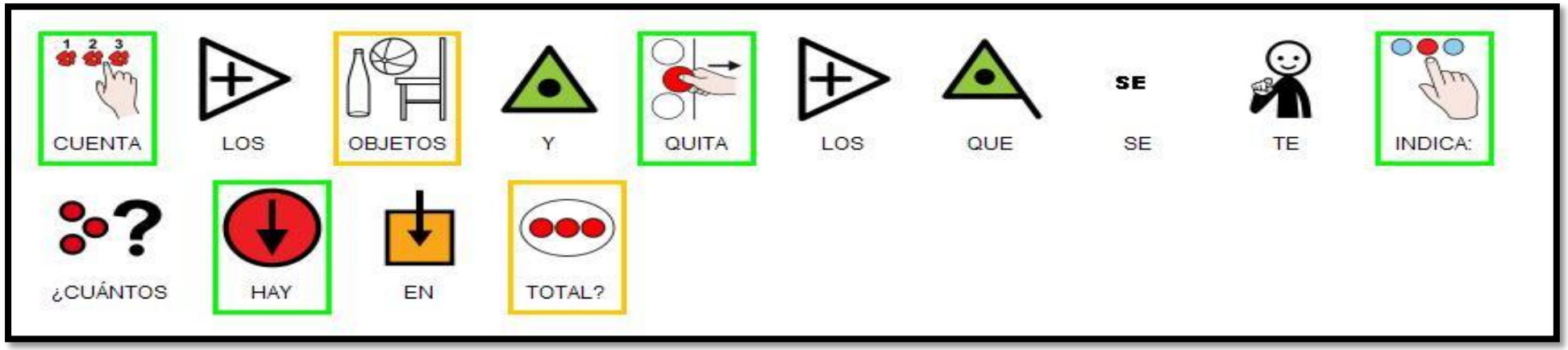

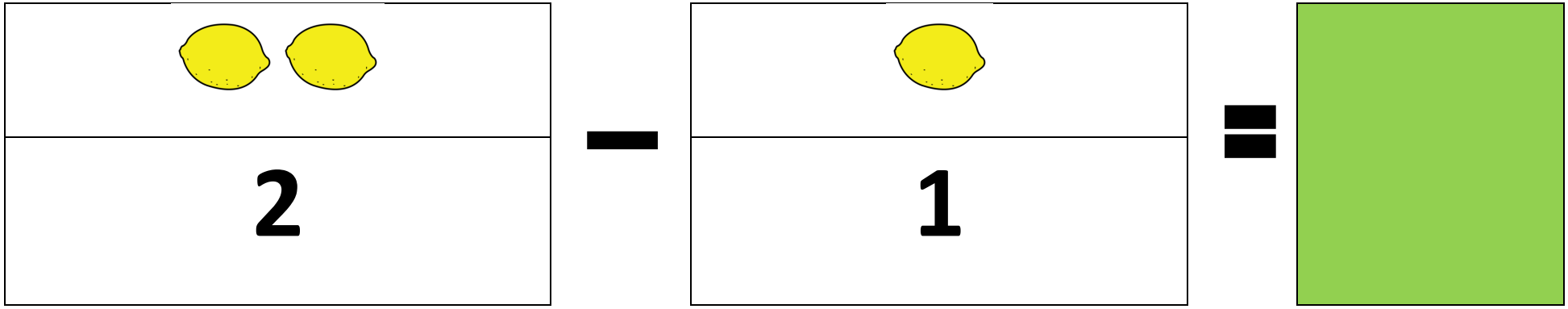

CUENTA
LOS
OBJETOS
Y
QUITA
LOS
QUE
SE
SE
TE
INDICA:
¿CUÁNTOS
HAY
EN
TOTAL?

2
1

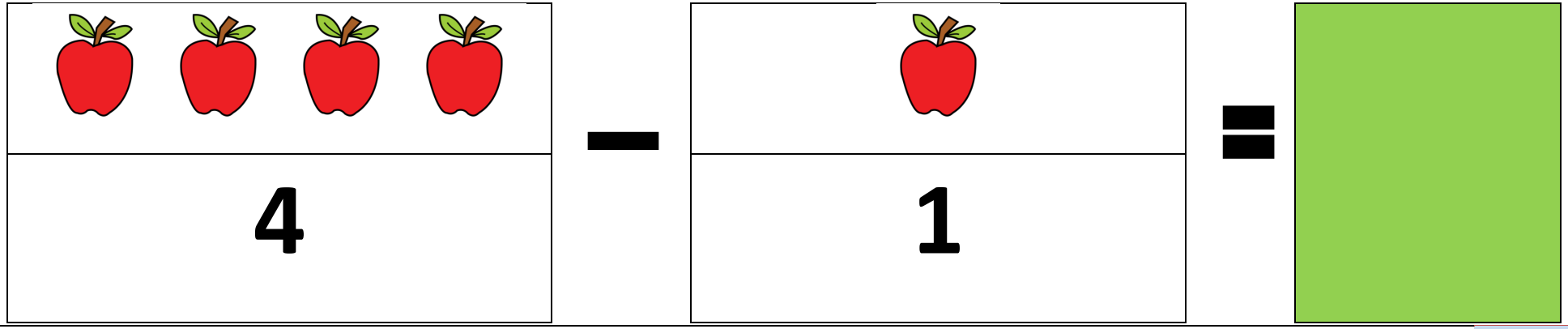
4
1

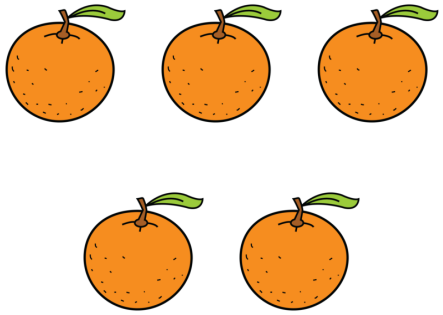

5

−

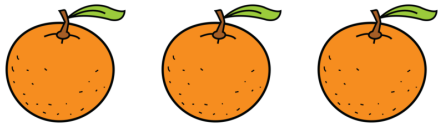

3

=

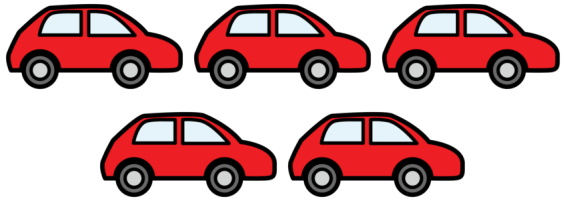

5

−

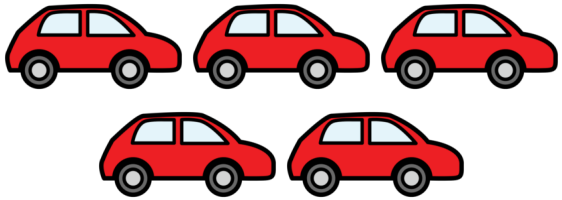

5

=

RECORTABLES PARA CADA EJERCICIO

EJERCICIO PAG. 3 A 6:

1	2	3	4	5
6	7	8	9	10

Contenido: EjerciTEA | Material de distribución GRATUÍTA. PROHIBIDO su uso con FINES LUCRATIVOS
Autor pictogramas: Sergio Palao Procedencia: ARASAAC (http://arasaac.org) Licencia: CC (BY-NC-SA).

EJERCICIO PAG. 7 A 10:

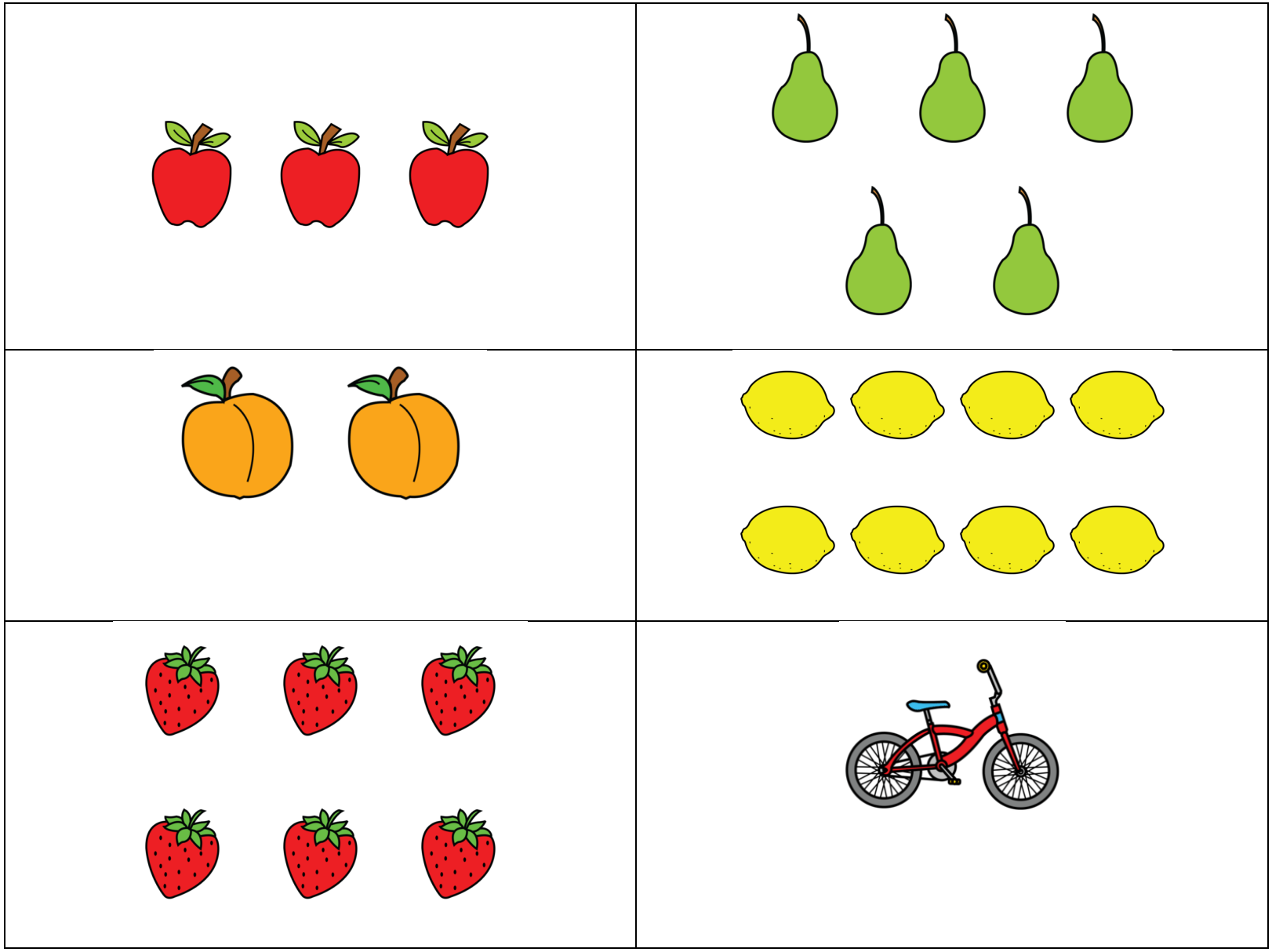

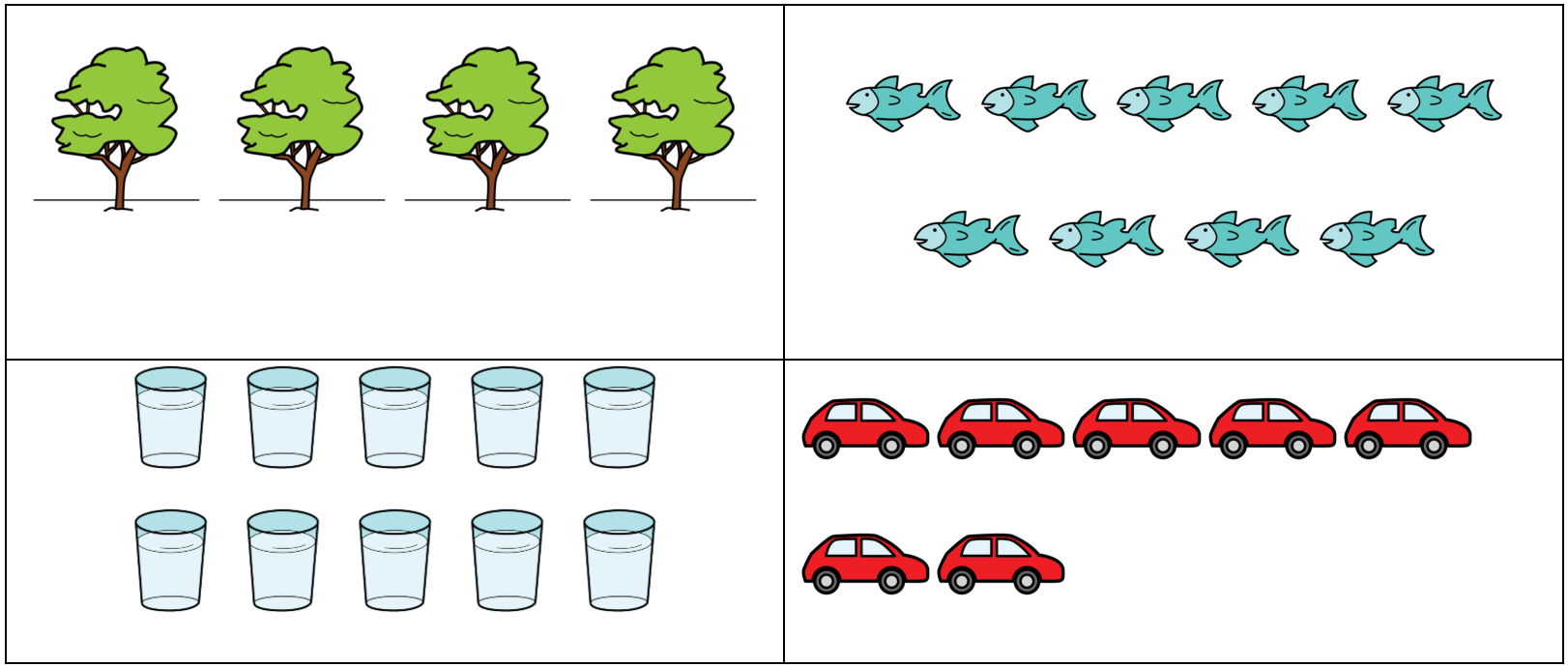

EJERCICIO PAG. 18 A 21: FICHAS DOMINÓ, coger solo las necesarias

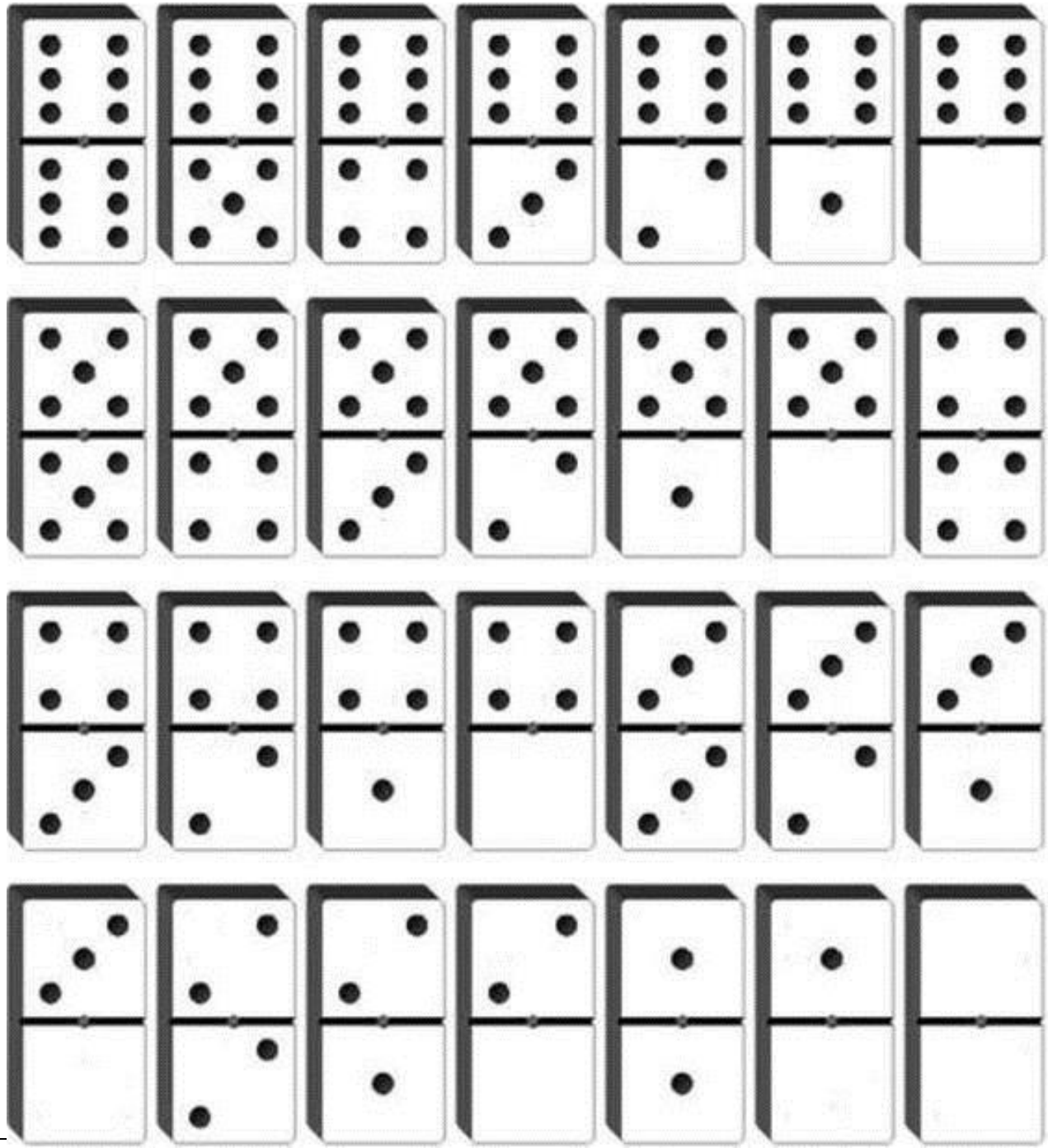

EJERCICIO PAG. 18 A 21: FICHAS DOMINÓ, coger solo las necesarias

Contenido: EjerciTEA | Material de distribución GRATUÍTA. PROHIBIDO su uso con FINES LUCRATIVOS
Autor pictogramas: Sergio Palao Procedencia: ARASAAC (http://arasaac.org) Licencia: CC (BY-NC-SA).

EJERCICIO PAG. 22 A 23: coger solo las necesarias

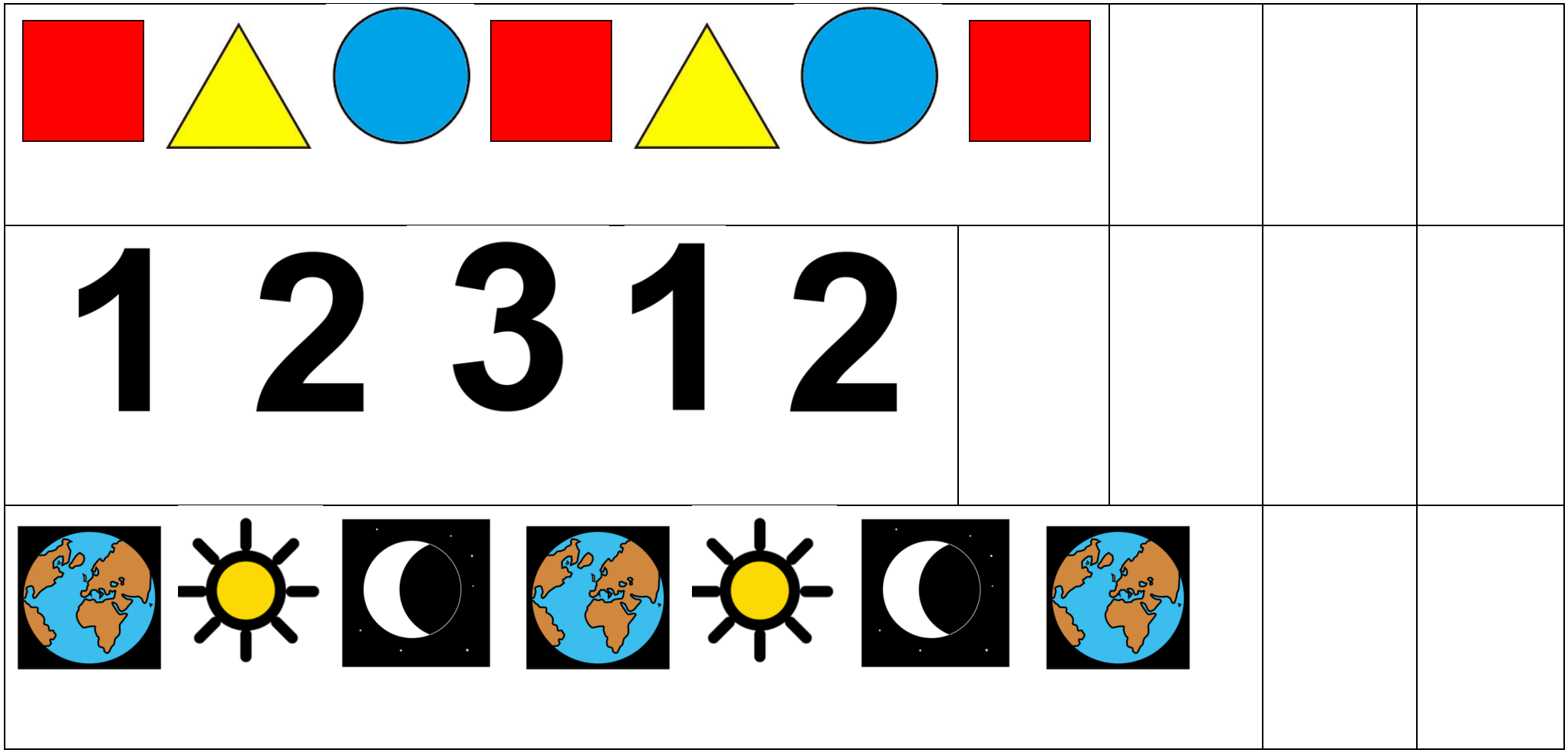

EJERCICIO PAG. 22 A 23: coger solo las necesarias

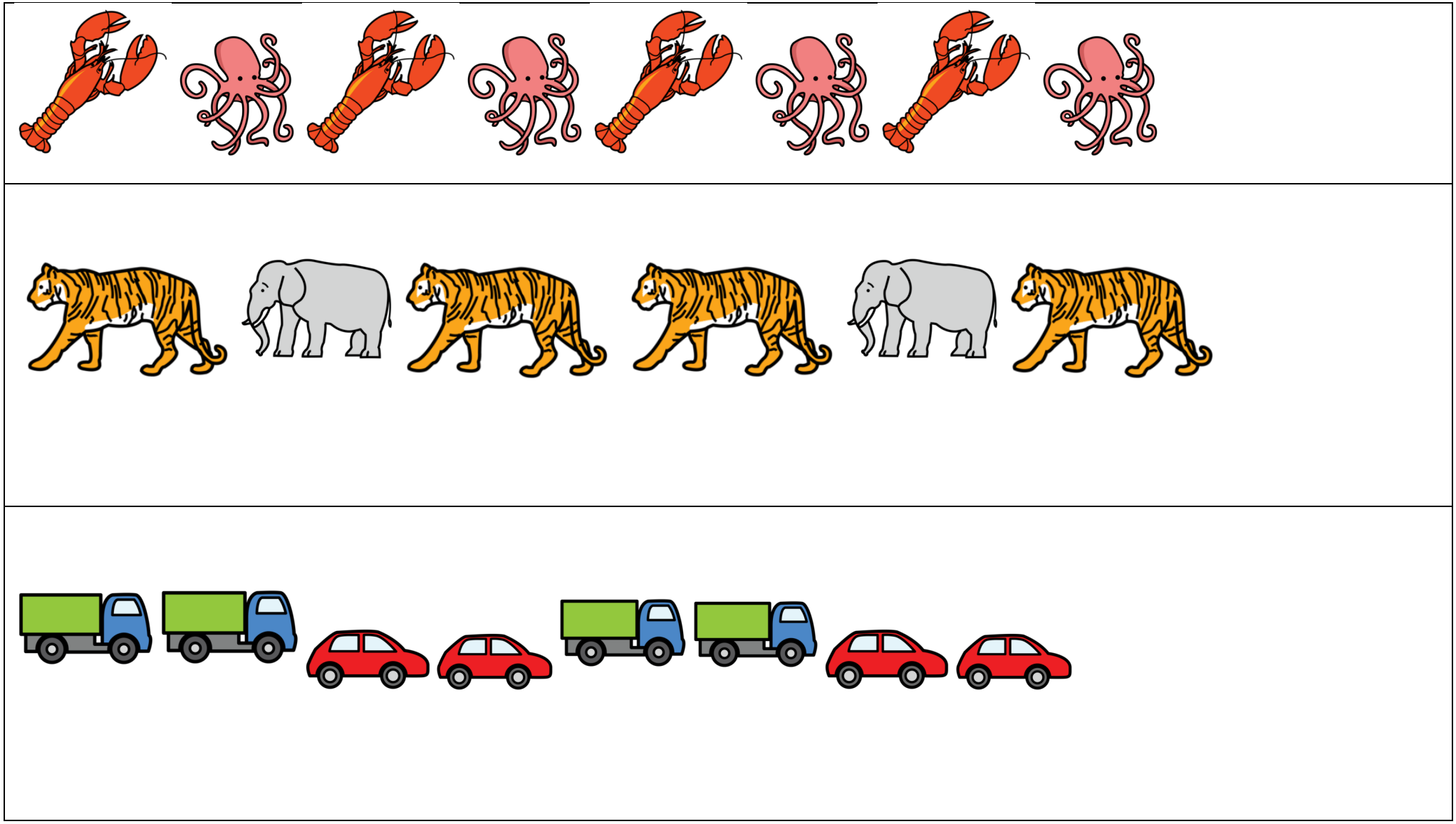

EJERCICIO PAG. 24

3	5	2	2

EJERCICIO PAG. 25 A 28

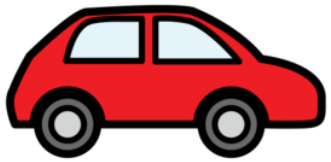	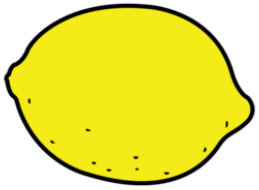	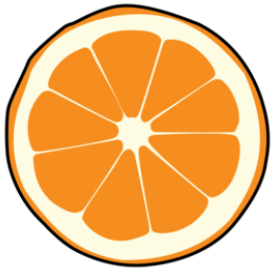	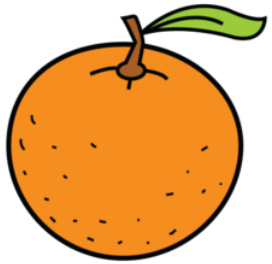

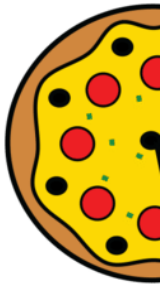
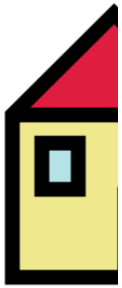
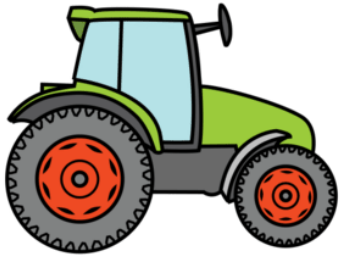
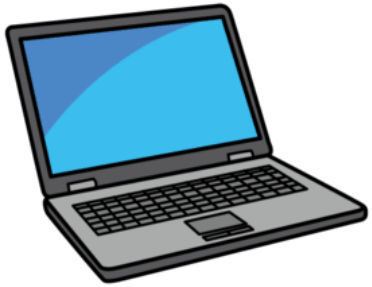
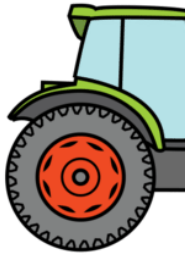
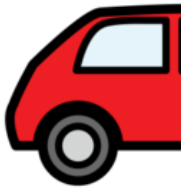
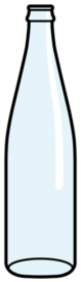
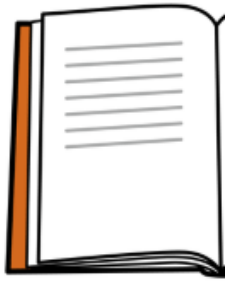
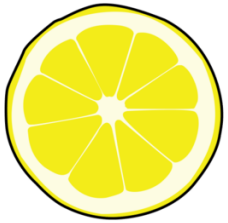
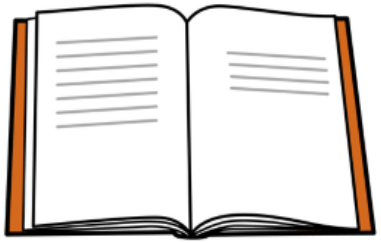
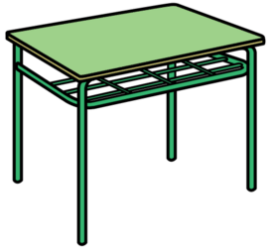
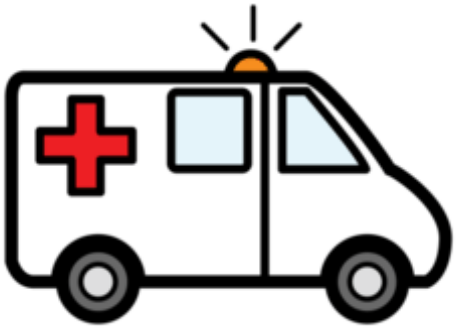

EJERCICIO PAG. 31

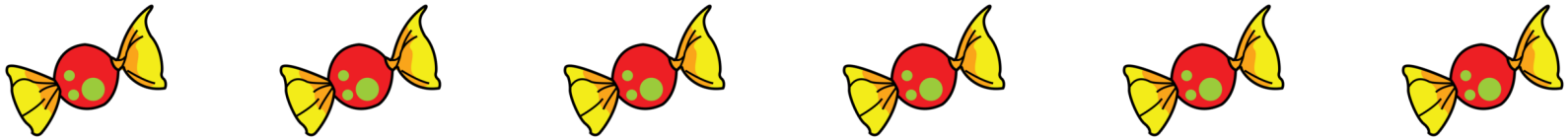

EJERCICIO PAG. 32 A 33

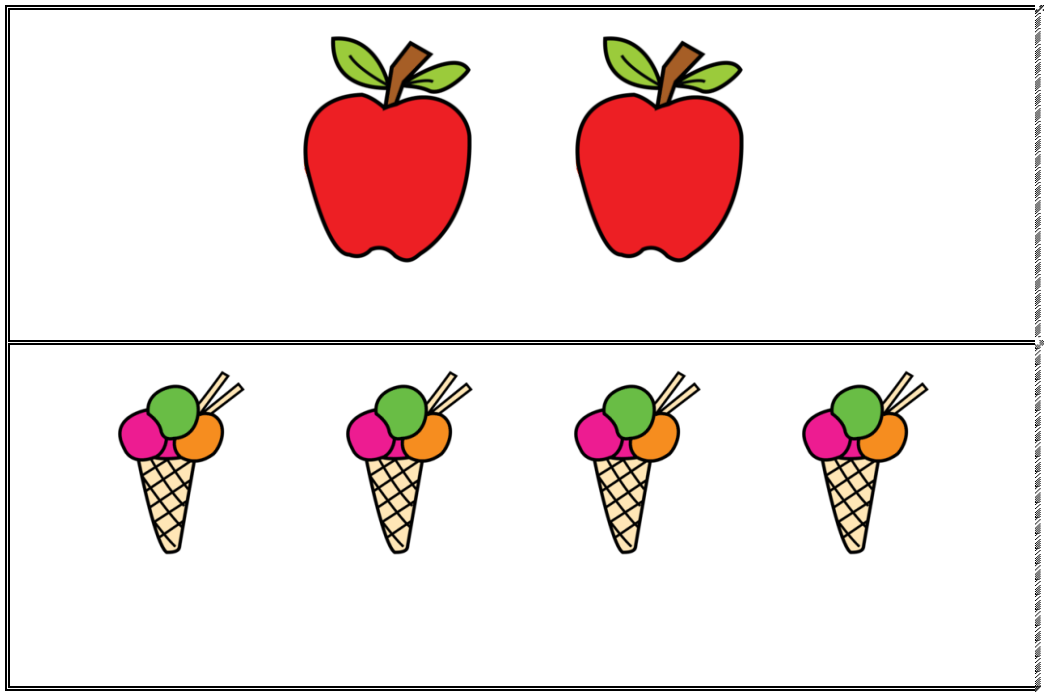

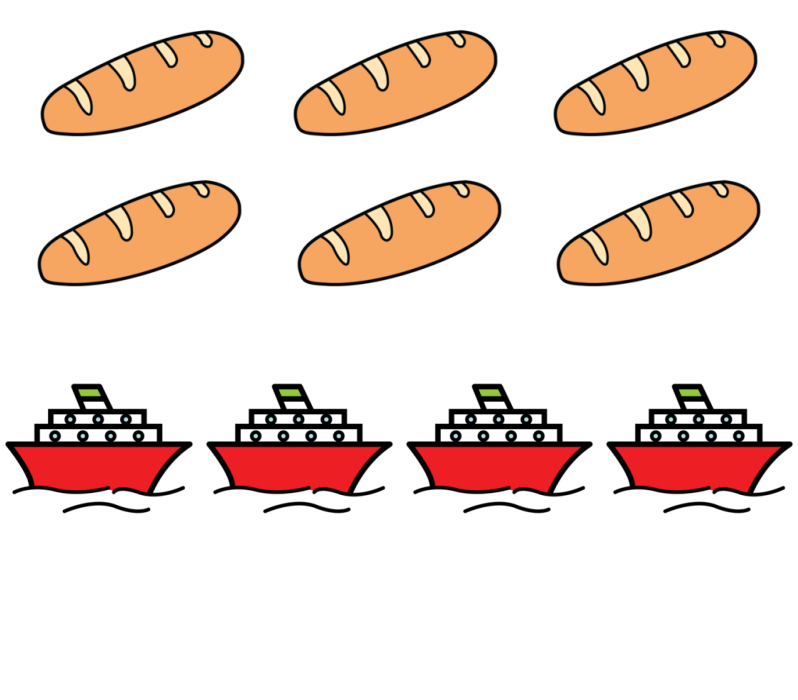

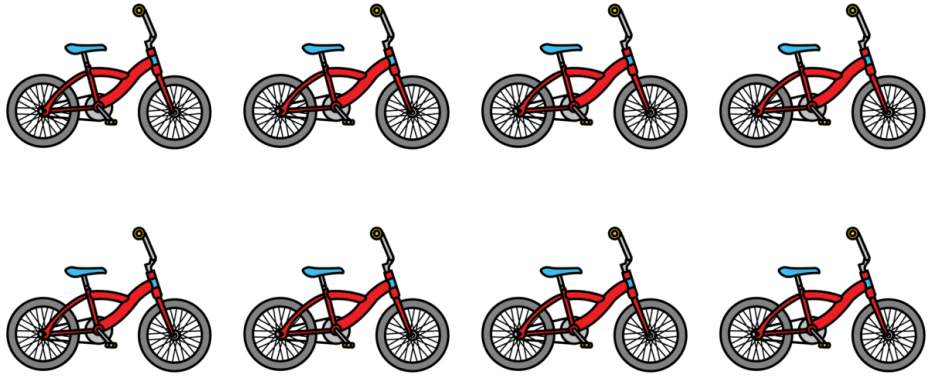	
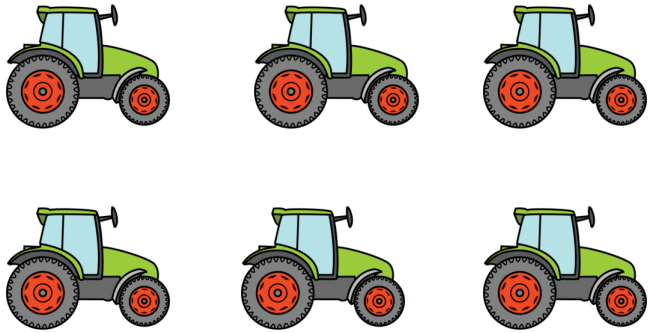	

EJERCICIO PAG. 36 A 37

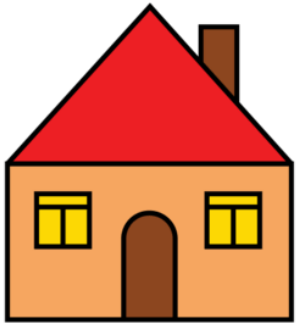
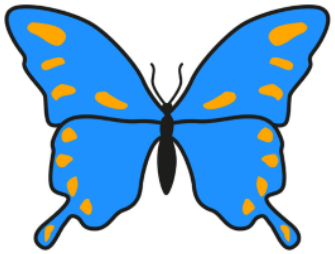
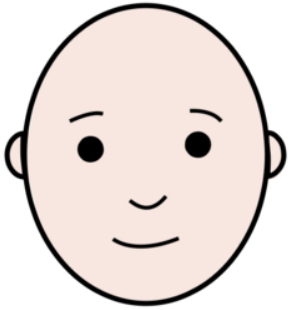
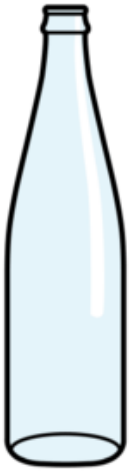

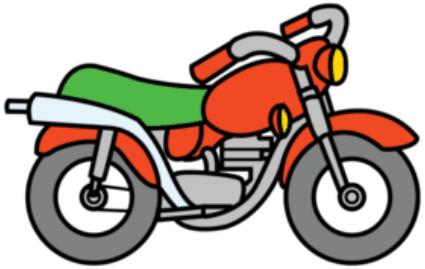
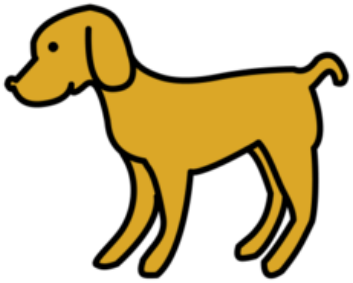
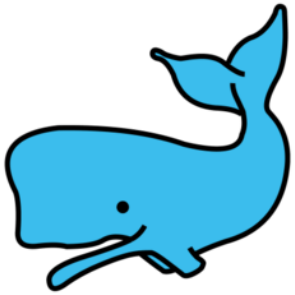
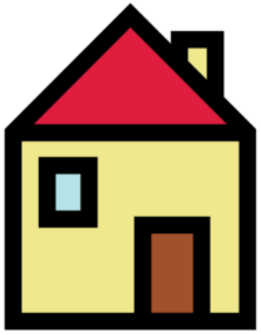

EJERCICIO PAG. 43

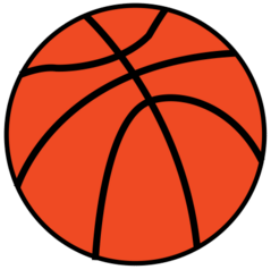

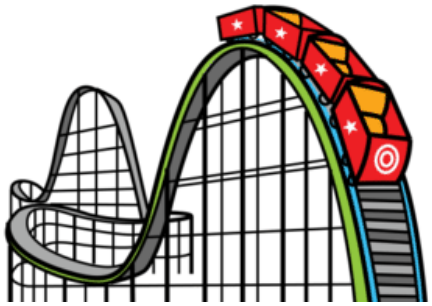

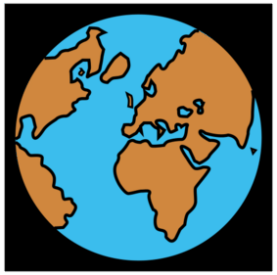

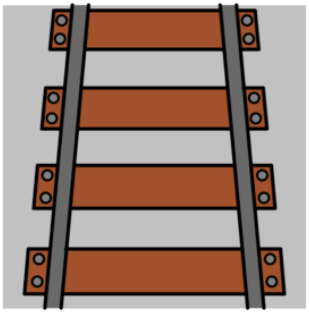

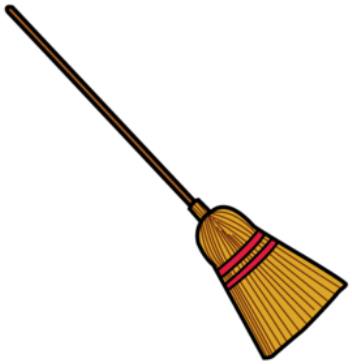

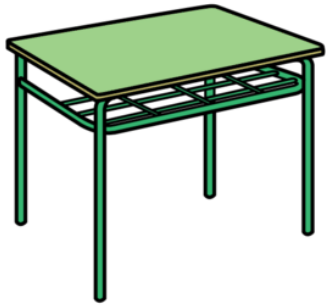

EJERCICIO PAG. 46 Y 48

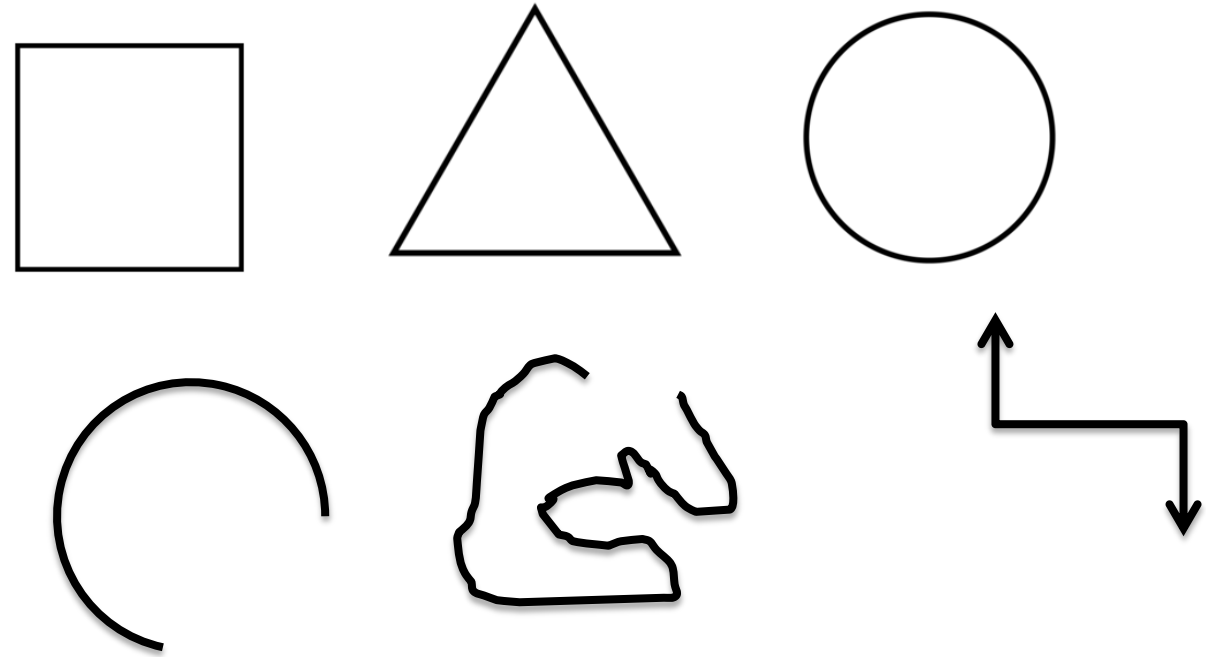

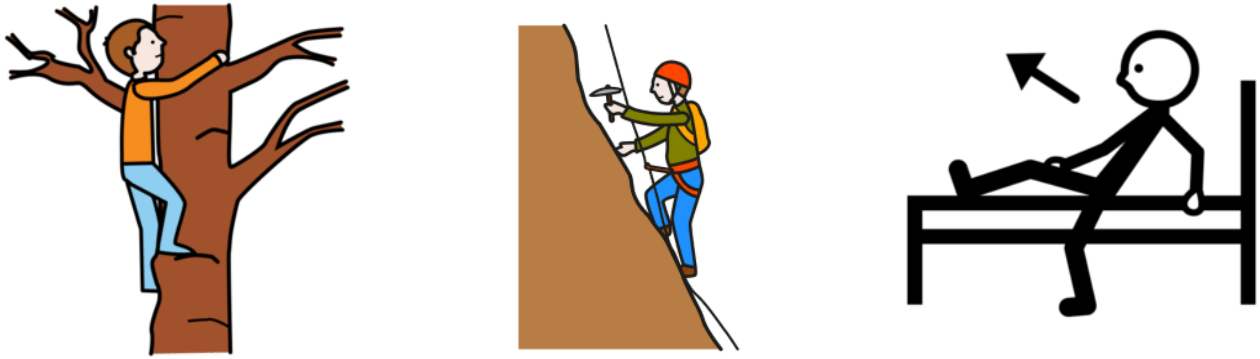

EJERCICIO PAG. 55 Y 66

3	8	14	22	25	30	31	37	38	
43	46	49	52	62	65	73	77	84	90
88	91	96							100

Contenido: EjerciTEA | Material de distribución GRATUÍTA. PROHIBIDO su uso con FINES LUCRATIVOS
Autor pictogramas: Sergio Palao Procedencia: ARASAAC (http://arasaac.org) Licencia: CC (BY-NC-SA).

EJERCICIO PAG. 57

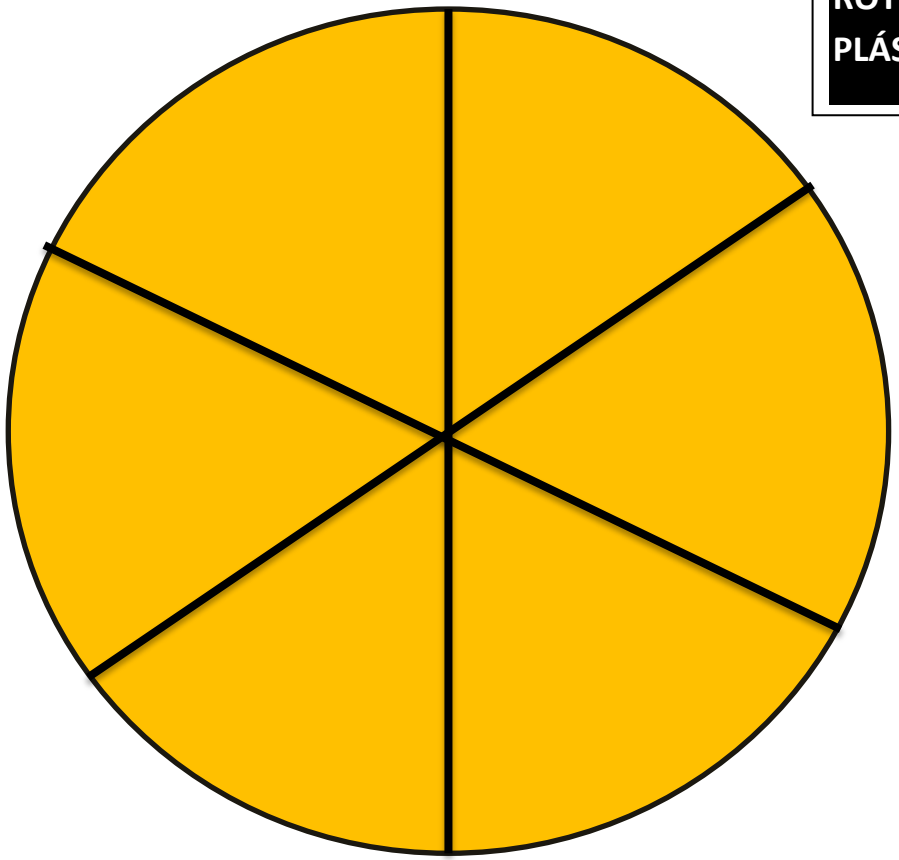

DIBUJAR A MANO DE 1 A 6 PUNTOS NEGROS GORDOS EN CADA TROZO DE PIZZA. SI YA LO HAS PLASTIFICADO Y LEES ESTO AHORA PUEDES HACERLO CON UN ROTULADOR PERMANENTE ENCIMA DEL PLÁSTICO

EJERCICIO PAG. 63

1	4

EJERCICIO PAG. 64 Y 65

0	3	1	4

2	5	1	3

Contenido: EjerciTEA | Material de distribución GRATUÍTA. PROHIBIDO su uso con FINES LUCRATIVOS
Autor pictogramas: Sergio Palao Procedencia: ARASAAC (http://arasaac.org) Licencia: CC (BY-NC-SA).

EJERCICIO PAG. 66

>	>	<	<

EJERCICIO PAG. 67 A 69

>	>	>	>
=	=	=	=
<	<	<	<

EJERCICIO PAG. 74 A 76

7	10	11	6
8	12		

EJERCICIO PAG. 77

5	9		

EJERCICIO PAG. 78

5			

EJERCICIO PAG. 79 A 81

6	10	5	5
8	6		

EJERCICIO PAG. 85

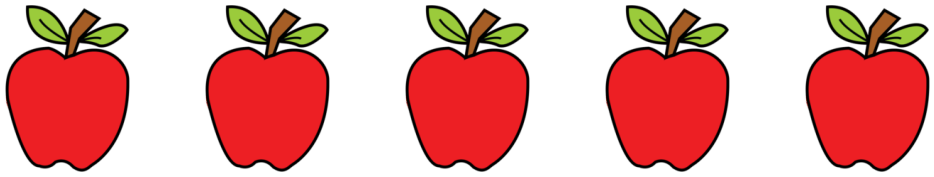

EJERCICIO PAG. 86 A 88

2	1	3	2
0			

CONSEJOS

1. PLASTIFICAR TODAS LAS HOJAS Y ENCUADERNARCON ANILLAS METALICAS GRANDES, DE ESTA MANERA PODEMOS SACAR LAS HOJAS PARA HACERLAS COMO FICHAS Y PODREMOS IR INCORPORANDO MÁS EJERCICIOS.

2. HAY EJERCICIOS EN LOS QUE USAMOS ROTULADORES TIPO VILEDA (DE LOS QUE SE BORRAN CON LA MANO). EN CASO DE QUE EL PLASTICO QUEDE SUCIO SE LIMPIA CON UN ALGODÓN Y UN POCO DE ACETONA.

3. EL RESTO DE EJERCICIO ES PARA SU USO CON VELCRO EL CUAL DEBERÁ PEGARSE EN LA PARTE DE DETRÁS DE LA HOJA PLASTIFICADA ANTERIOR

Contenido: EjerciTEA | Material de distribución GRATUÍTA. PROHIBIDO su uso con FINES LUCRATIVOS
Autor pictogramas: Sergio Palao Procedencia: ARASAAC (http://arasaac.org) Licencia: CC (BY-NC-SA).

ÍNDICE

LOS NÚMEROS: PARA QUE SIRVEN…….. PAG. 2

ENTERO, MITAD Y DOBLE…….. PAG. 25

SIMETRICO Y ASIMÉTRICO…… PAG. 34

TIPOS DE LÍNEAS……. PAG. 41

- RECTAS Y CURVAS
- ABIERTA Y CERRADA
- HORIZONTAL, VERTICAL E INCLINADA

NÚMEROS HASTA EL 100……. PAG. 52

MAYOR, MENOR E IGUAL QUE……. PAG. 58

INTRODUCCIÓN A LA SUMA…….. PAG. 70

INTRODUCCIÓN A LA RESTA…….. PAG. 82

EJERCICIO PAG. 54

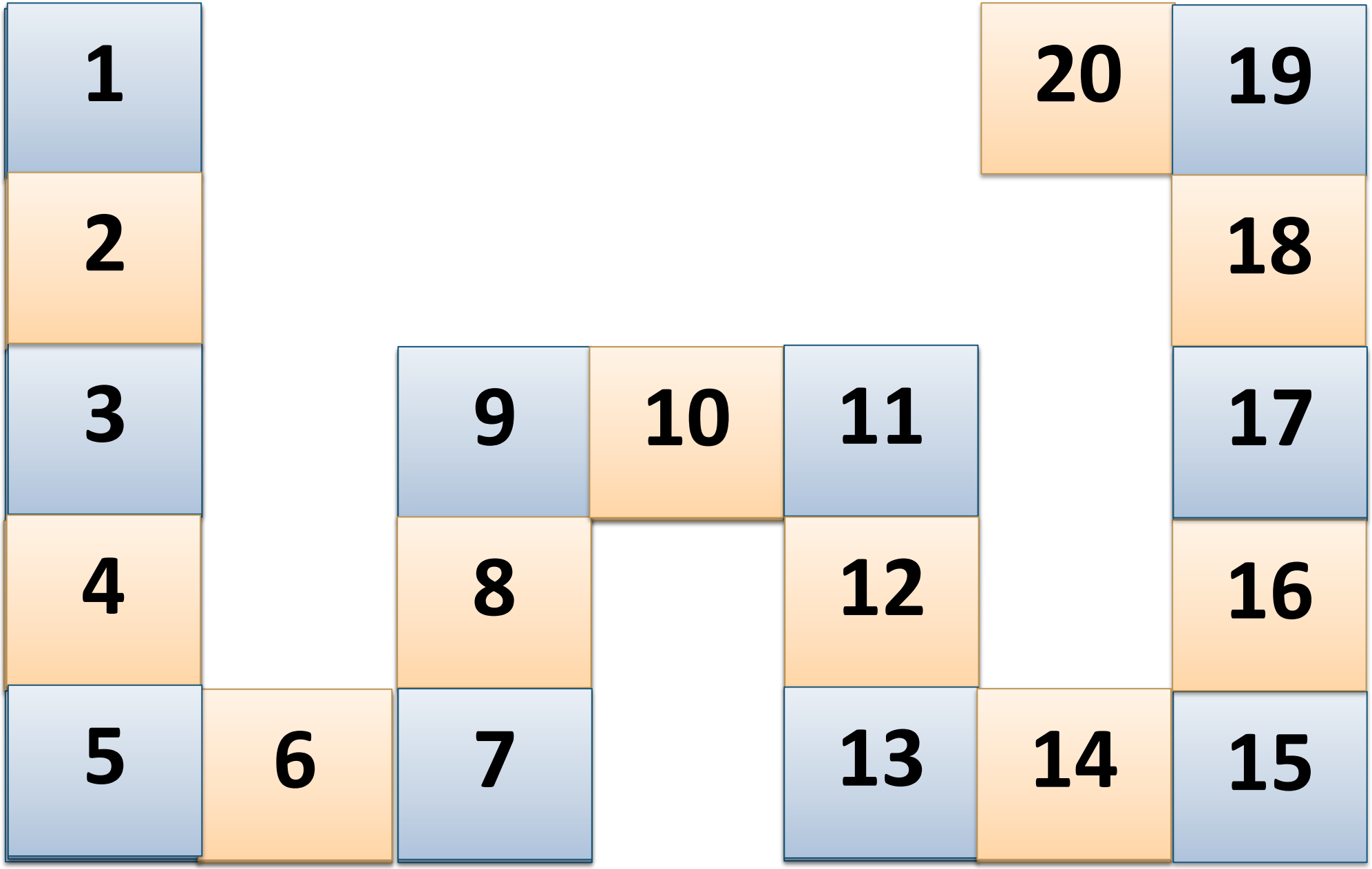

Contenido: EjerciTEA | Material de distribución GRATUÍTA. PROHIBIDO su uso con FINES LUCRATIVOS
Autor pictogramas: Sergio Palao Procedencia: ARASAAC (http://arasaac.org) Licencia: CC (BY-NC-SA).