Nome: _____

Actividade 1

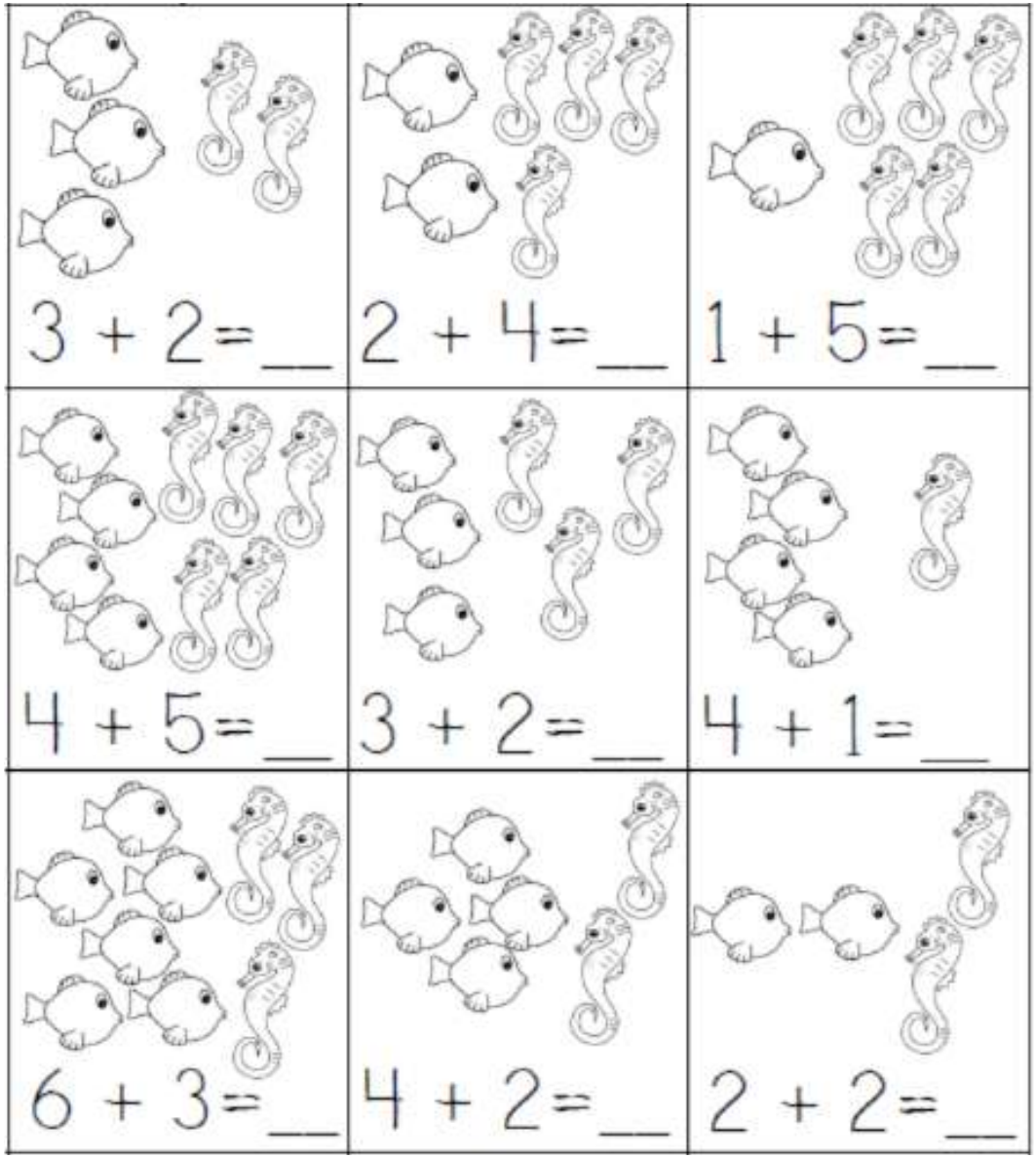

Fai as sumas e colorea.

Nome: _____ Actividade 2

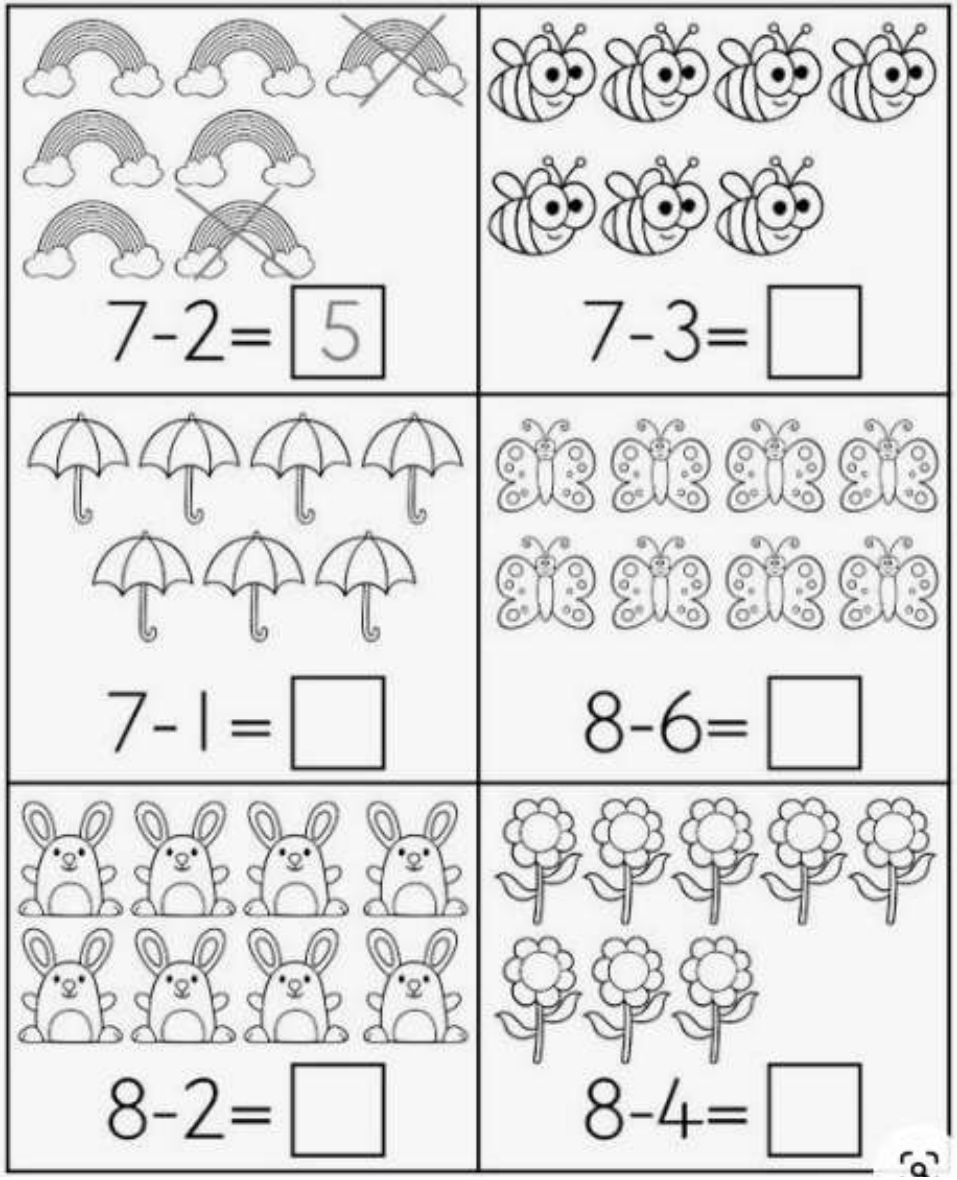

Fai as restas e colorea tantos debuxos como deu o resultado final.

Nome: _____

Actividade 3

2 AMARELO
3 VERDE
4 AZUL
5 VERMELLO
6 ROSA
7 LILA
8 LARANXA
9 MARRÓN

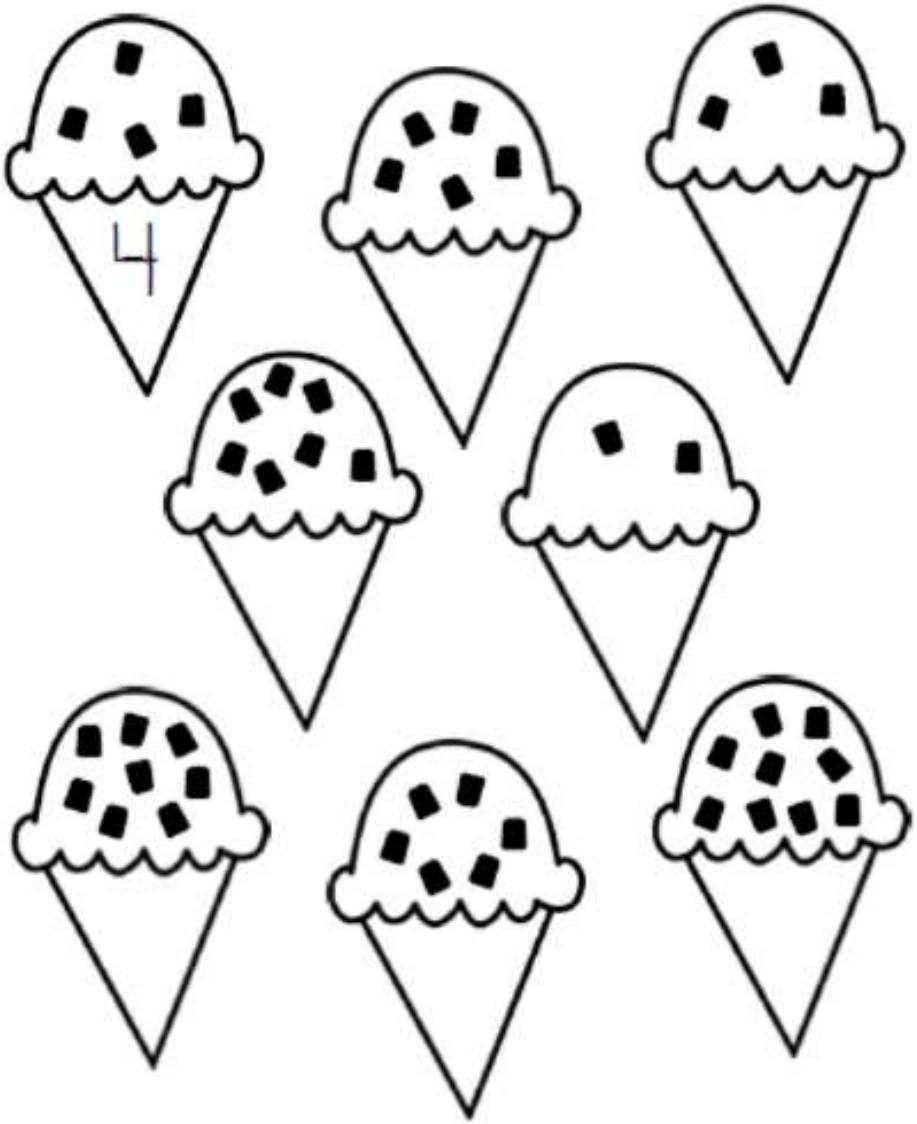

Conta cantos topins ten cada xeado, escríbeo no cono e logo colorea segundo o código de cor.

Nome: _____

Actividade 4

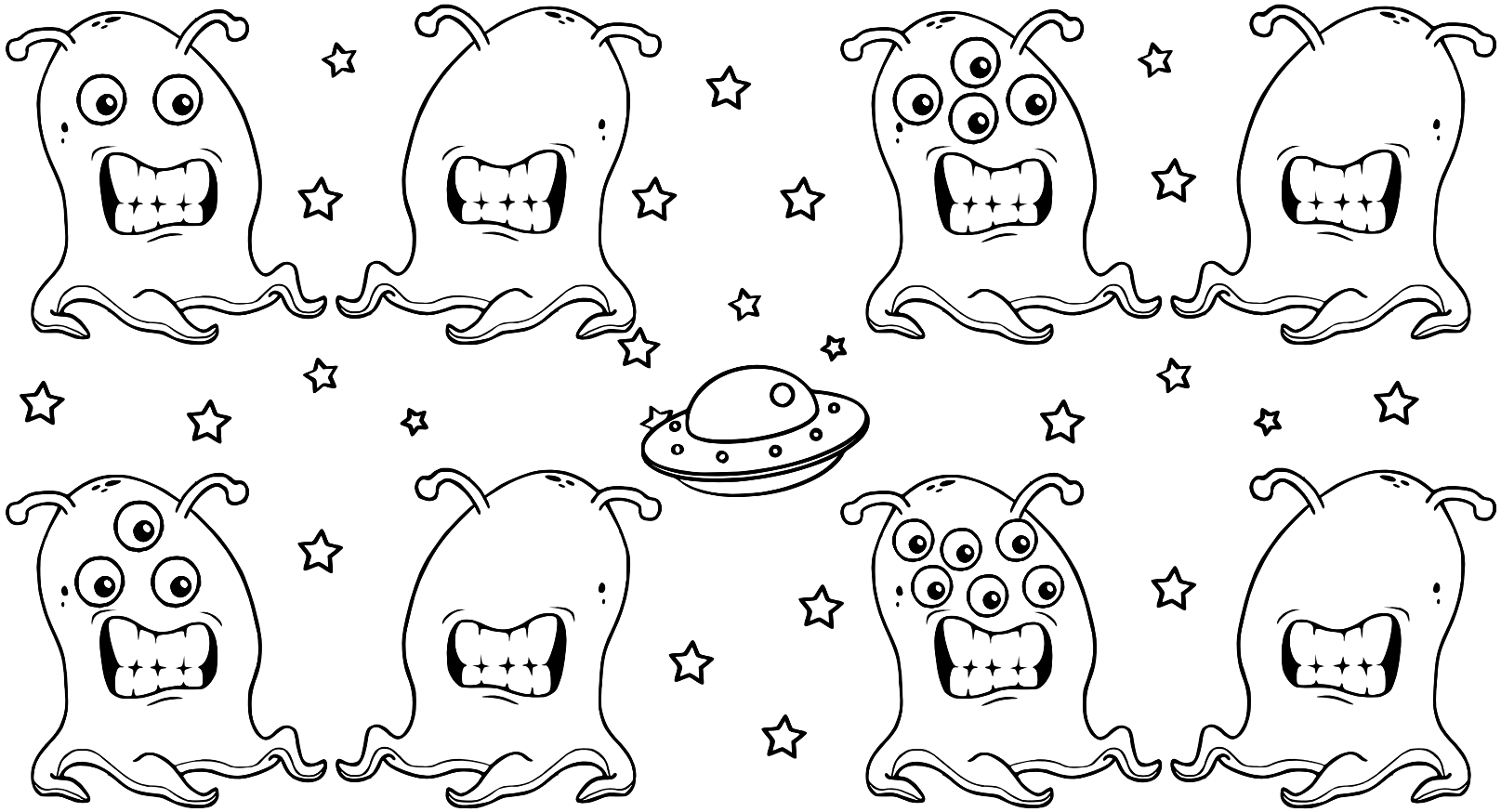

Debúxalle a cada monstruo tantos ollos como ten o seu compañeiro do lado. Logo colorea.