Nombre:	Fecha:

1 Resta los números.

25 – 22 = _____ 25 – 24 = _____

25 – 20 = _____ 25 – 17 = _____ 25 – 19 = _____

25 – 11 = _____ 25 – 12 = _____ 25 – 16 = _____

2 Completa para que la resta de 11.

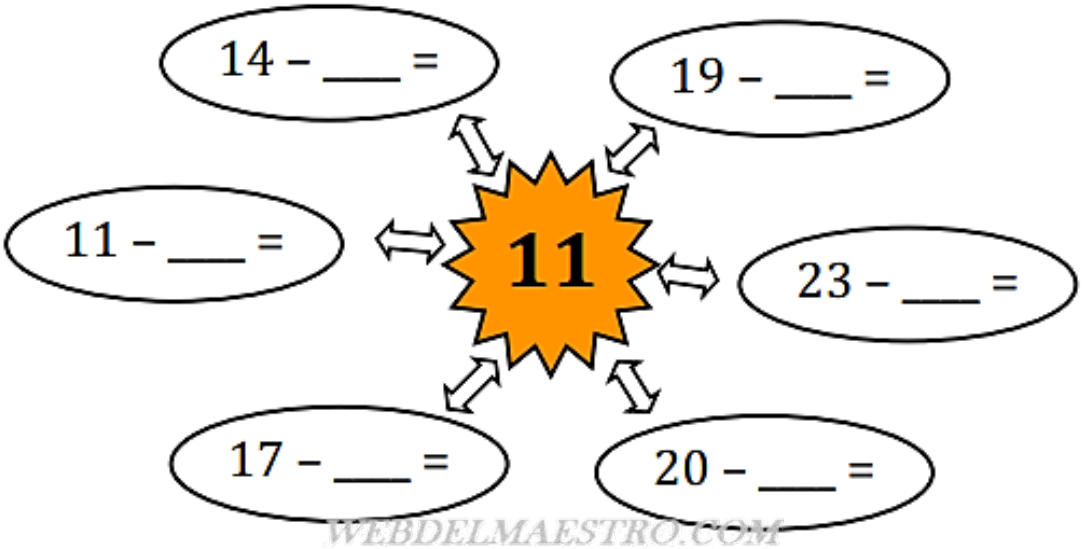

3 Realiza las operaciones.

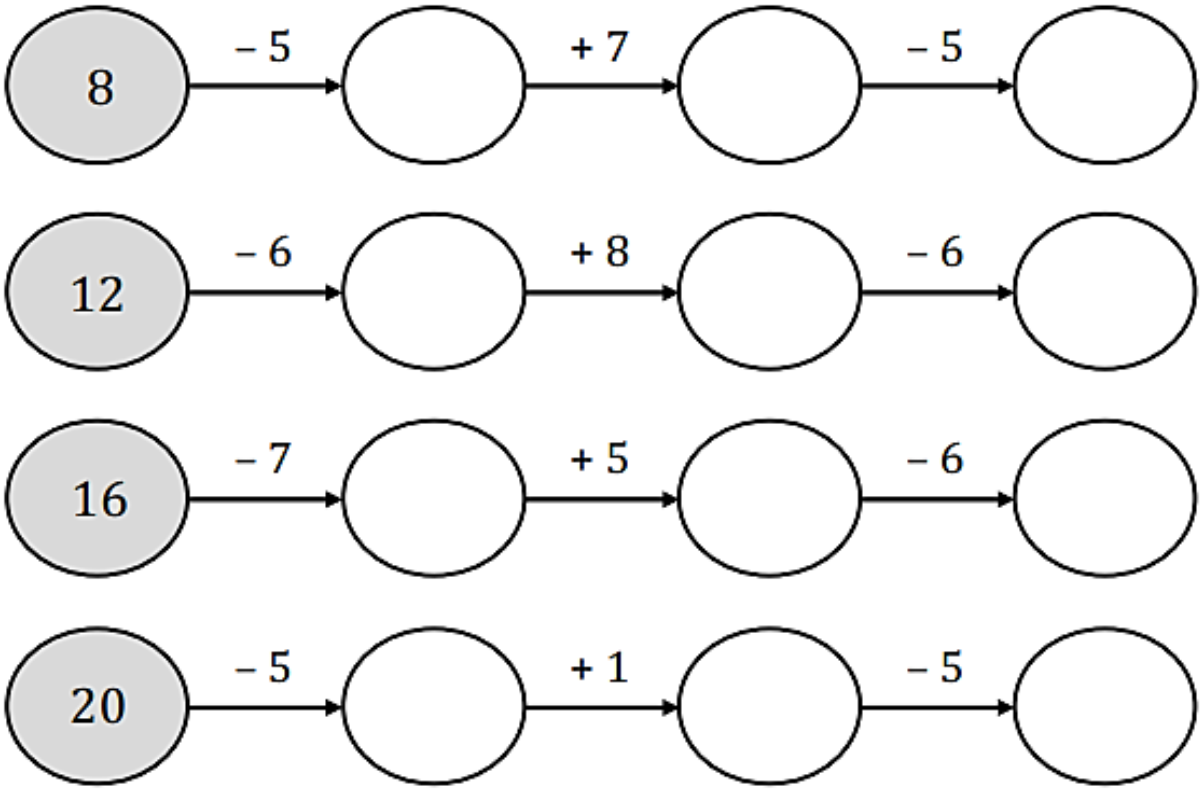

© Copyright 2017 WEBDELMAESTRO.COM

Nombre: **Fecha:**

1 Completa los números que faltan.

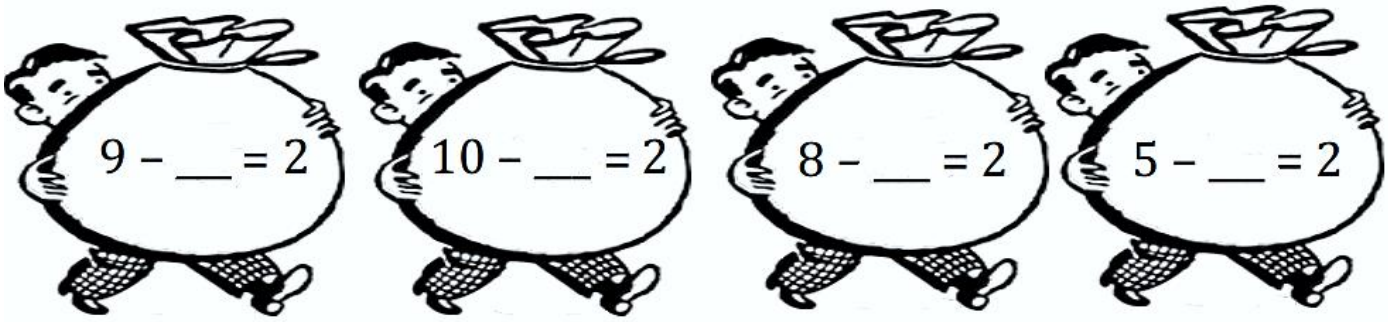

2 Haz en la pizarra tres cuentas de restar con resultado 10.

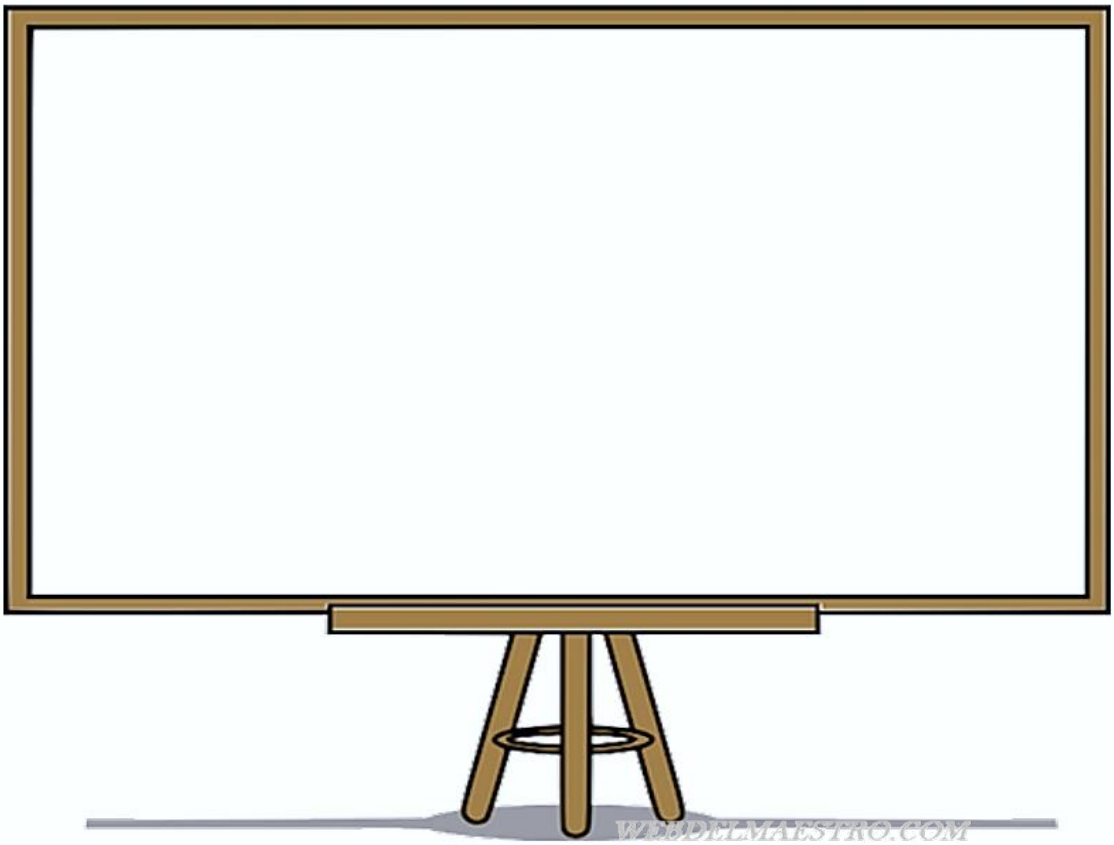

3 Cuánto te sobra si pagas con 10 céntimos?

10 – 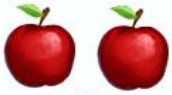 = _____ cts.

10 – 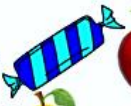 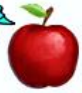 = _____ cts.

10 – 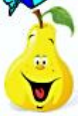 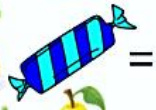 = _____ cts.

10 – 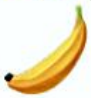 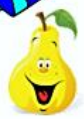 = _____ cts.

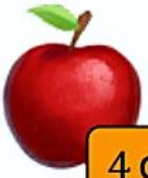
4 cts.

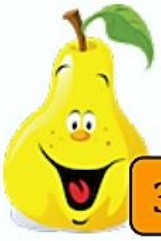
3 cts.

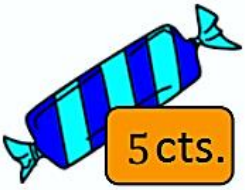
5 cts.

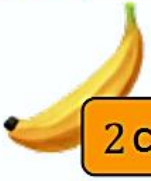
2 cts.

© Copyright 2017 WEBDELMAESTRO.COM