ImágenesEducativas.com

CUADERNO MEJORAR ATENCIÓN

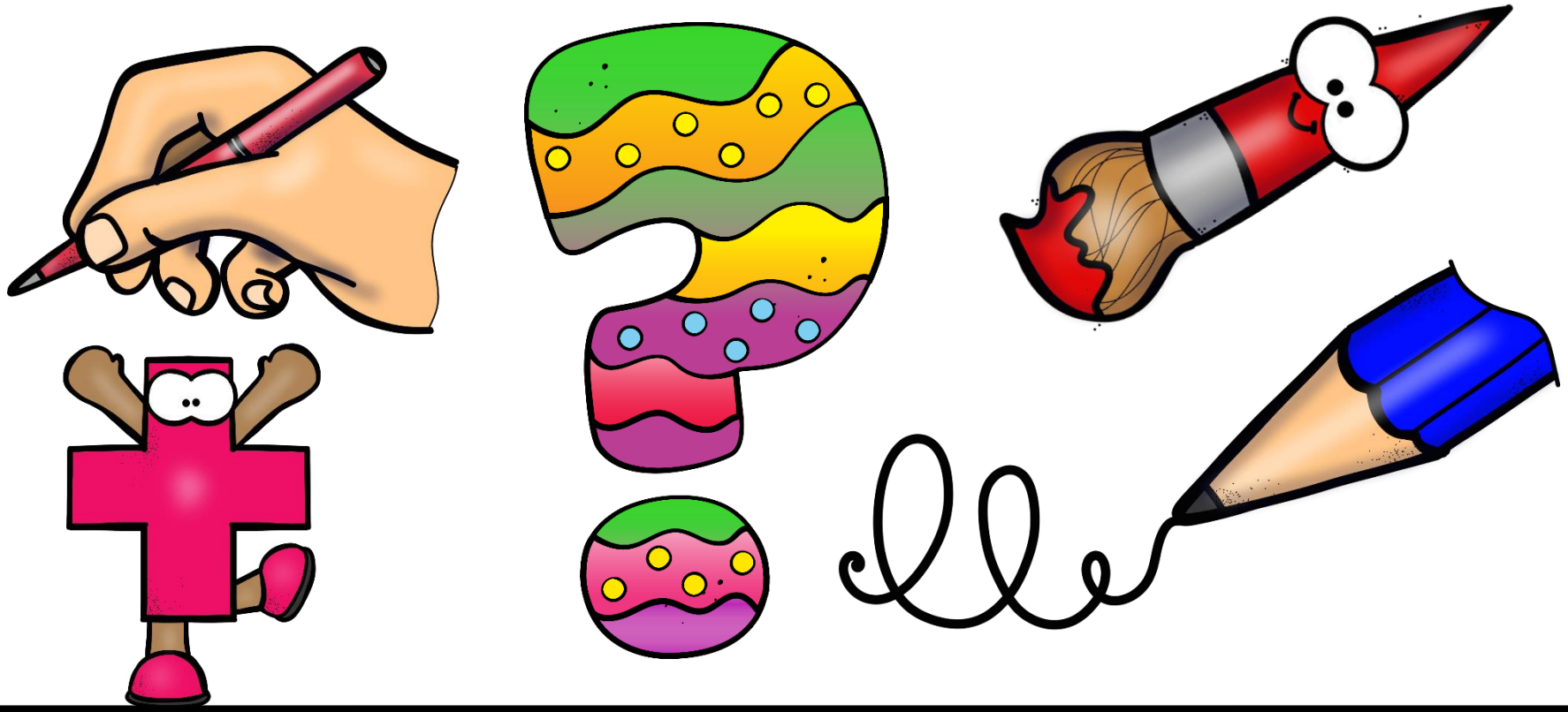

Completa el laberinto.

ImágenesEducativas.com

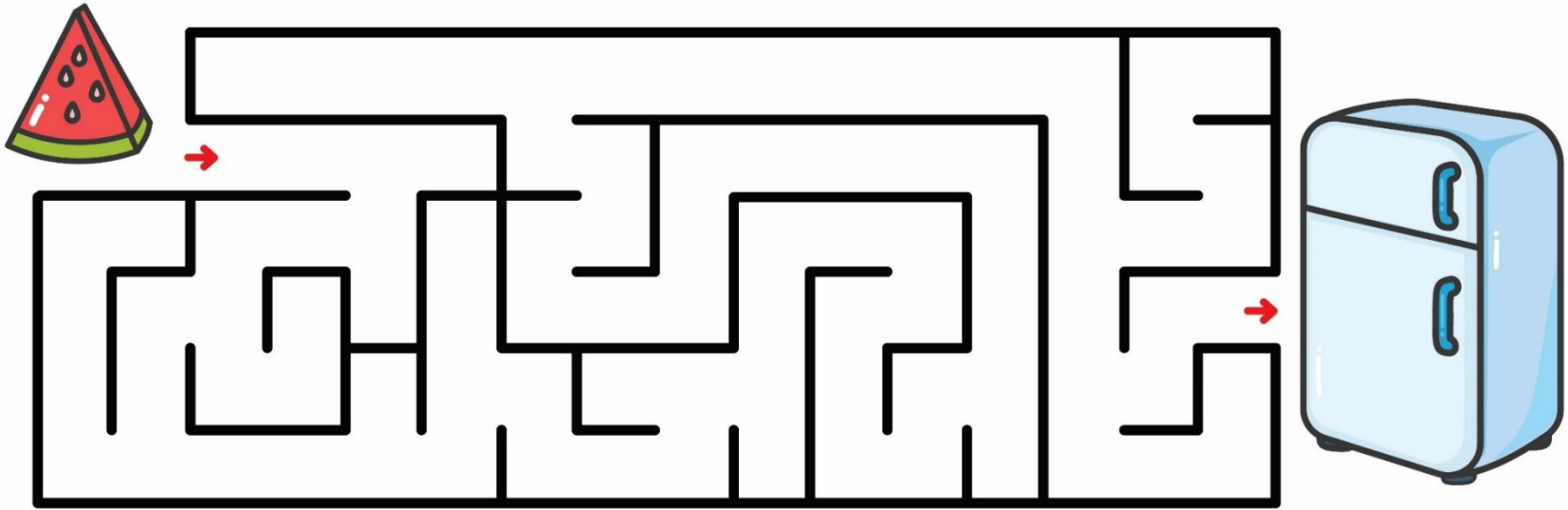

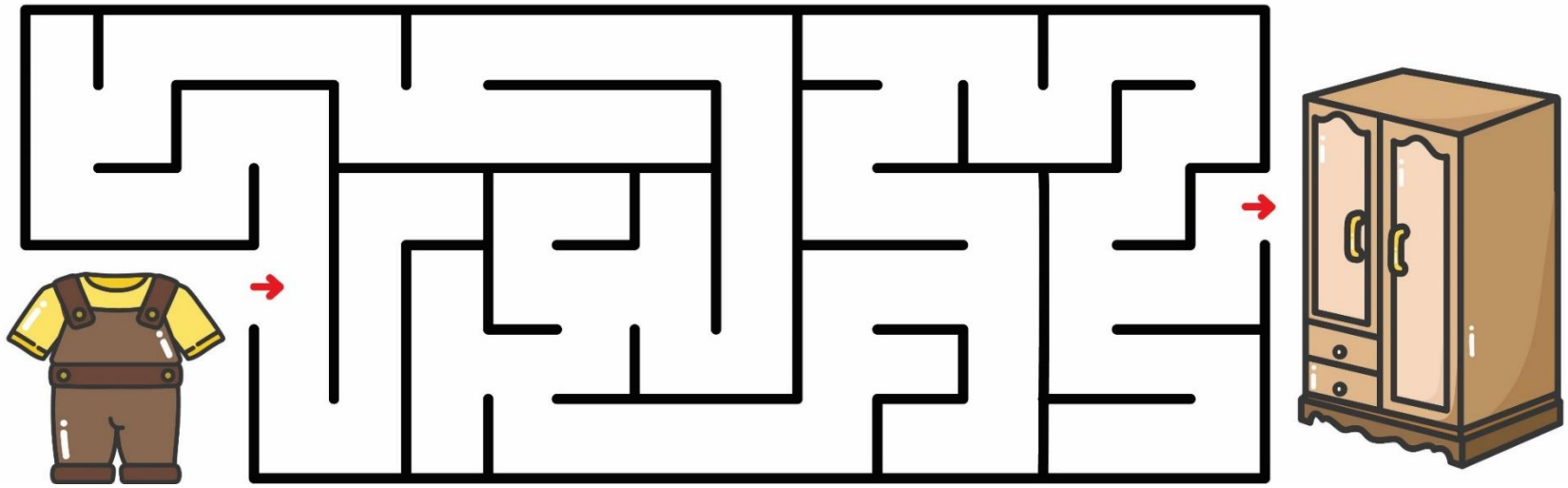

Completa el laberinto.

ImágenesEducativas.com

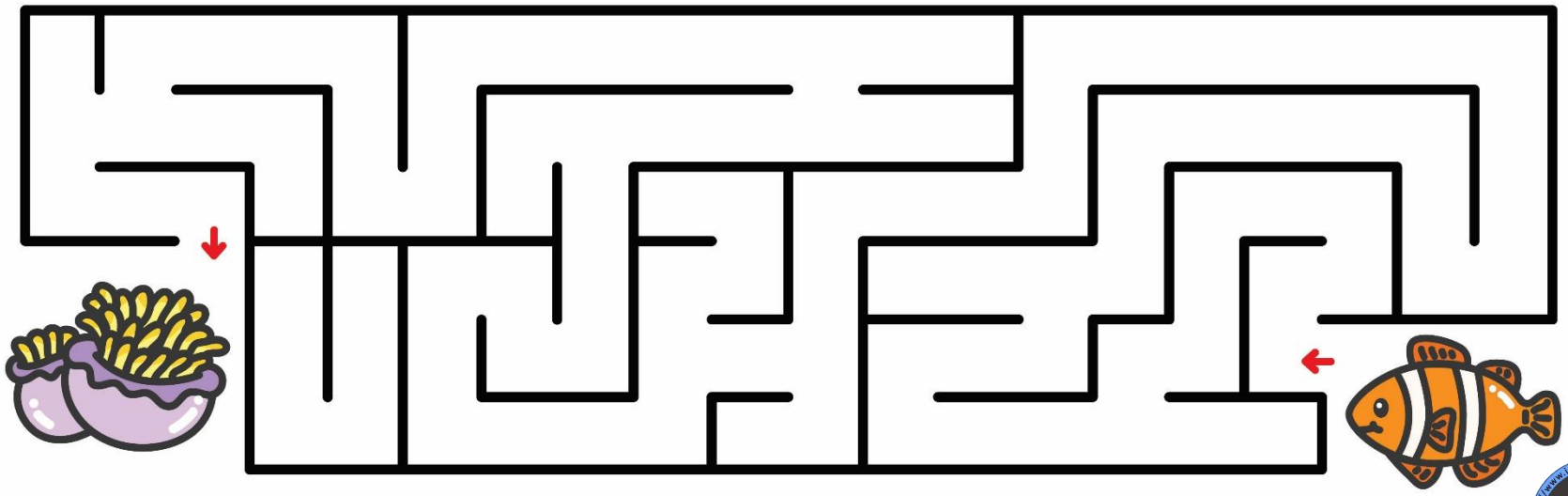

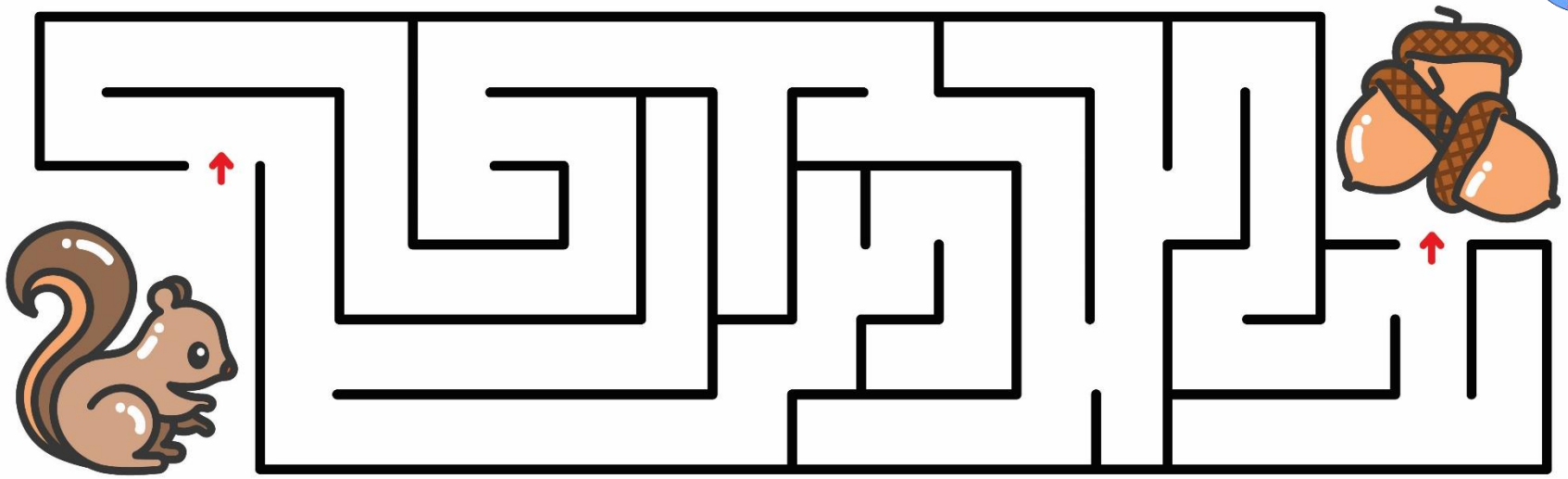

Completa el laberinto.

ImágenesEducativas.com

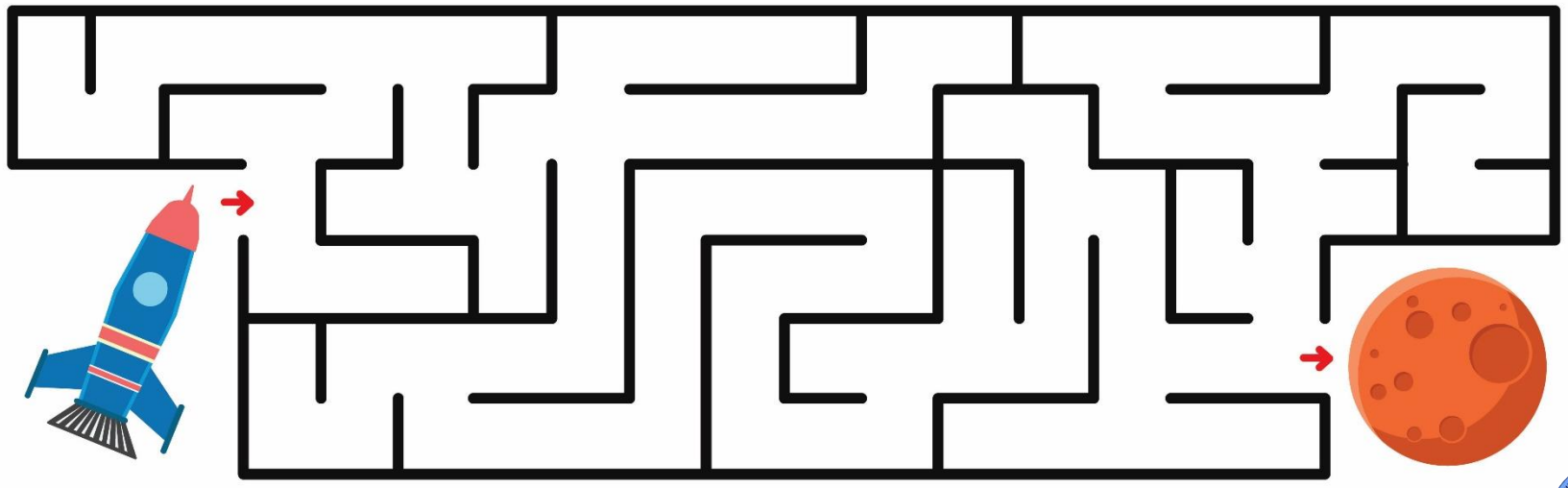

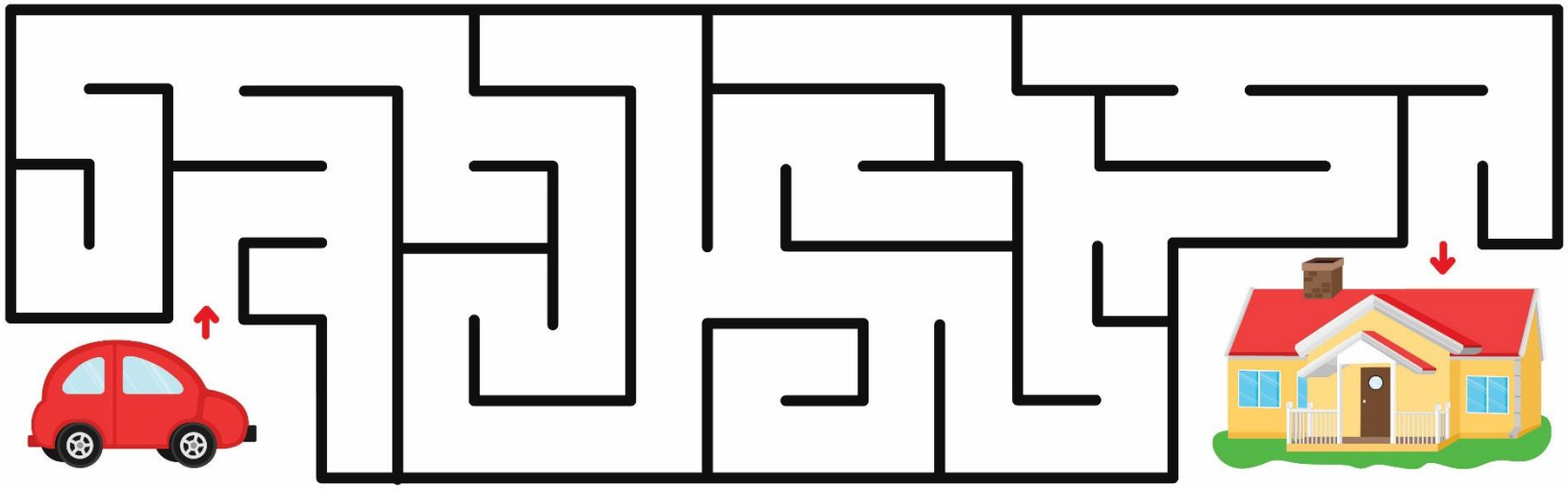

Repasa, dibuja, colorear y recorre el camino.

ImágenesEducativas.com

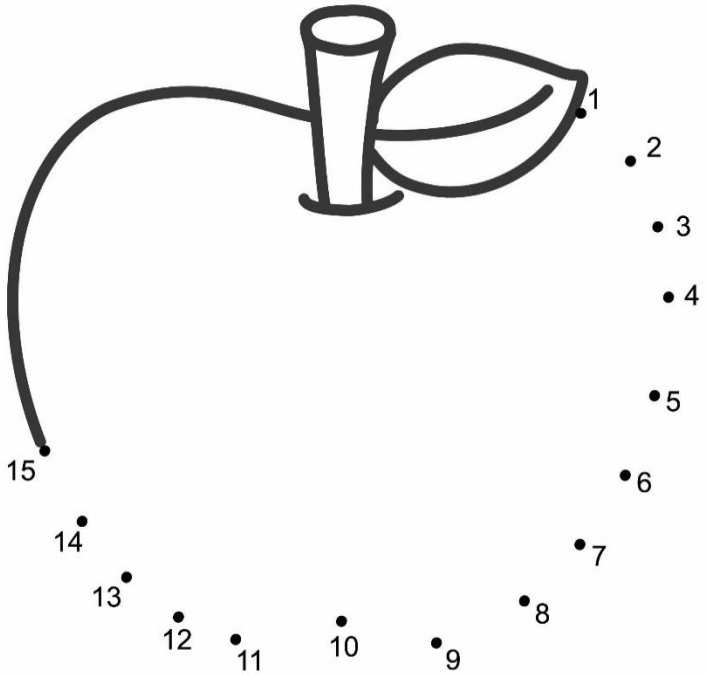

Apple Apple

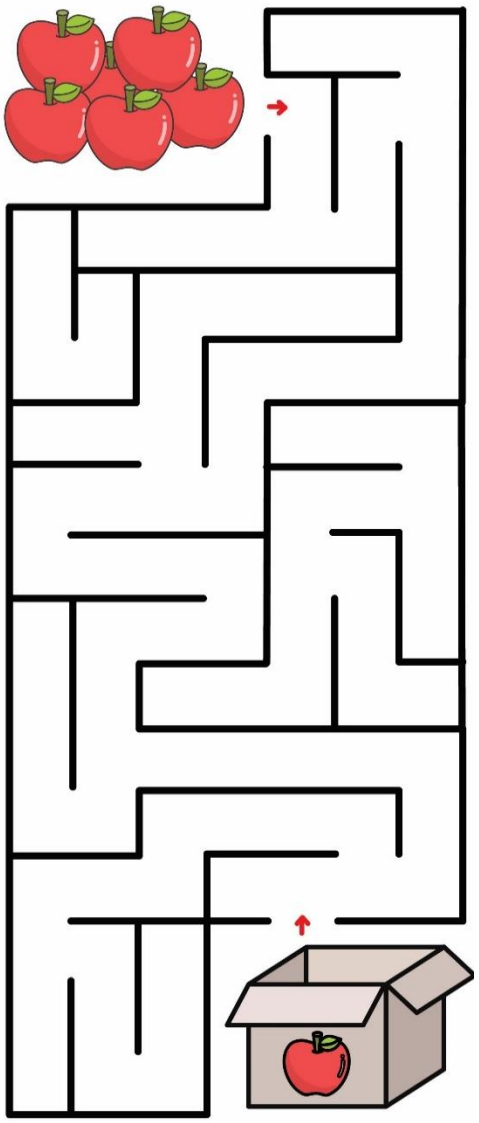

Recorre el camino y completa las edades contando.

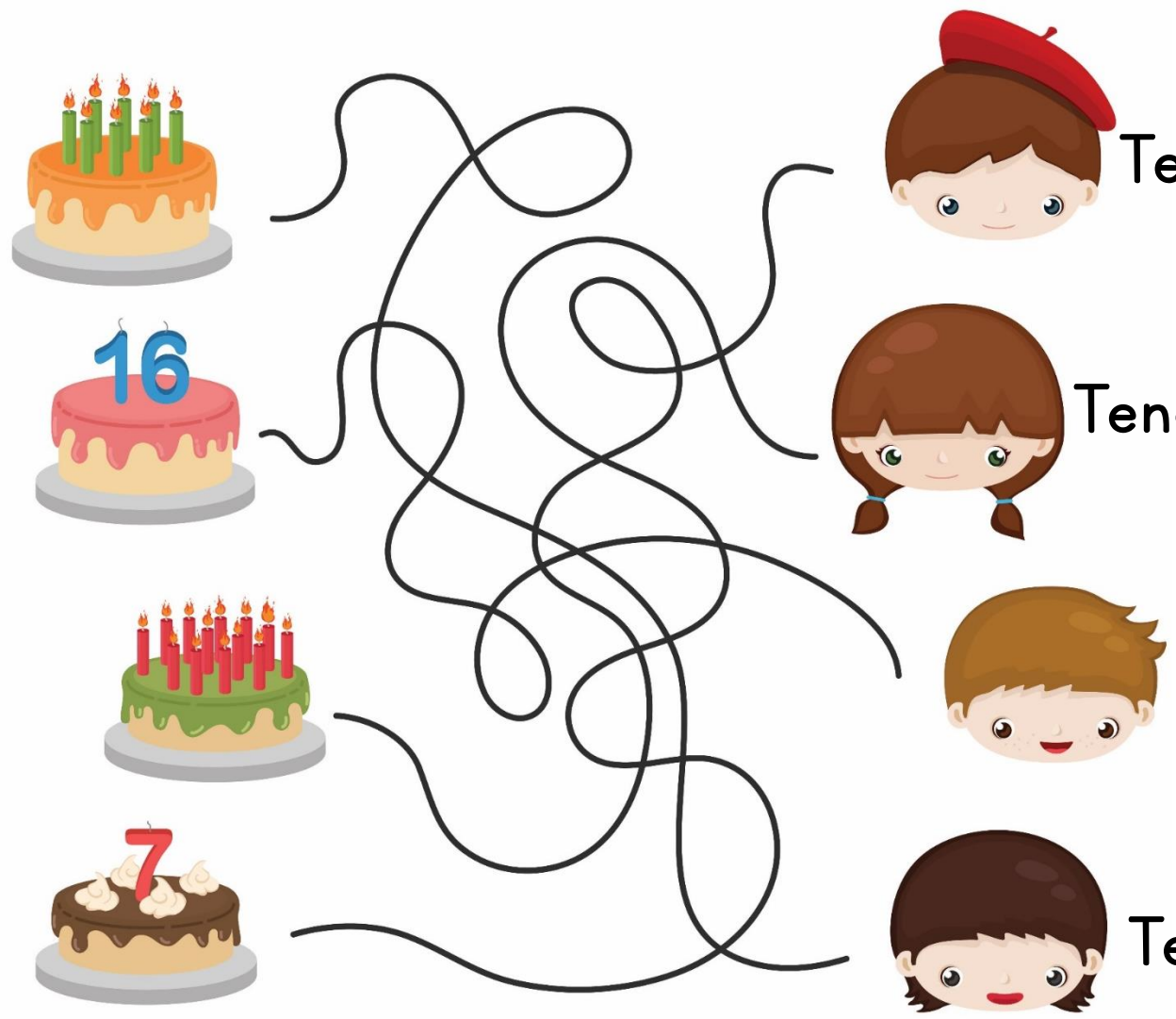

Tengo _____años

Tengo _____años

Tengo _____años

Tengo _____años

ImágenesEducativas.com

Cuenta y encuentra la repuesta correcta.

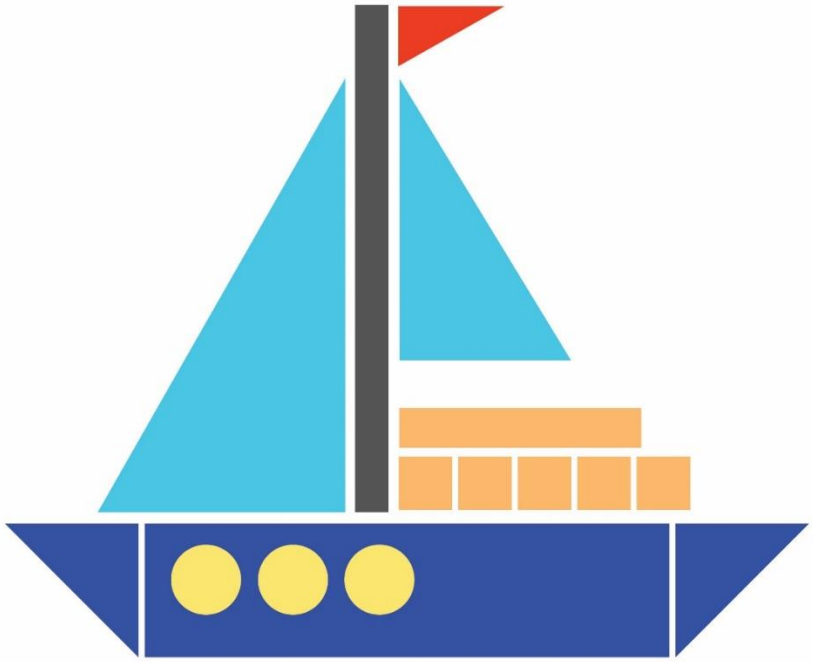

ImágenesEducativas.com

A
▲ = 4
● = 3
▬ = 2
■ = 0

B
▲ = 5
● = 6
▬ = 8
■ = 5

C
▲ = 3
● = 3
▬ = 2
■ = 5

D
▲ = 5
● = 3
▬ = 3
■ = 5

Cuenta y encuentra la repuesta correcta.

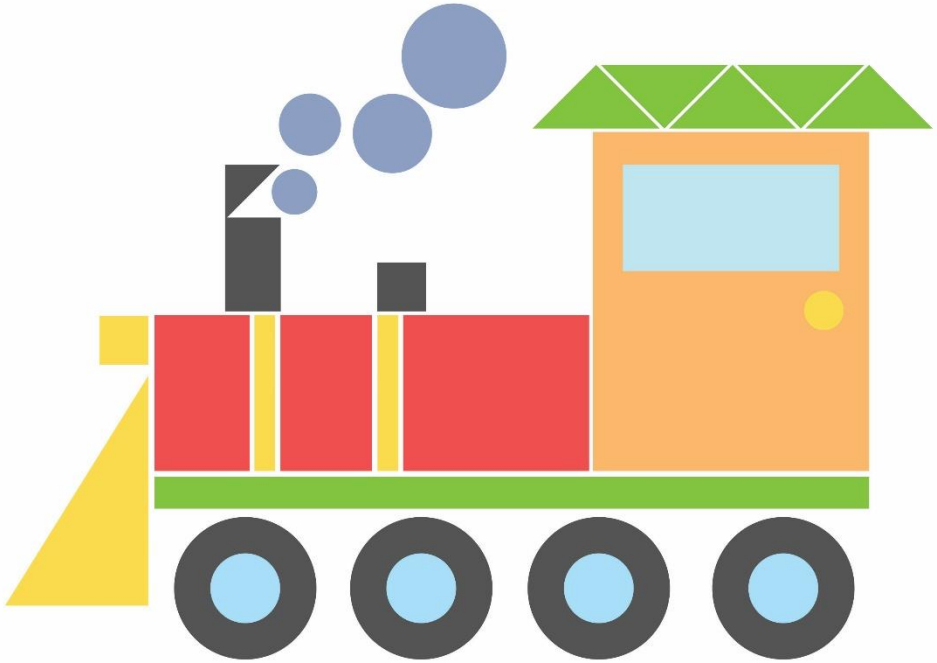

ImágenesEducativas.com

A
▲ = 6
● = 9
▬ = 10
■ = 4

B
▲ = 6
● = 13
▬ = 9
■ = 4

C
▲ = 7
● = 13
▬ = 9
■ = 2

D
▲ = 7
● = 9
▬ = 8
■ = 2

Cuenta y encuentra la repuesta correcta.

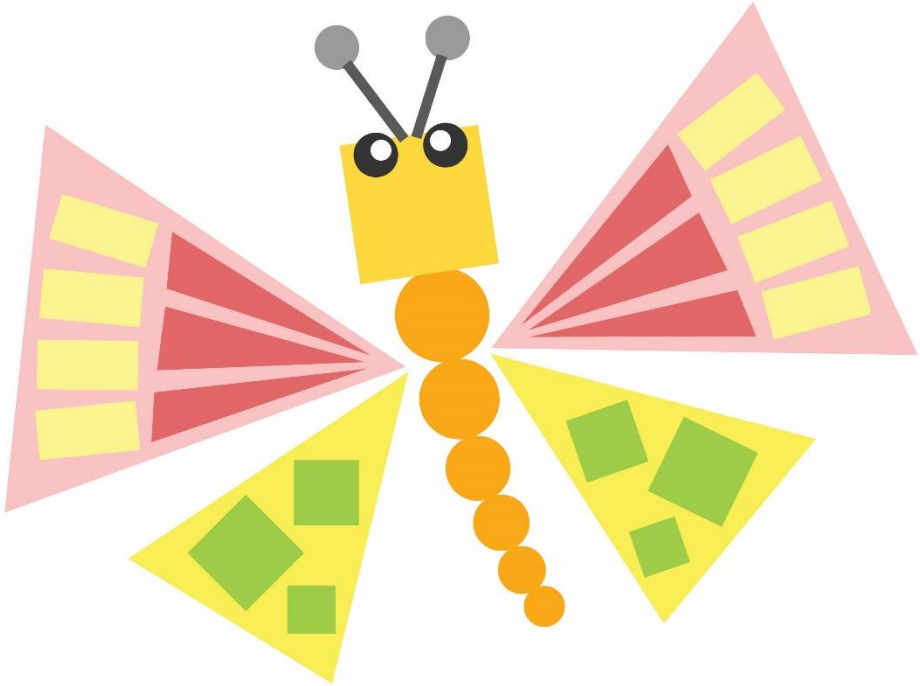

ImágenesEducativas.com

A
▲ = 10
● = 12
▬ = 10
■ = 7

B
▲ = 4
● = 8
▬ = 8
■ = 7

C
▲ = 10
● = 10
▬ = 8
■ = 6

D
▲ = 8
● = 12
▬ = 10
■ = 6

Cuenta y encuentra la repuesta correcta.

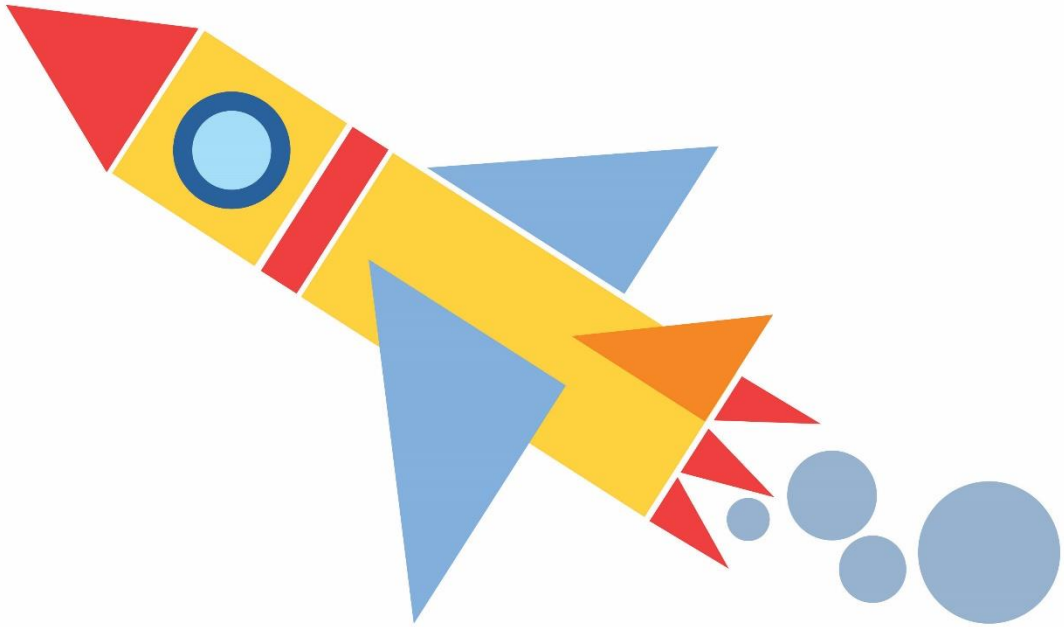

ImágenesEducativas.com

A
▲ = 4
● = 6
▬ = 3
■ = 1

B
▲ = 7
● = 5
▬ = 2
■ = 2

C
▲ = 6
● = 4
▬ = 3
■ = 2

D
▲ = 7
● = 6
▬ = 2
■ = 1