

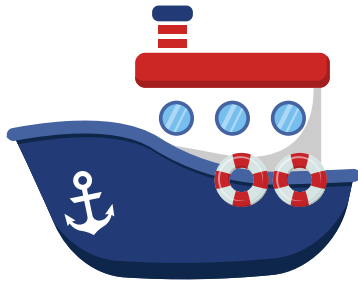





ATOPA O CAMIÑO :



A VALGA



FARO SILLEIRO



MOSTEIRO



POZAS MOUGÁS

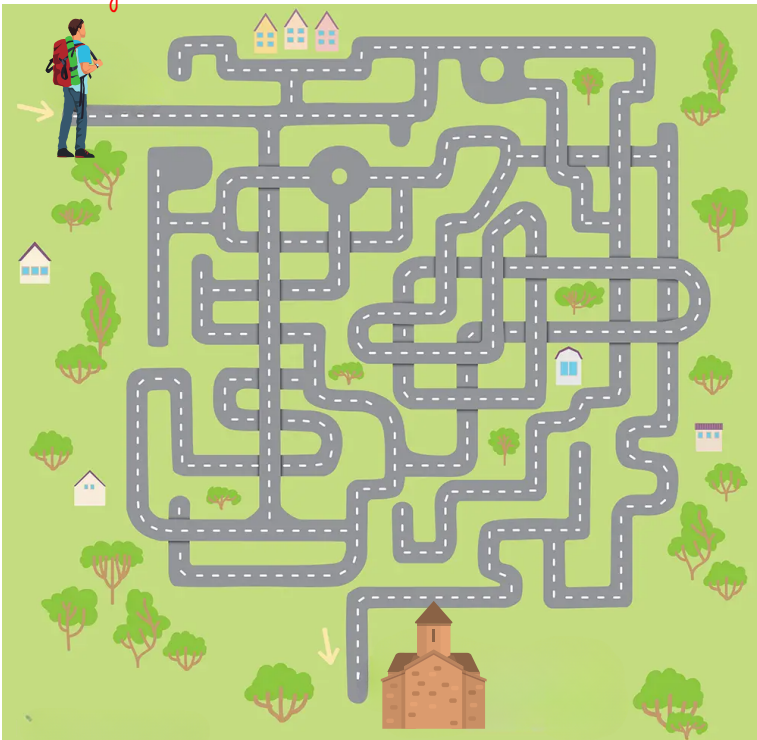


Atopa os camiños :



Peregrino


Petróglifos



Mosteiro



Oiadores



Faro

O CURRO

 = 9
 = 7
 = 4
 = 8



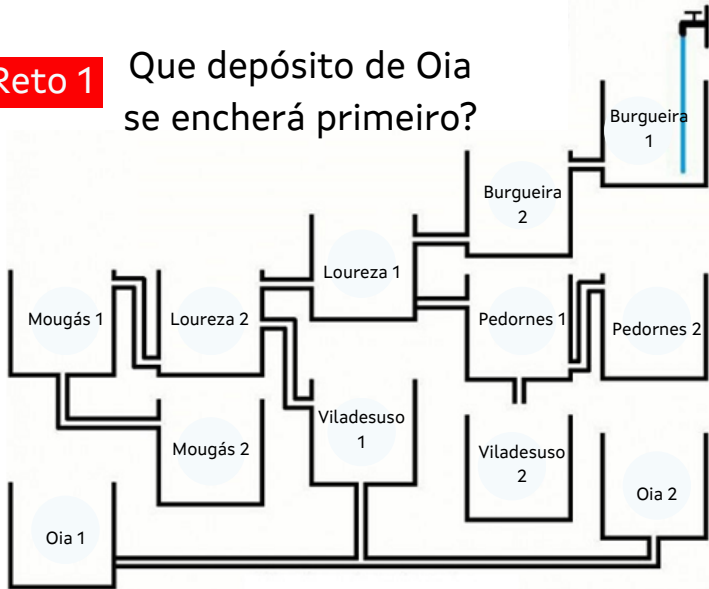
Canto vale o cabalo vermello?



RETOS



Reto 1 Que depósito de Oia se encherá primeiro?




Reto 2 Canto vale o Mosteiro?

+ = 10
 x + = 12
 x - x =

= ?

Reto 3 Atopa as sombras das ovellas da Valga:




Reto 4 Adiviña os refráns:



Reto 4

Laberinto marítimo:

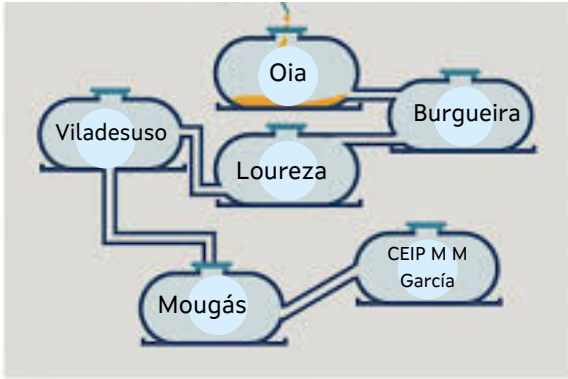





RETOS




Reto 1 Que depósito de Oia se encherá primeiro?



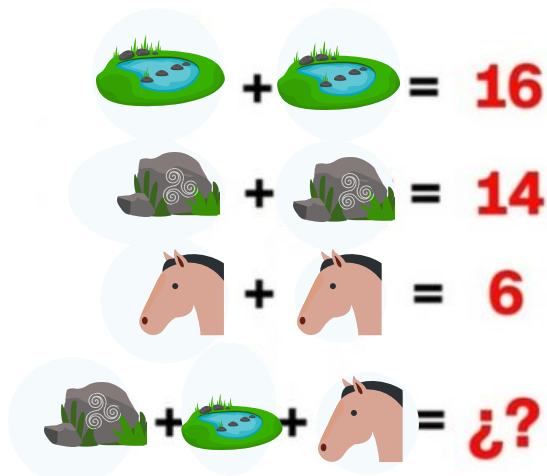
Reto 2 Atopa as 7 diferenzas do pobo de Oia:



Reto 3 Atopa as sombras das ovellas da Valga:



Reto 4 Cánto valen as pozas, os cabalos e os petróglifos xuntos?



Reto 4 Saberás saír do Mosteiro de Oia?

